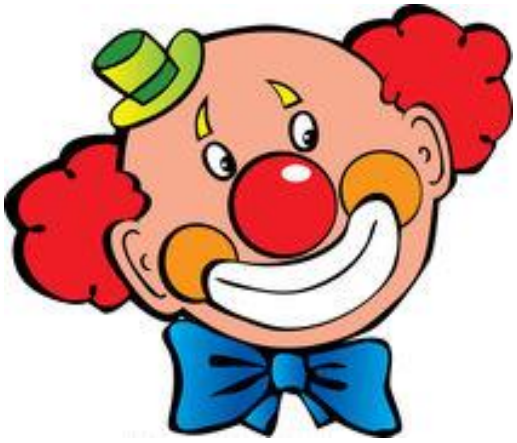

ارسم و ابدع

ارسم وجهاً مستخدماً جميع الأشكال التي تعلمتها

مراجعة

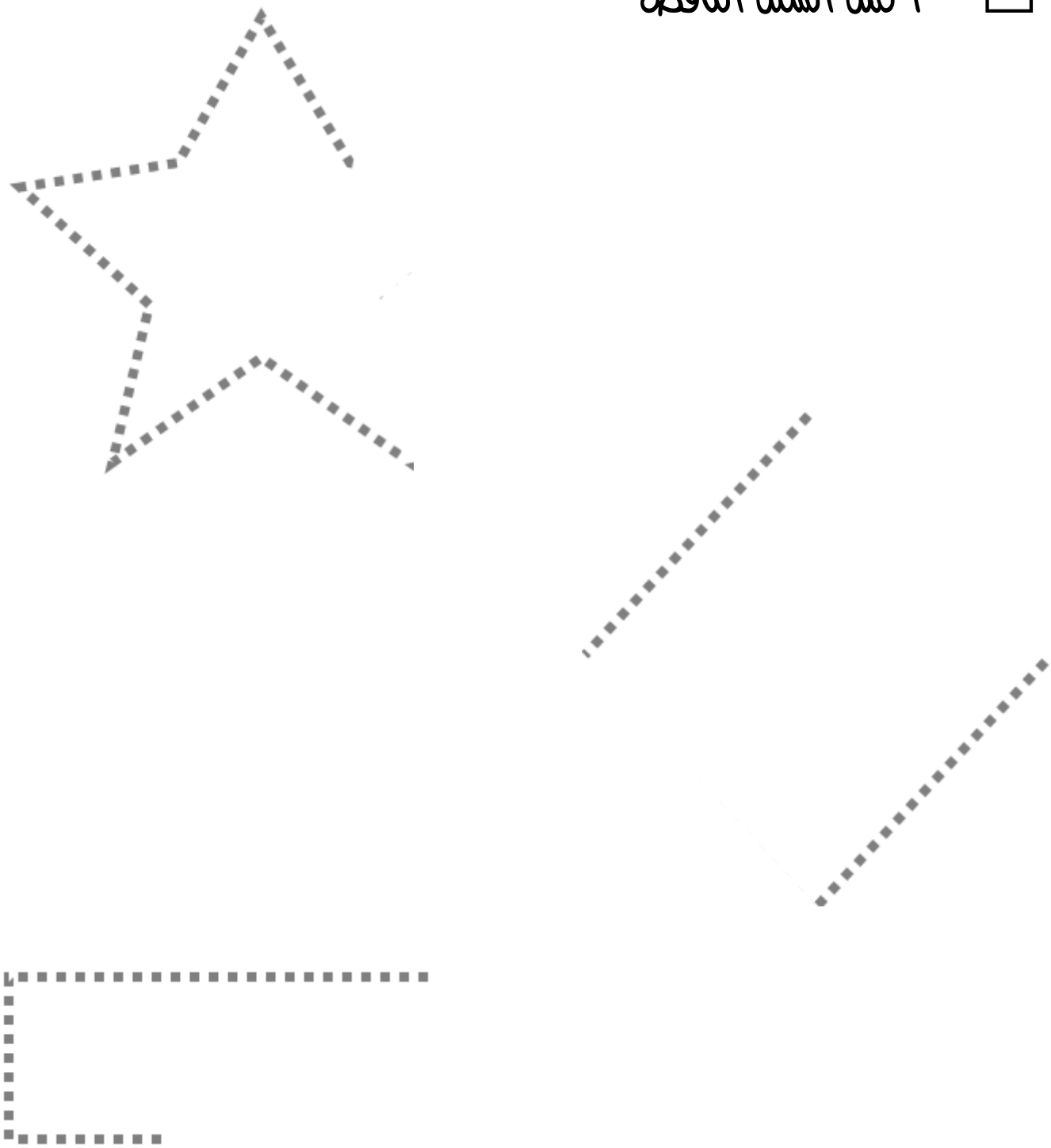

أكمل الشكل الناقص

مراجعة

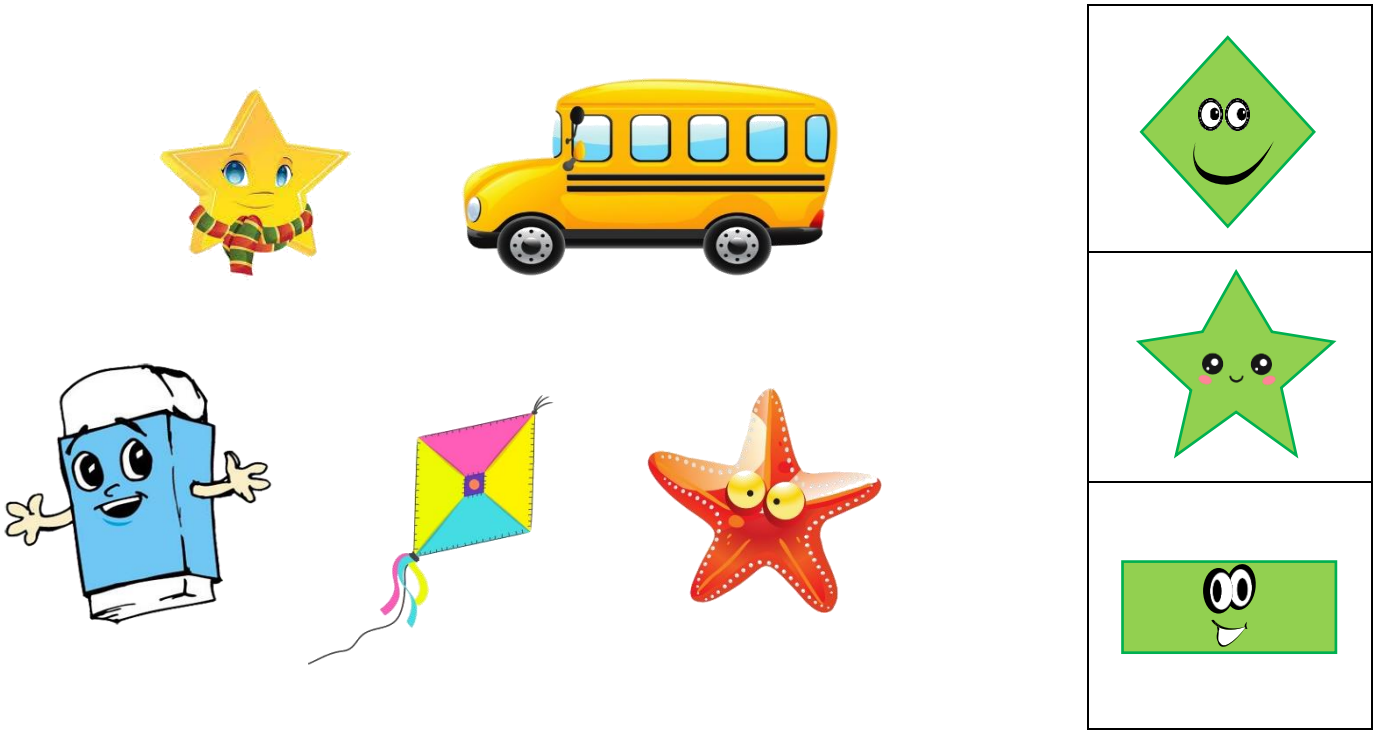

ما الذي يمثل الشكل في العامود من

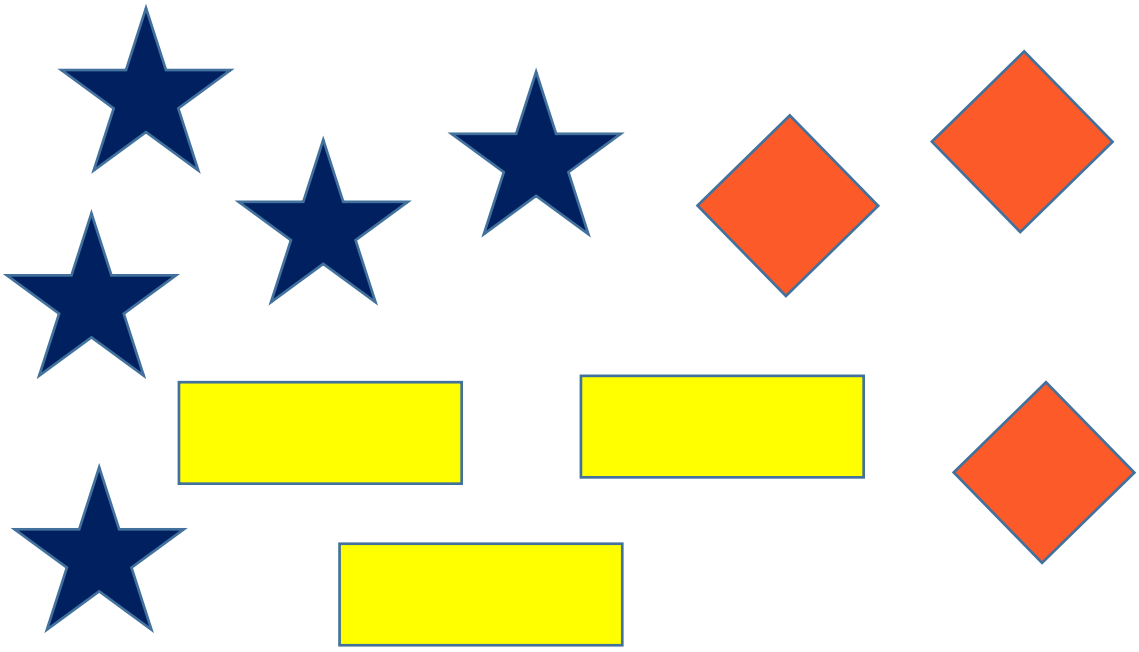

كون مجموعات متحدة الشكل ؟

لون الشكل الذي أمامك ؟

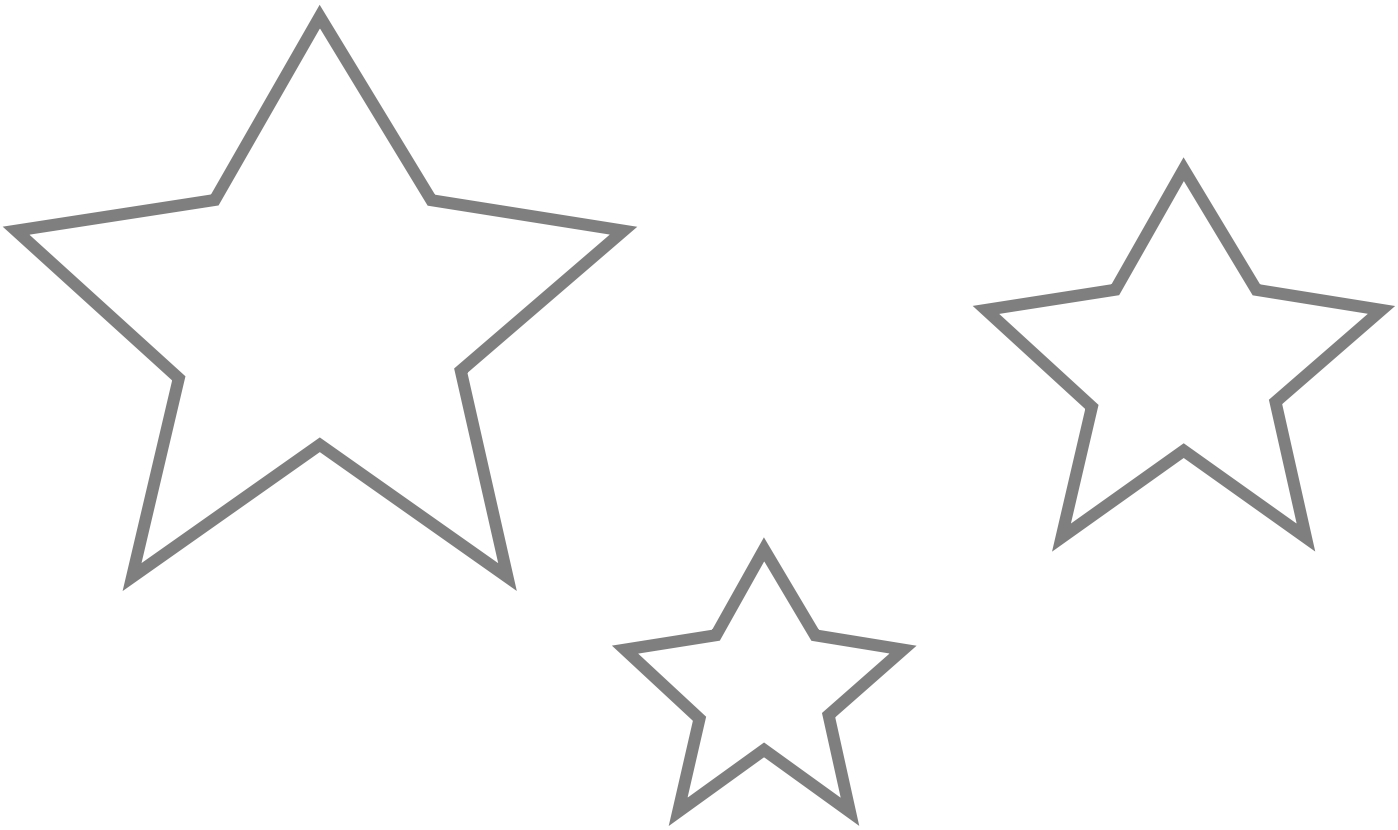

ضع علامة (✓) على شكل

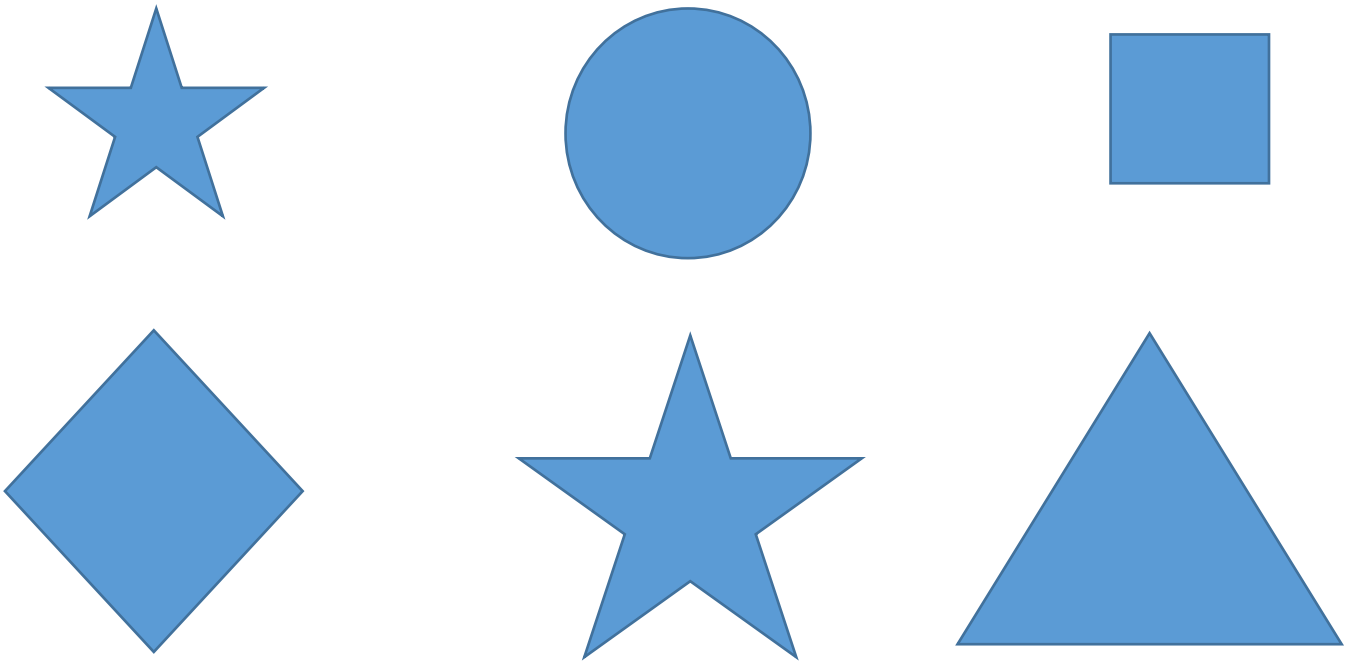

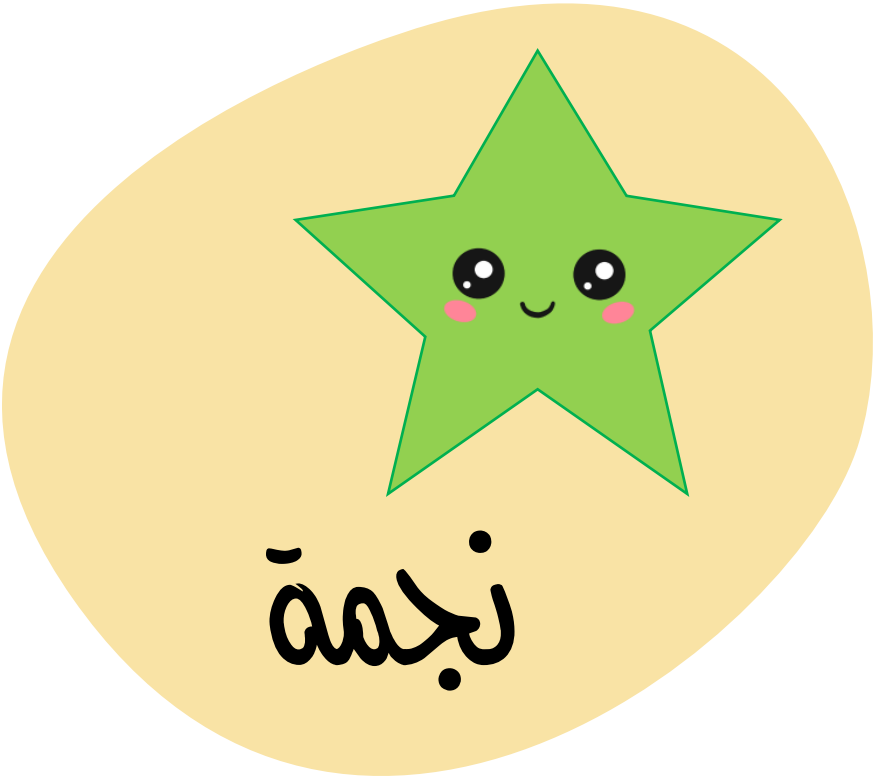

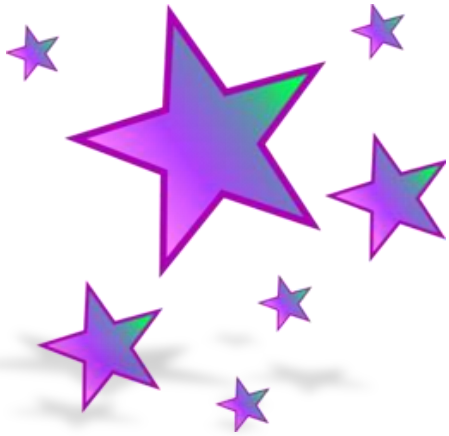

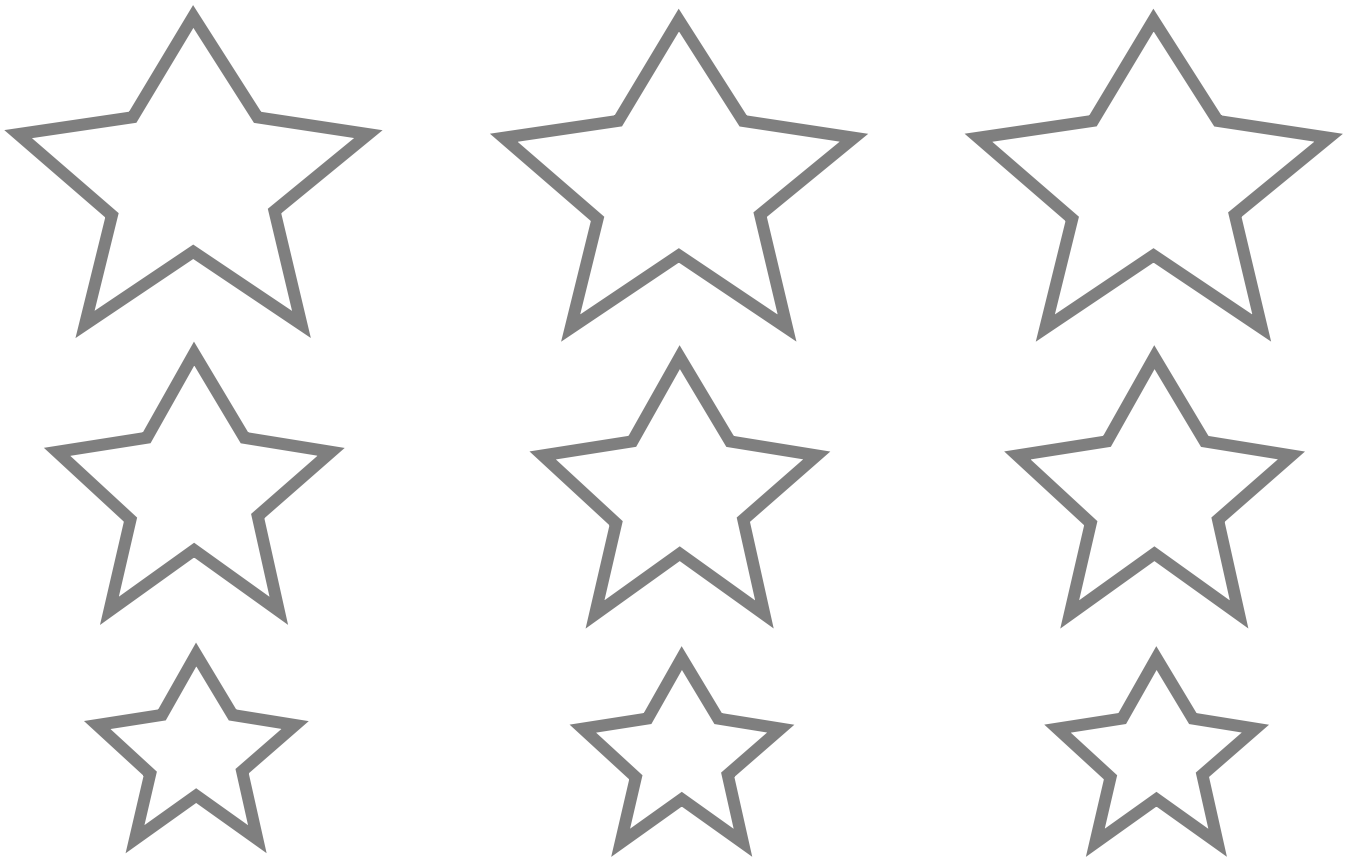

مرر قلمك على حدود الشكل ؟

إعداد و تصميم : @anshitha_17

=

لون الشكل الذي أمامك ؟

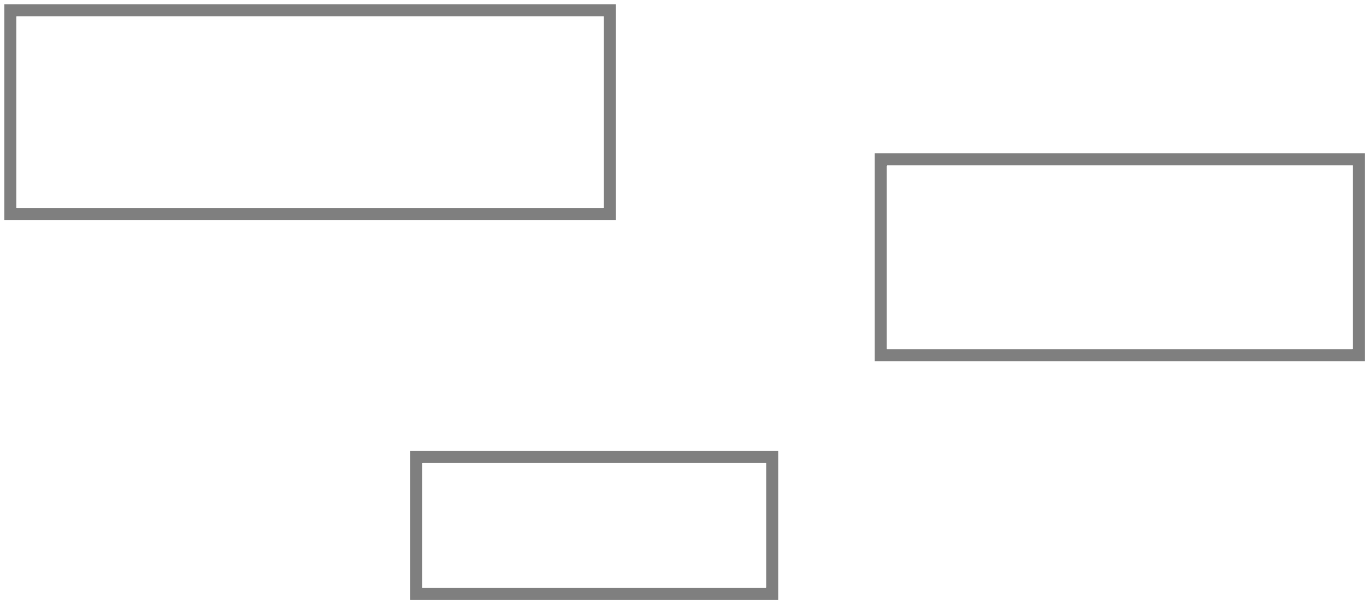

ضع علامة (✓) على شكل

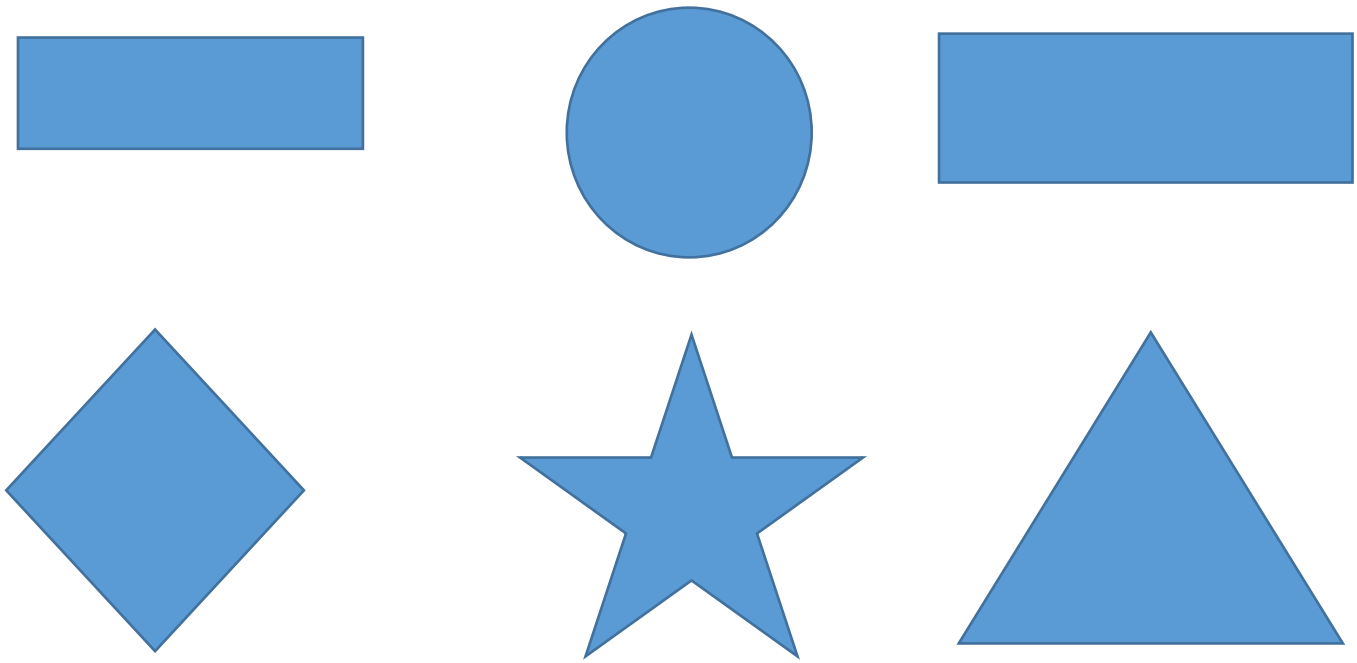

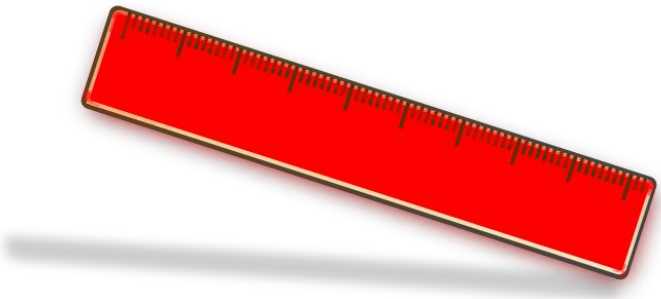

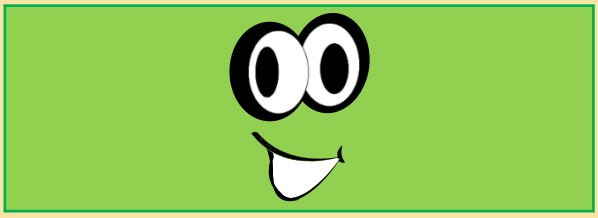

مستطيل

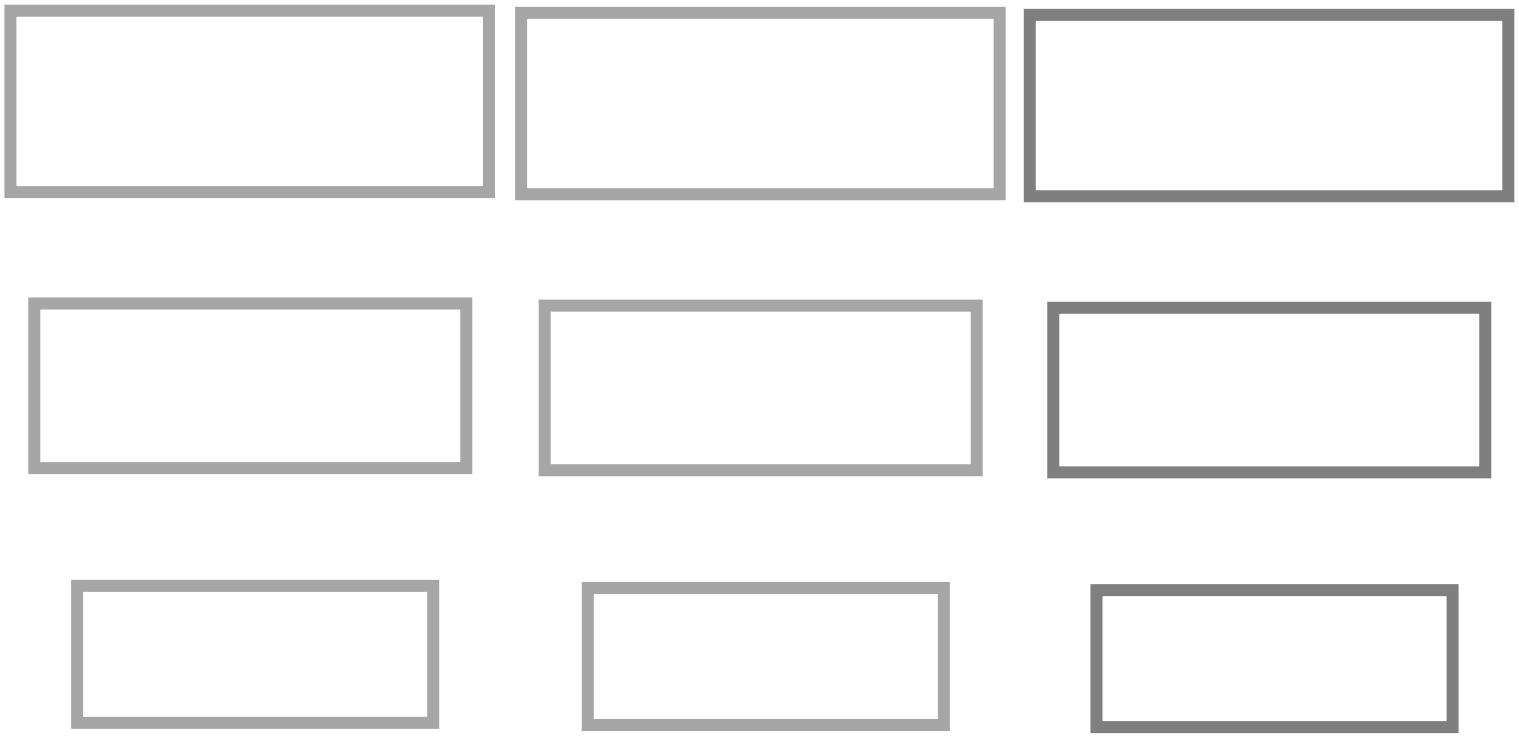

مرر قلمك على حدود الشكل ؟

إعداد و تصميم : @anshitha_17

لون الشكل الذي أمامك ؟

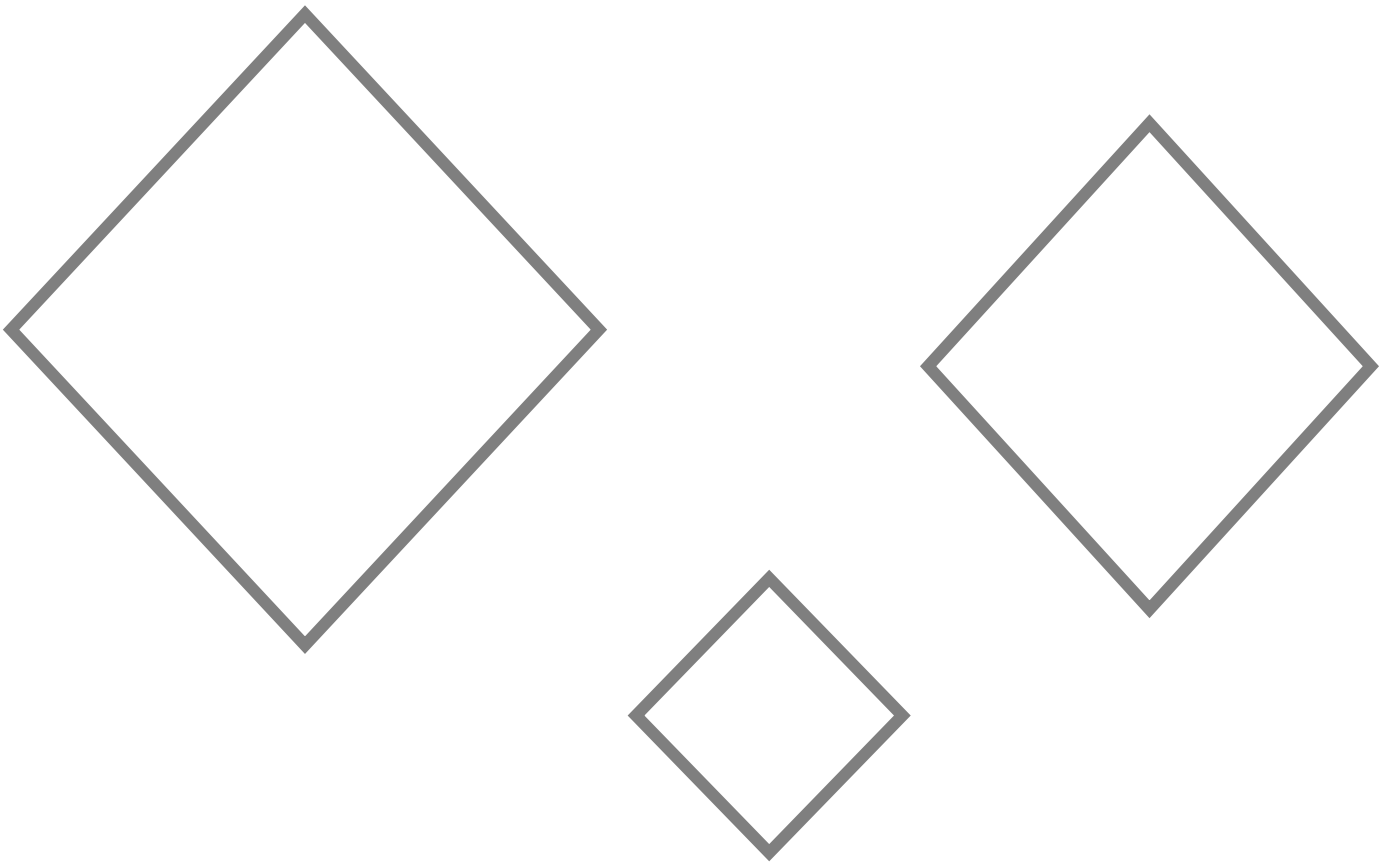

ضع علامة (✓) على شكل المعين

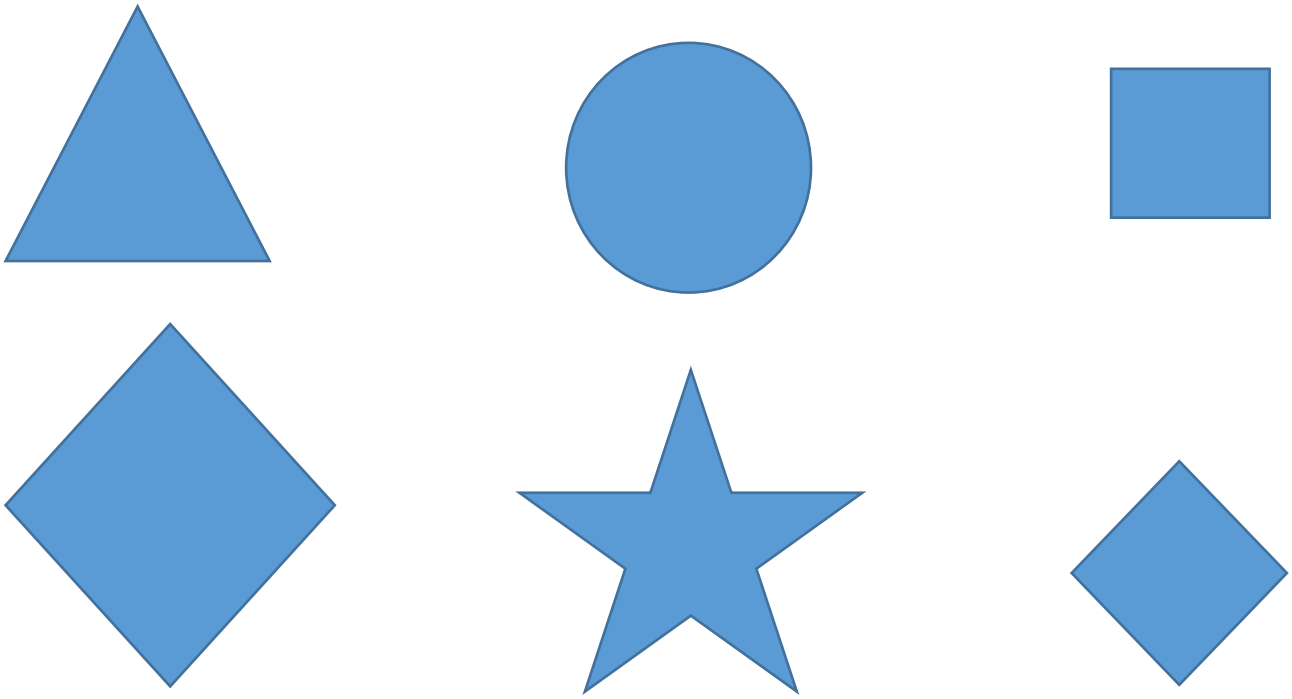

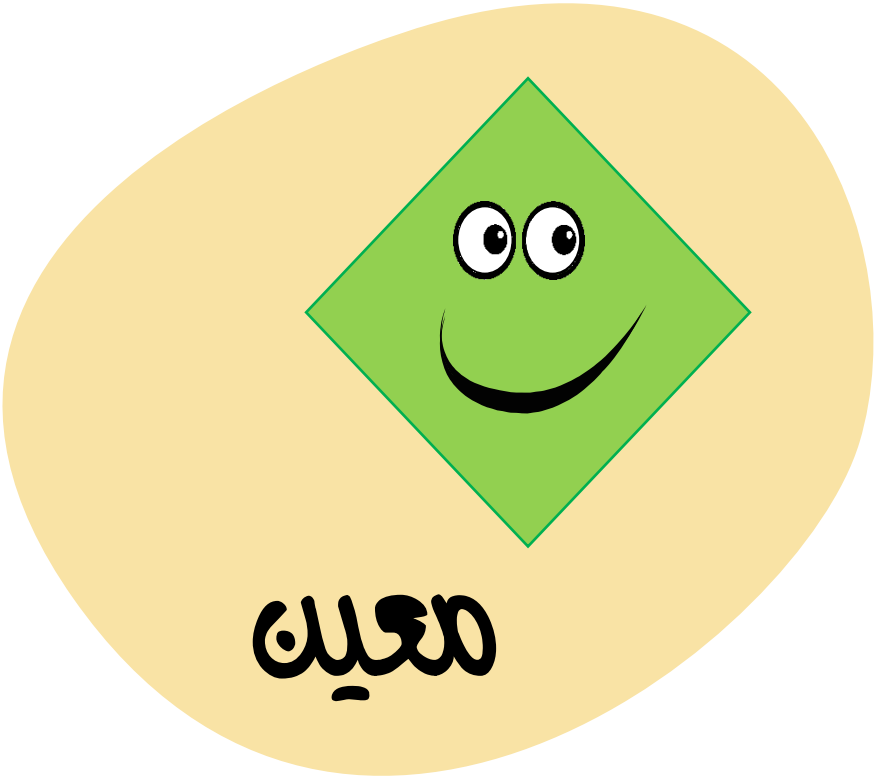

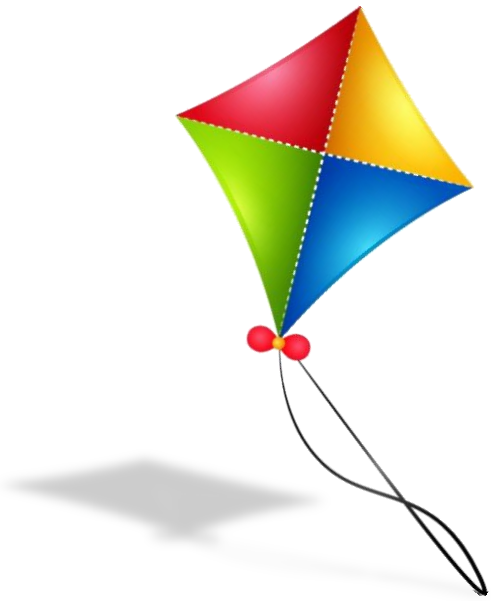

مرر قلمك على حدود الشكل ؟

إعداد و تصميم : @anshitha_17

مراجعة

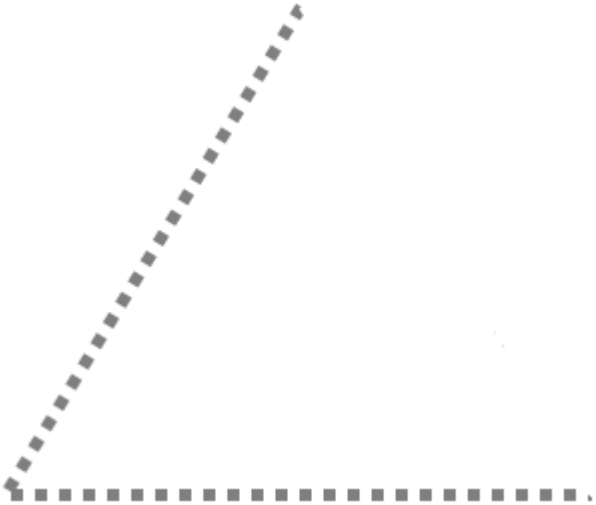

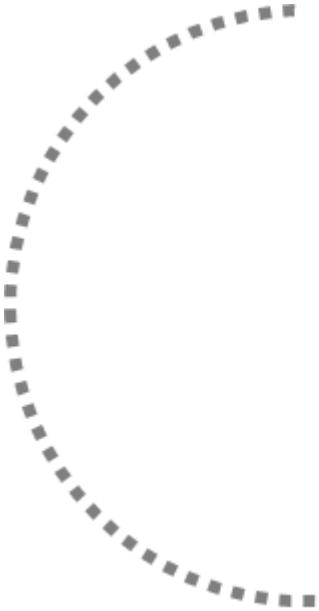

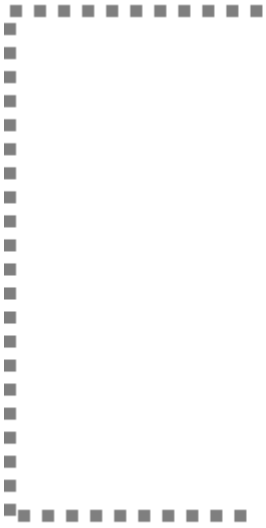

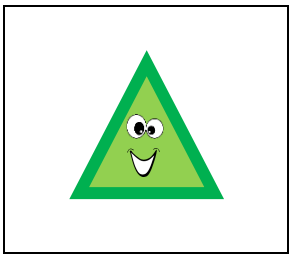

اكمل الشكل الناقص

إعداد و تصميم : @anshitha_17

جمعة

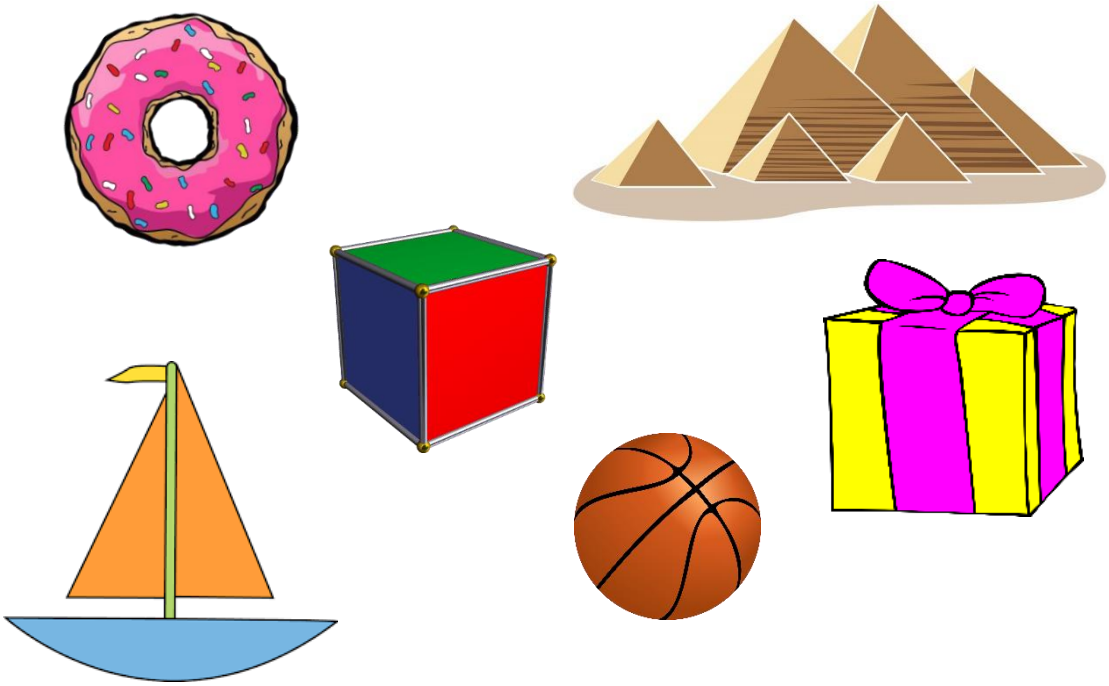

ما الذي يمثل الشكل في المربع من

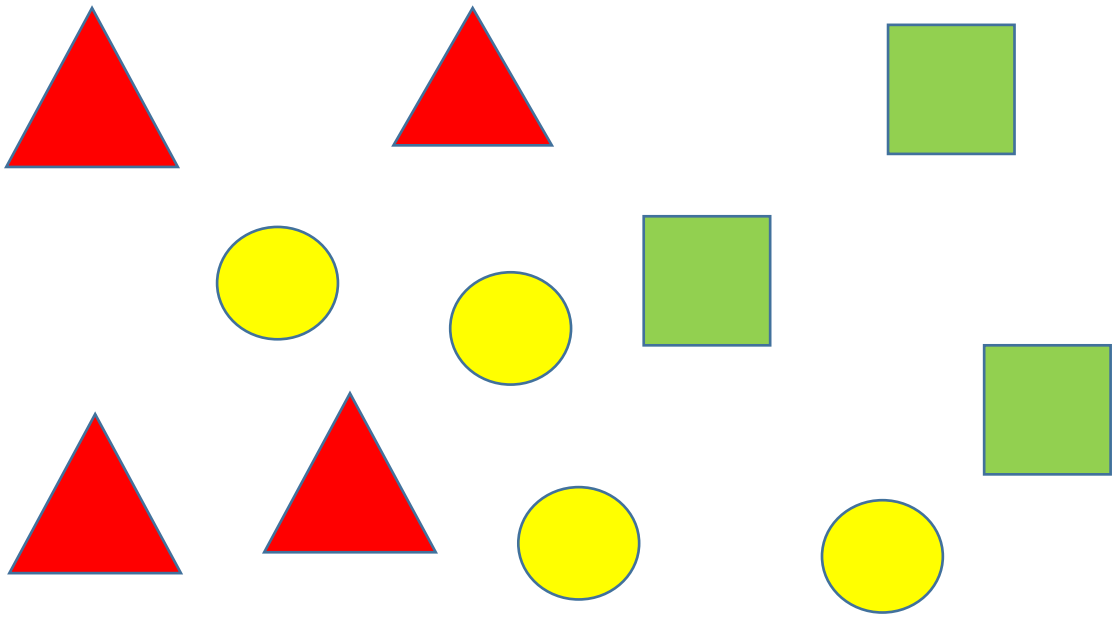

كون مجموعات متحدة الشكل ؟

إعداد و تصميم : @anshitha_17

لون الشكل الذي أمامك ؟

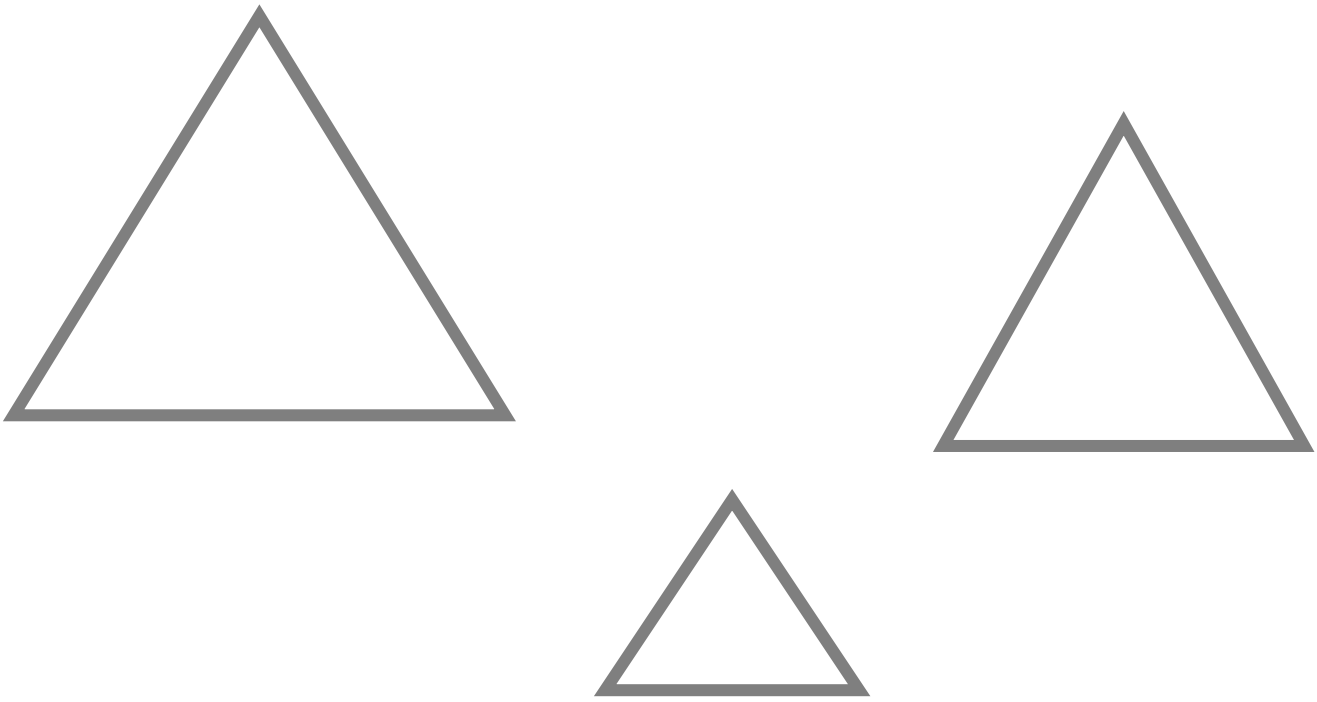

ضع علامة (✓) على شكل المثلث

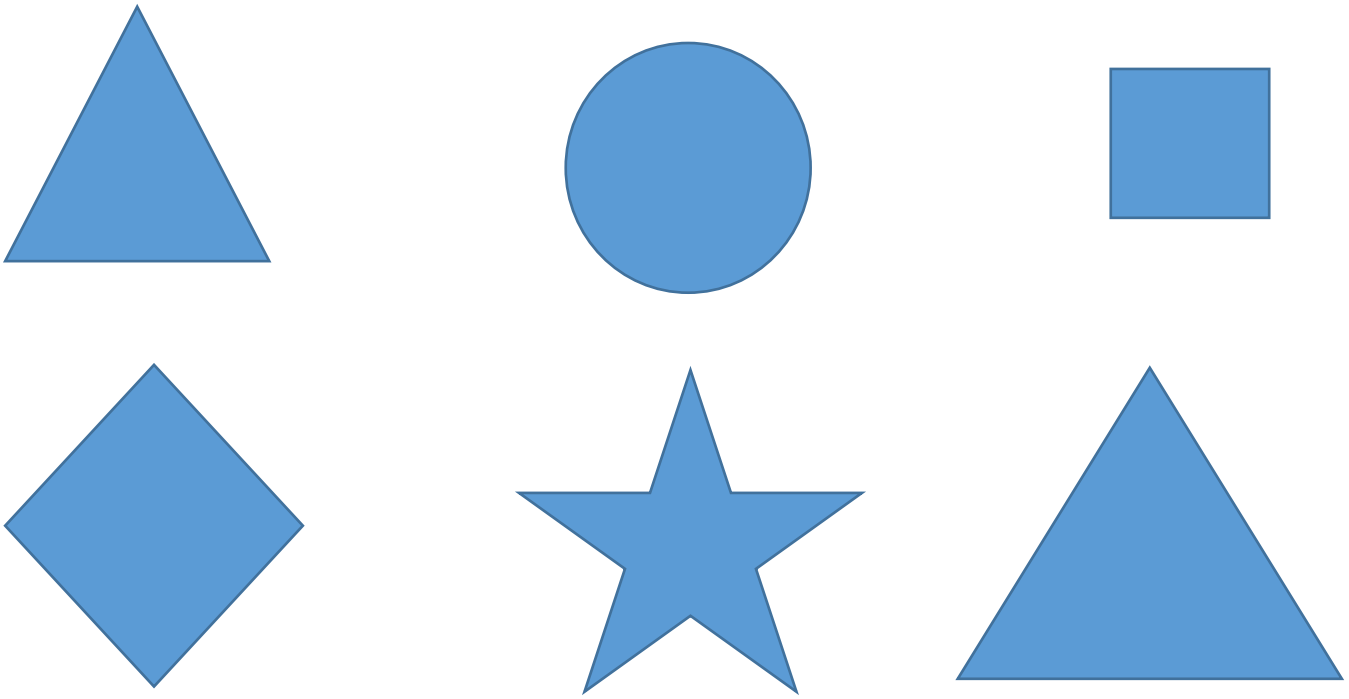

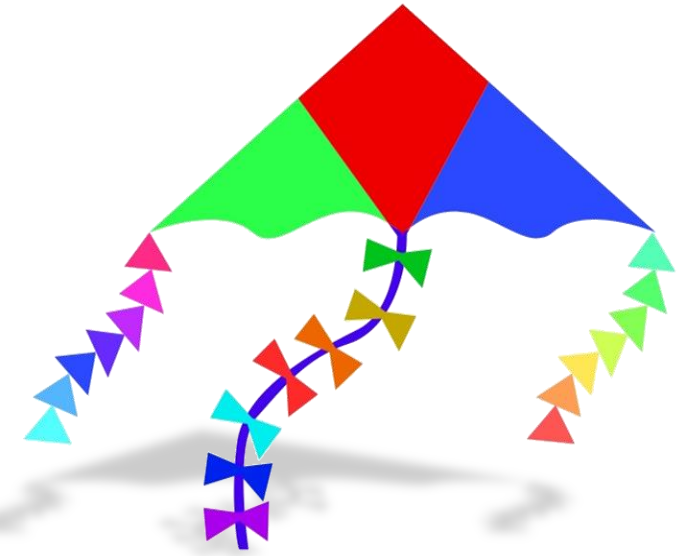

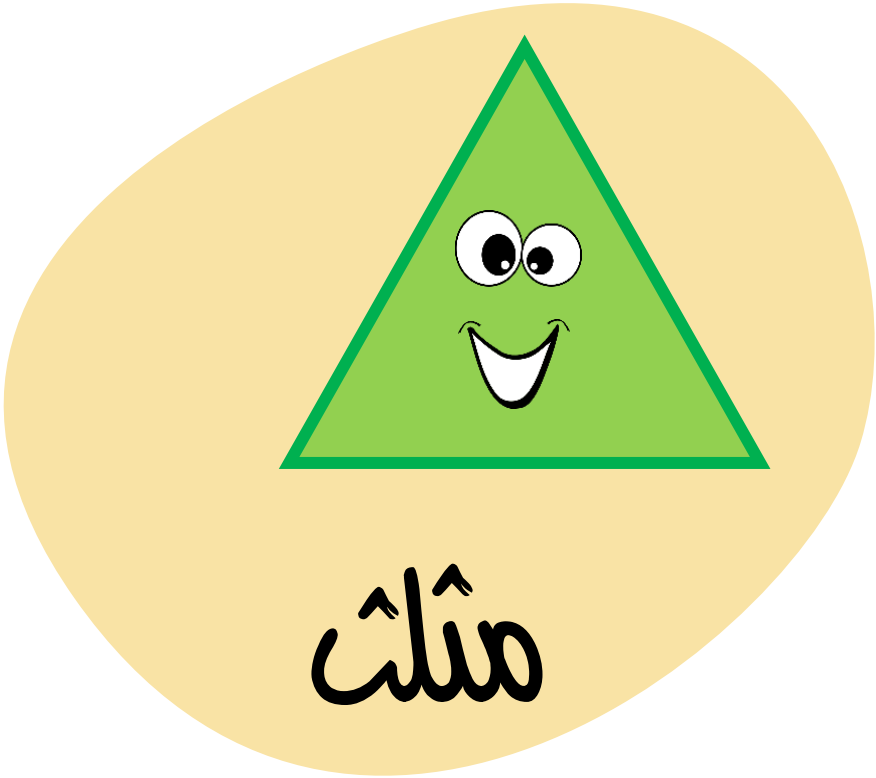

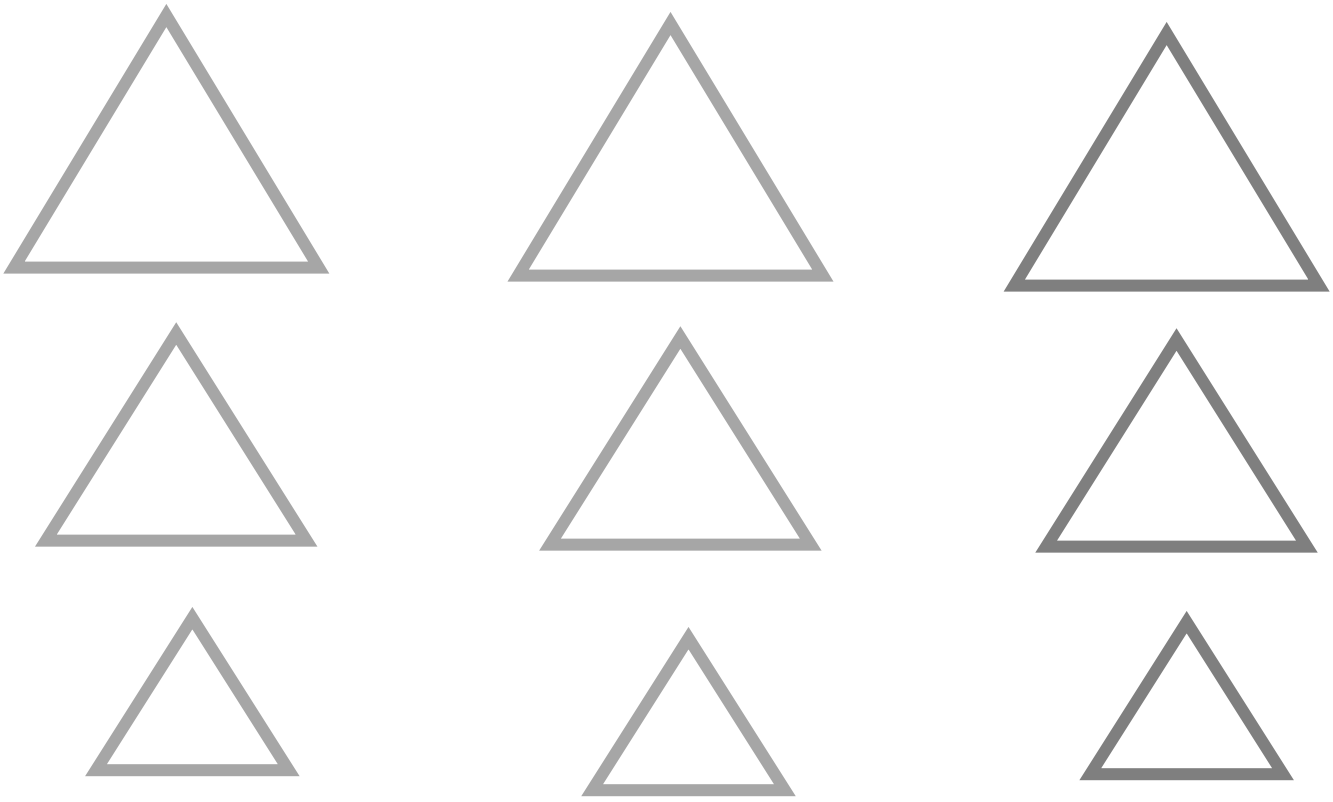

مرر قلمك على حدود الشكل ؟

لون الشكل الذي أمامك ؟

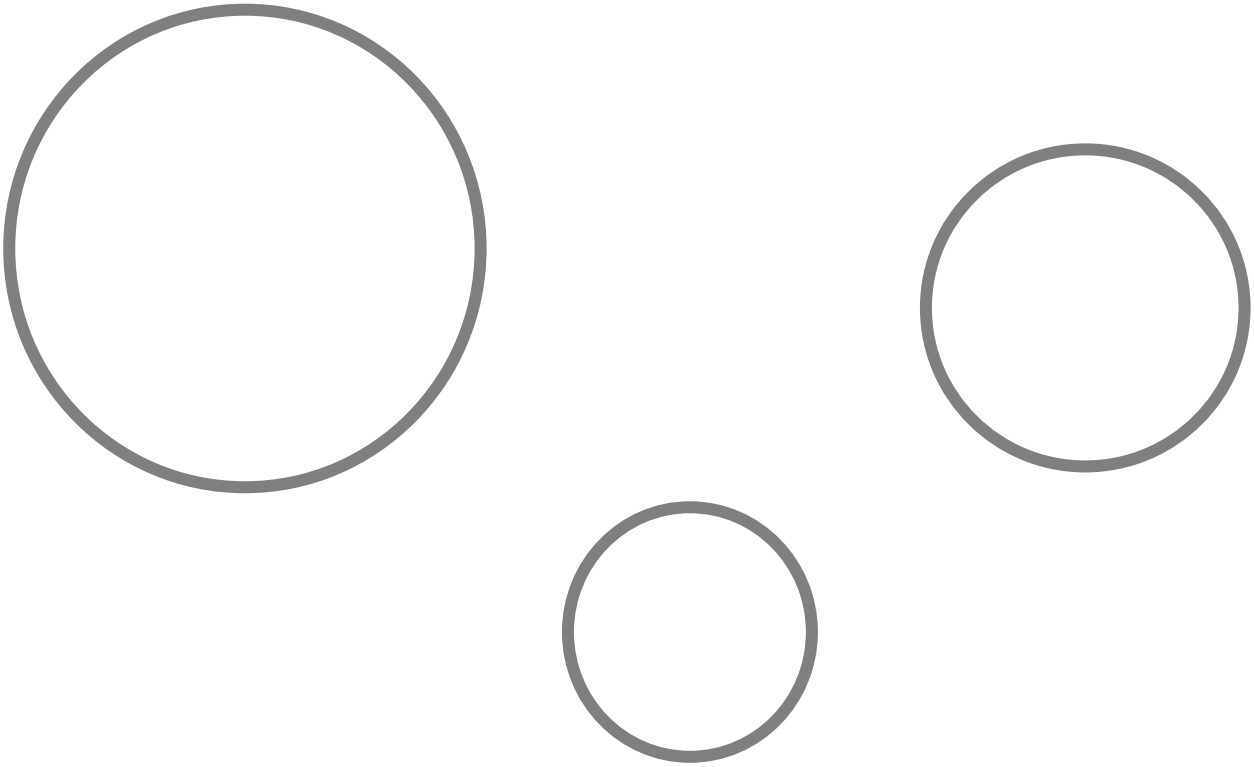

ضع علامة (✓) على شكل الدائرة

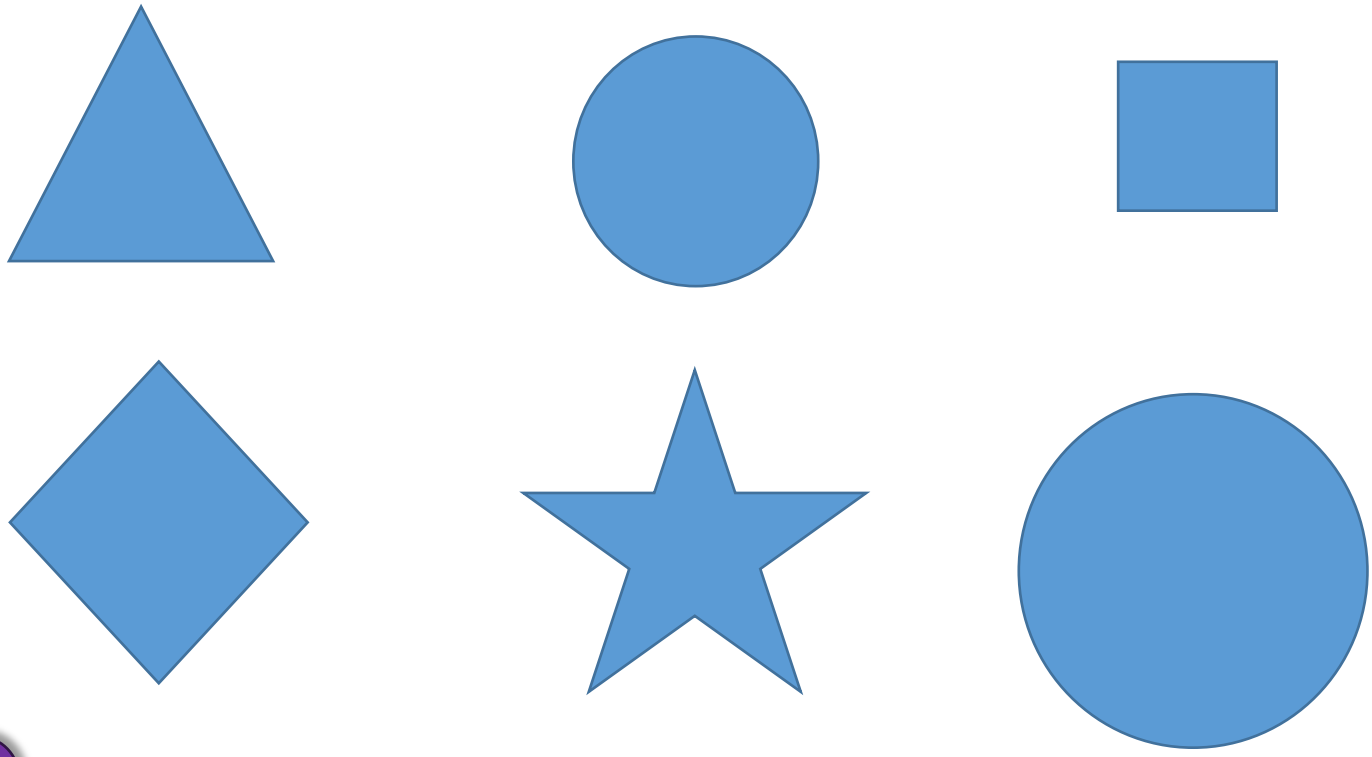

إعداد و تصميم : @anshitha_17

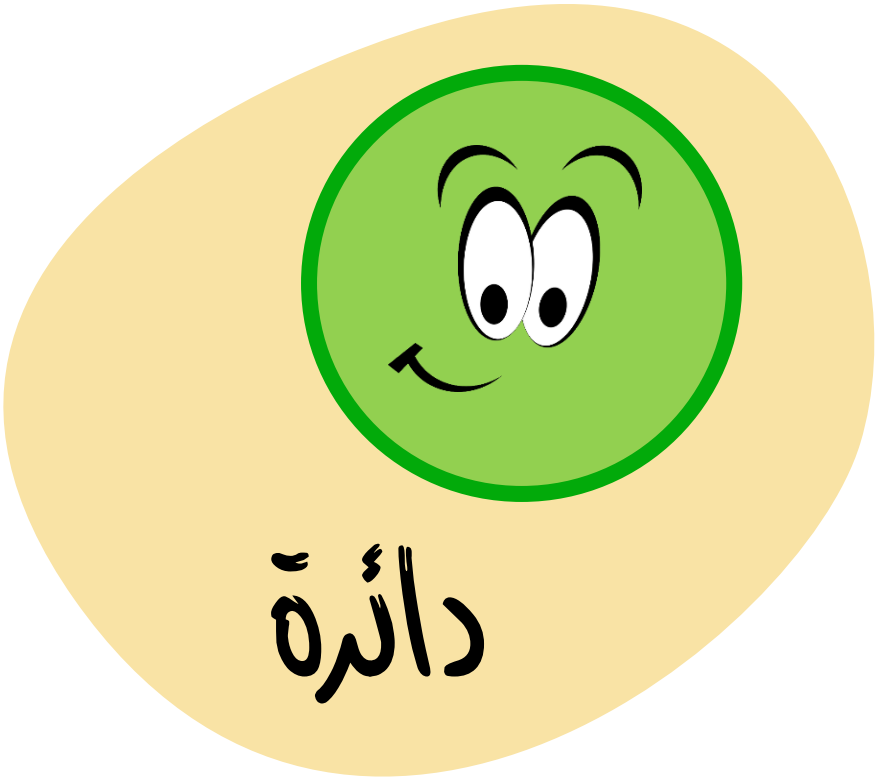

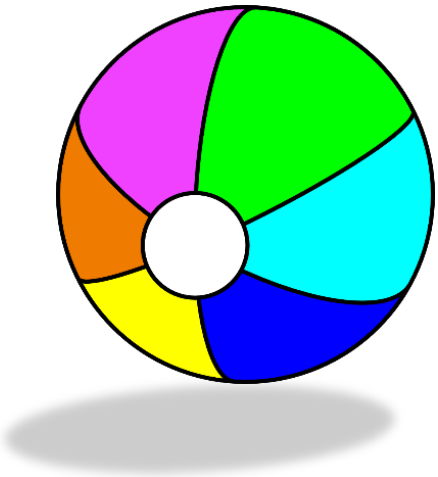

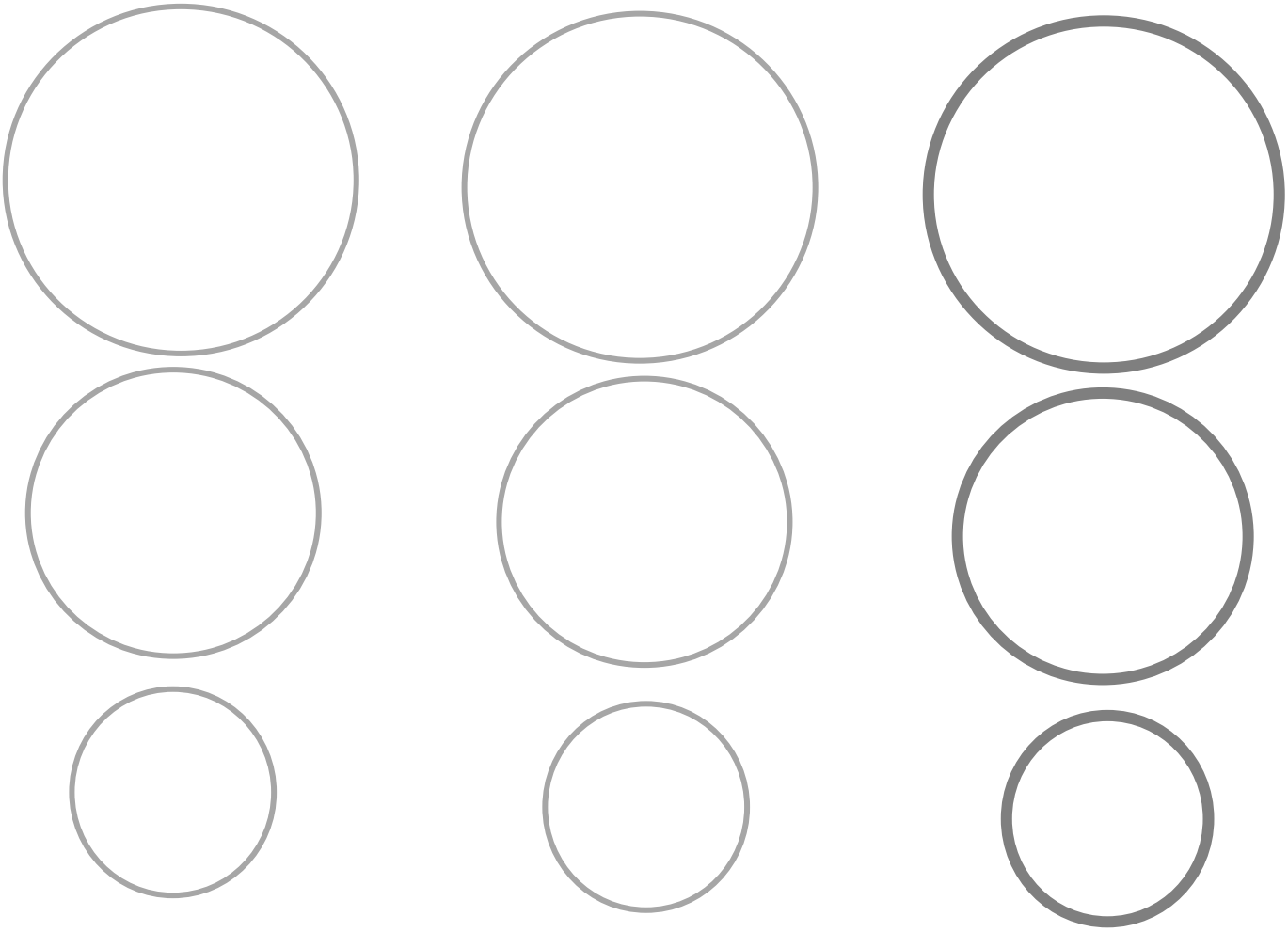

مرر قلمك على حدود الشكل ؟

إعداد و تصميم : @anshitha_17

لون الشكل الذي أمامك ؟

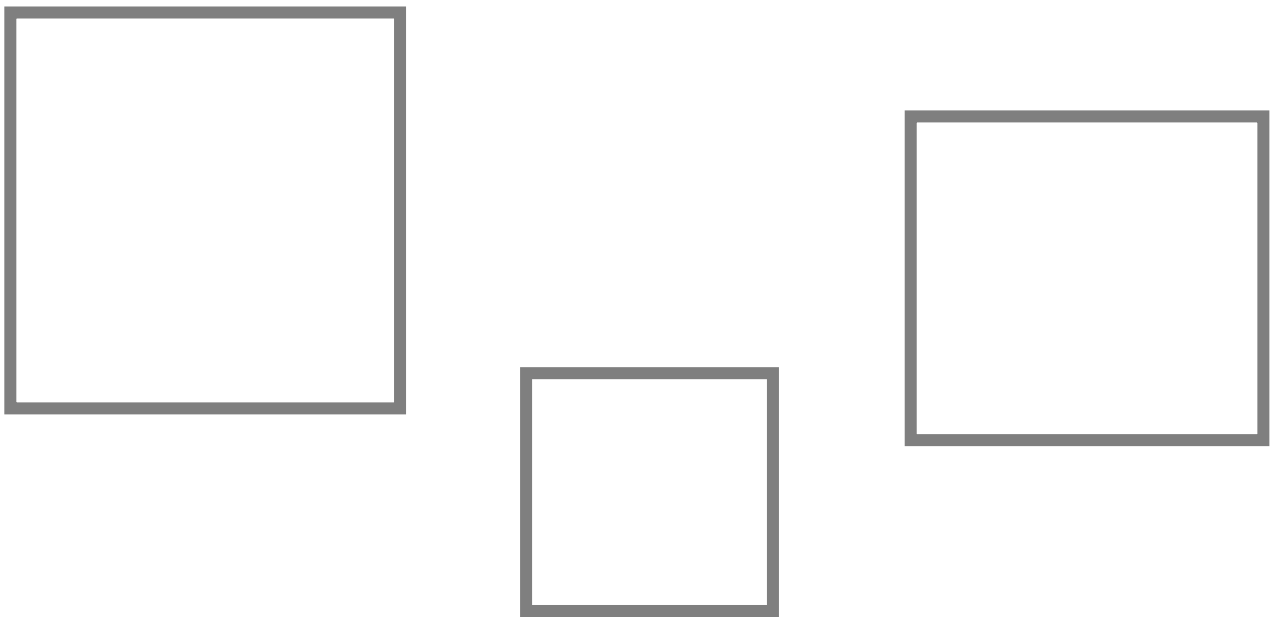

ضع علامة (✓) على شكل المربع

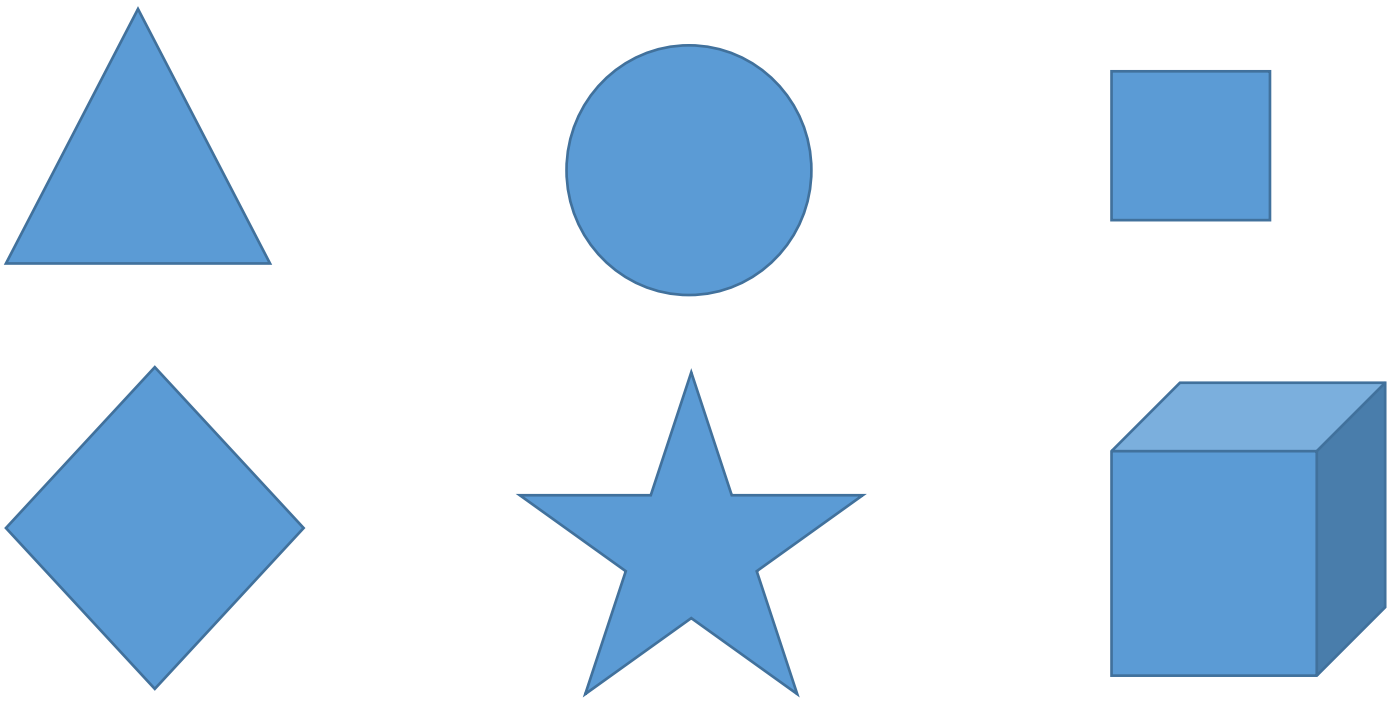

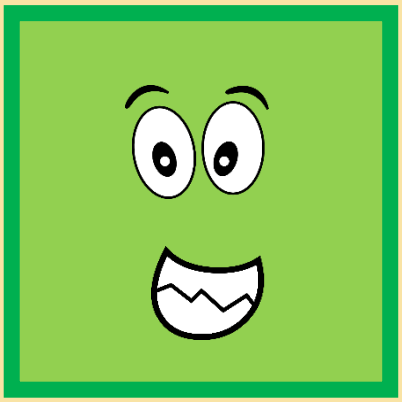

مربع

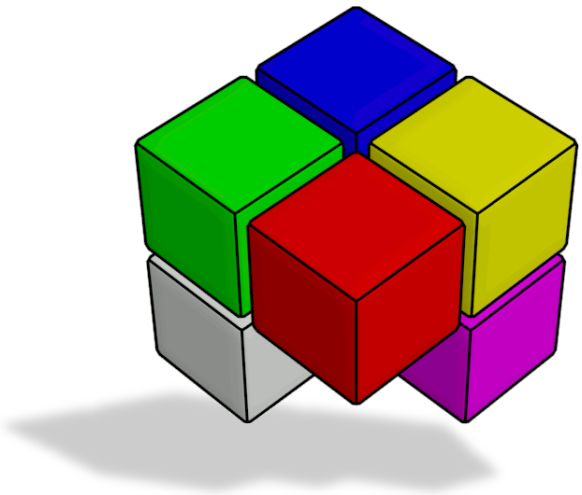

مرر قلمك على حدود الشكل ؟

إعداد و تصميم : @anshitha_17

اسمي

.....

.....

❖ يتوقع في نهاية الأنشطة :

- يتعلم الطفل أسماء الأشكال .
- يكتسب مهارة التصنيف .
- يتقن اكمال الشكل الناقص لكل شكل .

الأشكال الهندسية

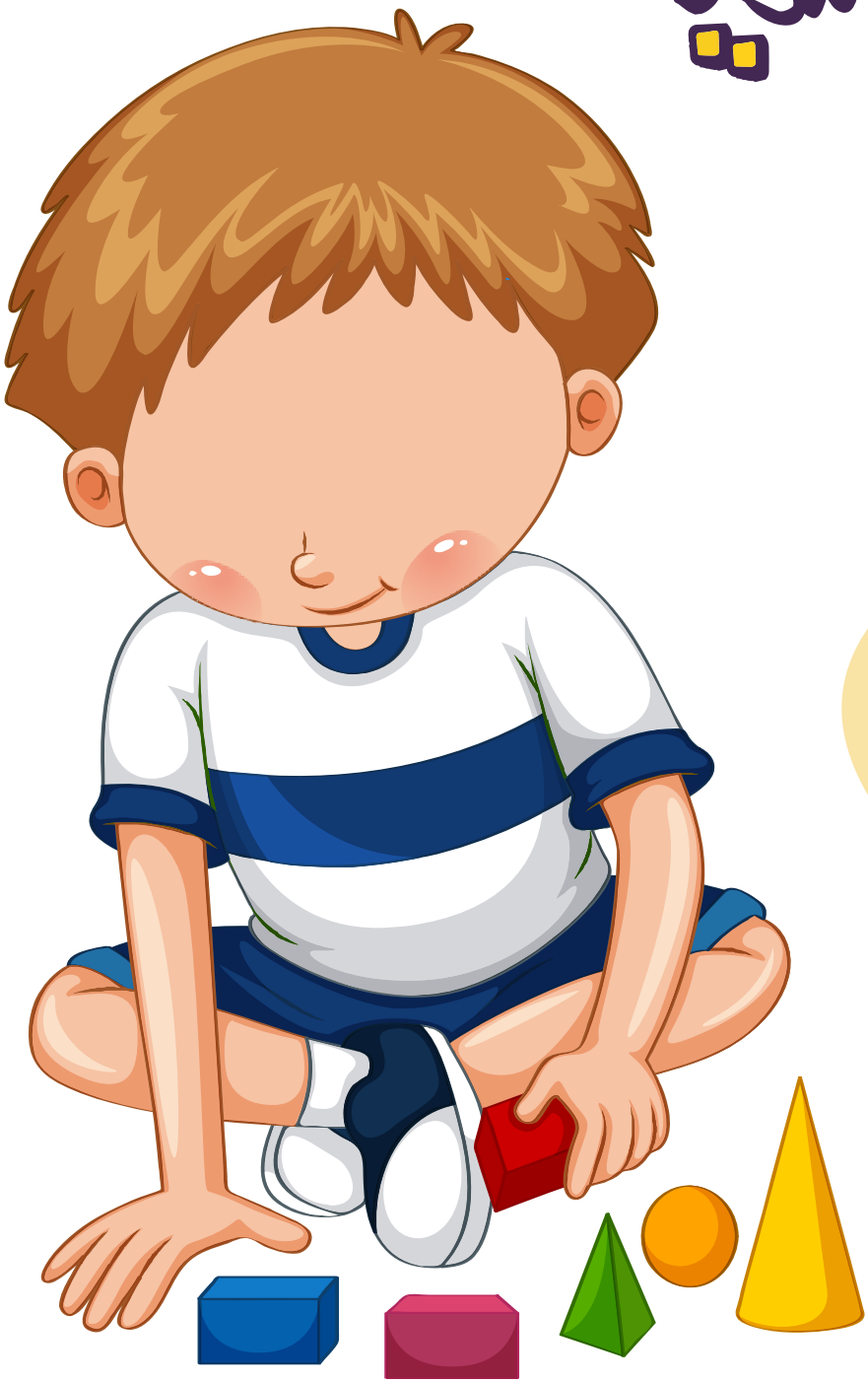

إعداد و تصميم :

anshitha