وزارة التربية
الادارة العامة لمنطقة العاصمة التعليمية
مدرسة عين جالوت الابتدائية للبنات

الأنشطة الاصفية لمادة الرياضيات

للصف الأول

الفصل الدراسى الأول

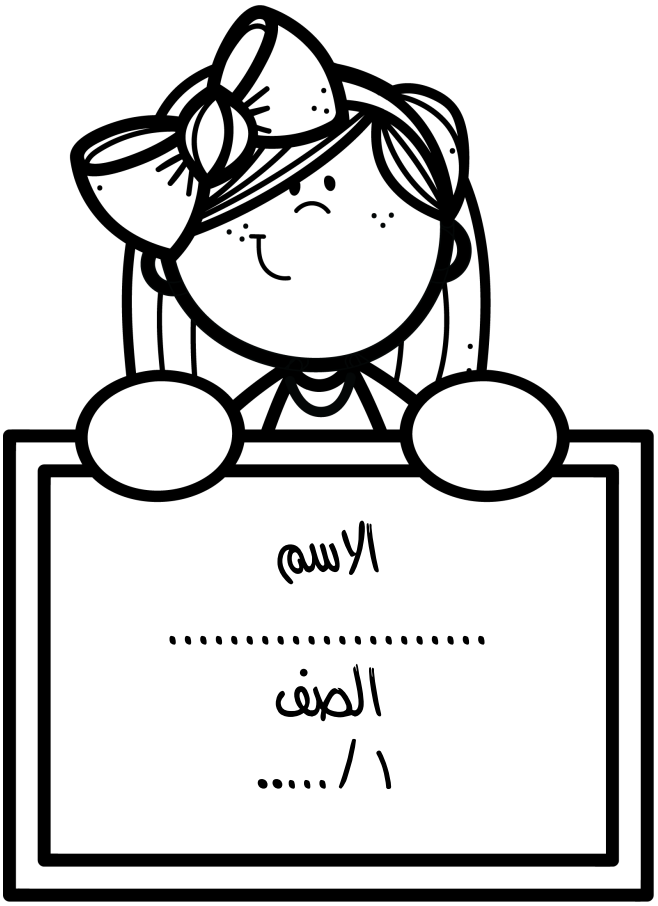

اعداد المعلمة : نوره الرشود

رئيسة القسم شيمه المطيري	الموجهة الفنية هند المطيري	مديرة المدرسة سوسن مدوه

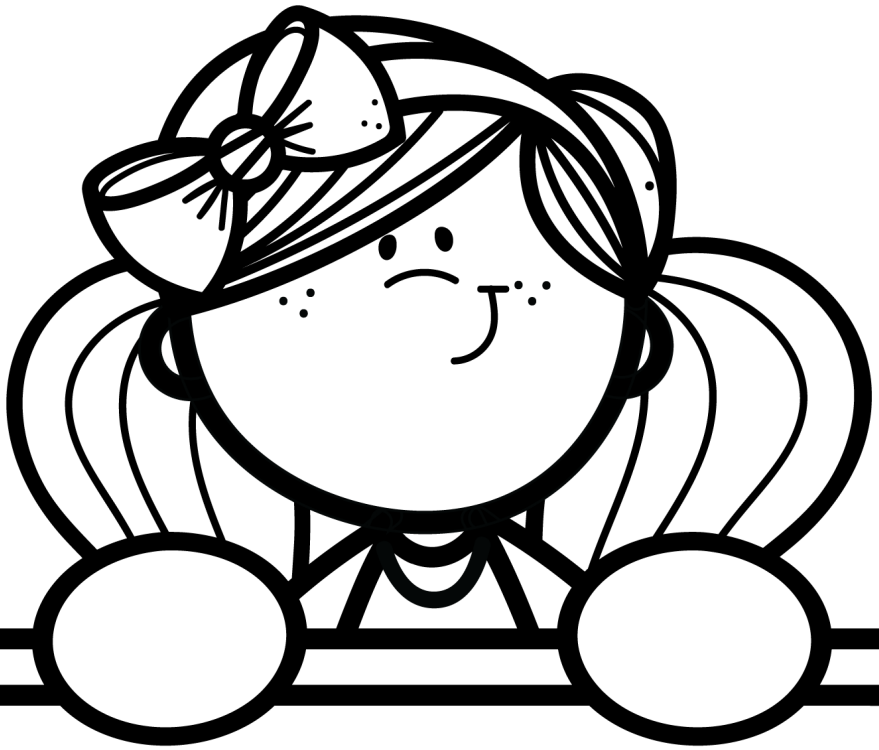

الوحدة الأولى

مدخل الى المفاهيم الرياضية

العلاقات المكانية (فوق - تحت) (أعلى - أسفل)

١-

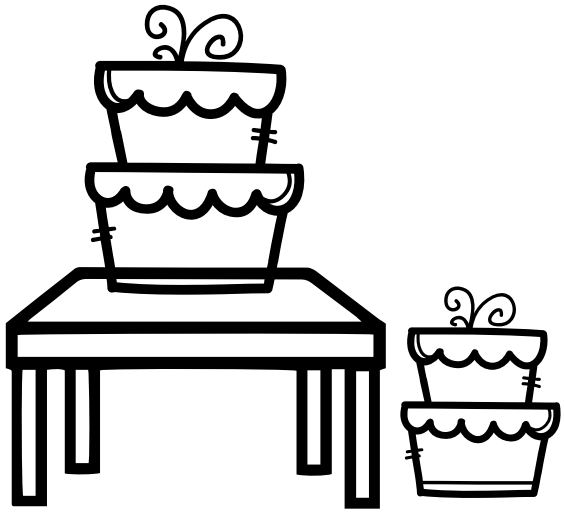

لون التي تقع فوق :

٢-

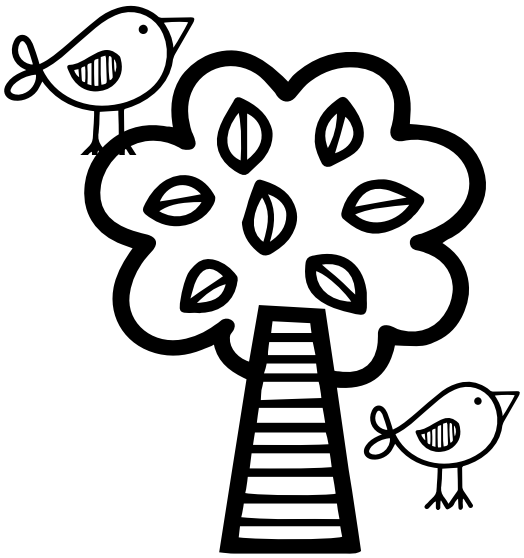

لون التي يقع فوق :

٣-

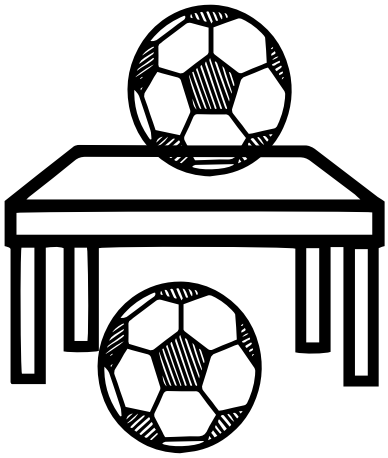

لون التي تقع تحت :

٤-

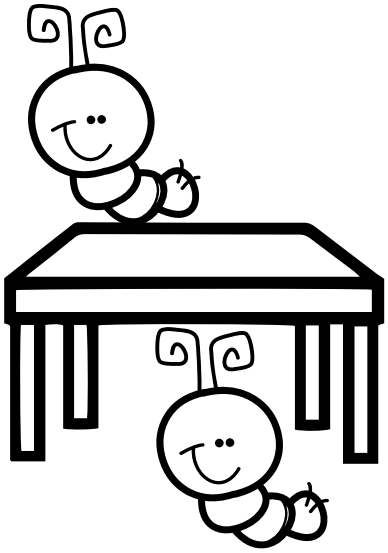

لون التي تقع تحت :

اعداد المعلمة : نوره الرشود

العلاقات المكانية (أمام - خلف)

١ - لون 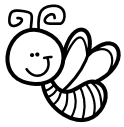 التي تقع في الأمام :

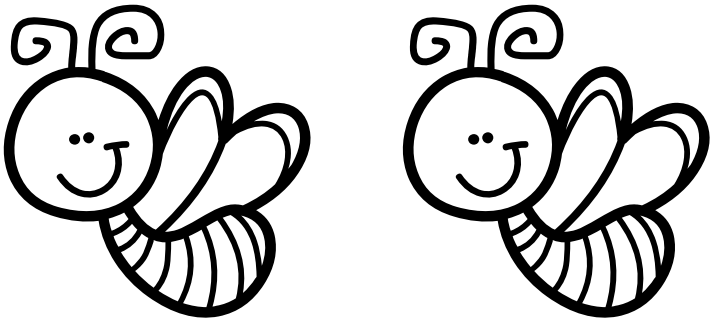

٢ - لون 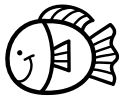 التي تقع في الخلف :

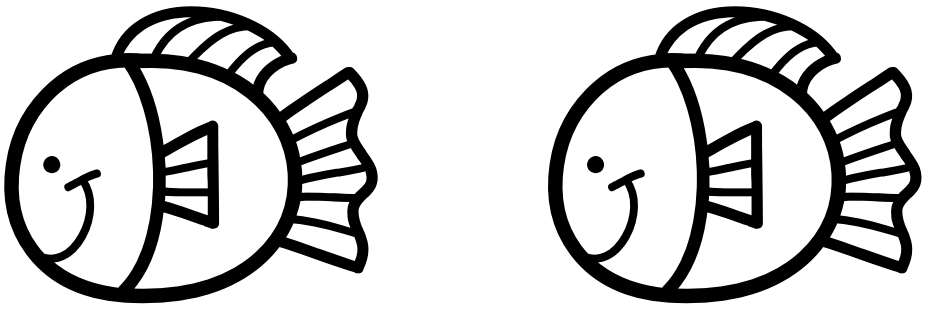

٣ - لون 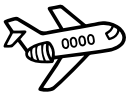 التي تقع في الأمام :

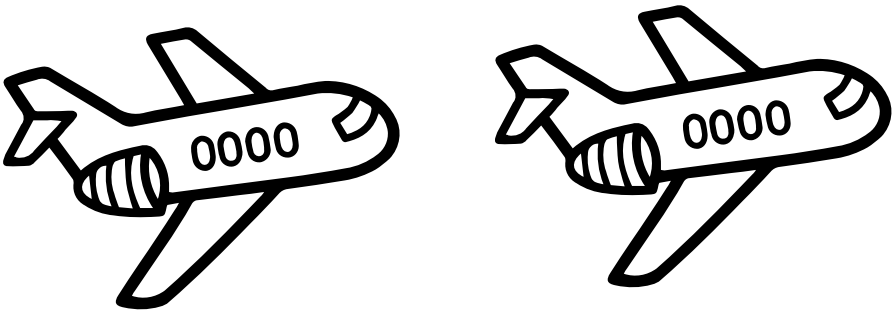

اعداد المعلمة : نوره الرشود

العلاقات المكانية (يمين - يسار)

١ -

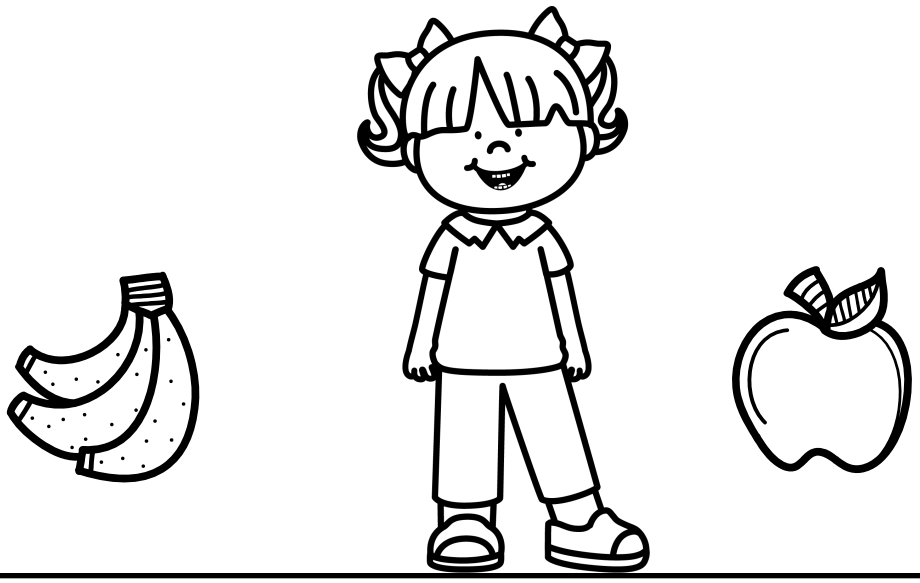

لون الشيء الذي يقع يمين البنت :

٢ - ارسم شجرة يسار البيت و ارسم قطة يمين البيت :

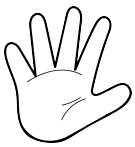

يسار

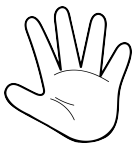

يمين

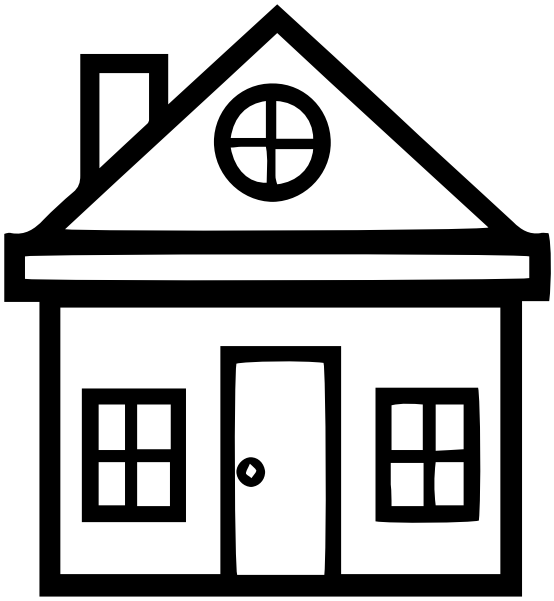

اعداد المعلمة : نوره الرشود

العلاقات المكانية (داخل - خارج - بين)

١ - لون 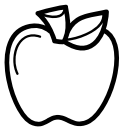 التي تقع داخل السلة :

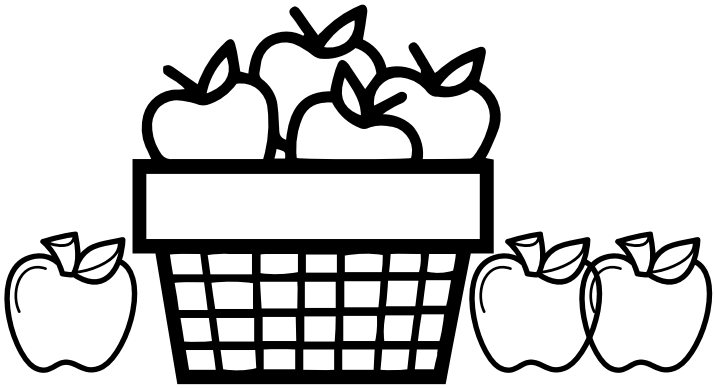

٢ -

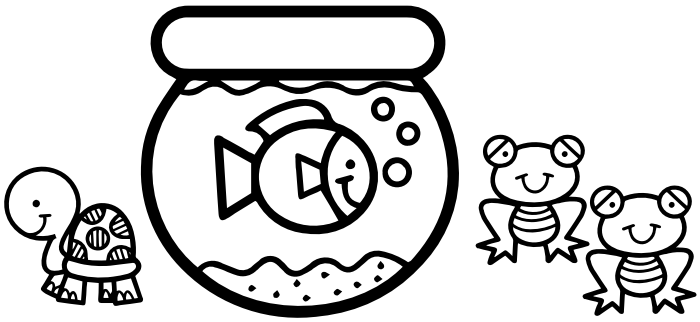

لون الأشياء التي تقع خارج الحوض :

٣ -

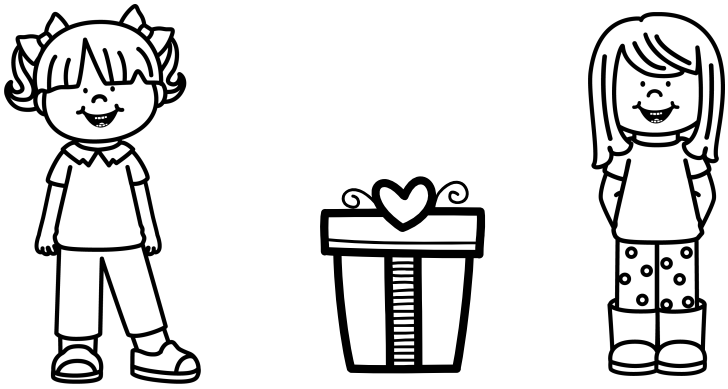

لون الشيء الذي يقع بين البنتين :

اعداد المعلمة : نوره الرشود

صغير - كبير

١ -

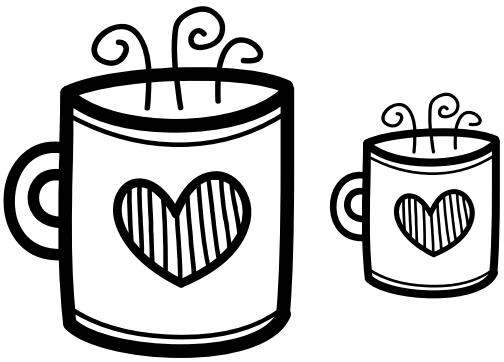

لون الكبير :

٢ -

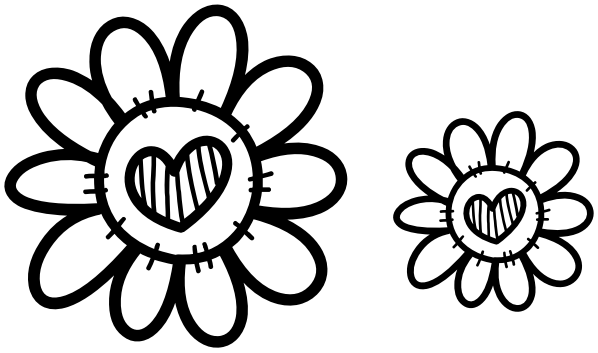

لون الصغيرة :

٣ -

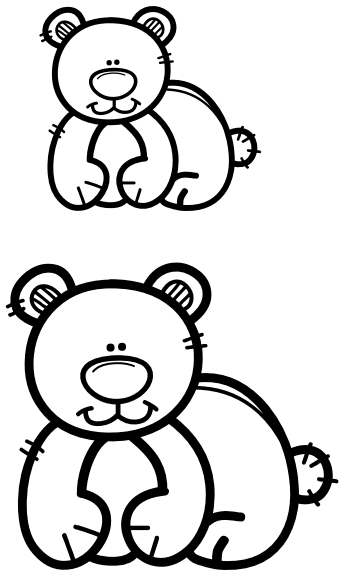

صل الشيء بالكلمة المناسبة :

كبير

صغير

اعداد المعلمة : نوره الرشود

التطابق

١-

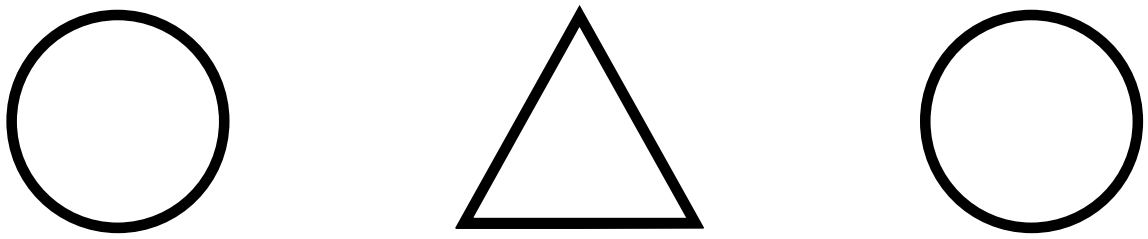

لون الشكلين المتطابقين :

٢-

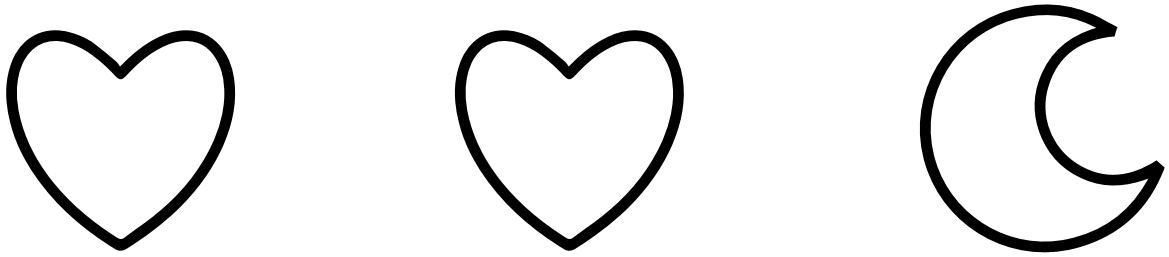

لون الشكل الذي لا يطابق :

٣-

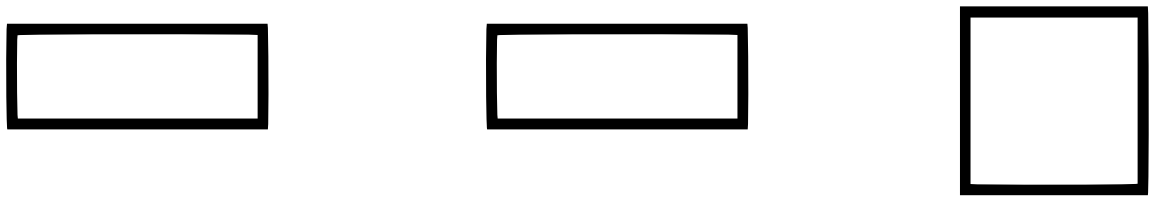

لون الشكلين المتطابقين :

اعداد المعلمة : نوره الرشود

التصنيف وفق خاصية واحدة

١-

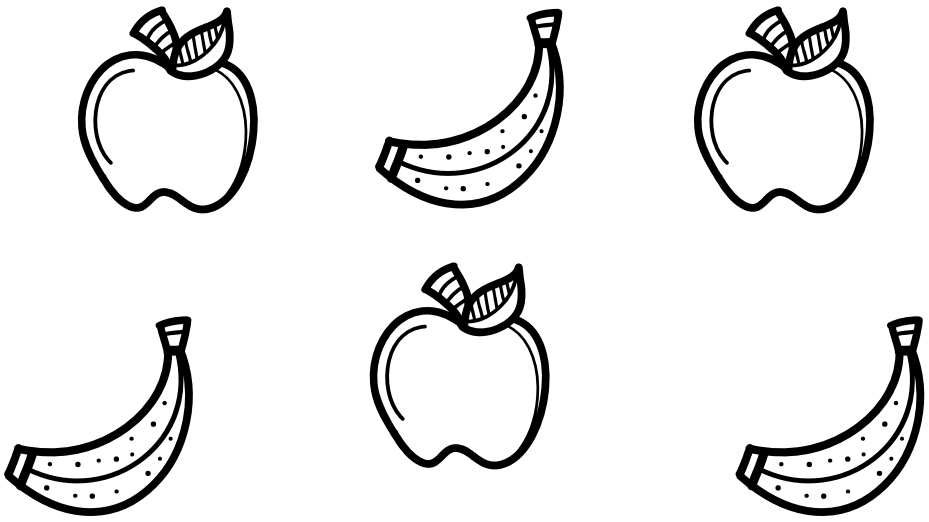

حوط التفاح :

٢-

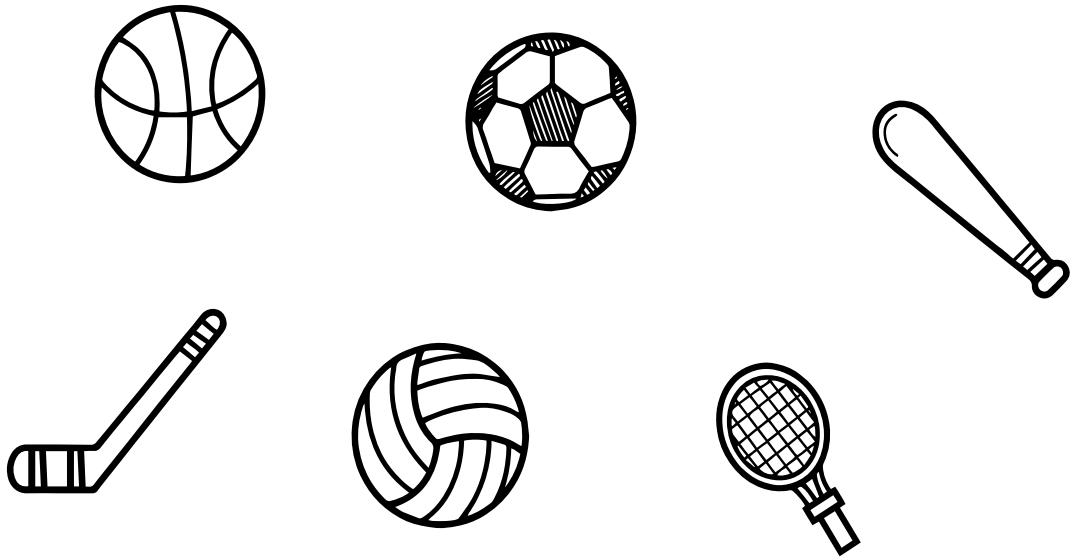

حوط الكرات :

اعداد المعلمة : نوره الرشود

التصنيف وفق خاصيتين

١-

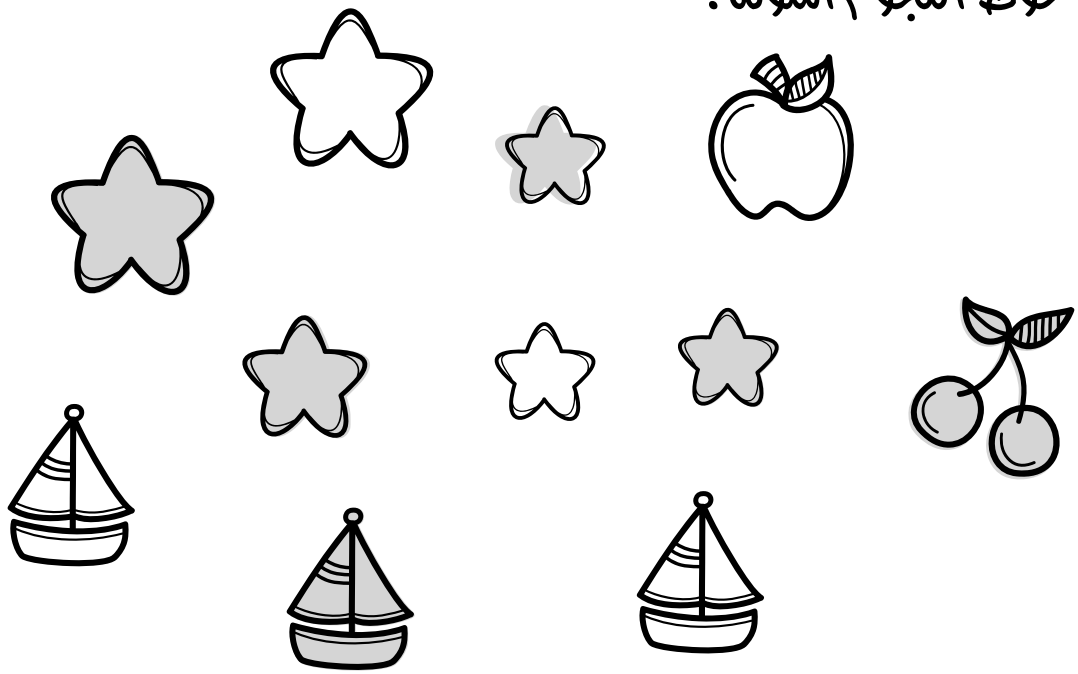

حوط النجوم الملونة :

٢-

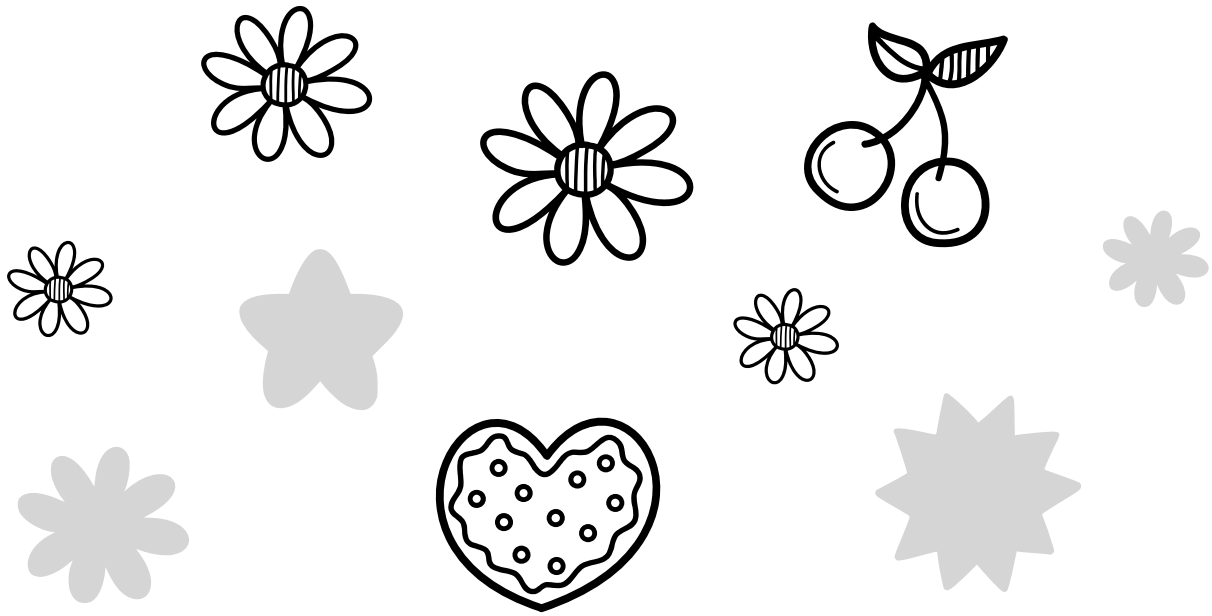

حوط الورود الغير ملونة :

اعداد المعلمة : نوره الرشود

الأنماط

١- لون ال 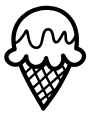 باستخدام لونين فقط لتكون نمط :

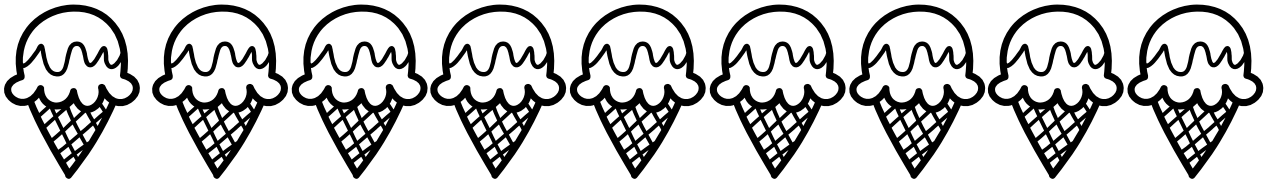

٢- لون ال 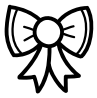 باستخدام لونين فقط لتكون نمط :

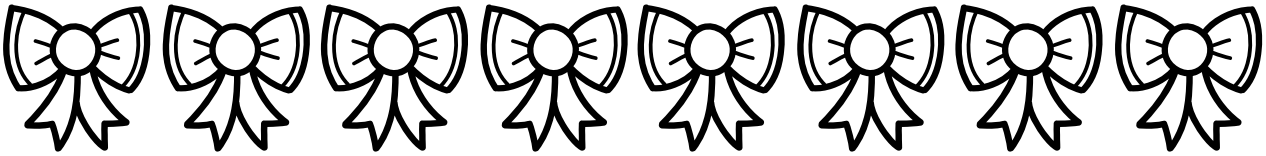

٢- حوط ما يأتي تالياً لإكمال النمط :

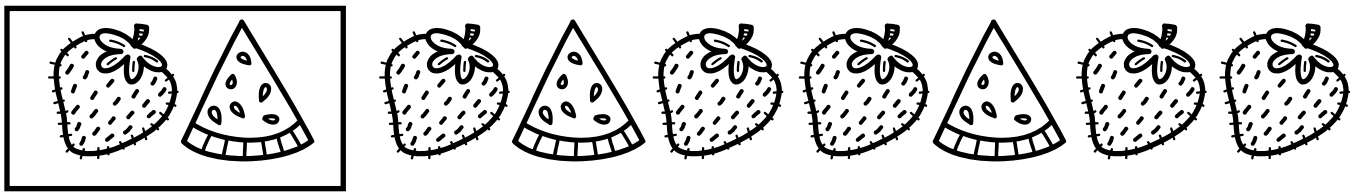

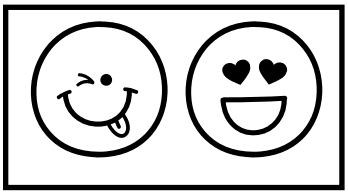

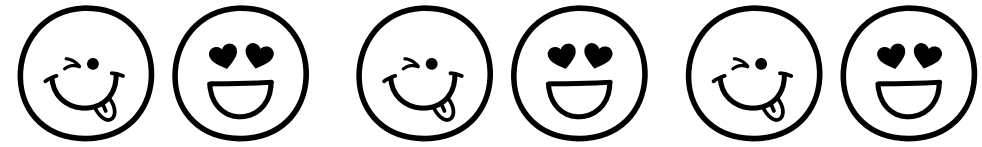

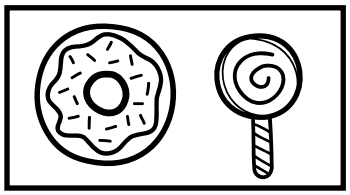

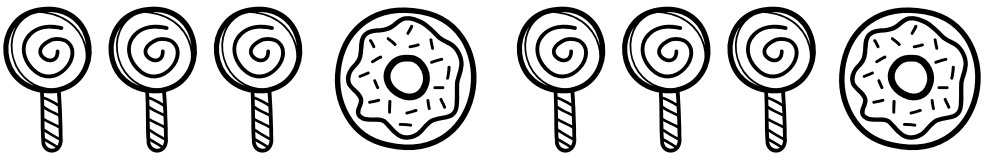

اعداد المعلمة : نوره الرشود

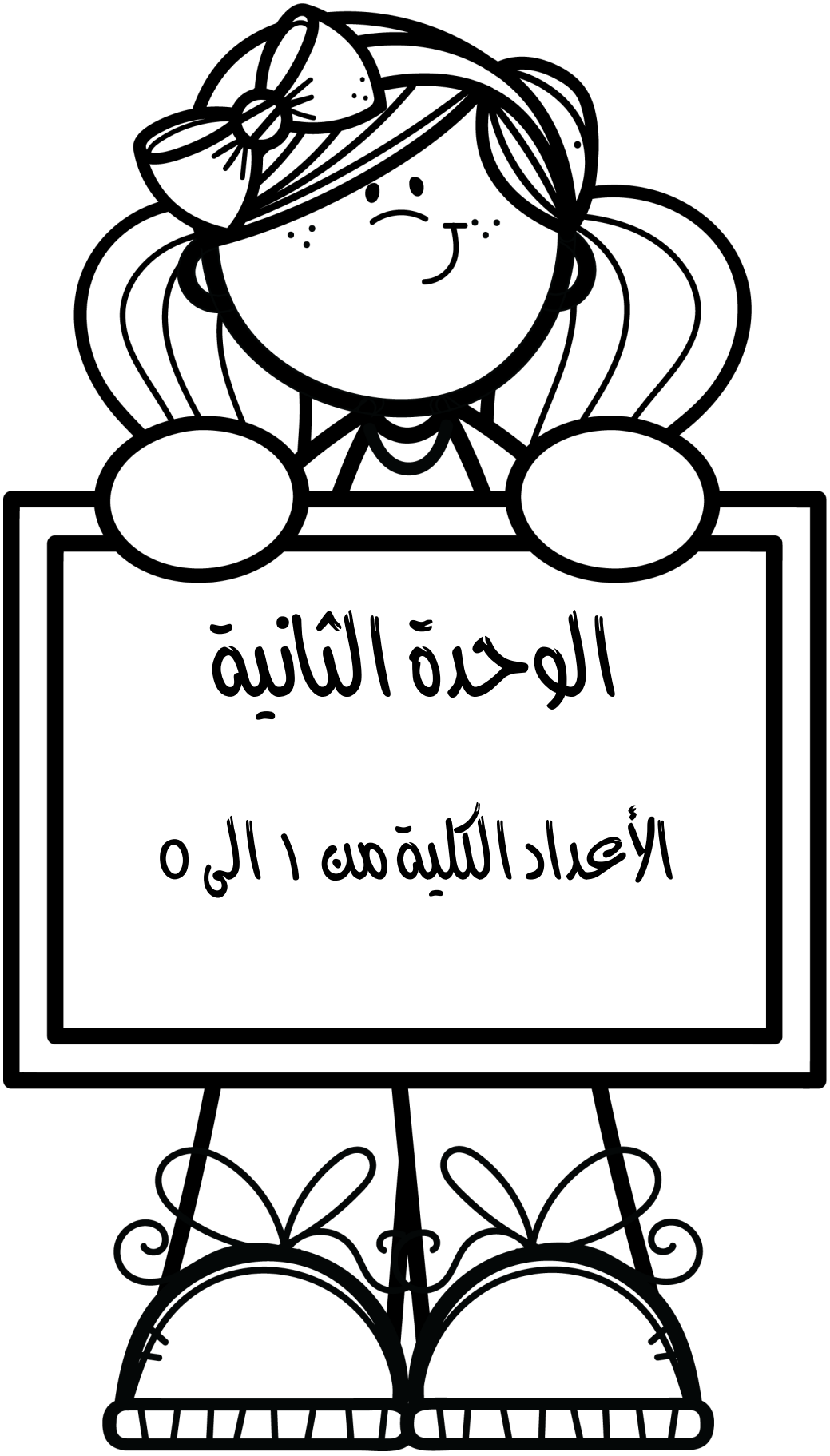

الوحدة الثانية

الأعداد الكلية من ١ الى ٥

أكثر أو أقل

ضع علامة ✓ تحت المجموعة الأكثر

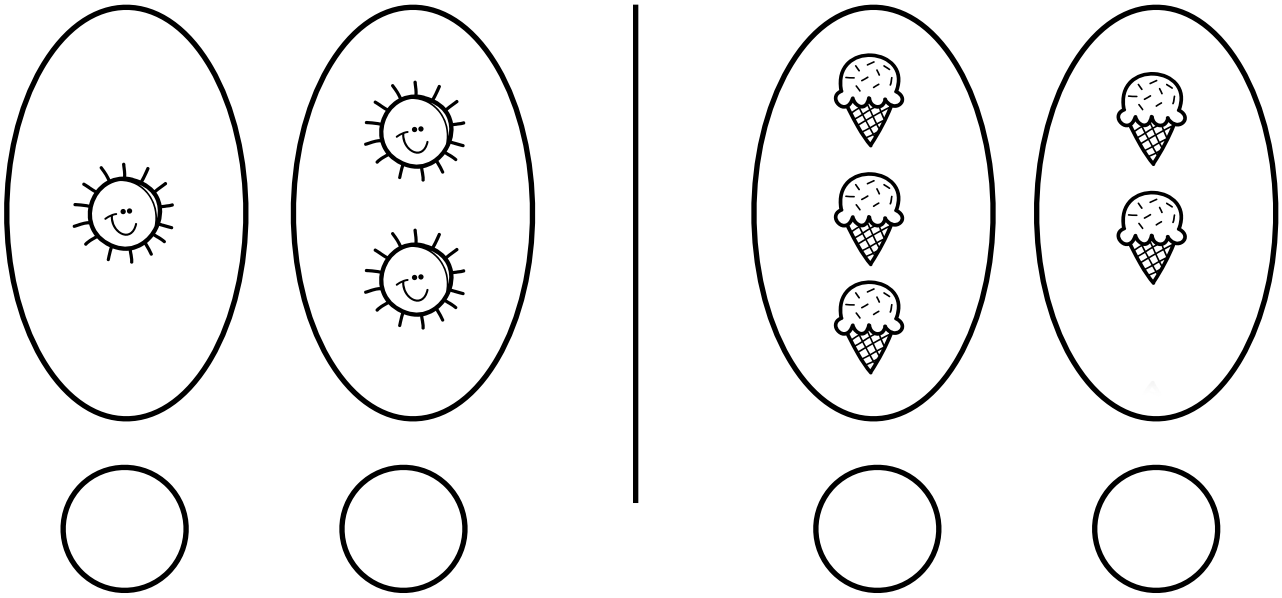

ضع علامة ✓ تحت المجموعة الأقل

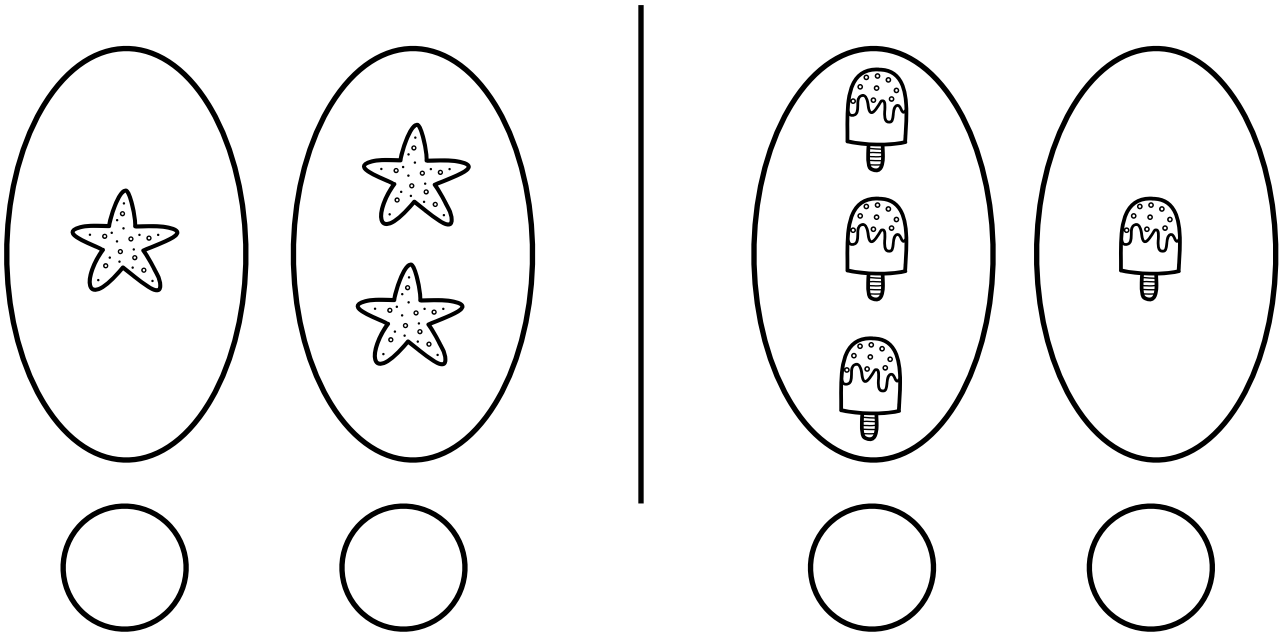

اعداد المعلمة : نوره الرشود

العدد ١

لوّن

١

امش على النقط

١ ١ ١ ١ ١

اكتب

١			
١			

ابحث عني

٧	٩	١	٣
١	١	٤	١
٦	١	٢	٥

لون ١

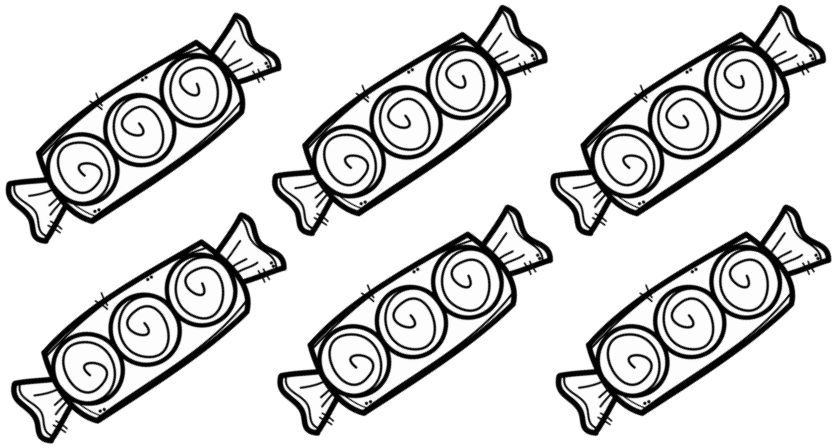

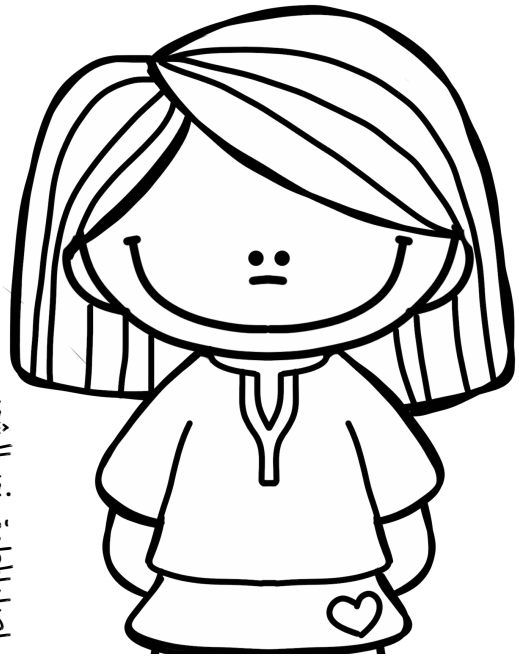

اعداد المعلمة : نوره الرشود

العدد ٢

لوّن

٢

امش على النقط

٢ ٢ ٢ ٢

اكتب

٢			
٢			

ابحث عني

٣	٢	٢	٧
٢	٤	١	٢
٥	٢	٢	٢

لون ٢

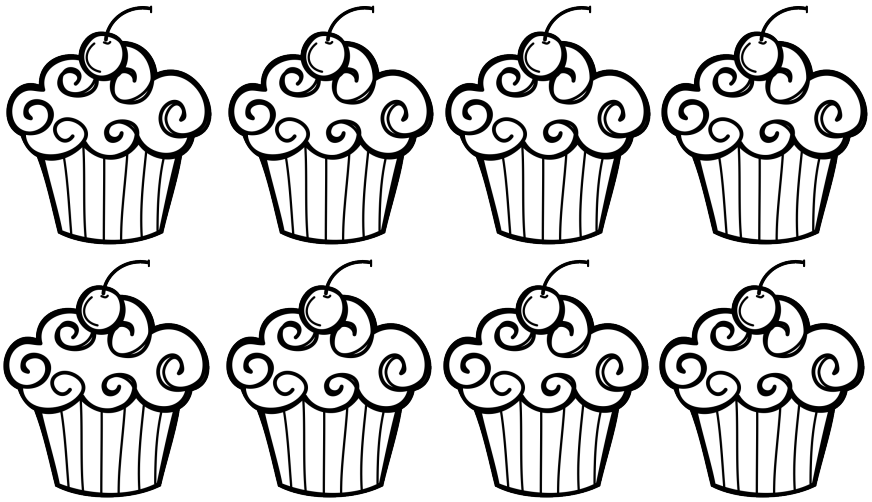

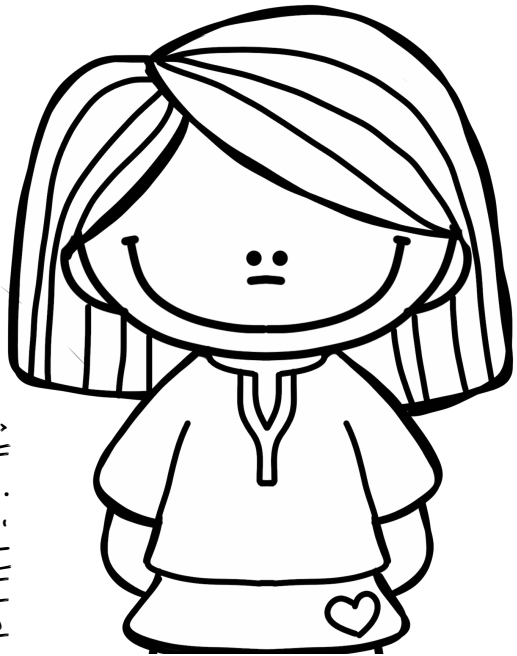

اعداد المعلمة : نوره الرشود

العدد ٢

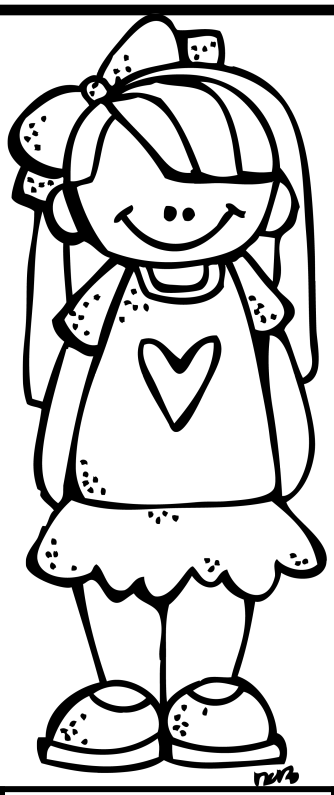

لون الصور التي تحتوي على ٢

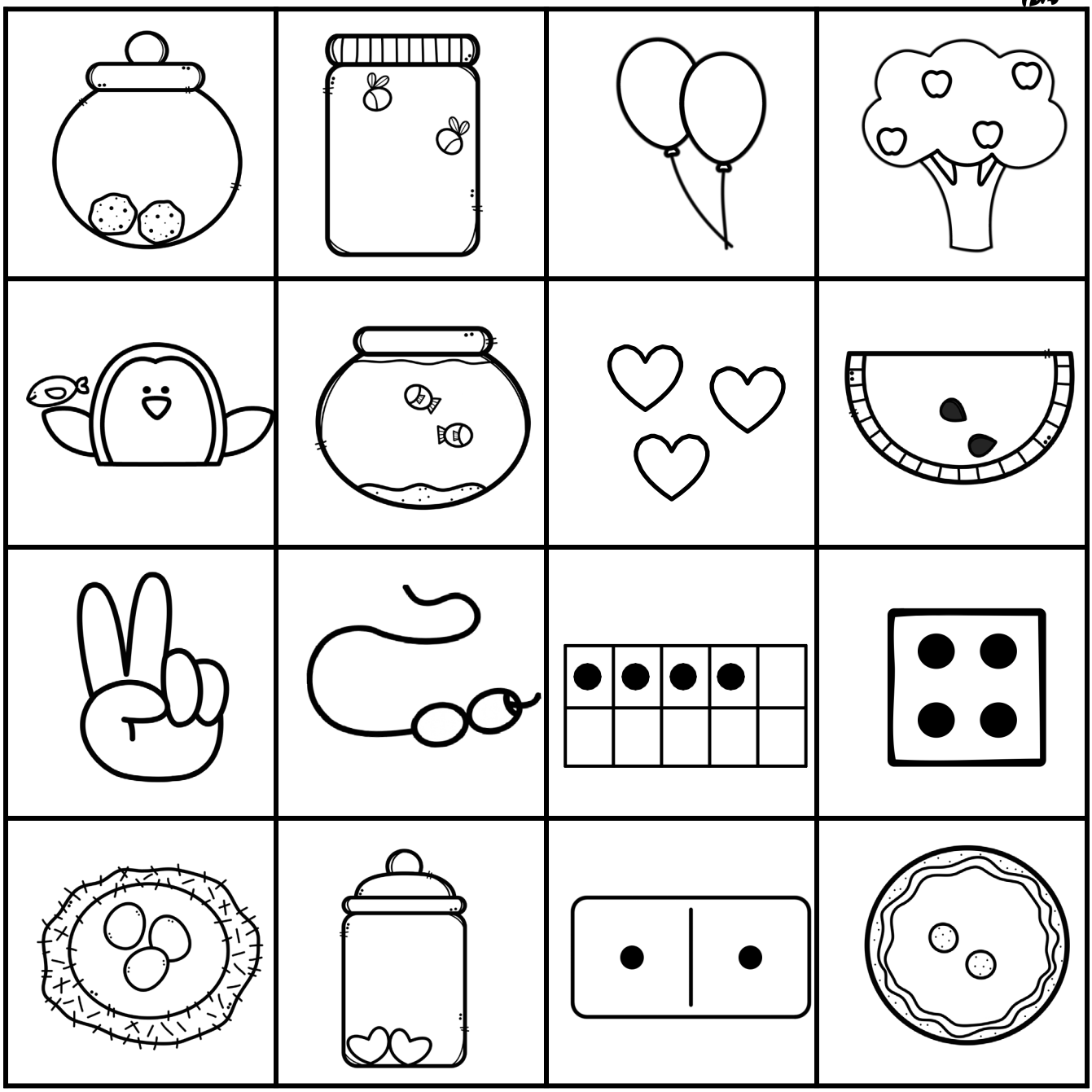

اعداد المعلمة : نوره الرشود

العدد ٣

لوّن

٣

امشي على النقط

اكتب

٣			
٣			

ابحث عني

٧	٥	٢	٣
٣	١	٣	٤
٢	٣	٣	٥

لون ٣

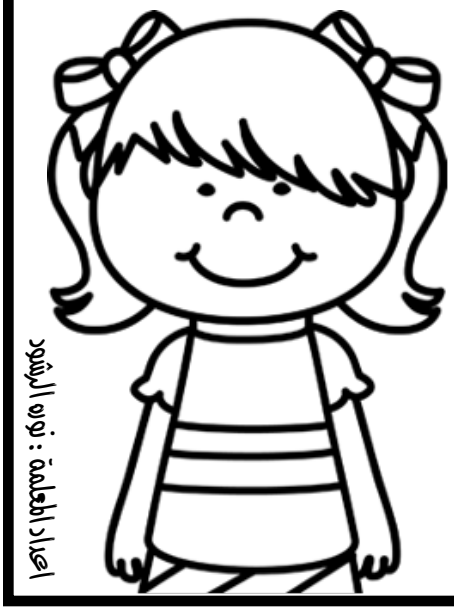

اعداد المعلمة : نوره الرشود

العدد ٣

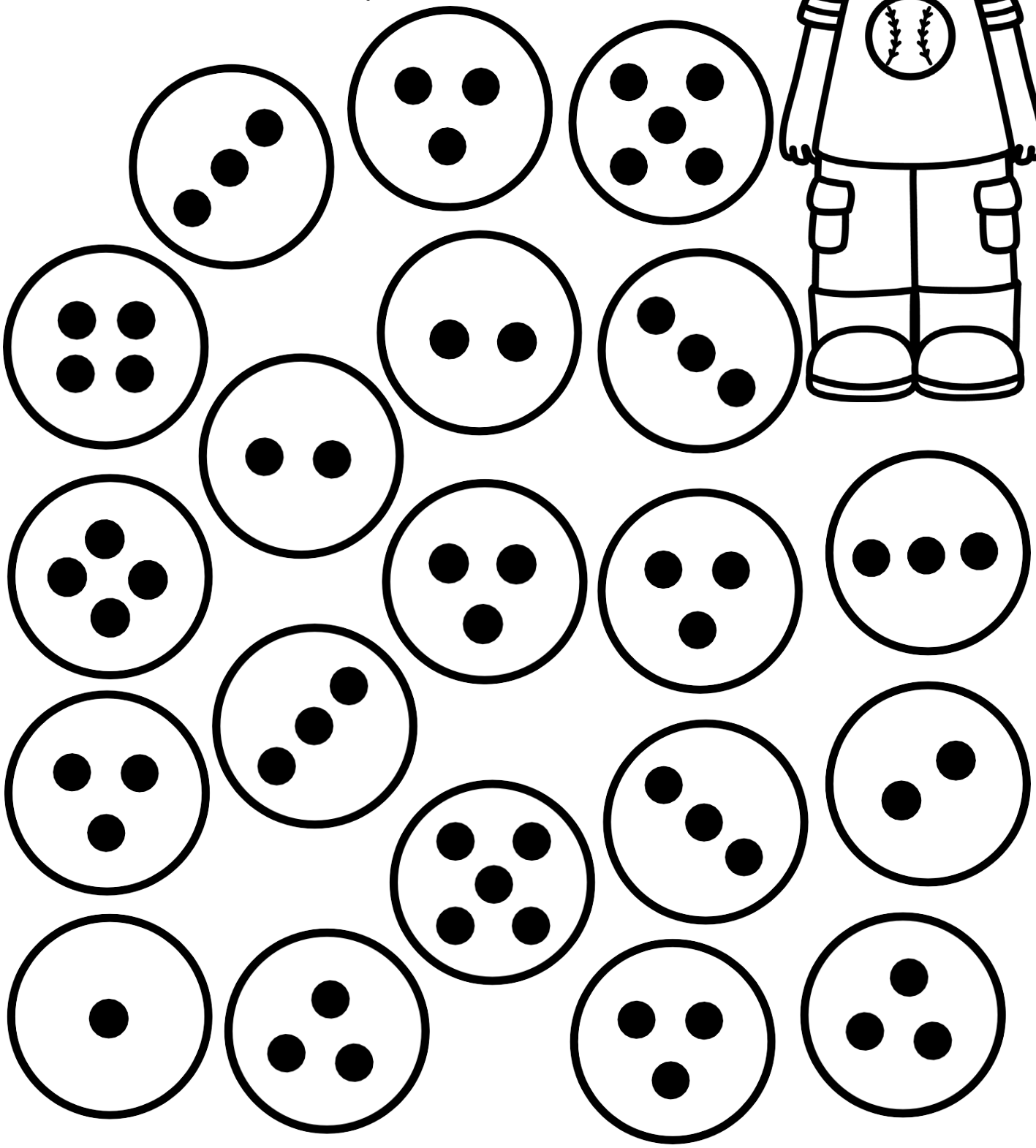

لون الصور التي تحتوي على ٣

اعداد المعلمة : نوره الرشود

الأعداد ١ ، ٢ ، ٣

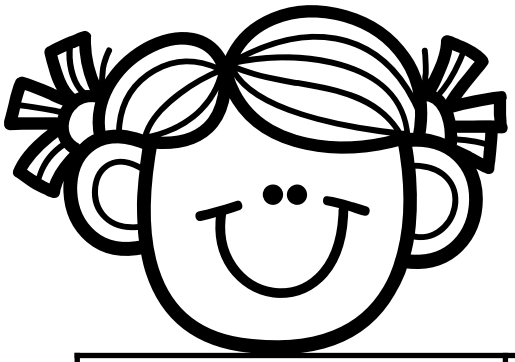

أكمل..

١	٢	٣
١	٢	٣
١	٢	٣

اعداد المعلمة : نوره الرشود

الأعداد ١ ، ٢ ، ٣

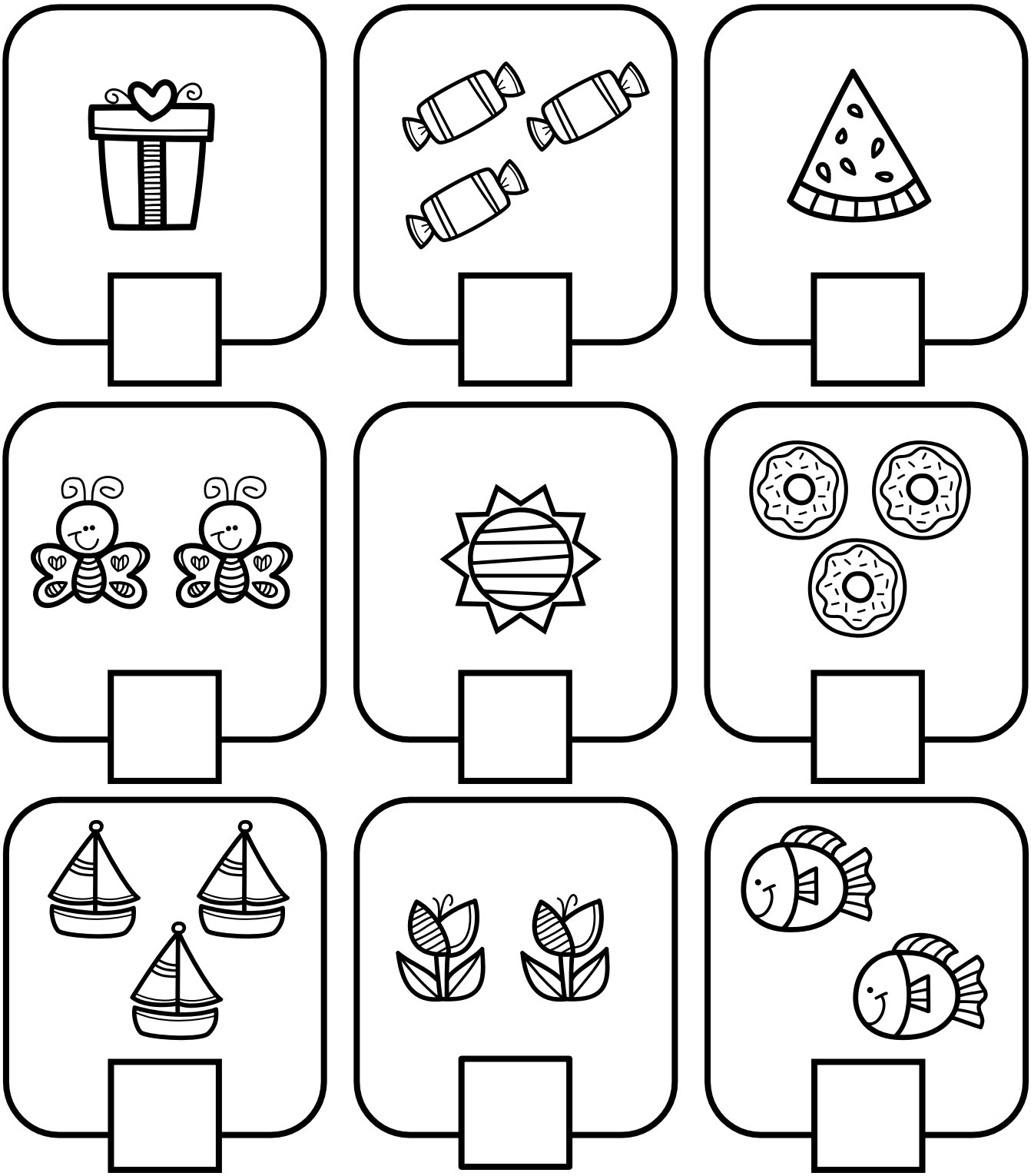

عد و اكتب رمز العدد ..

اعداد المعلمة : نوره الرشود

العدد ٤

لوّن

٤

امش على النقط

اكتب

٤			
٤			

ابحث عني

٤	٥	٤	٤
٩	٧	٣	٤
٢	٤	٤	٥

لوّن ٤

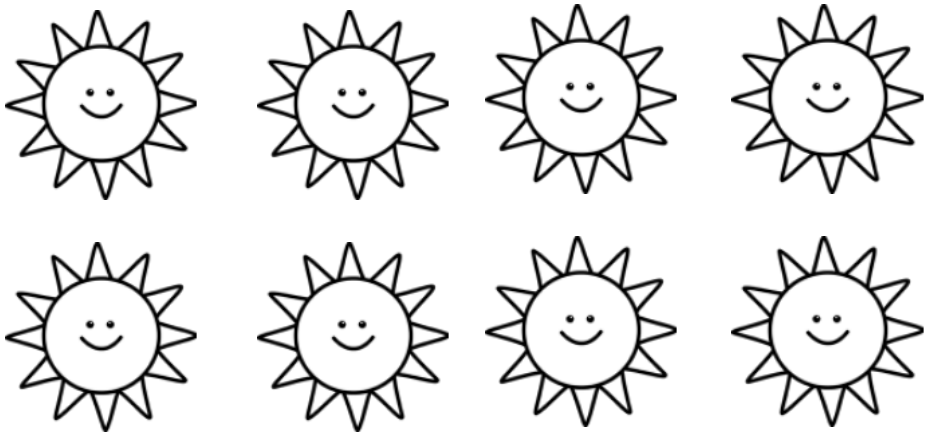

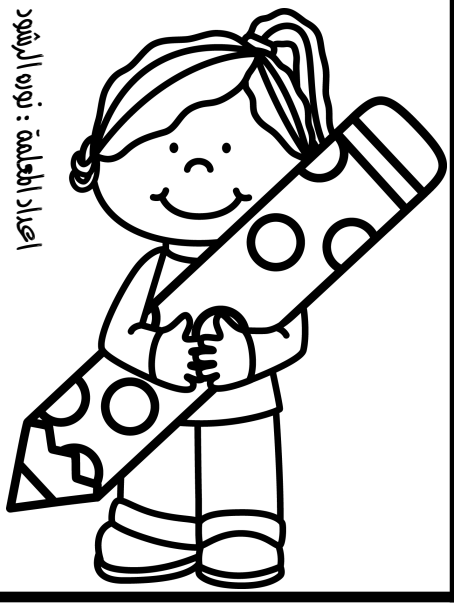

اعداد المعلمة : نوره الرشود

العدد ٤

لون حسب اللون المطلوب ..

١ = أحمر	٢ = أخضر	٣ = أزرق	٤ = أصفر

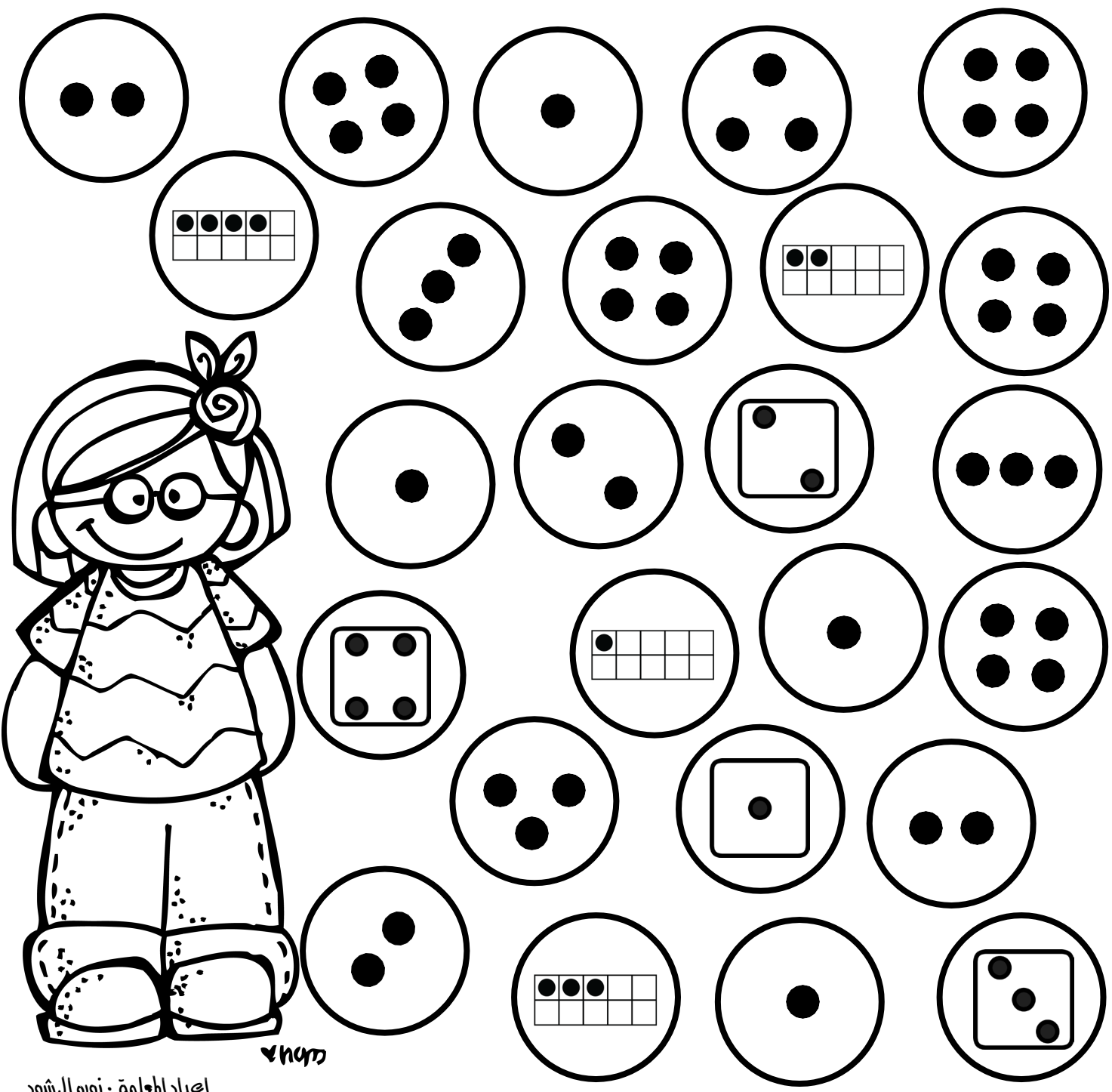

اعداد المعلمة : نوره الرشود

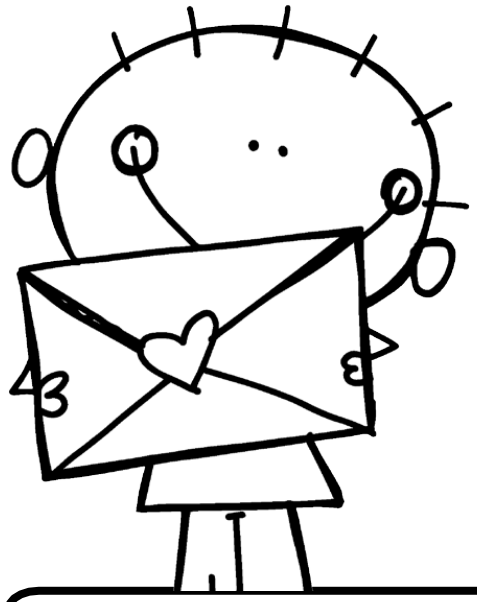

الأعداد ١ ، ٢ ، ٣ ، ٤

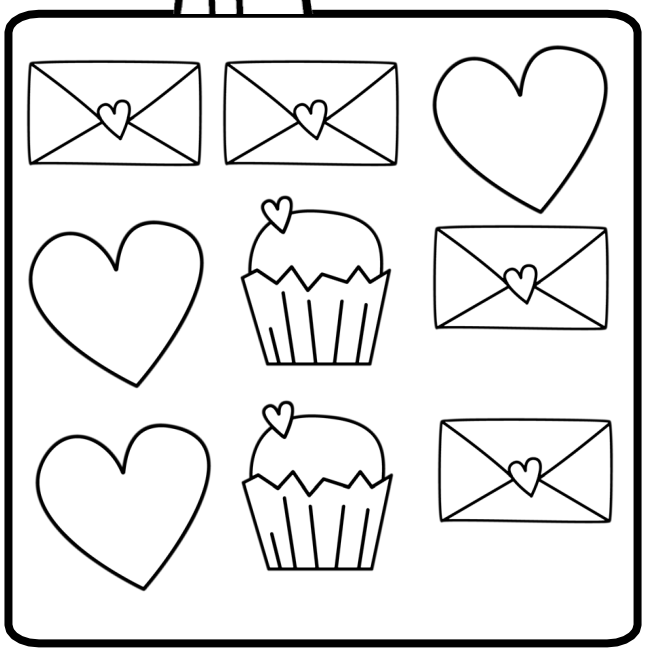

عد العناصر و اكتب رمز العدد ..

لون المربعات التي تدل على عناصر كل مجموعة

اعداد المعلمة : نوره الرشود

الأعداد ١ ، ٢ ، ٣ ، ٤

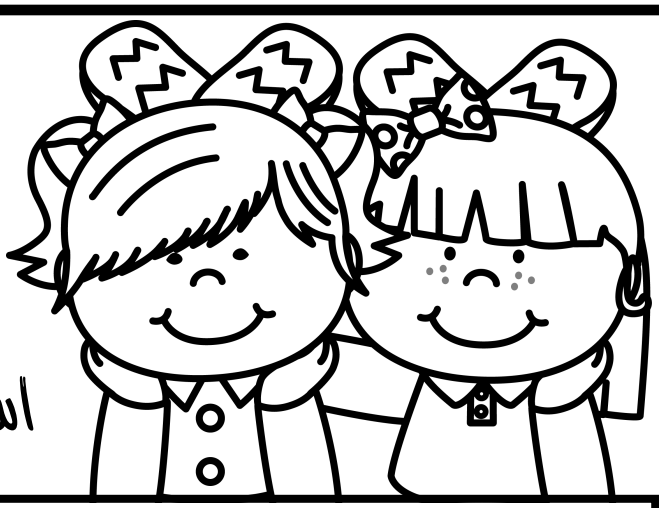

استكمل رسم العناصر حسب العدد الموضح

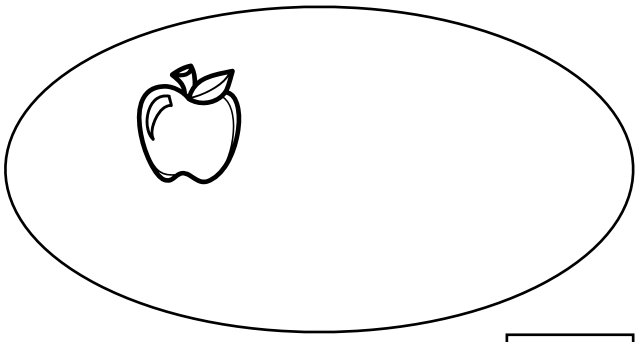 ٢	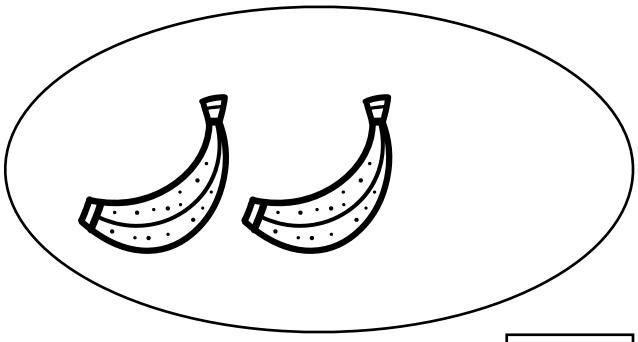 ٣
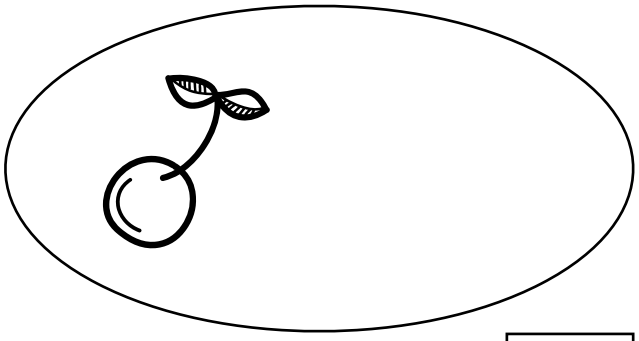 ٤	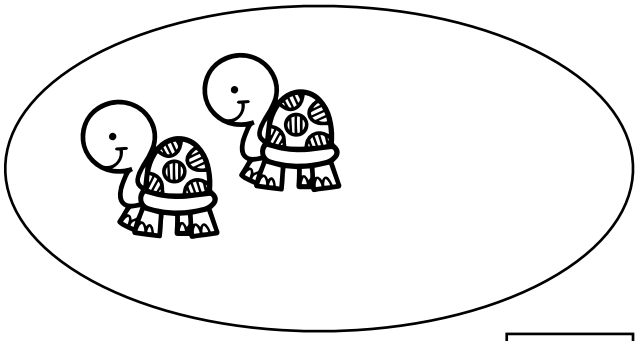 ٤
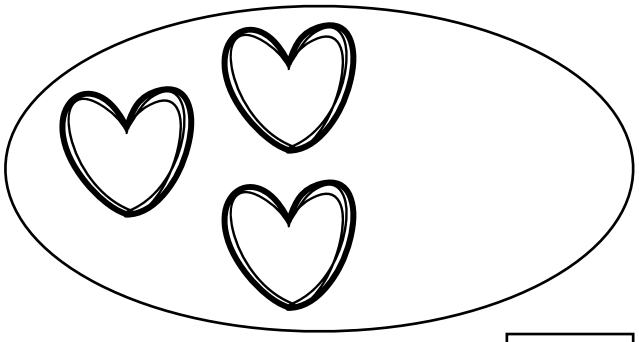 ٤	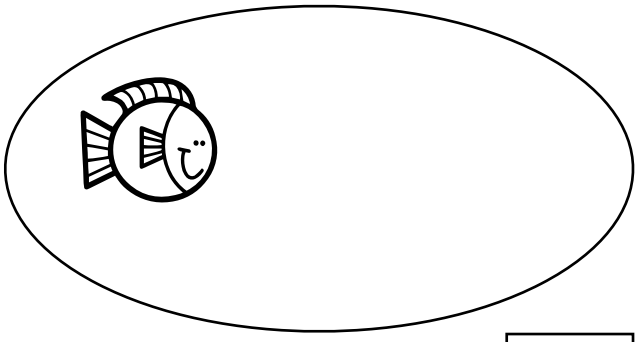 ٣

اعداد المعلمة : نوره الرشود

العدد ٥

لوّن

٥

امش على النقط

اكتب

٥			

٥			

ابحث عني

٥	٥	٢	٣
٨	٥	٤	٥
٥	٧	١	٥

لون ٥

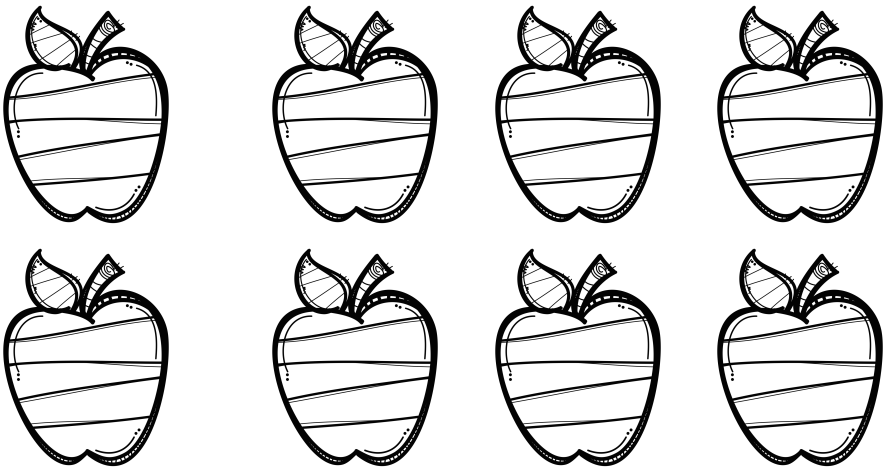

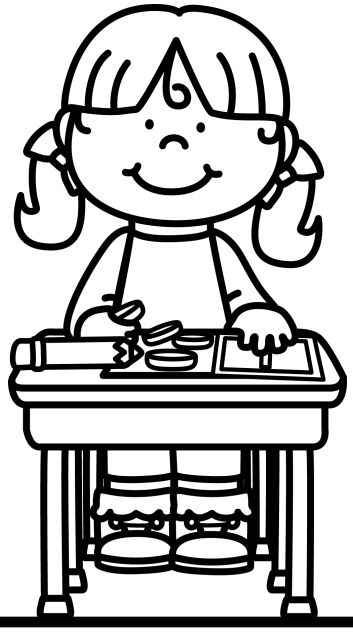

اعداد المعلمة : نوره الرشود

العدد ٥

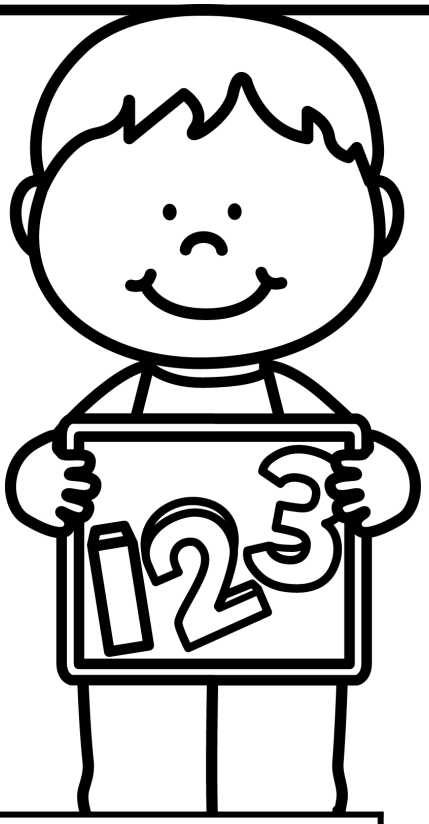

عد الأصابع ثم اكتب رمز العدد

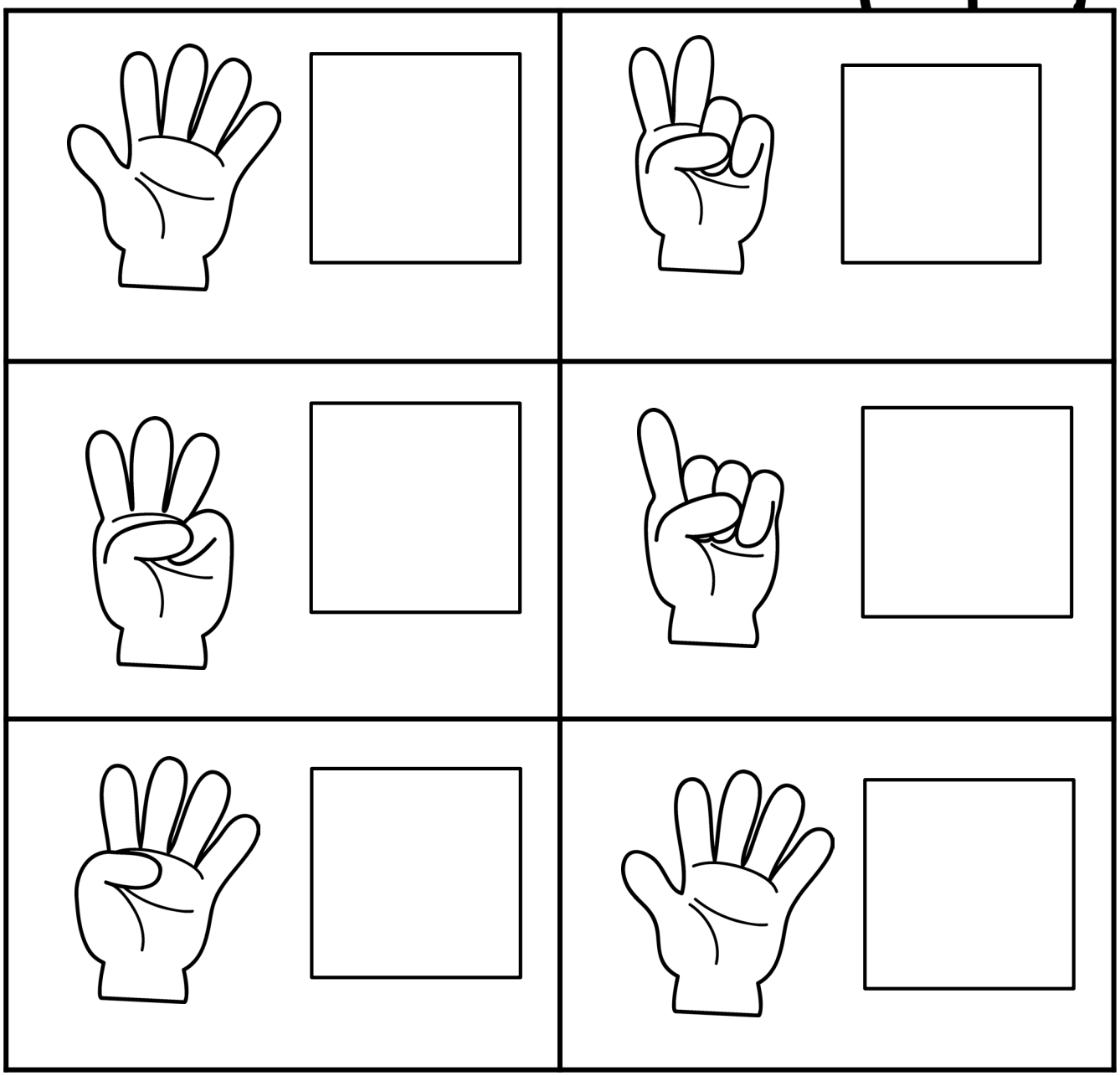

اعداد المعلمة : نوره الرشود

الأعداد ١ ، ٢ ، ٣ ، ٤ ، ٥

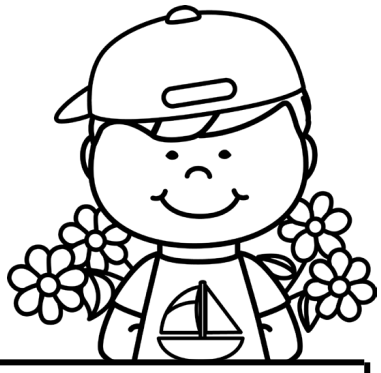

لون المربعات التي تدل على عناصر كل مجموعة

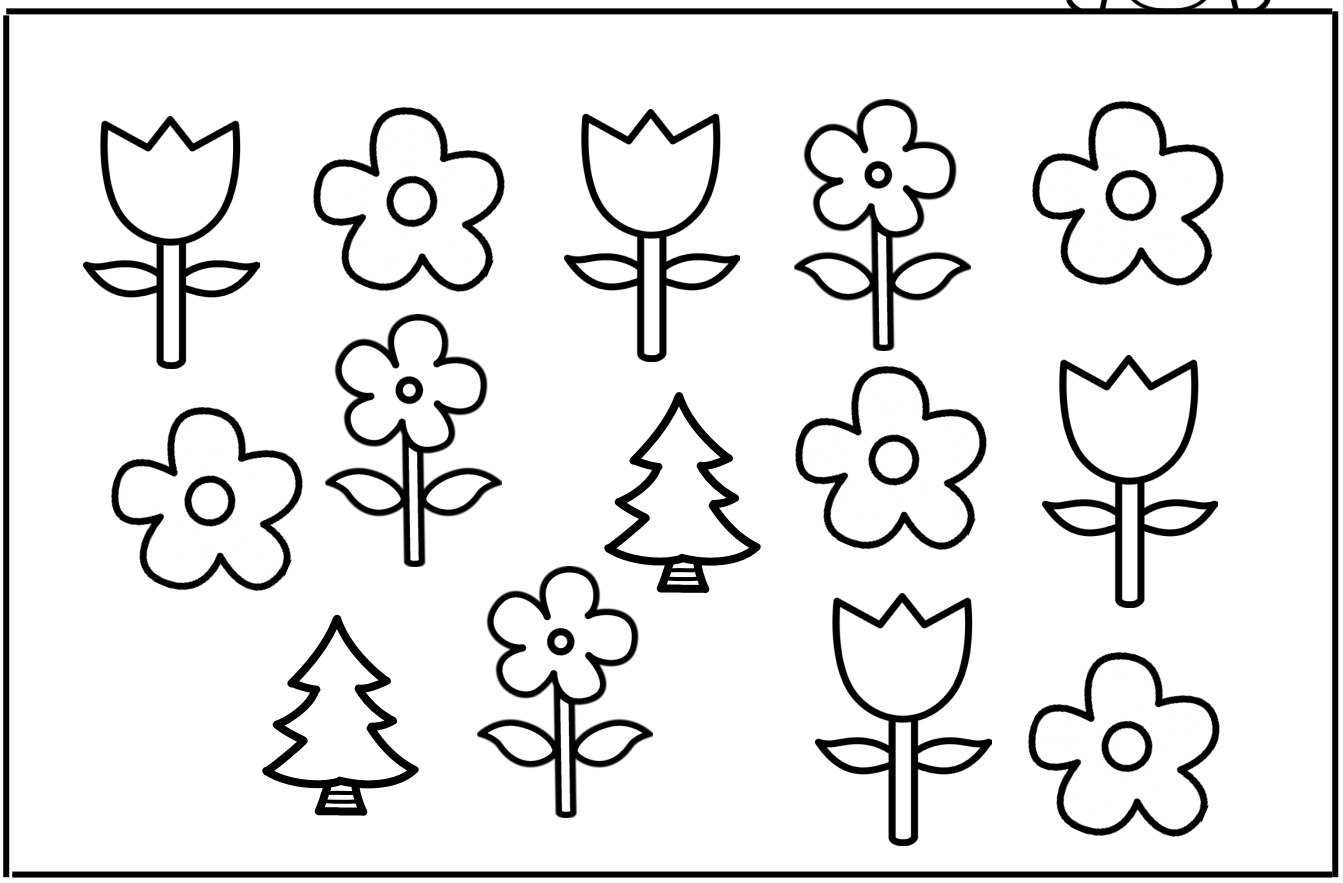

اعداد المعلمة : نوره الرشود

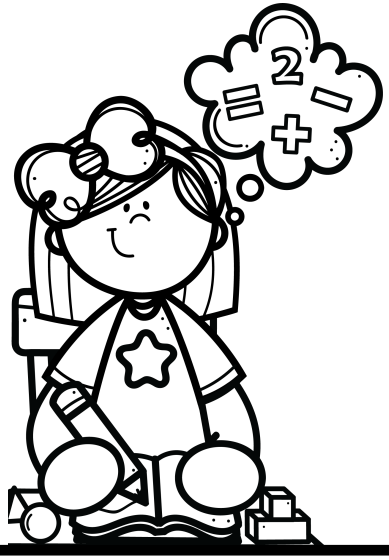

الأعداد ١، ٢، ٣، ٤، ٥

اذكر مكونات العدد ..

٥

٣

٢

٤

٤

٥

اعداد المعلمة : نوره الرشود

مراجعة الوحدة الثانية

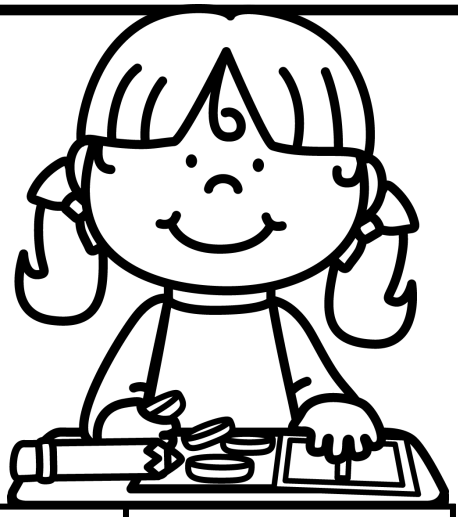

لون حسب العدد المطلوب

٢	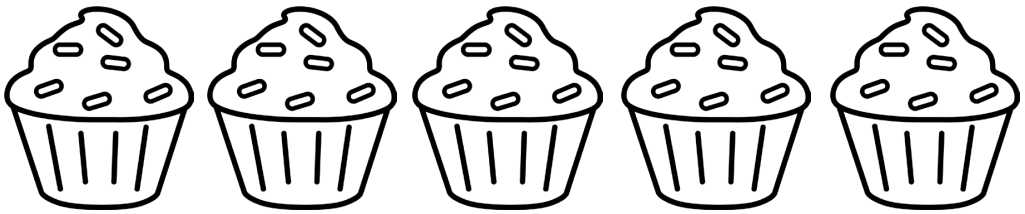
٤	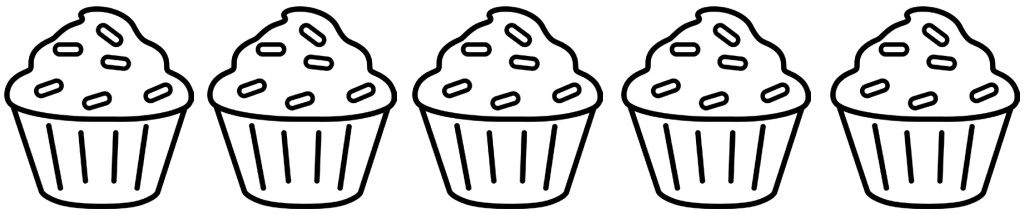
٣	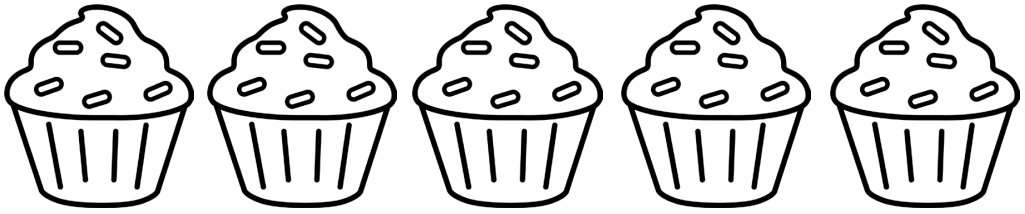
١	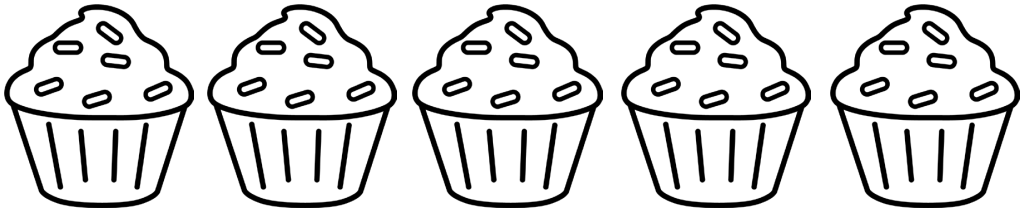
٥	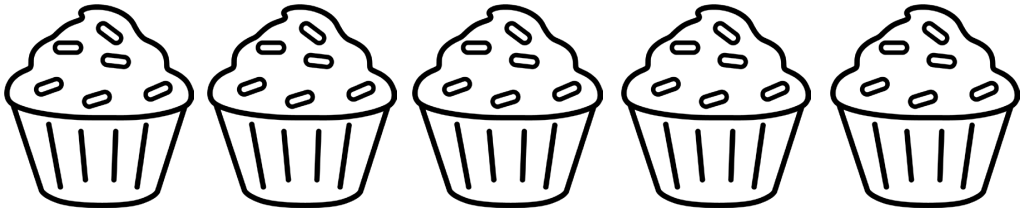

اعداد المعلمة : نوره الرشود

مراجعة الوحدة الثانية

عد العناصر ثم اكتب رمز العدد بالمربع

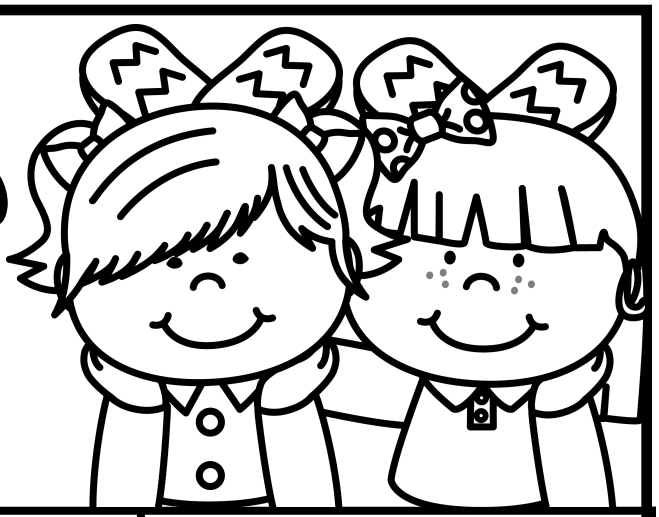

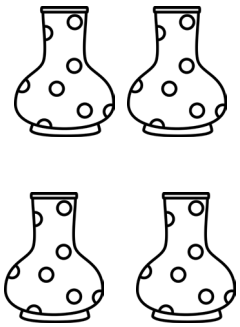

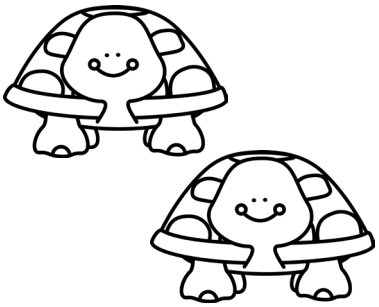

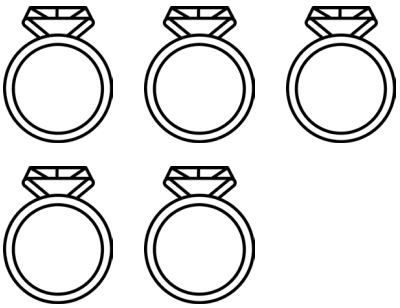

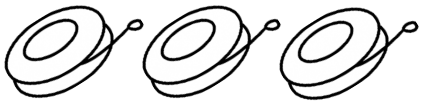

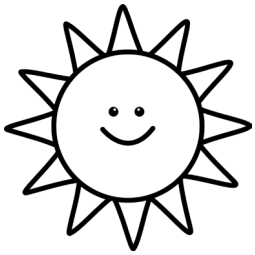

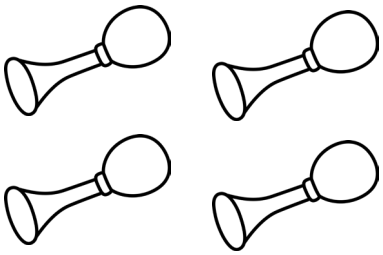

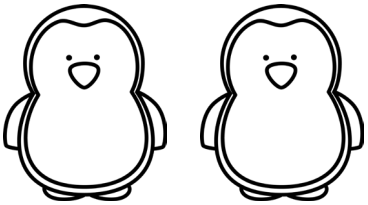

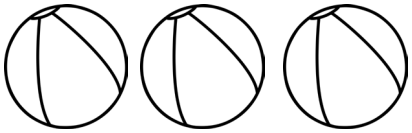

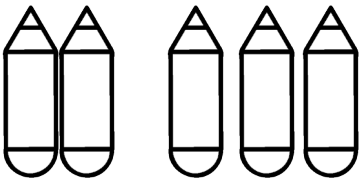

اعداد المعلمة : ورد الرشود

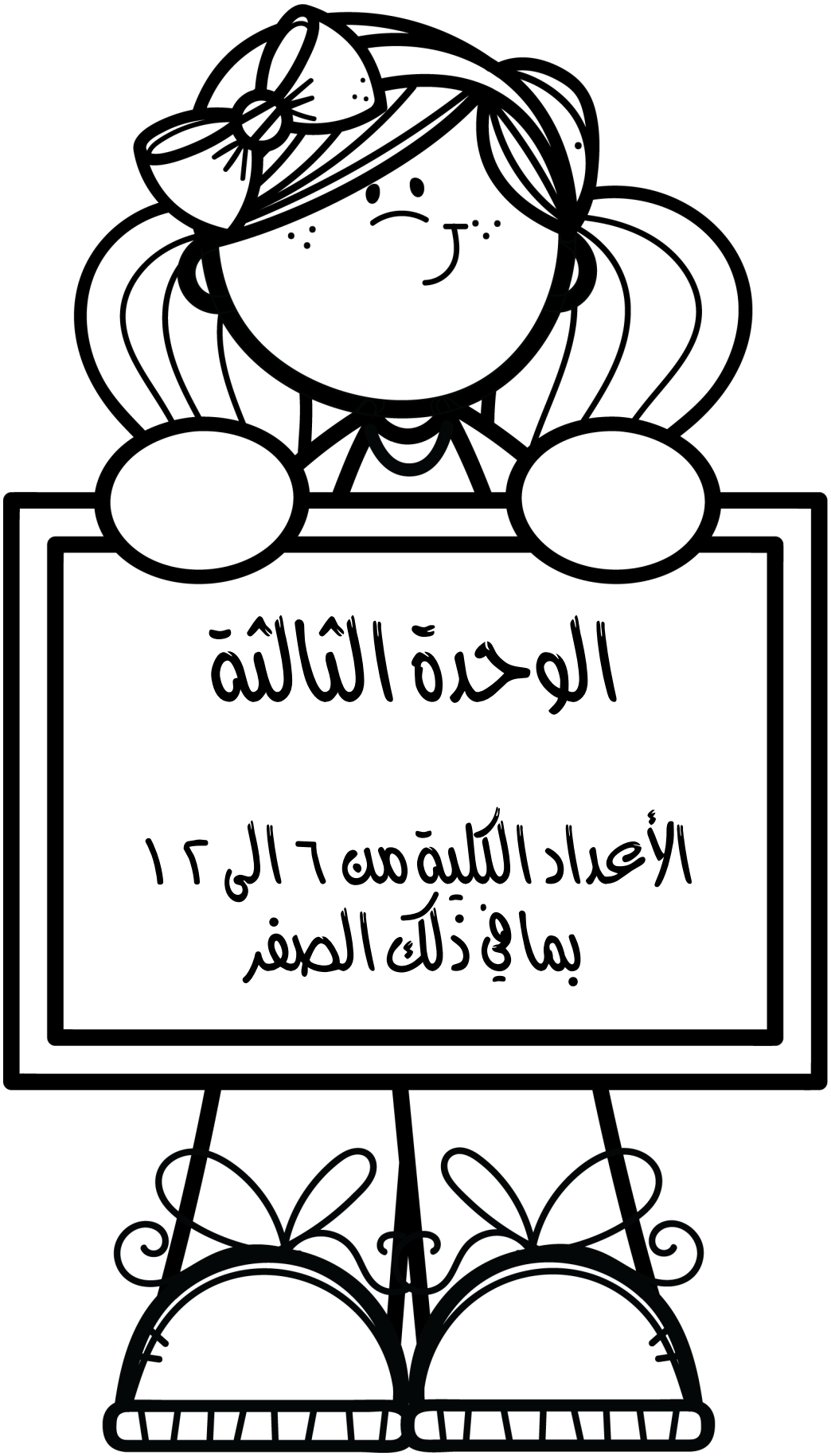

الوحدة الثالثة

الأعداد الكلية من ٦ الى ١٢
بما في ذلك الصفر

مقارنة الأعداد

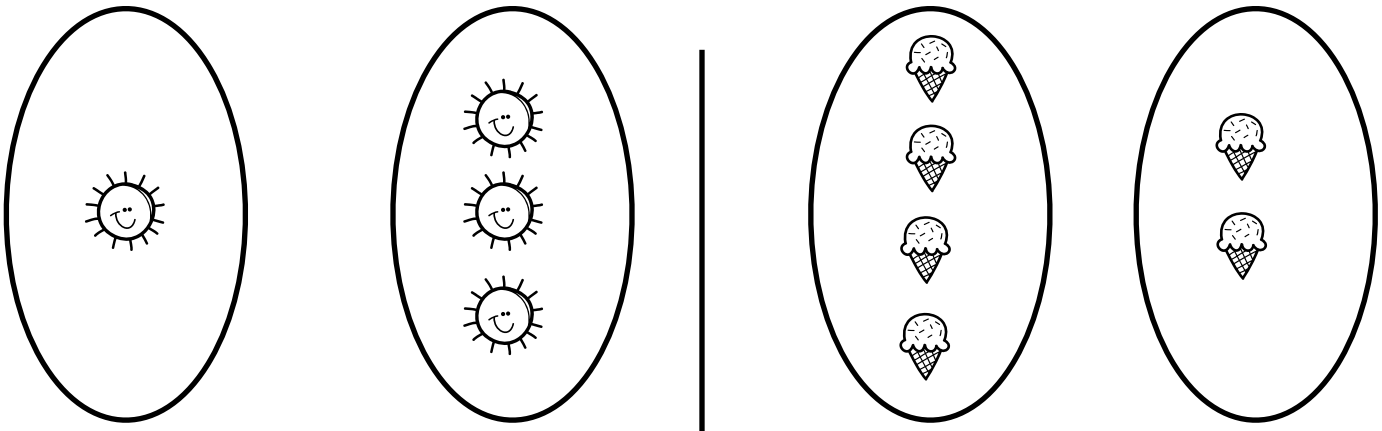

صل لتقارن بين العددين بوضع < ، > ، =

٢ ◯ ٤

٣ ◯ ١

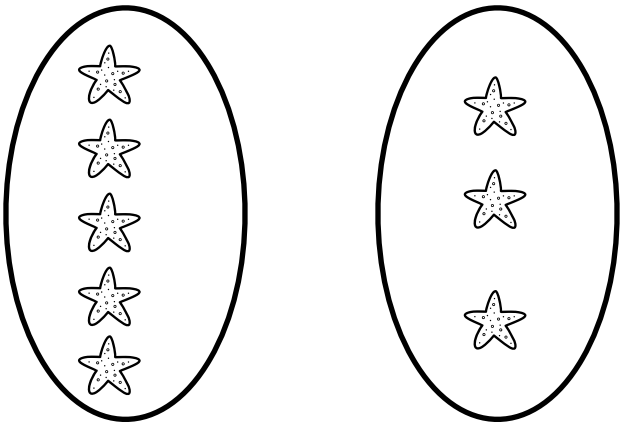

٢ ◯ ٣

٣ ◯ ٥

اعداد المعلمة : نوره الرشود

مقارنة الأعداد

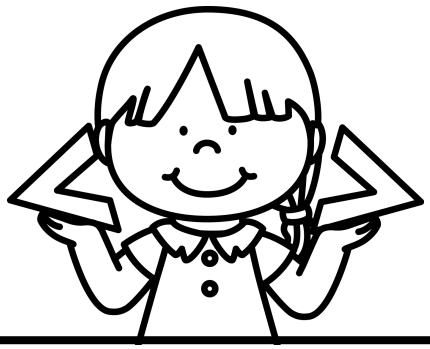

قارن ، ضع علامة <، >، = :

٤ ◯ ٥	١ ◯ ٢
٤ ◯ ١	٢ ◯ ٣
٢ ◯ ٢	٥ ◯ ٢
٥ ◯ ٥	٣ ◯ ٤
٣ ◯ ٢	١ ◯ ٥
٥ ◯ ٣	٥ ◯ ٢

اعداد المعلمة : نوره الرشود

العدد ٦

لوّن

٦

امش على النقط

٦ ٦ ٦ ٦

اكتب

٦			
٦			

ابحث عني

٦	٦	٢	٣
٧	٦	٦	٤
٣	٦	١	٦

لون ٦

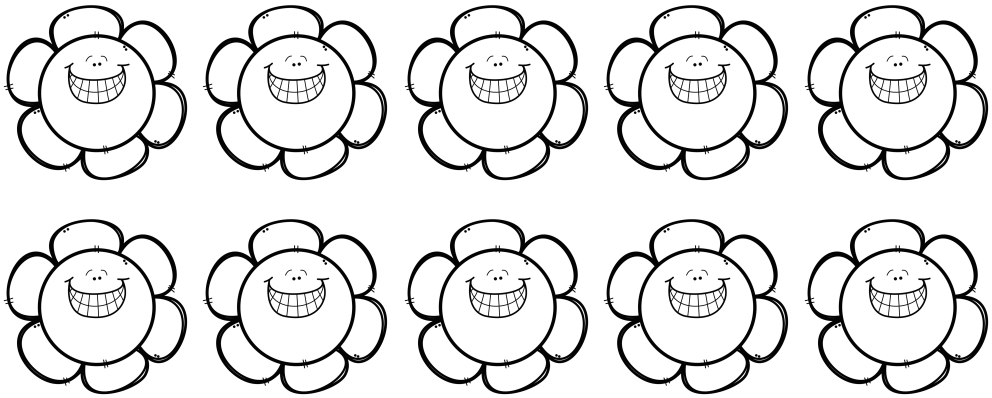

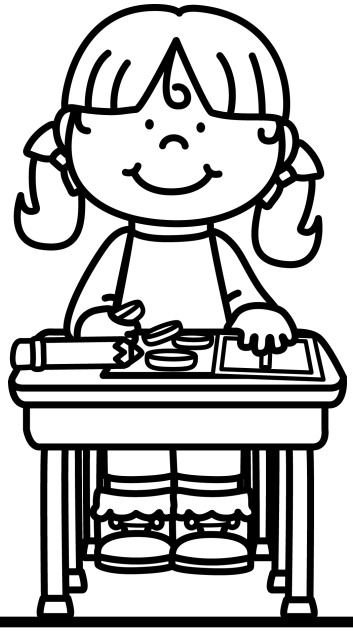

اعداد المعلمة : نوره الرشود

العدد ٦

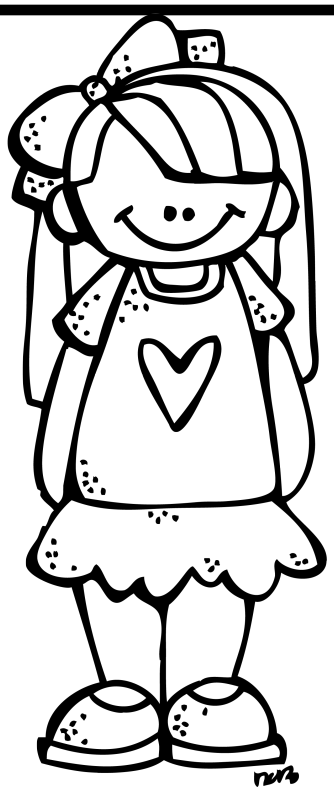

لون الصور التي تحتوي على ٦

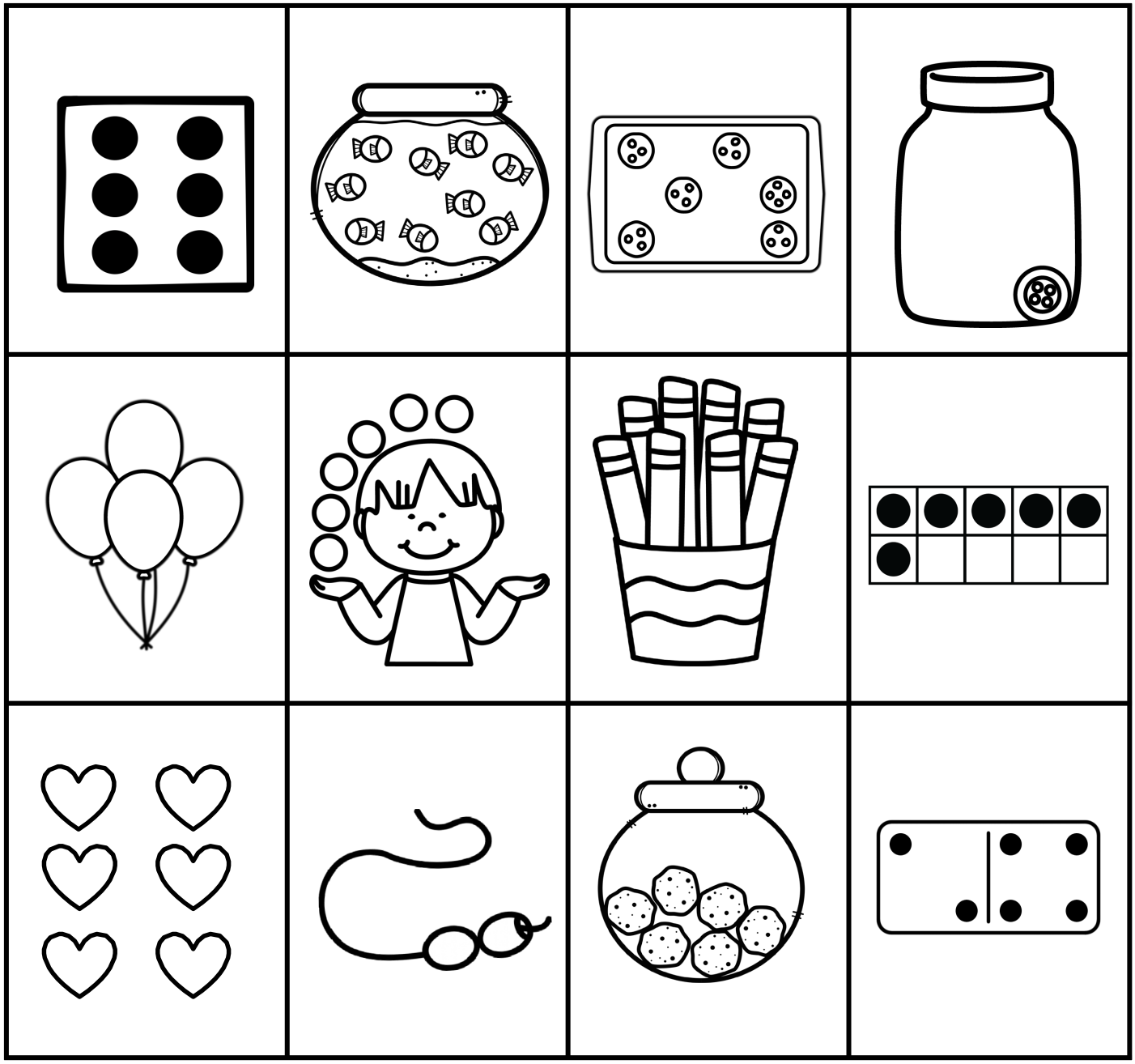

اعداد المعلمة : نوره الرشود

العدد ٧

لوّن

٧

امش على النقط

٧ ٧ ٧ ٧

اكتب

٧			

٧			

ابحث عني

٧	٤	٢	٧
٧	٧	٦	٤
٣	٥	٢	٧

لون ٧

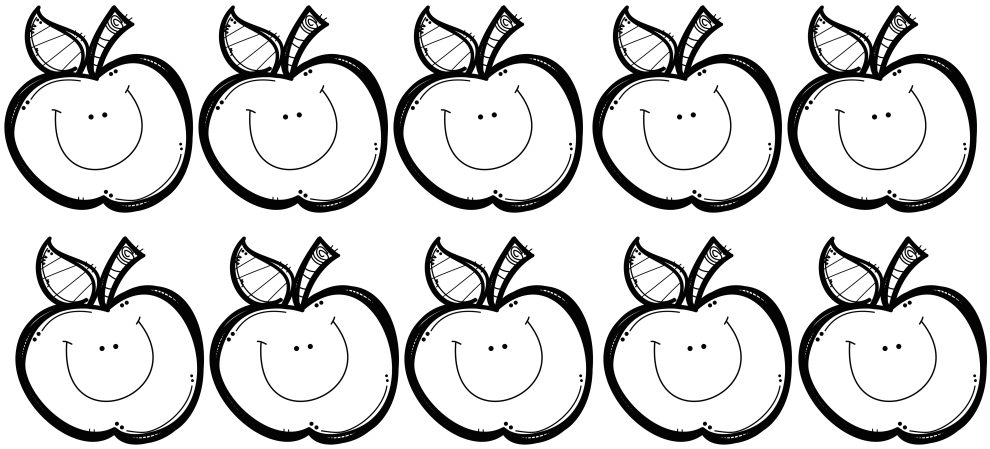

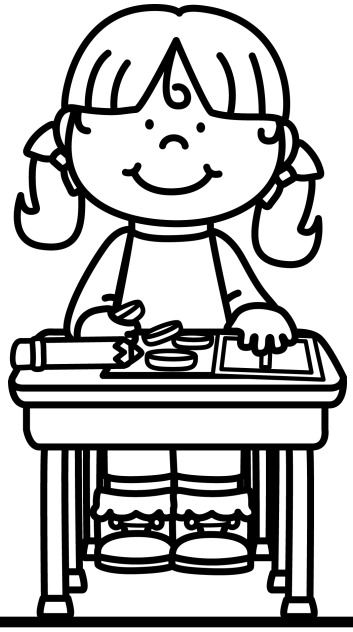

اعداد المعلمة : نوره الرشود

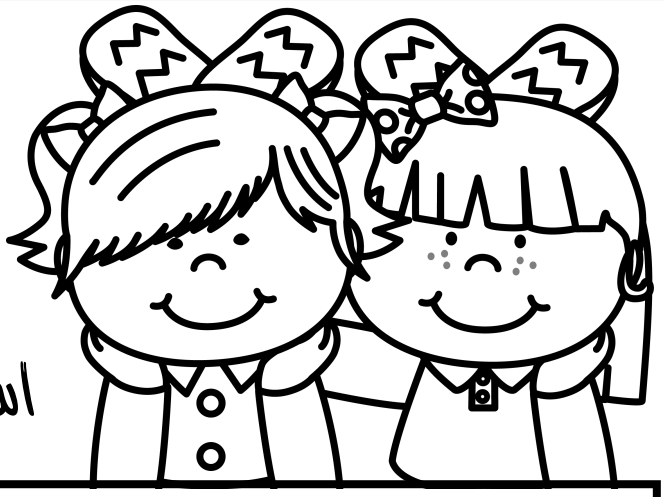

العدد ٧

استكمل رسم العناصر حسب العدد الموضح

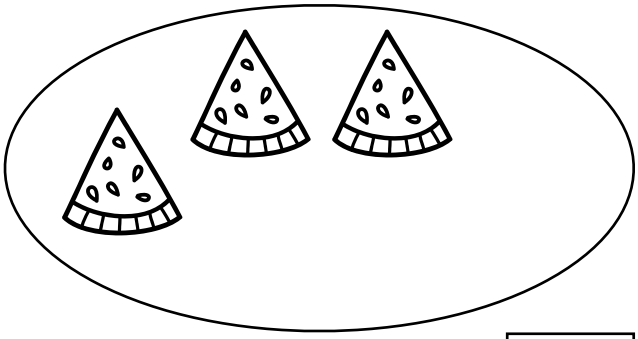

٥

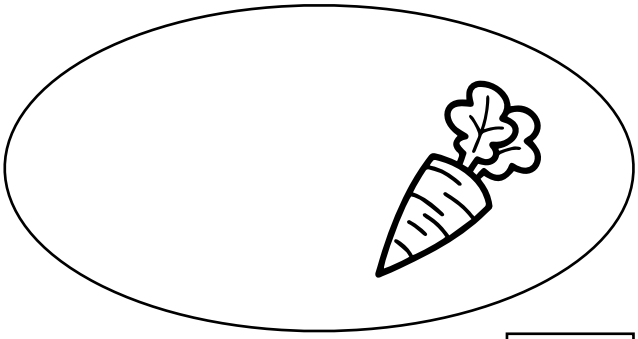

٣

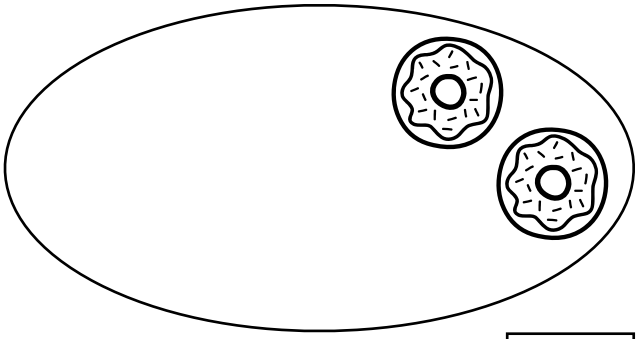

٧

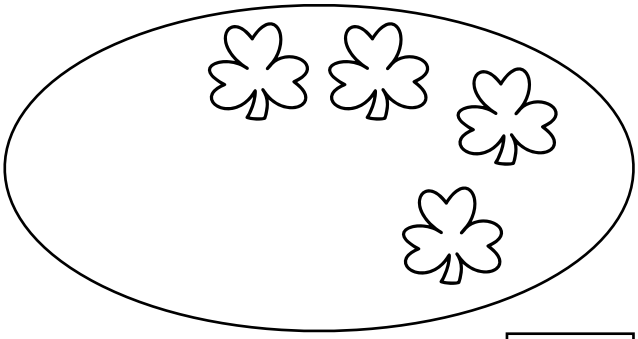

٦

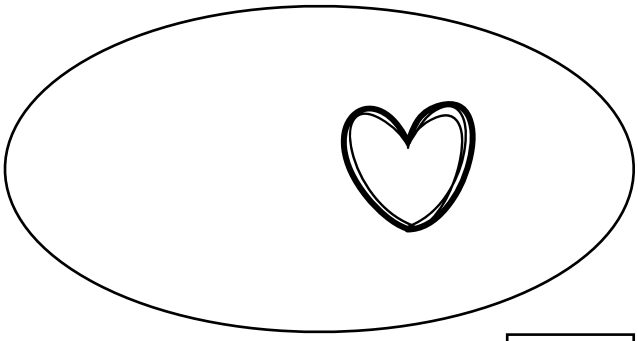

٢

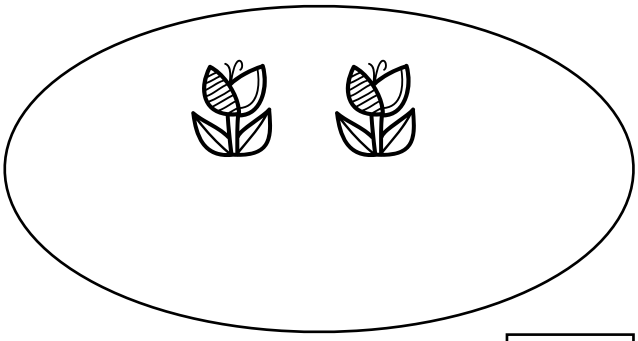

٤

اعداد المعلمة : نوره الرشود

العدد ٨

لوّن

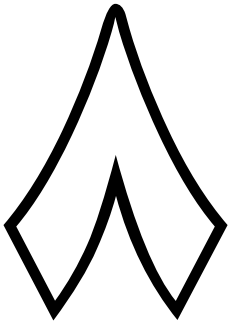

امشي على النقط

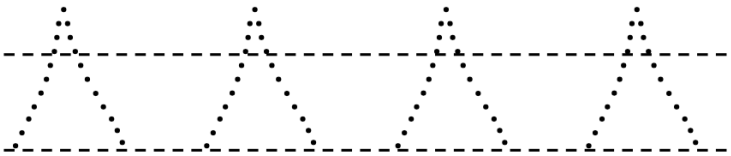

اكتب

٨			
٨			

ابحث عني

٨	٤	٨	٧
٤	٨	٦	٨
٨	٥	٨	١

لون ٨

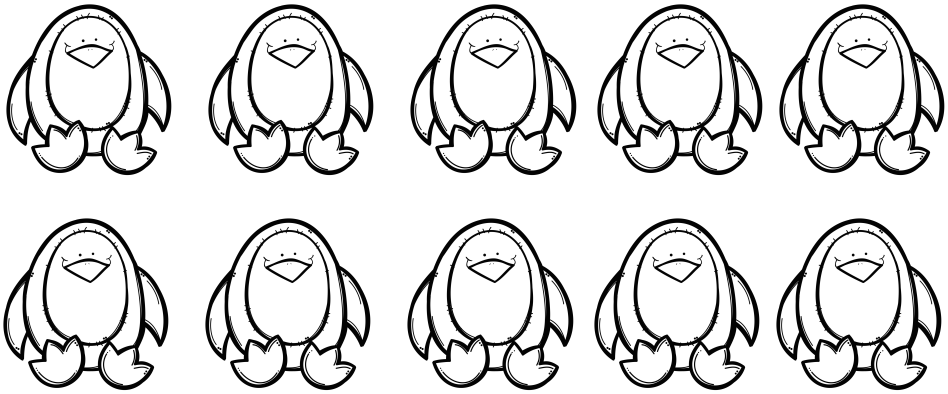

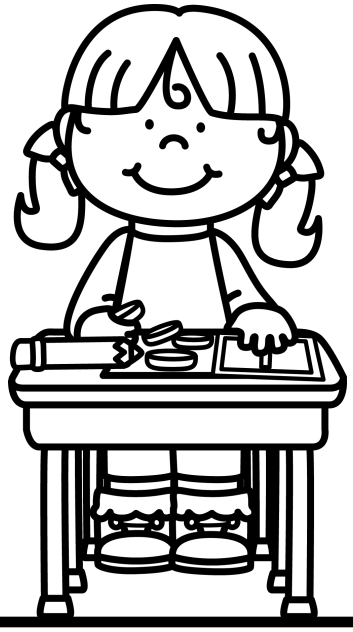

اعداد المعلمة : نوره الرشود

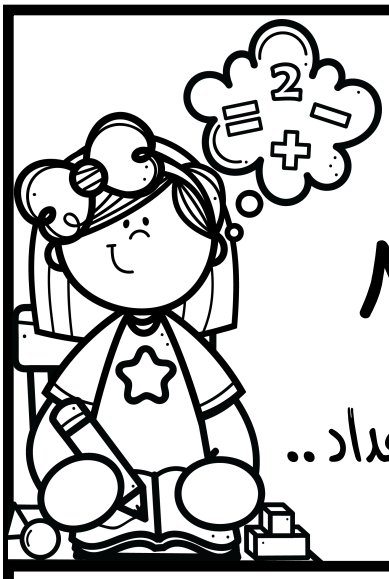

العدد ٨

اذكر مكونات الأعداد..

٨

٥

٣

٤

٧

٨

٦

اعداد المعلمة : نوره الرشود

العدد ٩

لوّن

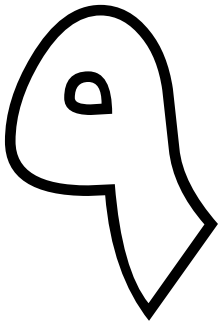

امش على النقط

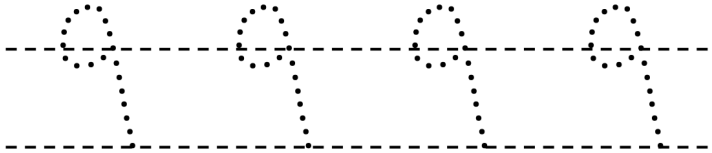

اكتب

٩			

٩			

ابحث عني

٩	٩	٥	٧
٤	٩	٦	٢
١	٩	٩	٣

لون ٩

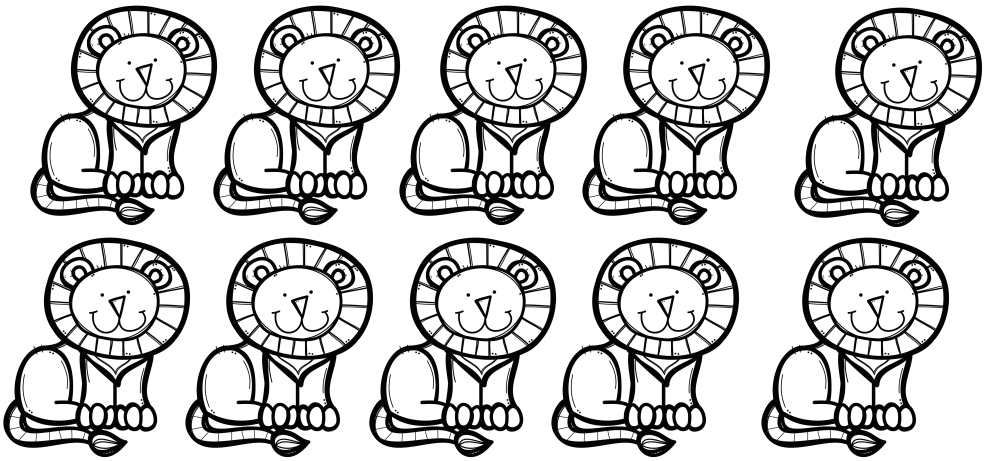

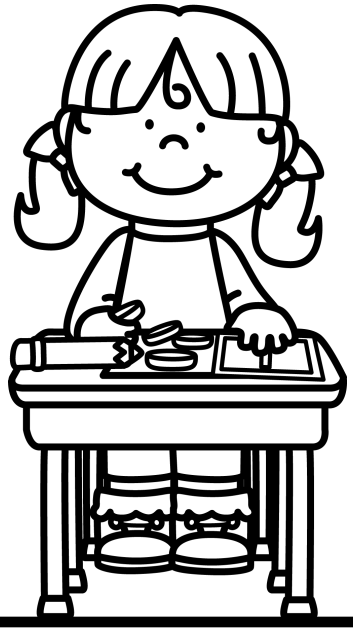

اعداد المعلمة : نوره الرشود

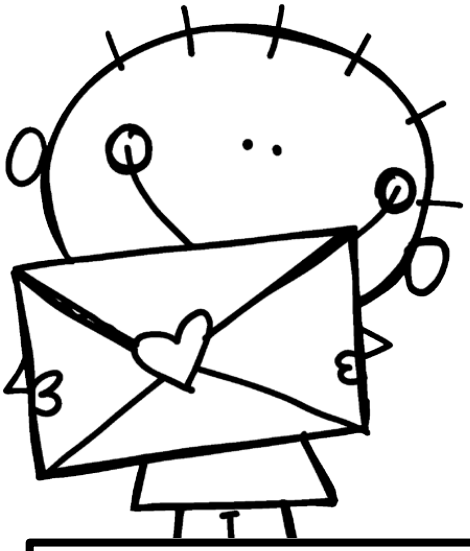

العدد ٩

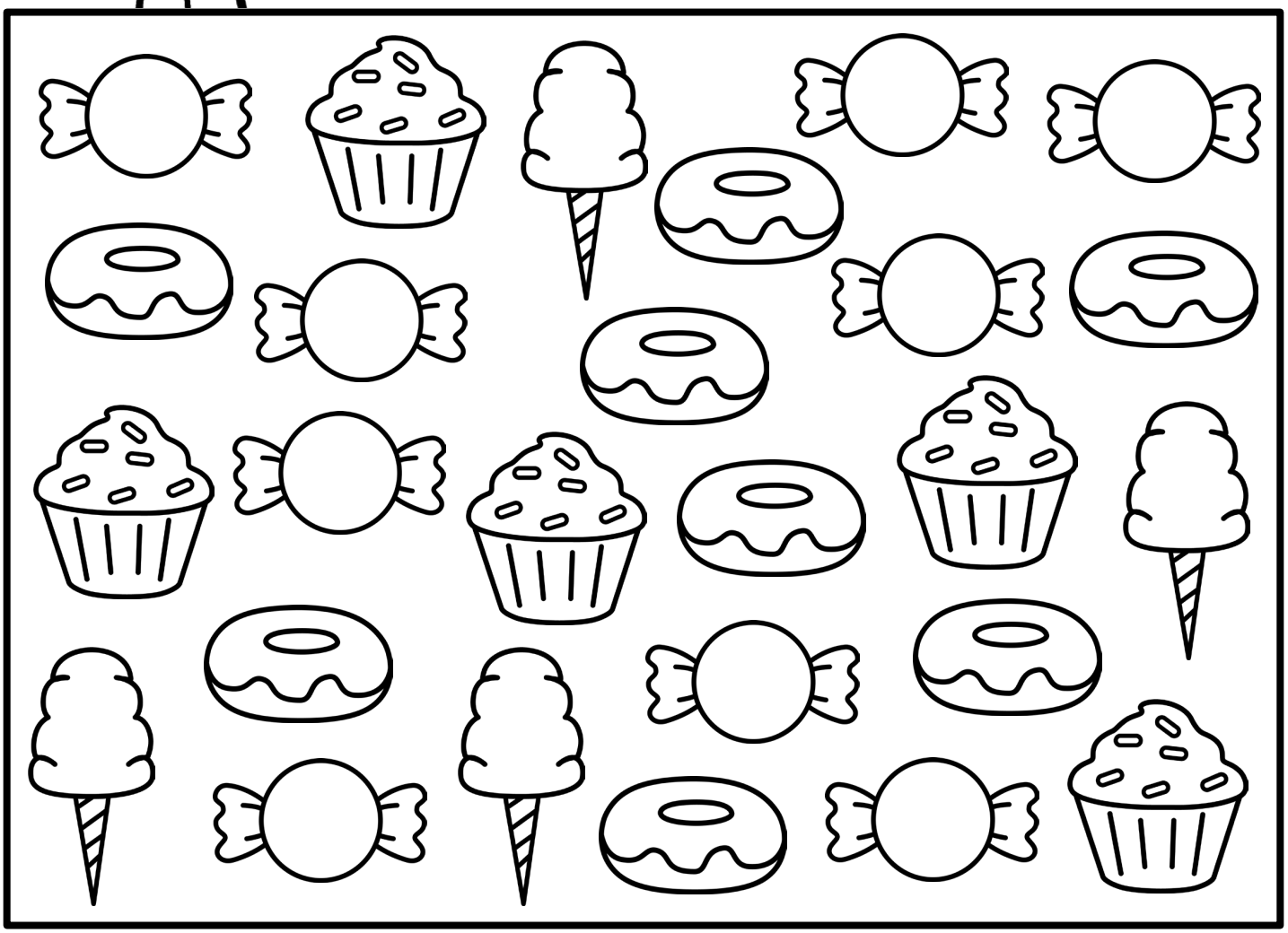

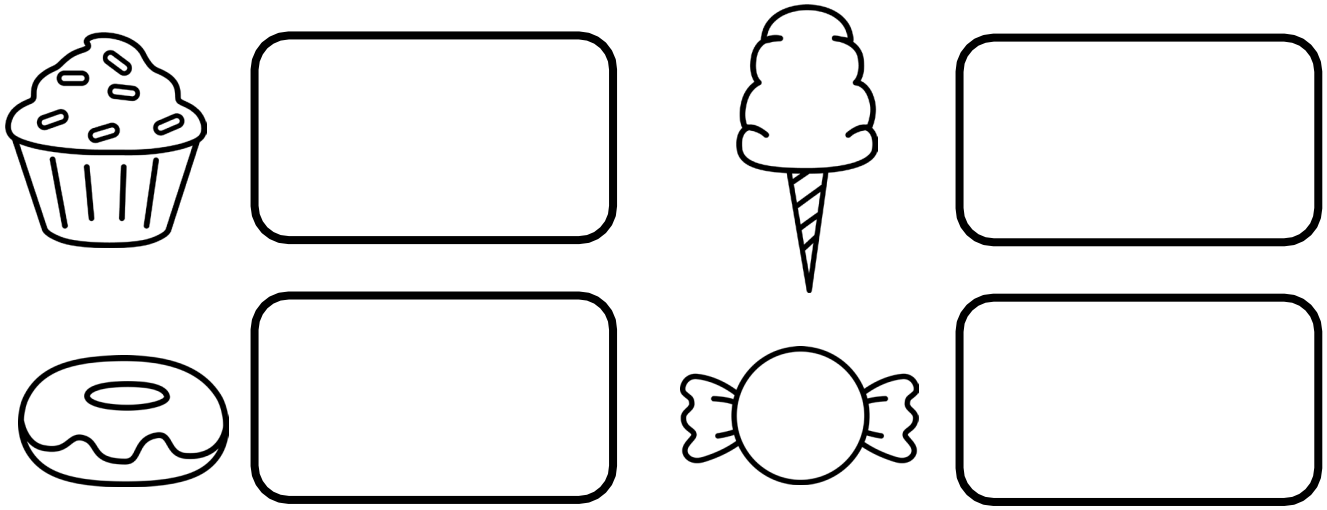

عد العناصر و اكتب رمز العدد ..

اعداد المعلمة : نوره الرشود

العدد صفر

لوّن

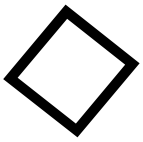

امشي على النقط

. . . .

اكتب

٠			

٠			

ابحث عني

٣	١	٠	٧
١	٠	١	٥
٠	٢	٠	٠

لون ٠

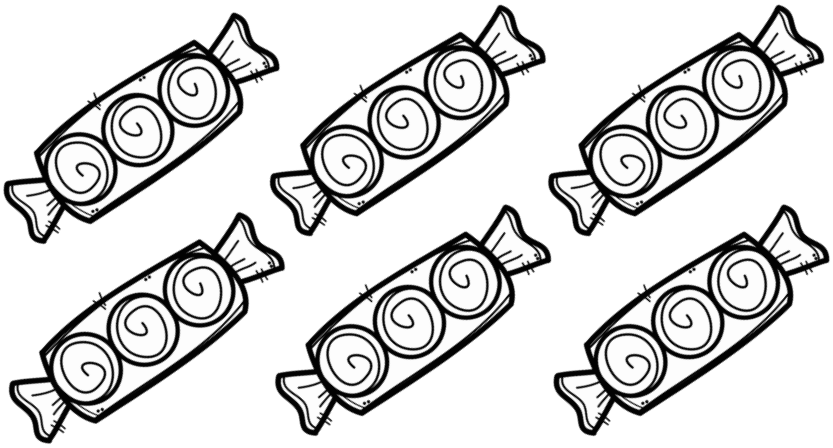

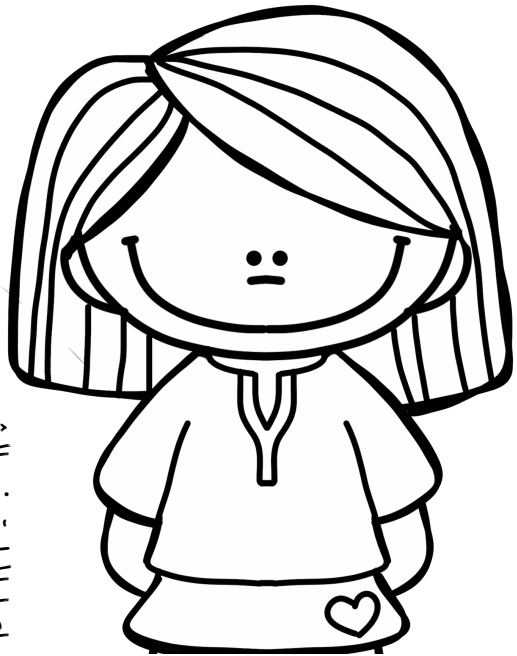

اعداد المعلمة : نوره الرشود

العدد صفر

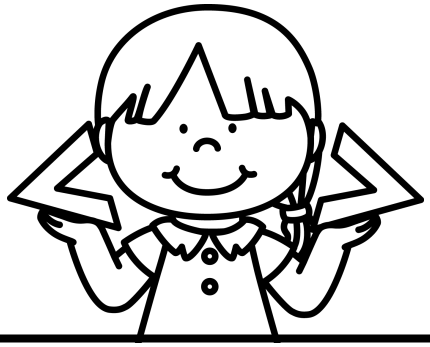

قارن ، ضع علامة <، >، = :

٣	○	٥	٦	○	٢
٨	○	٧	٠	○	٩
٣	○	٢	١	○	٠
٦	○	٦	٤	○	٧

أكمل سلاسل الأعداد ..

٣	٤	○	○	○	٨	○
١	○	○	٤	٥	○	○
○	○	٢	٣	○	٥	○
○	٤	٥	○	○	○	٩

اعداد المعلمة : نوره الرشود

العدد ١٠

لوّن

١٠

امش على النقط

اكتب

١٠			

١٠			

ابحث عني

١٠	٩	١٠	٣
١٠	١	٤	١٠
٦	١٠	٢	٥

لون ١٠

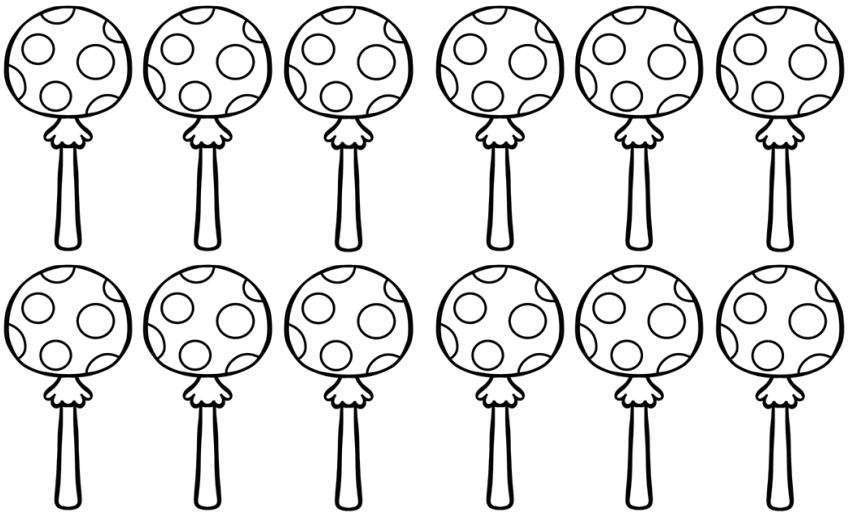

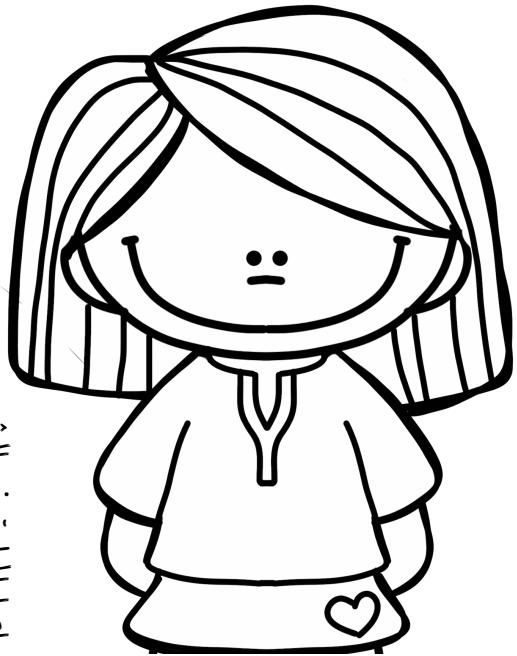

اعداد المعلمة : نوره الرشود

العدد ١٠

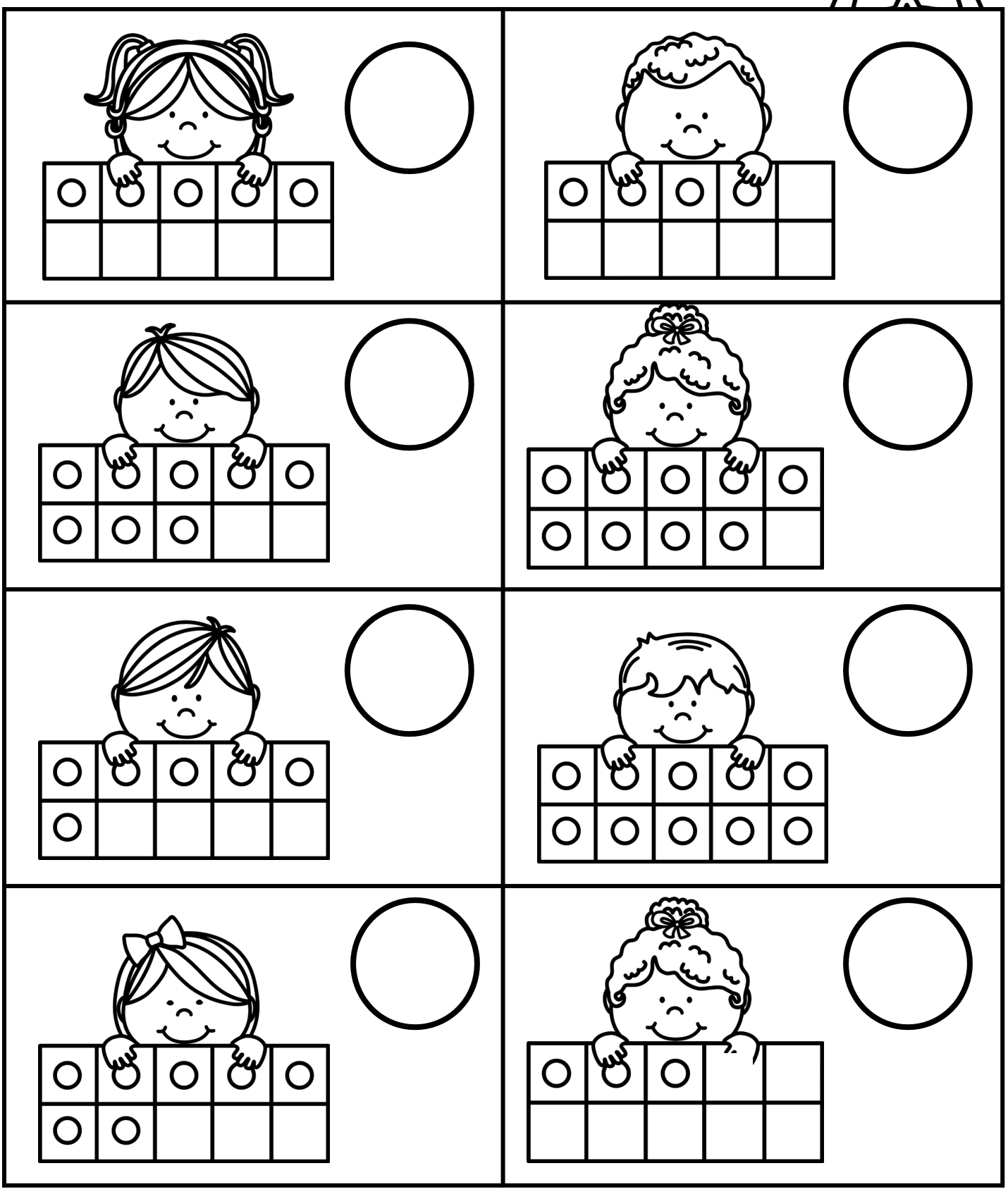

عد و اكتب رمز العدد

اعداد المعلمة : نوره الرشود

العدد ١١

لوّن

١١

امش على النقط

اكتب

١١			

١١			

ابحث عني

١١	٩	٢	٣
١٠	١	٤	١١
١١	٧	١١	٥

لون ١١

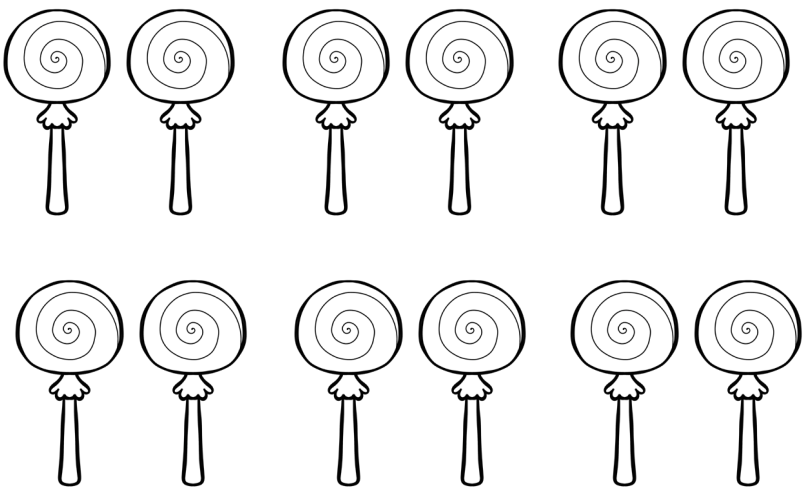

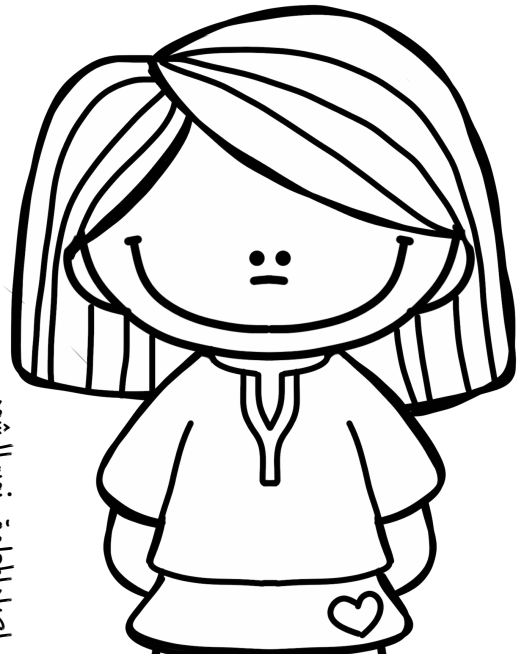

اعداد المعلمة : نوره الرشود

العدد ١١

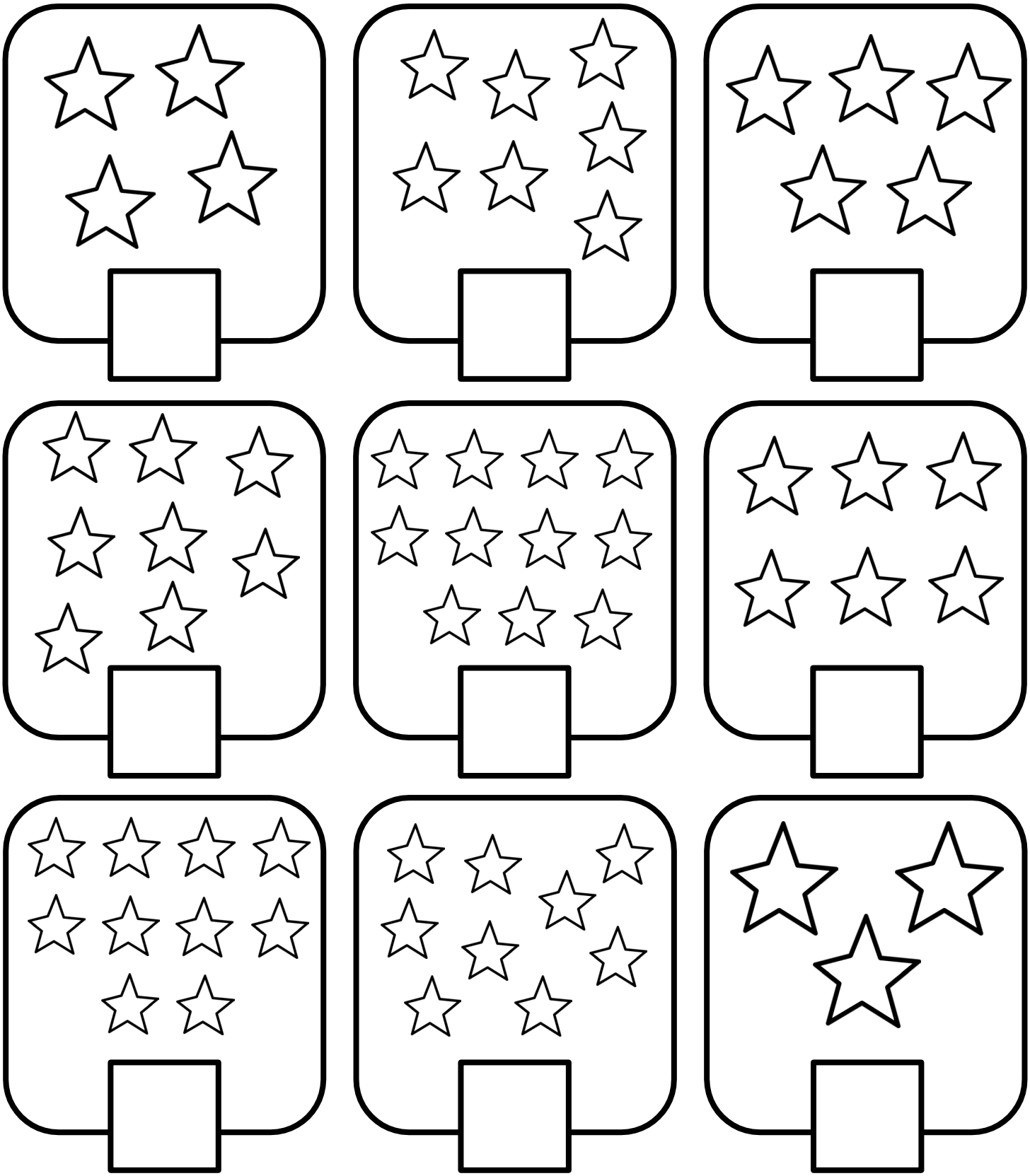

عد النجوم و اكتب رمز العدد

اعداد المعلمة : نوره الرشود

العدد ١٢

لوّن

١٢

امش على النقط

١٢ ١٢ ١٢

اكتب

١٢			

١٢			

ابحث عني

١١	٩	٢	١٢
١٢	١	٤	٣
٧	١٢	١٢	٥

لون ١٢

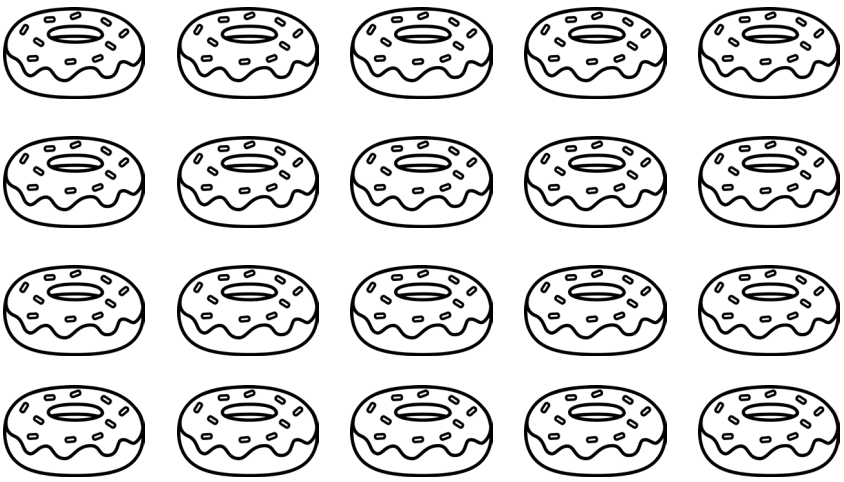

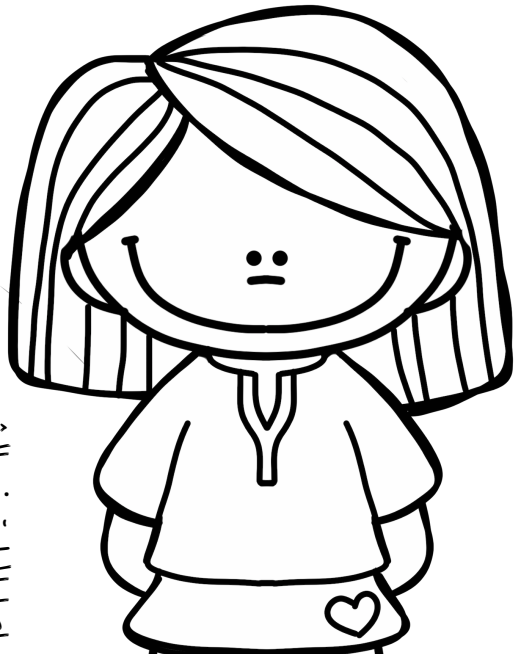

اعداد المعلمة : نوره الرشود

العدد ١٢

عد العناصر ثم لون رمز العدد

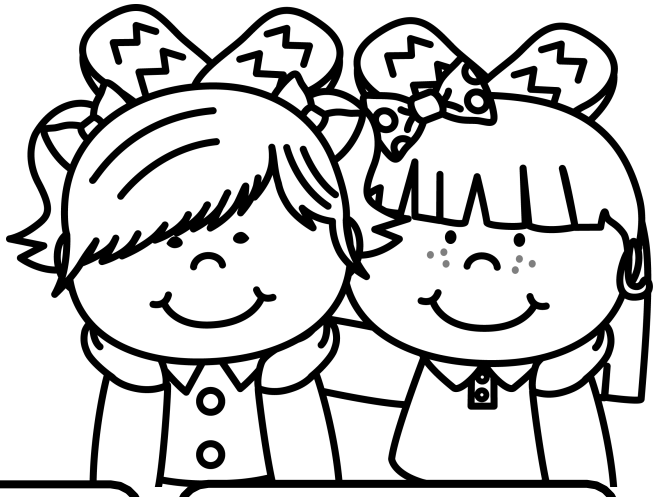

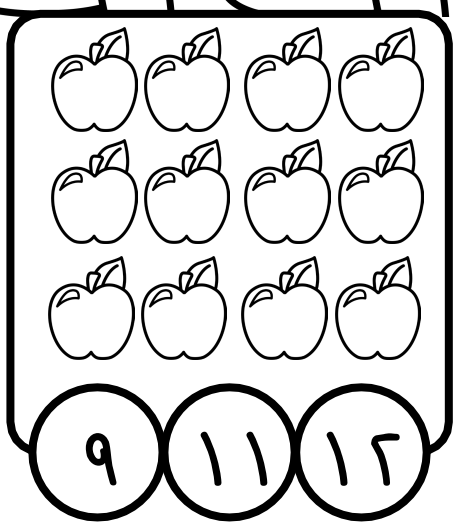

١٢ ١١ ٩

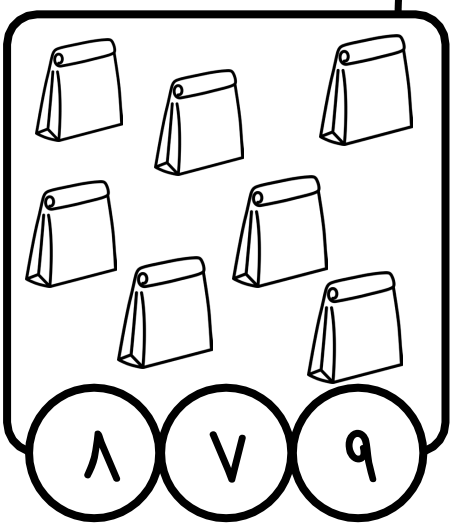

٩ ٧ ٨

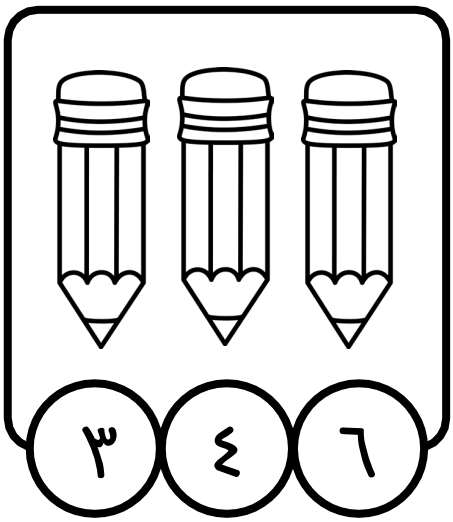

٦ ٤ ٣

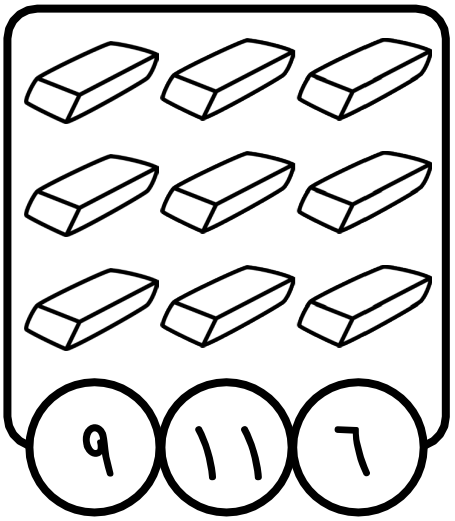

٦ ١١ ٩

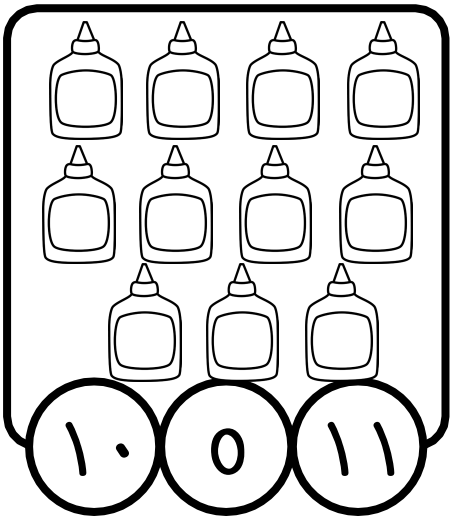

١١ ٥ ١٠

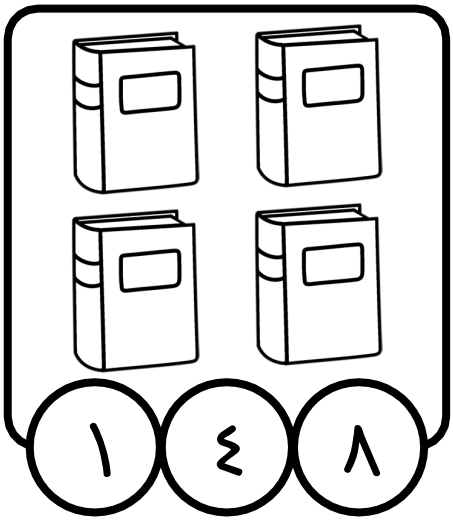

٨ ٤ ١

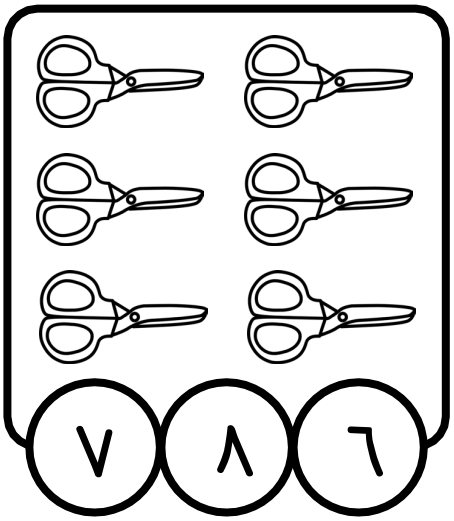

٦ ٨ ٧

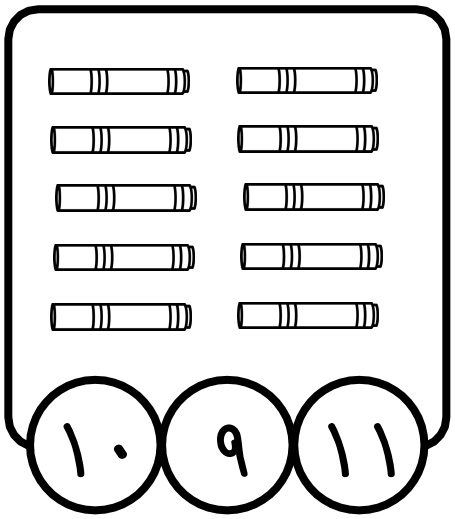

١١ ٩ ١٠

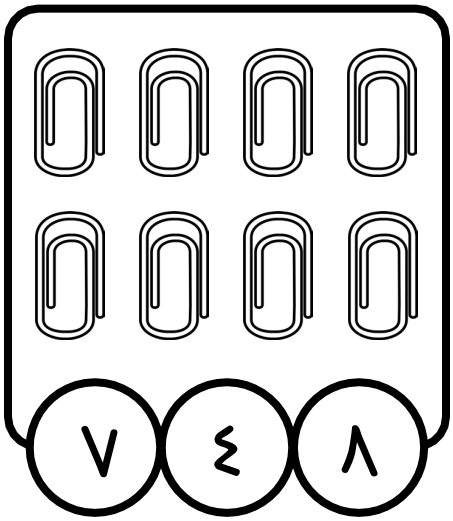

٨ ٤ ٧

اعداد المعلمة : نوره الرشود

مراجعة الوحدة الثالثة

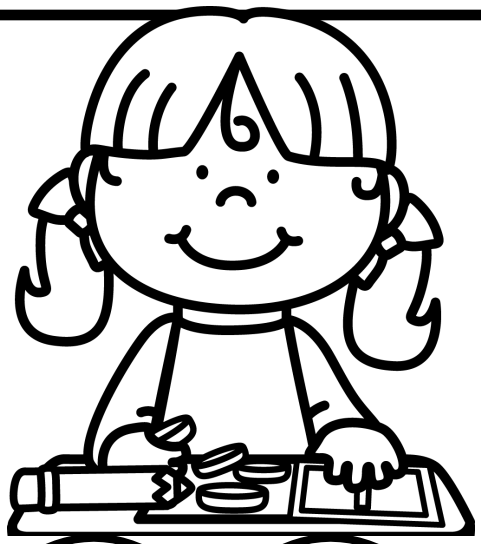

أكمل سلاسل الأعداد

	٤			١	٠
١٠	٩				٥
١٢		١٠	٩		
	٨		٦	٥	
	١١			٨	٧
	٦	٥			٢

اعداد المعلمة : نوره الرشود

مراجعة الوحدة الثالثة

عد و اكتب رمز العدد ..

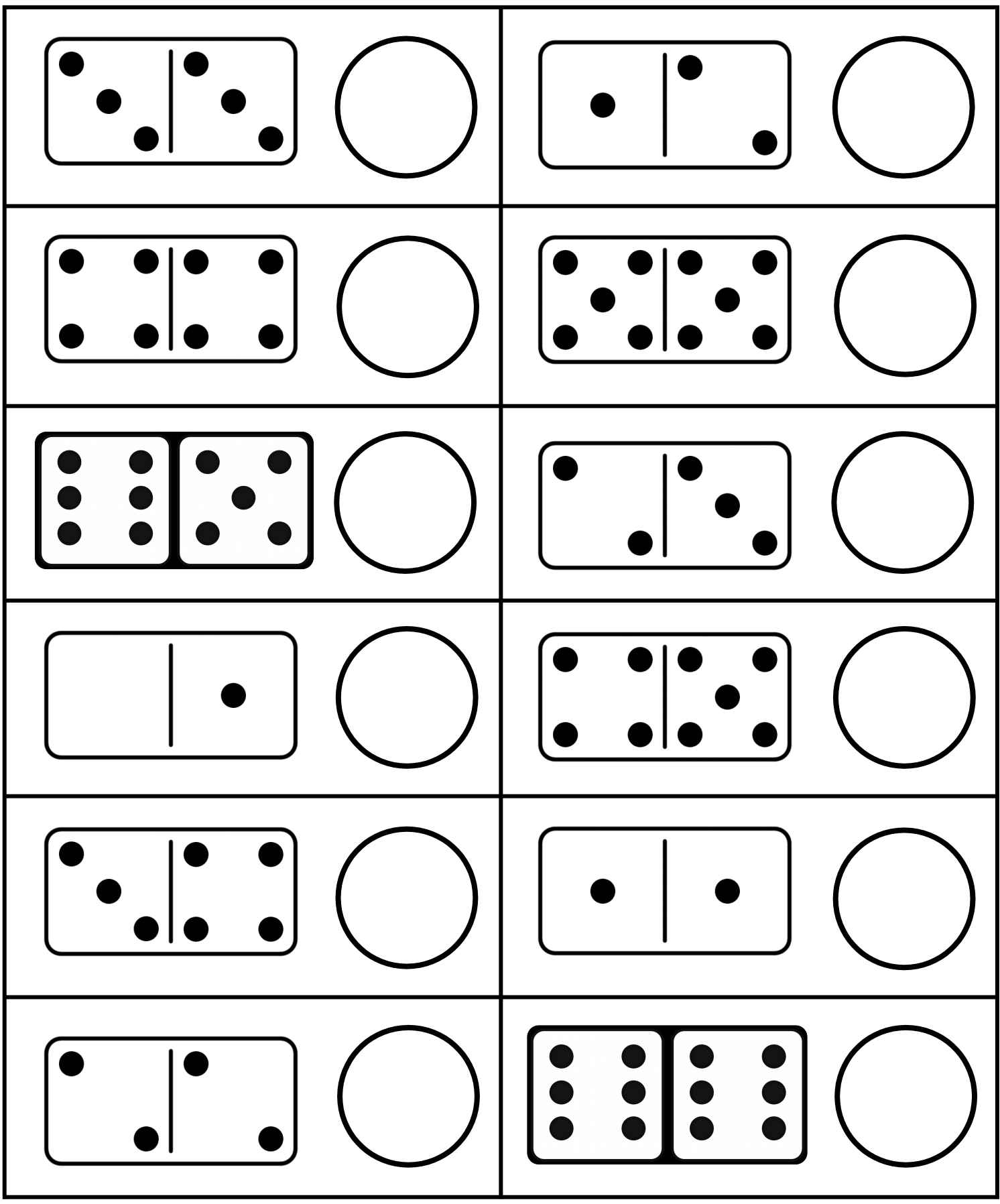

اعداد المعلمة : نوره الرشود

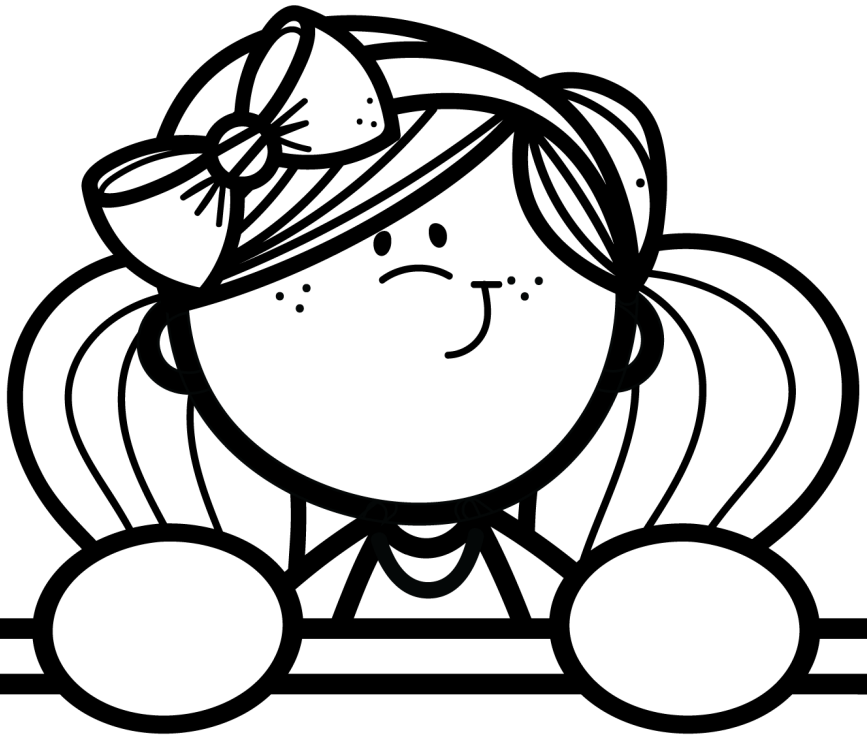

الوحدة الرابعة

الجمع و الطرح بالأعداد ١، ٢، ٣
بناتج لا يزيد عن العدد ١٢

الجمع بالعدد ١

أوجد الناتج

١

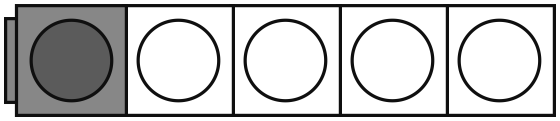

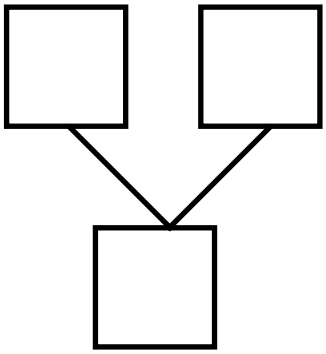

_____ + _____ = _____

٢

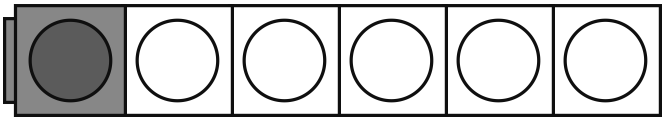

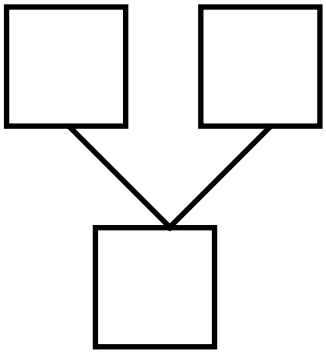

_____ + _____ = _____

٣

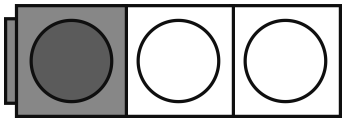

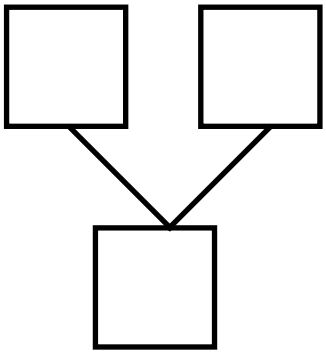

_____ + _____ = _____

٤

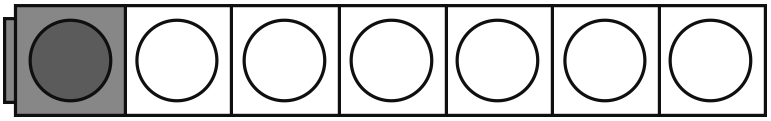

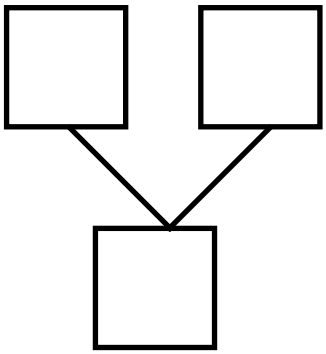

_____ + _____ = _____

اعداد المعلمة : نوره الرشود

الجمع بالعدد ١

استخدم خط الأعداد لتجمع

٢ + ١ = ___

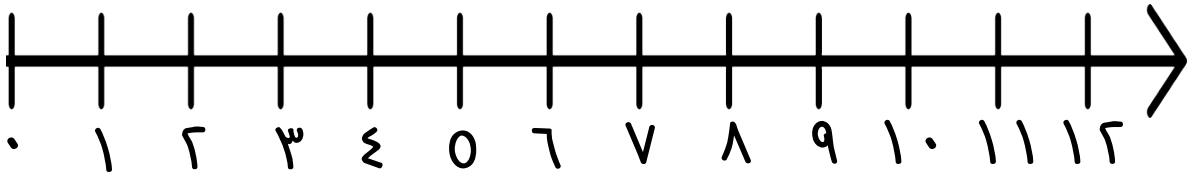

٧ + ١ = ___

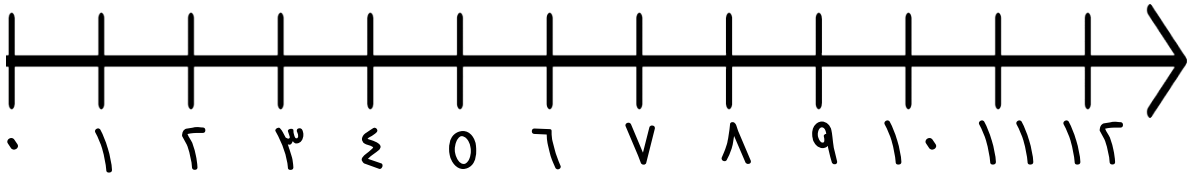

٩ + ١ = ___

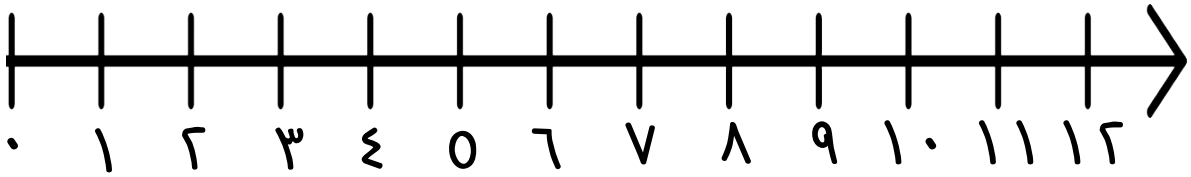

٤ + ١ = ___

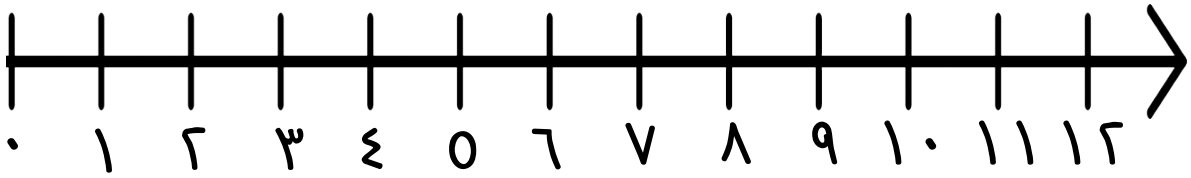

اعداد المعلمة : نوره الرشود

الجمع بالعدد ٢

أوجد الناتج

١

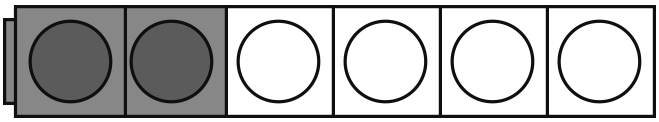

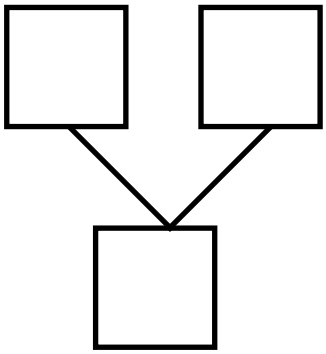

_____ + _____ = _____

٢

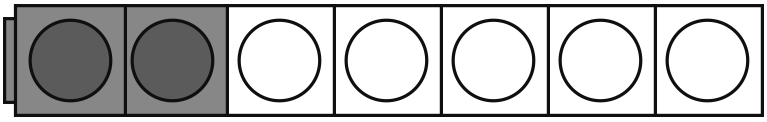

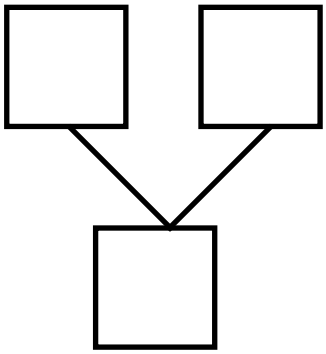

_____ + _____ = _____

٣

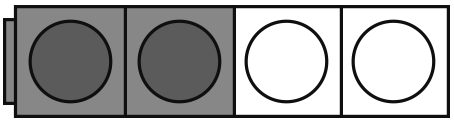

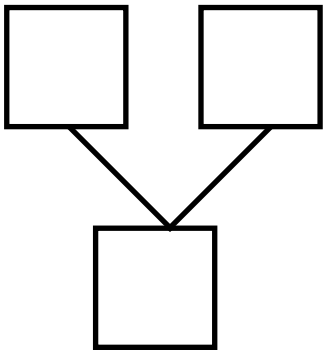

_____ + _____ = _____

٤

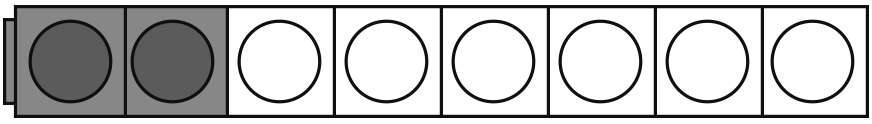

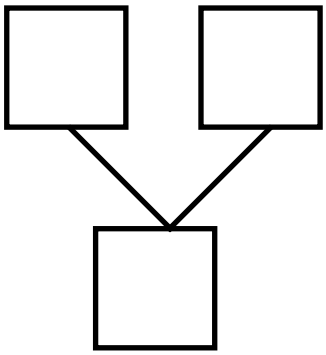

_____ + _____ = _____

اعداد المعلمة : نوره الرشود

الجمع بالعدد ٢

استخدم خط الأعداد لتجمع

٨ + ٢ = ___

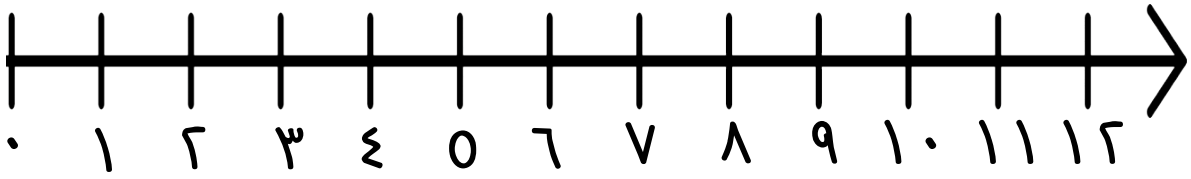

٧ + ٢ = ___

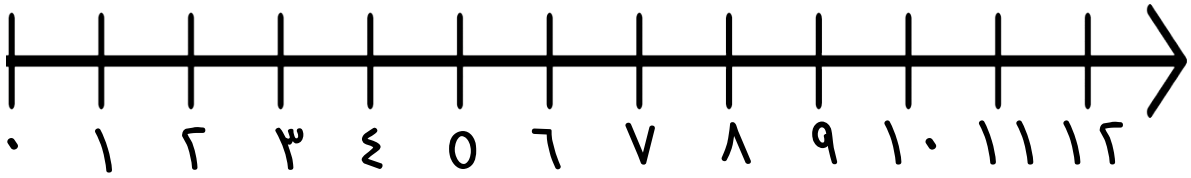

٩ + ٢ = ___

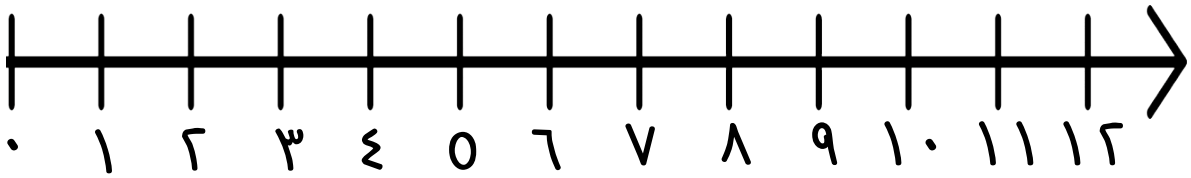

١ + ٢ = ___

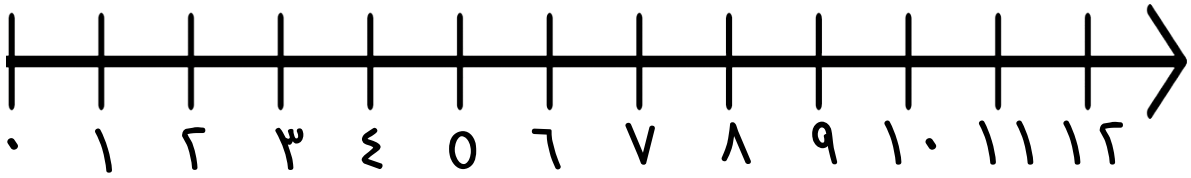

اعداد المعلمة : نوره الرشود

الجمع بالعدد ٣

أوجد الناتج

١

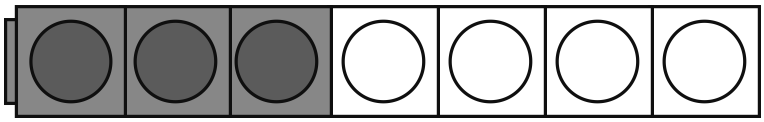

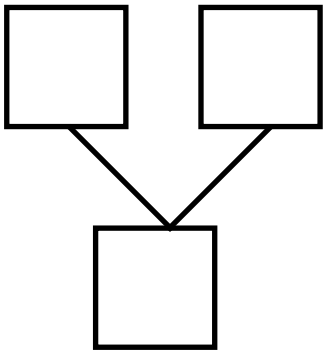

_____ = _____ + _____

٢

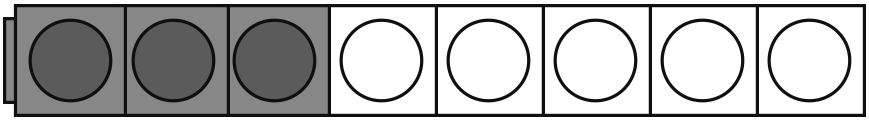

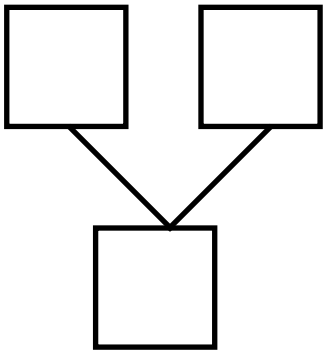

_____ = _____ + _____

٣

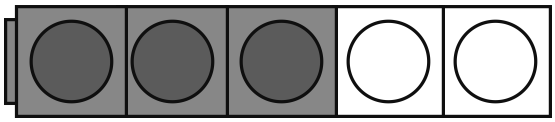

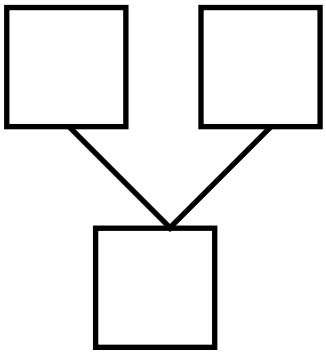

_____ = _____ + _____

٤

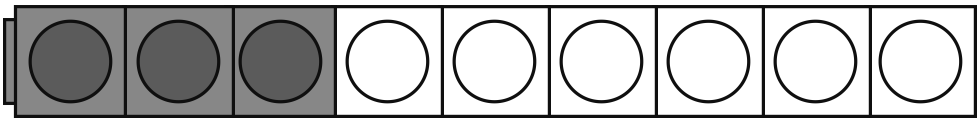

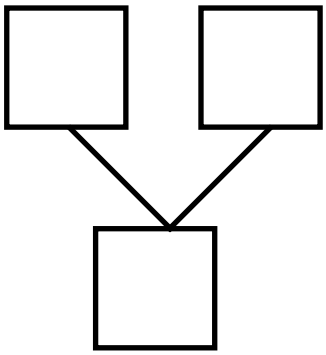

_____ = _____ + _____

اعداد المعلمة : نوره الرشود

الجمع بالعدد ٣

اكتب عبارة الجمع ثم أوجد الناتج

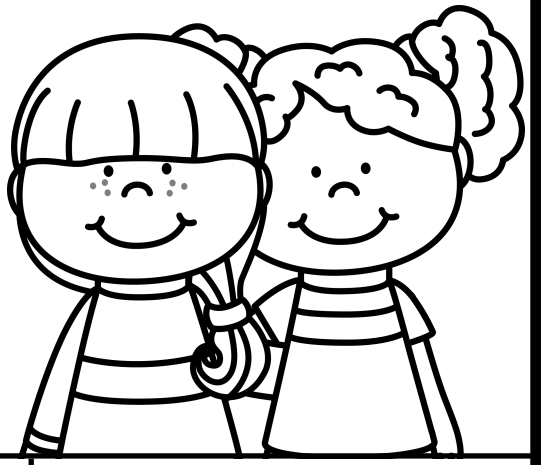

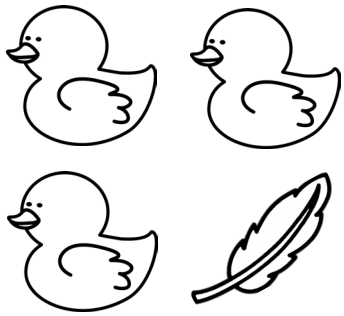

_____ + _____ = ☐

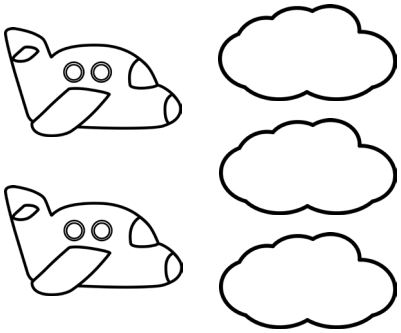

_____ + _____ = ☐

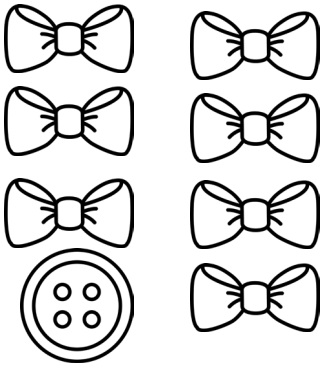

_____ + _____ = ☐

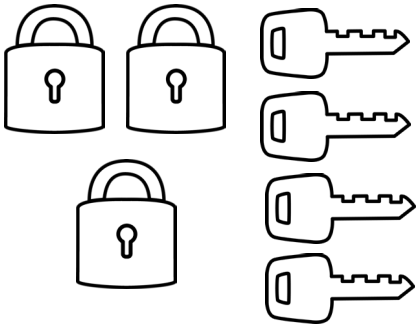

_____ + _____ = ☐

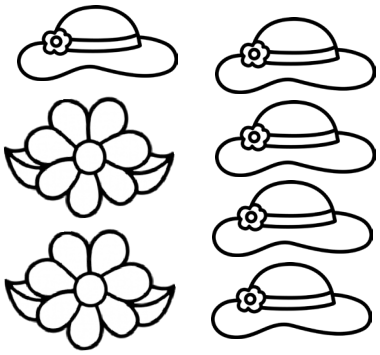

_____ + _____ = ☐

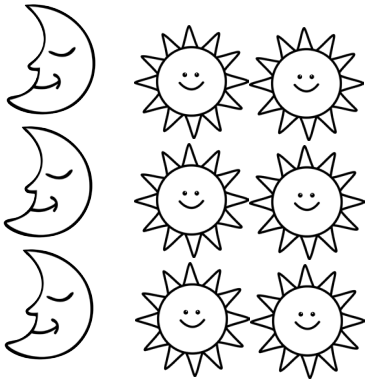

_____ + _____ = ☐

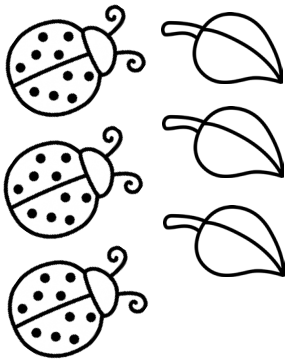

_____ + _____ = ☐

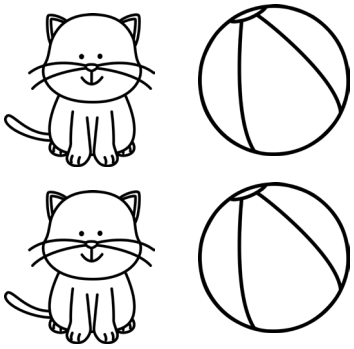

_____ + _____ = ☐

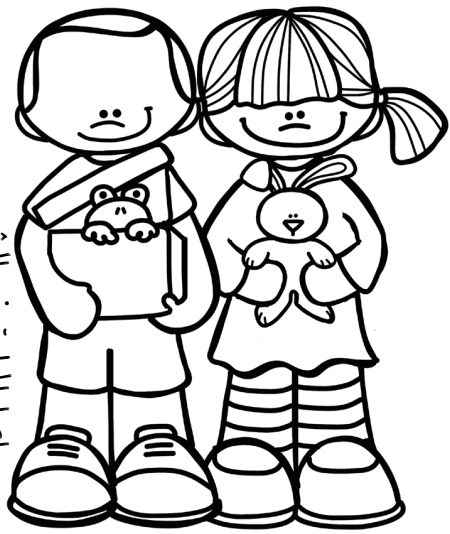

اعداد المعلمة : نوره الرشود

طرح العدد ١

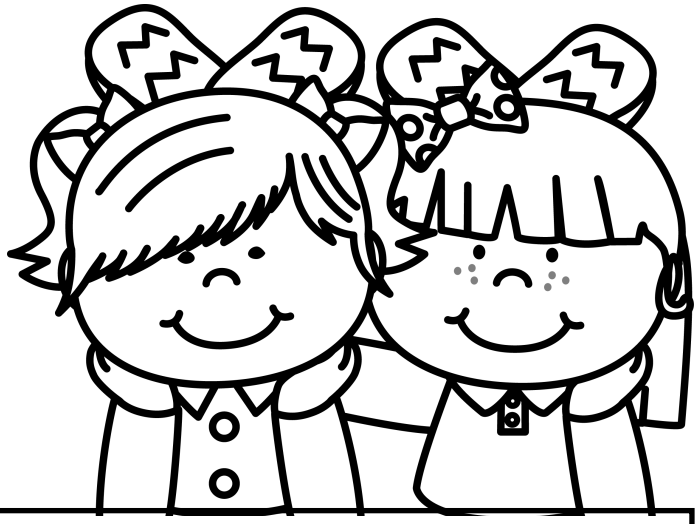

اشطب ثم اكتب الباقي

٢ - ١ = ___	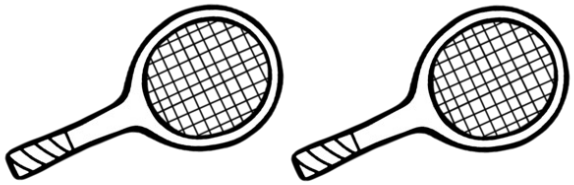
٣ - ١ = ___	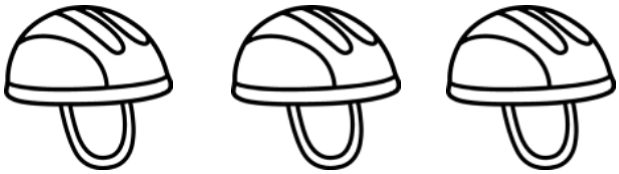
٤ - ١ = ___	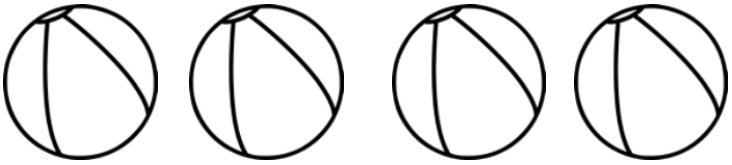
٦ - ١ = ___	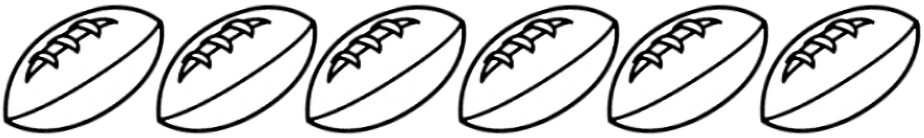
٥ - ١ = ___	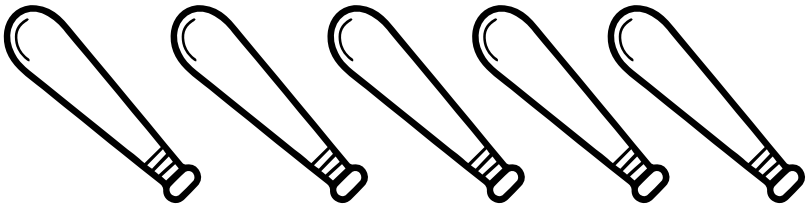
١٢ - ١ =	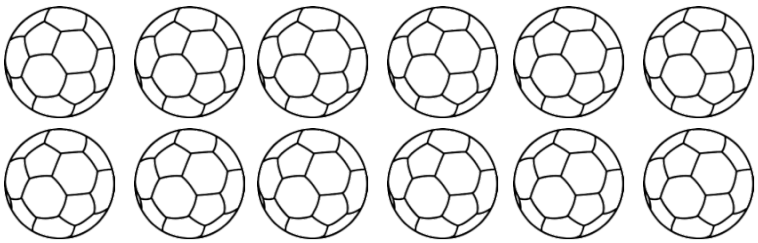

اعداد المعلمة : نوره الرشود

طرح العدد ١

استخدم خط الأعداد لتطرح

٢ - ١ = ___

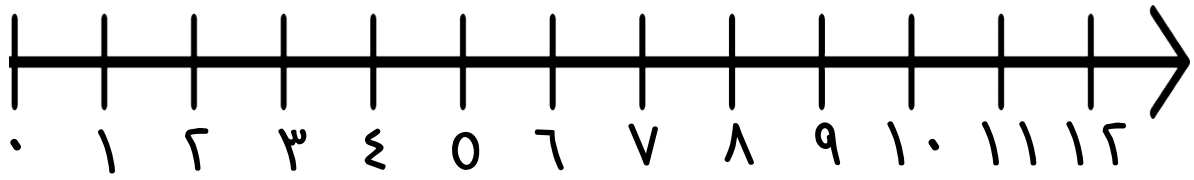

٧ - ١ = ___

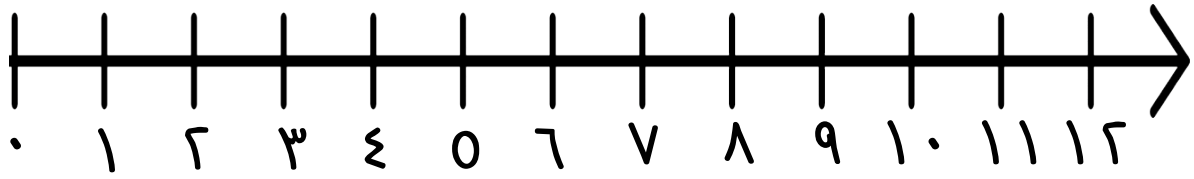

٩ - ١ = ___

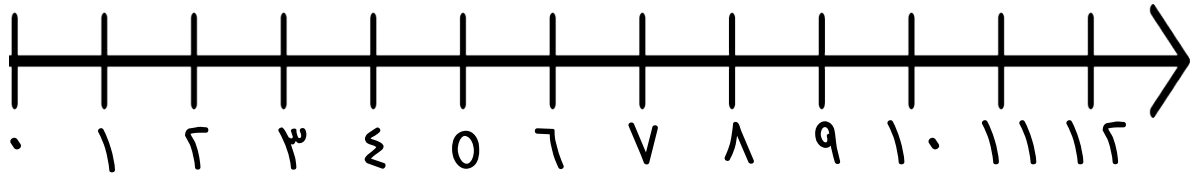

٤ - ١ = ___

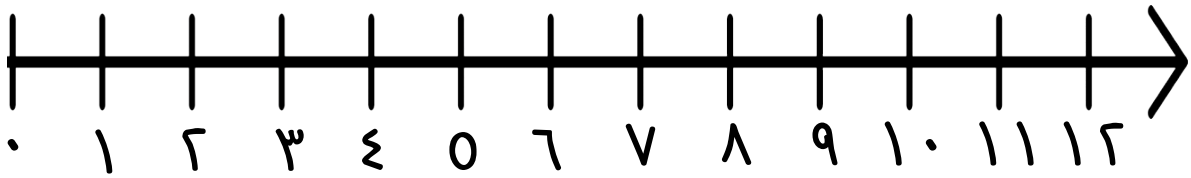

اعداد المعلمة : نوره الرشود

طرح العدد ٢

أكمل

١

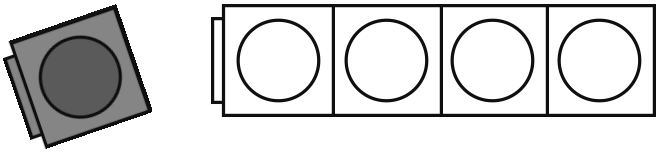

_____ = _____ - _____

٢

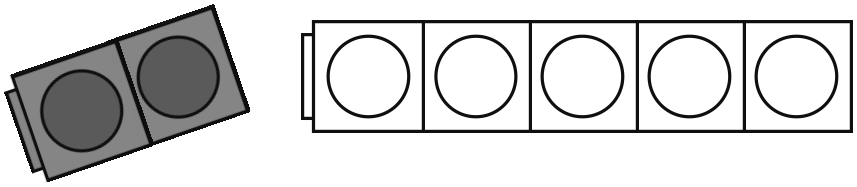

_____ = _____ - _____

٣

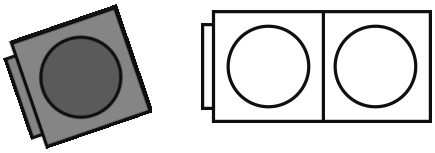

_____ = _____ - _____

٤

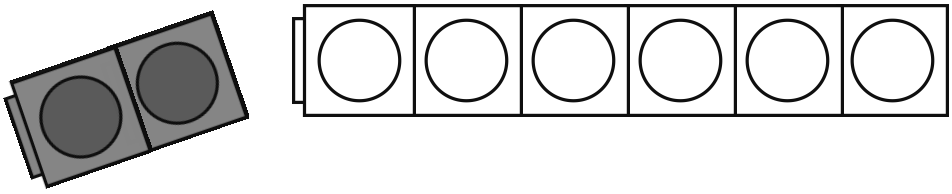

_____ = _____ - _____

اعداد المعلمة : نوره الرشود

طرح العدد ٢

استخدم خط الأعداد لتطرح

٥ - ٢ = ___

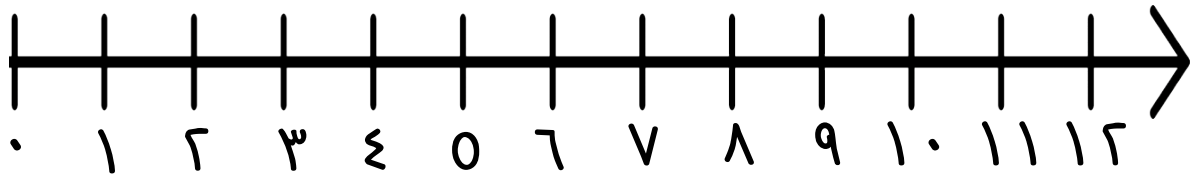

٧ - ٢ = ___

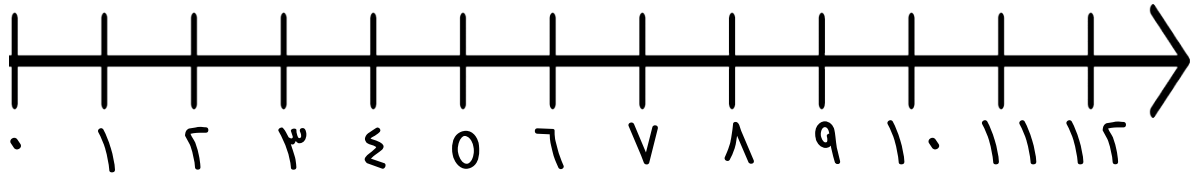

٨ - ٢ = ___

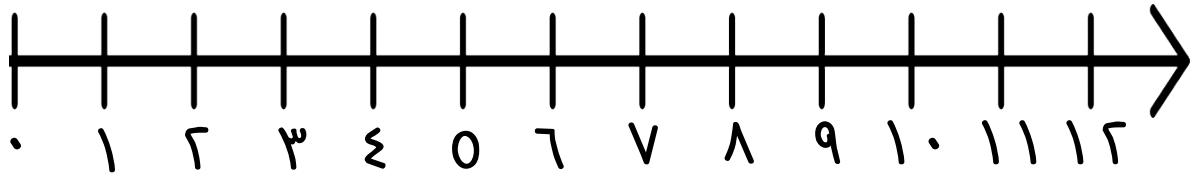

٤ - ٢ = ___

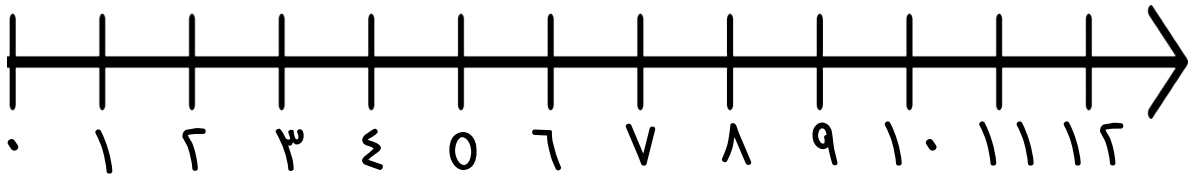

اعداد المعلمة : نوره الرشود

طرح العدد ٣

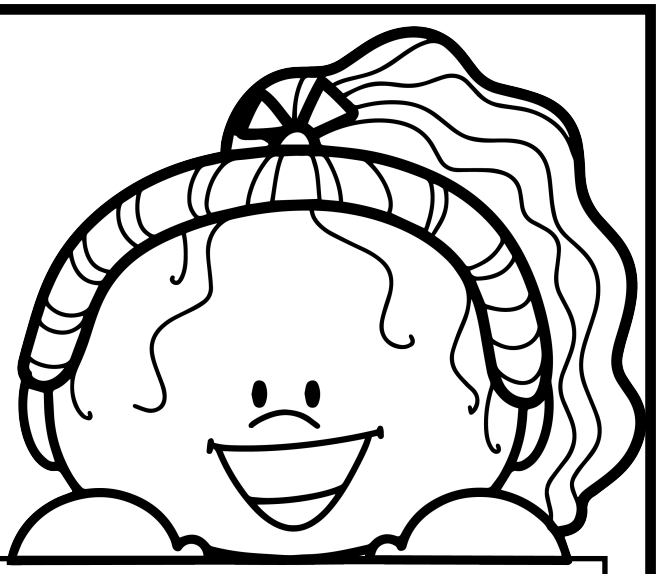

اشطب ثم اكتب الباقي

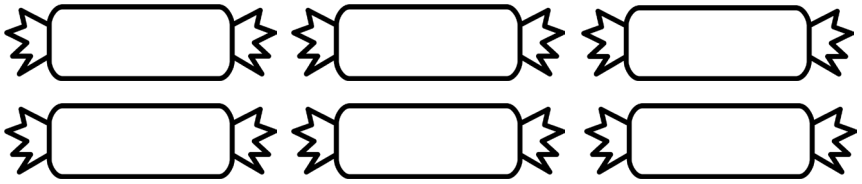

٦ - ٣ = ___

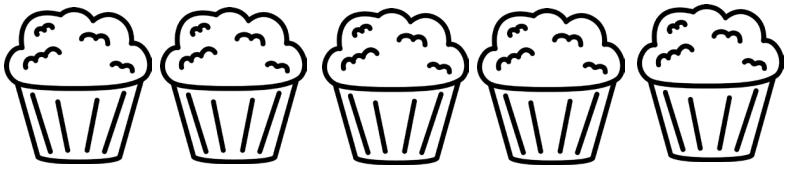

٥ - ١ = ___

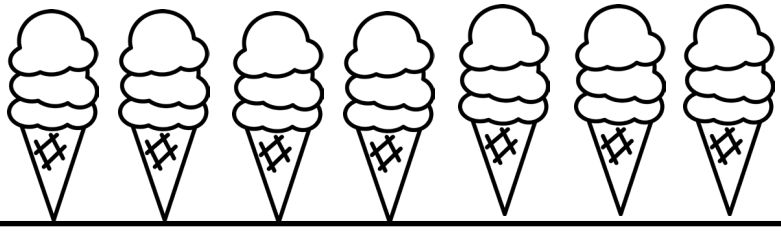

٧ - ٢ = ___

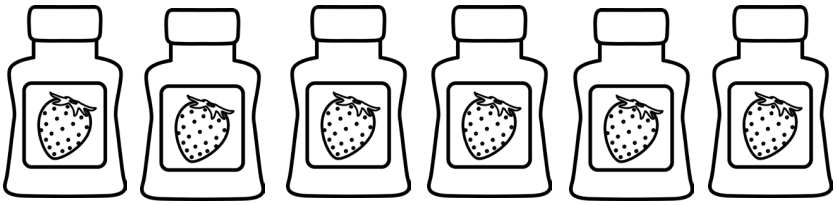

٦ - ١ = ___

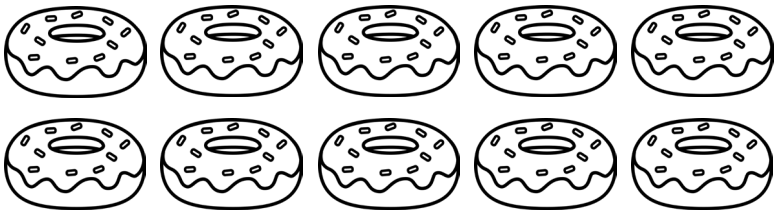

١٠ - ٣ = ___

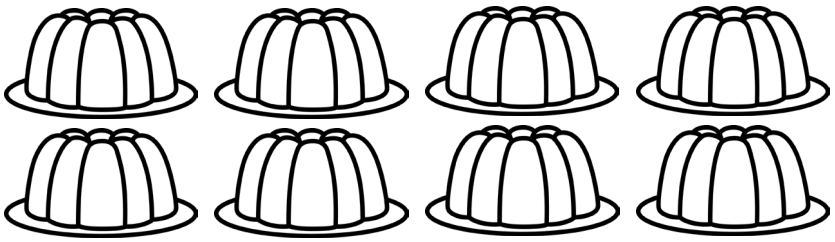

٨ - ٢ = ___

اعداد المعلمة : نوره الرشود

طرح العدد ٣

استخدم خط الأعداد لتطرح

٧ - ٣ = ___

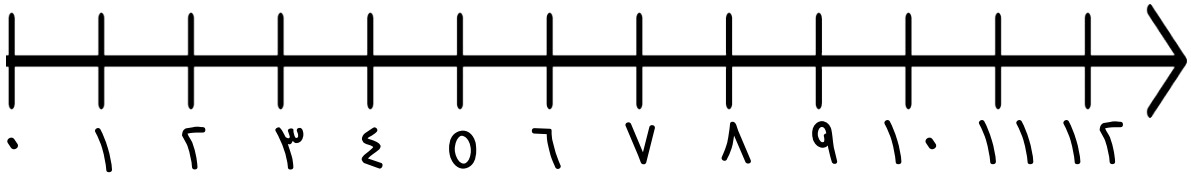

٨ - ٢ = ___

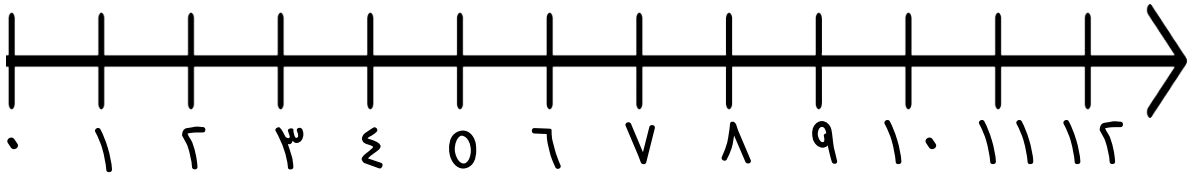

٩ - ٣ = ___

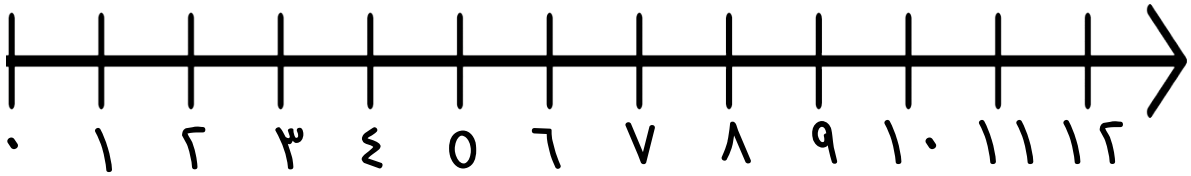

١١ - ٣ = ___

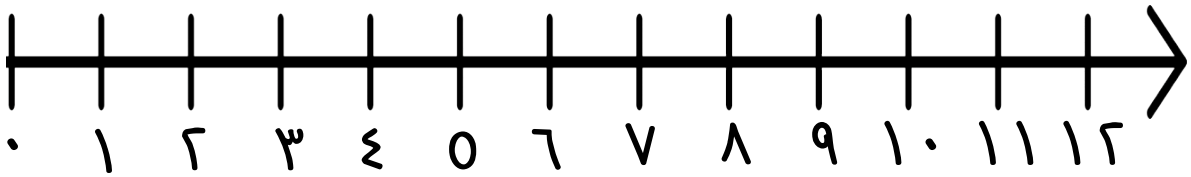

اعداد المعلمة : نوره الرشود

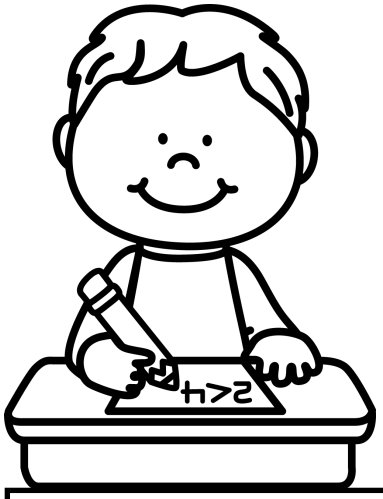

جمع و طرح بالأعداد ١، ٢، ٣

صل عبارة الطرح بما يناسبها من عبارة الجمع ذات الصلة

٨ - ٢ = ٦	٧ + ٢ = ٩
٩ - ٢ = ٧	٨ + ٢ = ١٠
٤ - ١ = ٣	٦ + ٢ = ٨
٧ - ٣ = ٤	٣ + ١ = ٤
١٠ - ٢ = ٨	٤ + ٣ = ٧

اعداد المعلمة : نوره الرشود

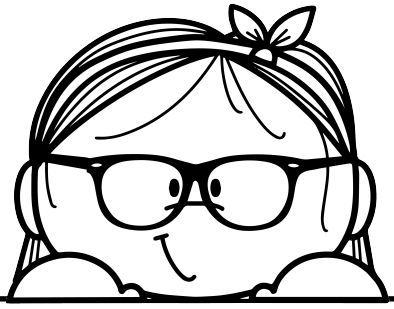

القاعدة

أوجد الناتج .. استخدم القاعدة

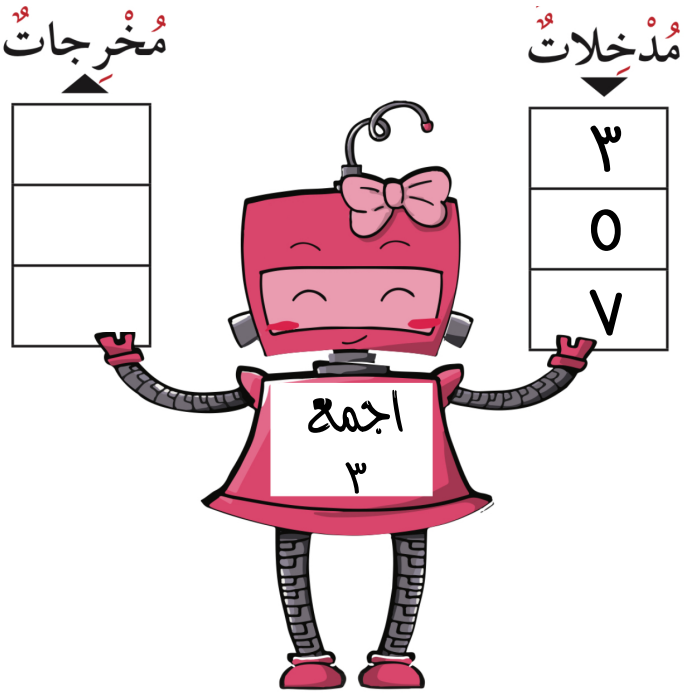

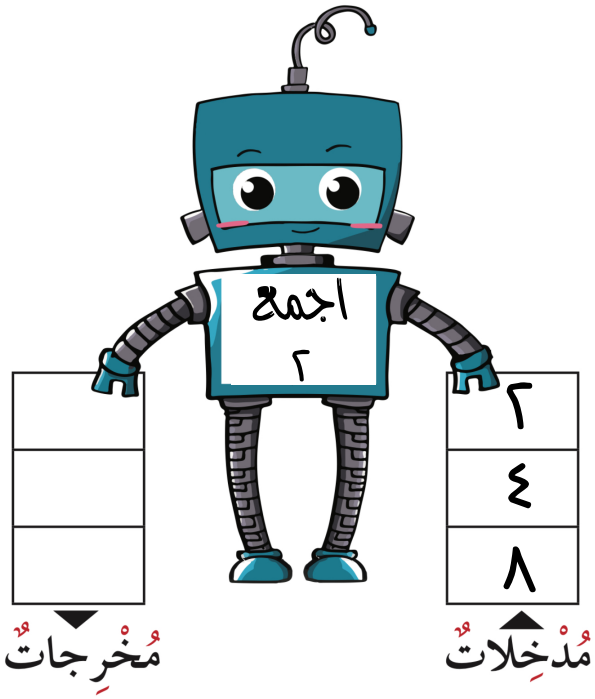

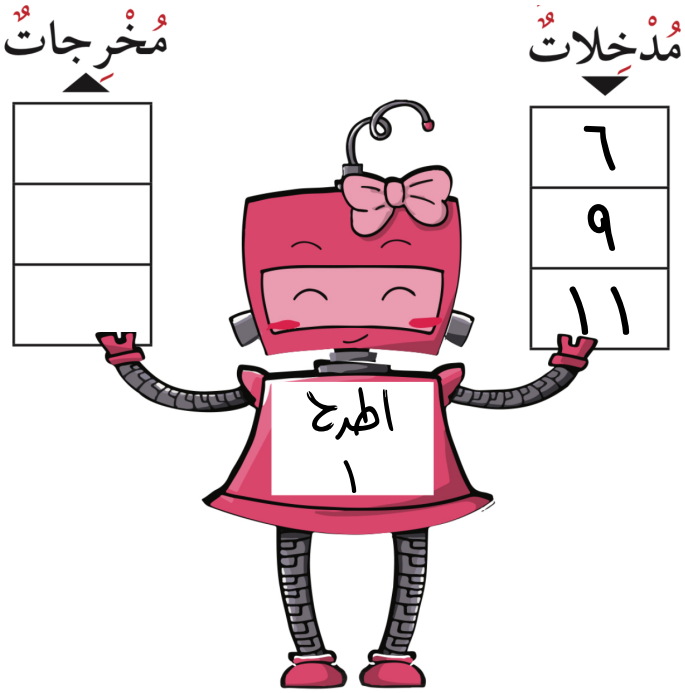

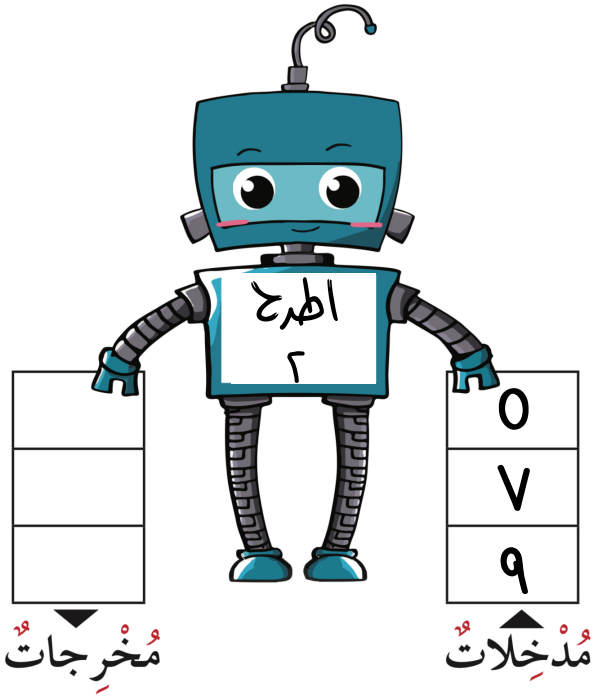

اعداد المعلمة : نوره الرشود

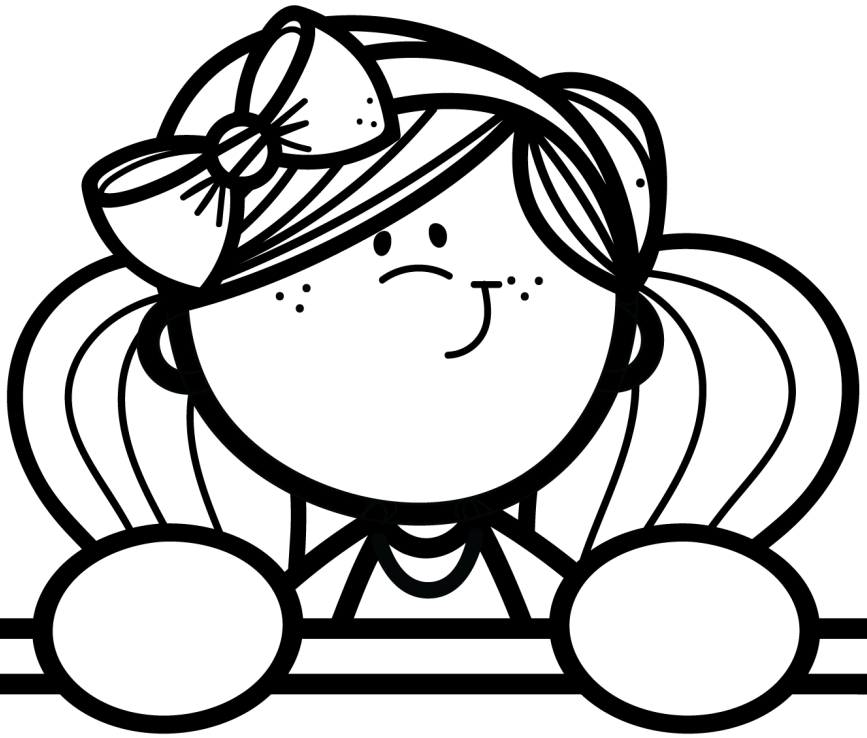

الوحدة الخامسة

الجمع و الطرح بالعددين ٤ ، ٥ بناتج
لا يزيد عن العدد ١٢

الجمع بالعدد ٤

اكتب العبارة ثم أوجد الناتج

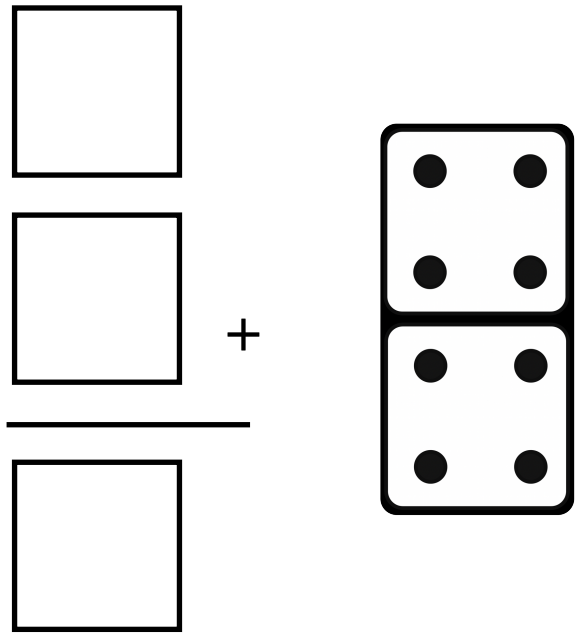

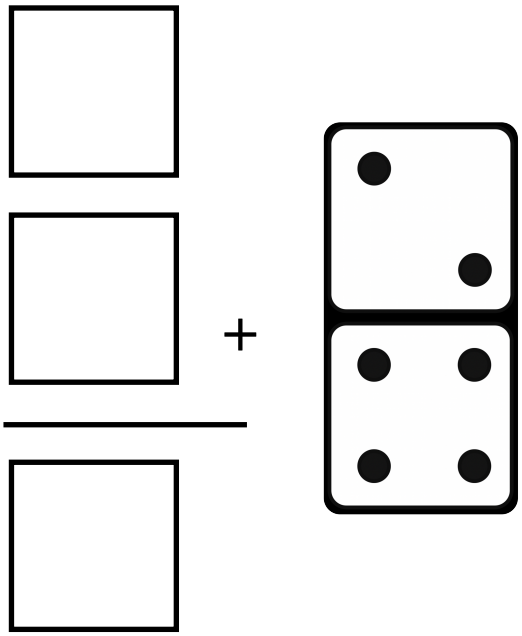

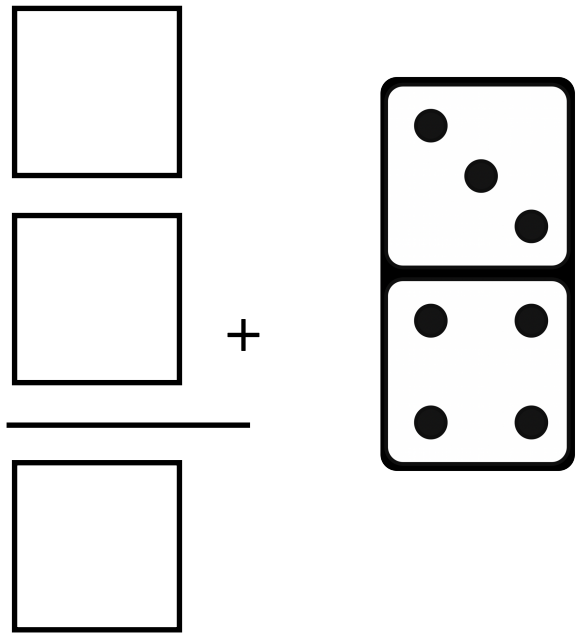

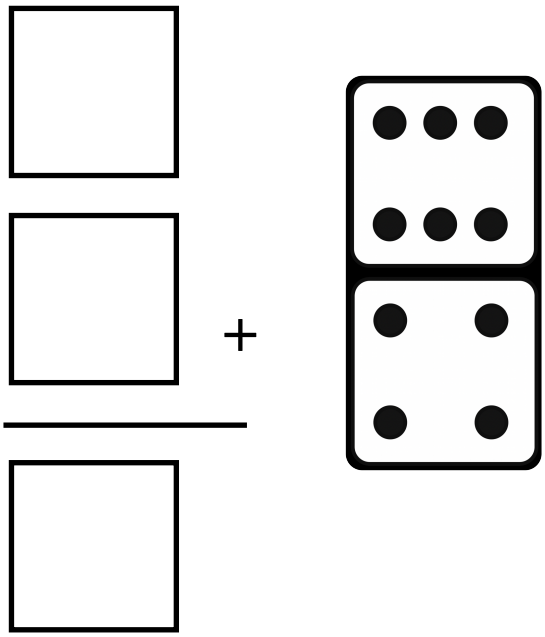

اعداد المعلمة : نوره الرشود

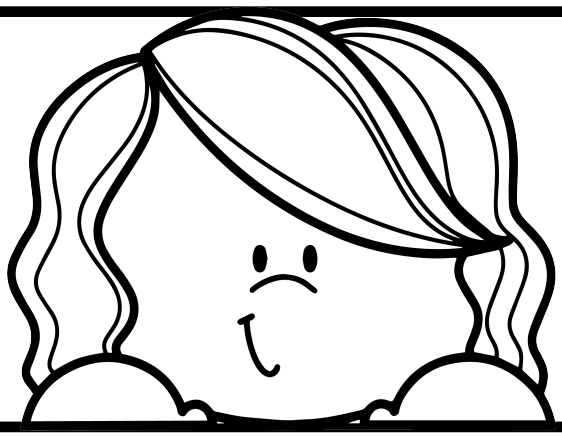

طرح العدد ٤

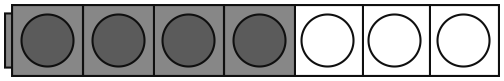

أكمل كما في المثال

٣ + ٤ = ٧

٧ - ٤ = ٣

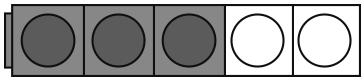

____ + ____ = ____

____ - ____ = ____

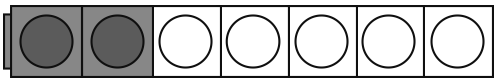

____ + ____ = ____

____ - ____ = ____

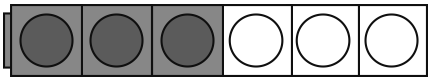

____ + ____ = ____

____ - ____ = ____

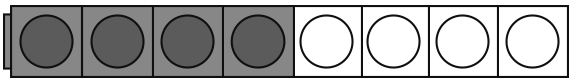

____ + ____ = ____

____ - ____ = ____

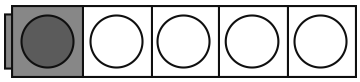

____ + ____ = ____

____ - ____ = ____

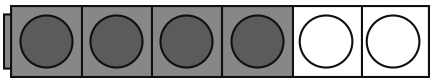

____ + ____ = ____

____ - ____ = ____

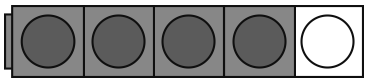

____ + ____ = ____

____ - ____ = ____

اعداد المعلمة : نوره الرشود

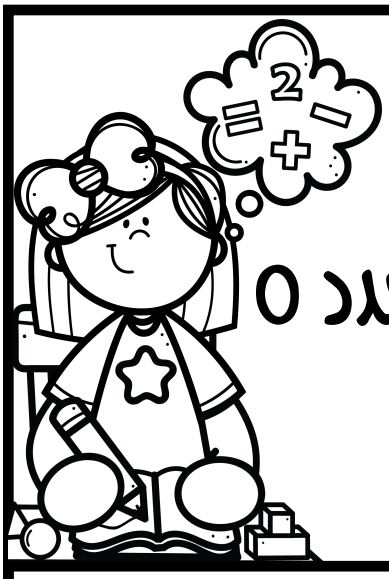

الجمع بالعدد ٥

أكمل..

٥ ، ☐ = ٨	٦ ، ☐ = ٩
٢ ، ☐ = ٤	١ ، ☐ = ٥
٥ ، ☐ = ١٠	٦ ، ☐ = ١١
٣ ، ☐ = ٧	

اعداد المعلمة : نوره الرشود

طرح العدد ٥

اكتب عبارة الطرح التي تعبر عن الأمثلة التالية

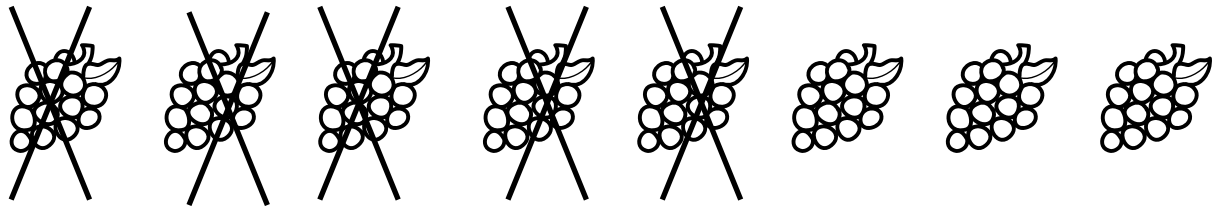

_____ = _____ - _____

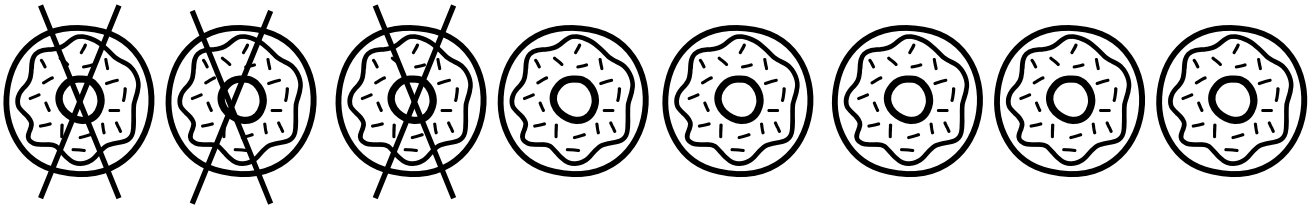

_____ = _____ - _____

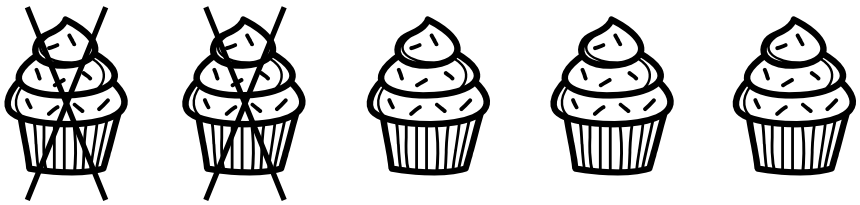

_____ = _____ - _____

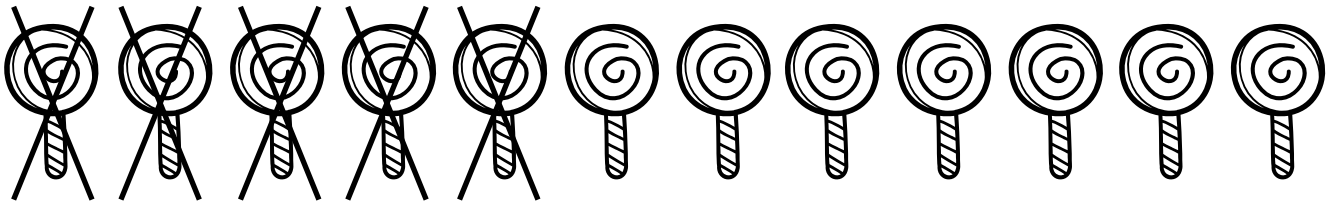

_____ = _____ - _____

اعداد المعلمة : نوره الرشود

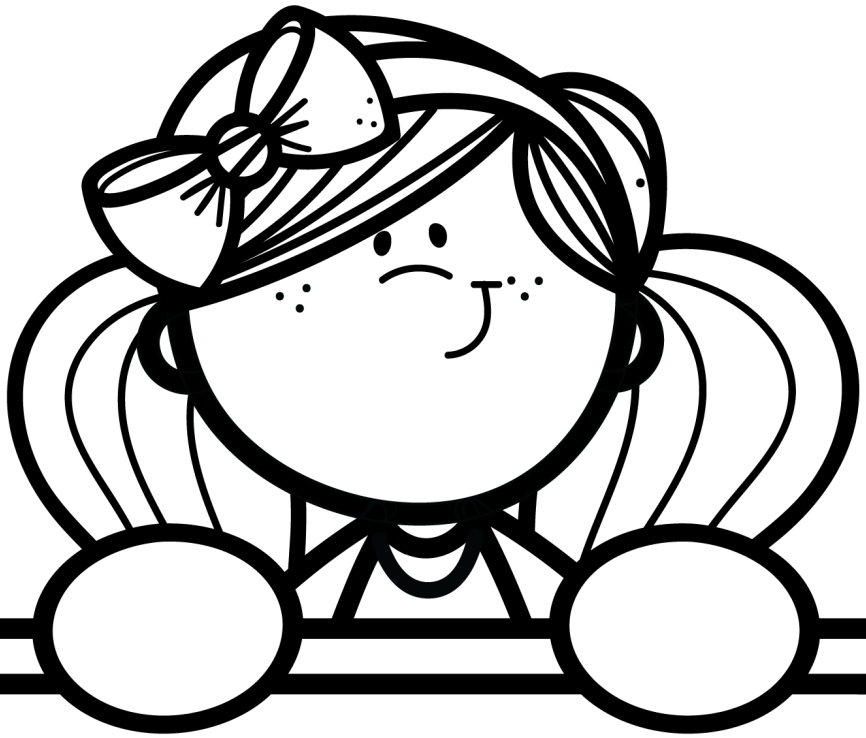

الوحدة السادسة

الجمع و الطرح بالأعداد
٦،٧،٨،٩، ٠ بناتج لا يزيد عن العدد
١٢

الجمع بالعدد ٦

لون حسب الناتج..

٧ = أخضر
٨ = أحمر
٩ = أصفر
١٠ = أزرق

٣ + ٤

٢ + ٦

٥ + ٣

٥ + ٥

٤ + ٤

١ + ٦

٨ + ١

٣ + ٦

٢ + ٥

٨ + ١

٧ + ٣

٨ + ٢

٤ + ٥

١ + ٦

١ + ٦

٧ + ١

٤ + ٦

٧ + ٢

اعداد المعلمة : نوره الرشود

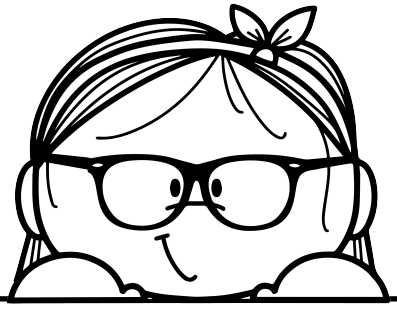

طرح العدد ٦

أوجد الناتج .. استخدم القاعدة

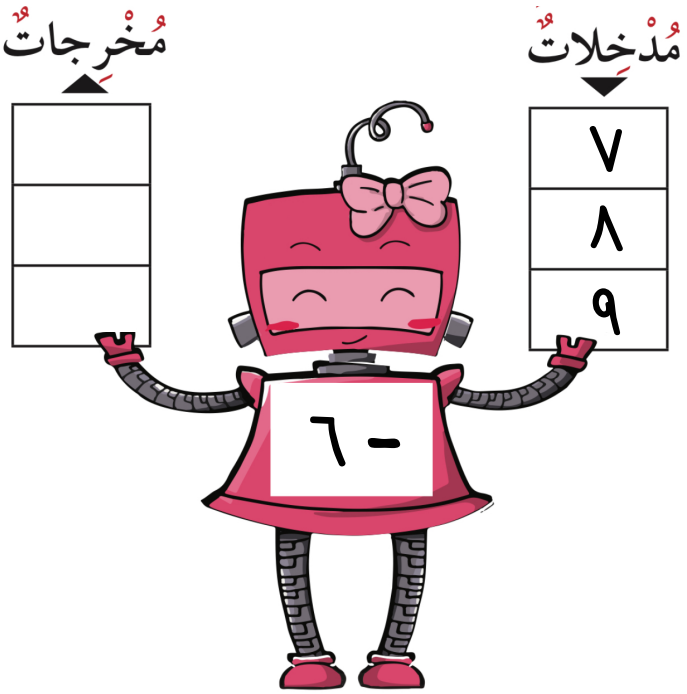

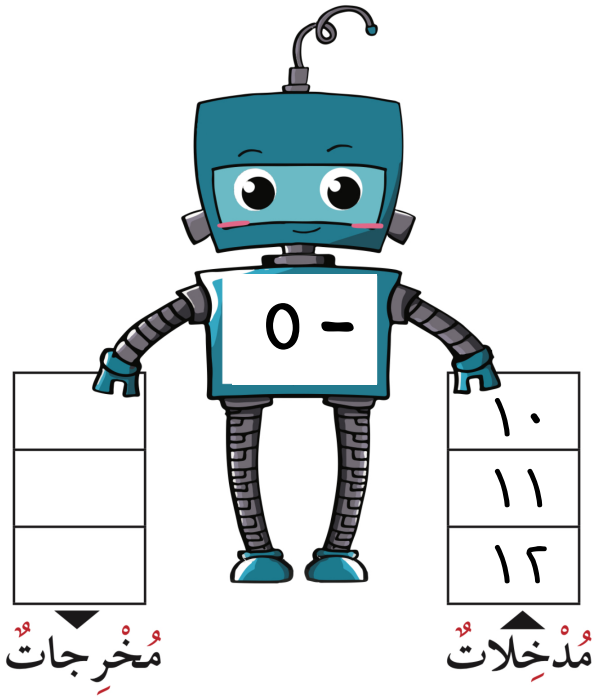

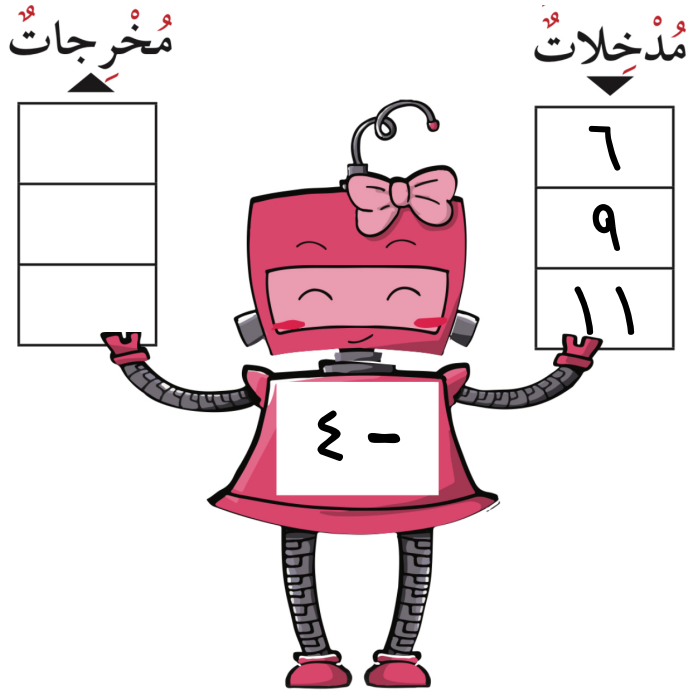

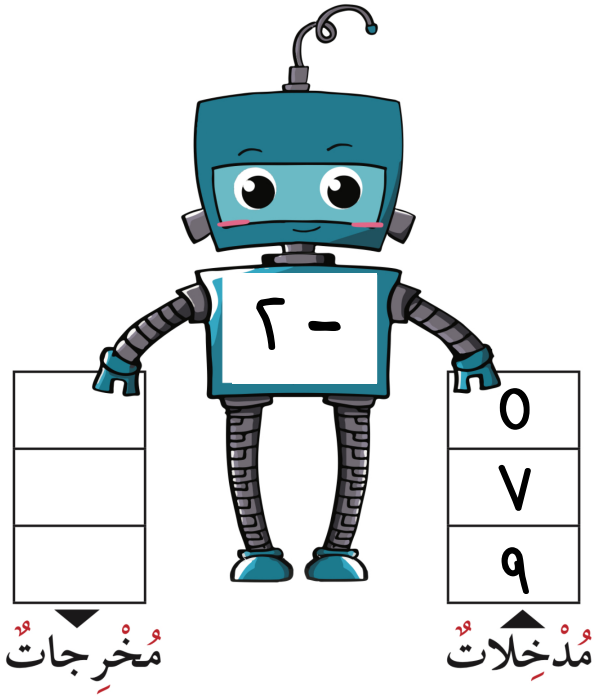

اعداد المعلمة : نوره الرشود

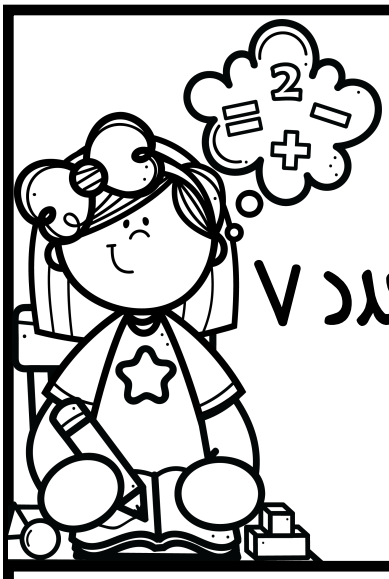

الجمع بالعدد ٧

أكمل..

٣ ☐ → ١٠

٥ ☐ → ٩

٦ ☐ → ١٢

٤ ☐ → ١١

٥ ☐ → ١٠

٦ ☐ → ٨

٤ ☐ → ٧

اعداد المعلمة : نوره الرشود

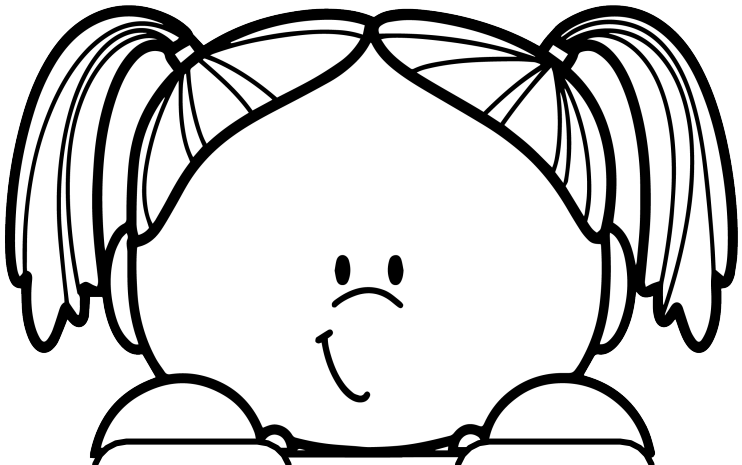

طرح العدد ٧

لون تعبير الطرح الصحيح لكل ناتج..

٤	٥	٢	٣
١١ – ٧	١٠ – ٥	١٢ – ٤	٧ – ٤
٦ – ٢	١٢ – ٤	٩ – ٧	٩ – ٣
٨ – ٣	١٠ – ٥	٥ – ١	٦ – ٣
٧ – ٣	١٢ – ٧	٤ – ٢	١٢ – ٥

اعداد المعلمة : نوره الرشود

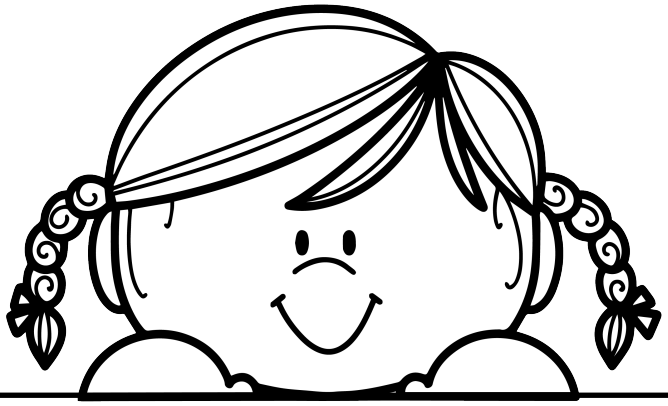

الجمع بالعدد ٨

استكمل رسم العناصر لتمثيل عبارة الجمع

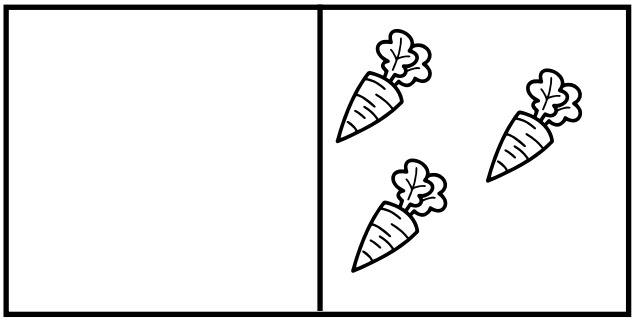

٣ + ٨ = ١١

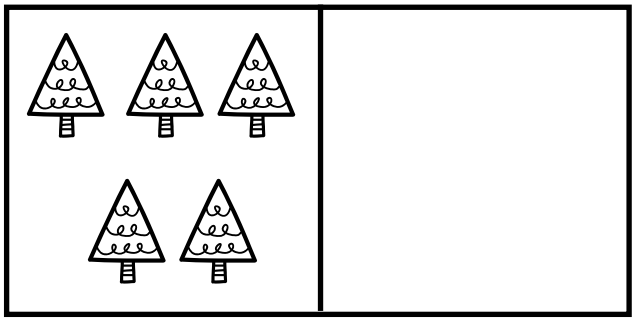

٥ + ٥ = ١٠

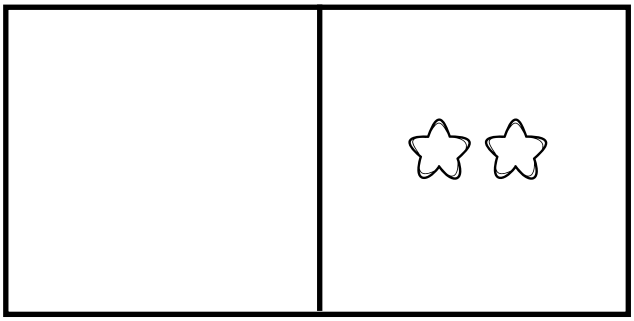

٢ + ٨ = ١٠

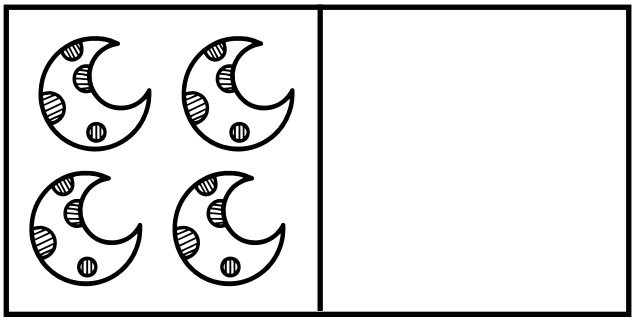

٥ + ٤ = ٩

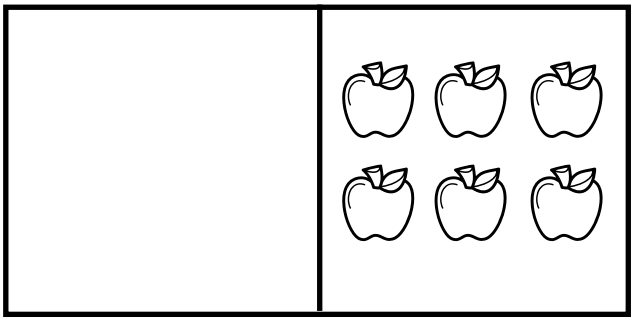

٦ + ٦ = ١٢

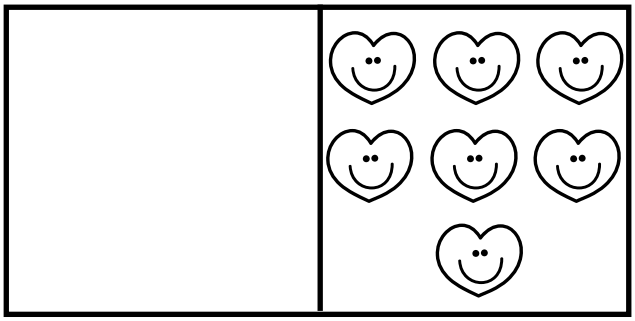

٧ + ٤ = ١١

اعداد المعلمة : نوره الرشود

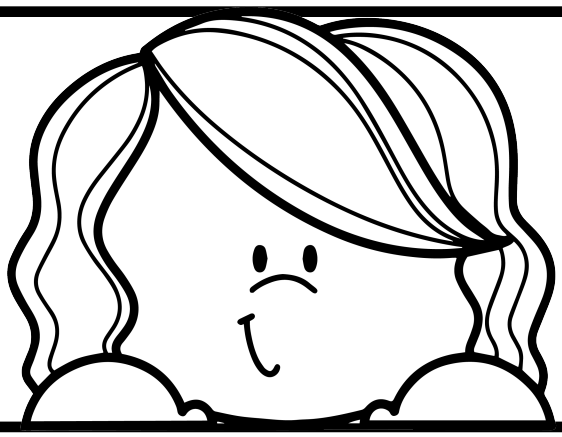

طرح العدد ٨

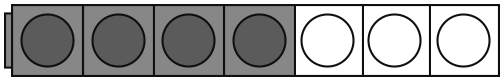

أكمل كما في المثال

٣ + ٤ = ٧

٧ - ٤ = ٣

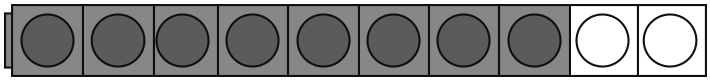

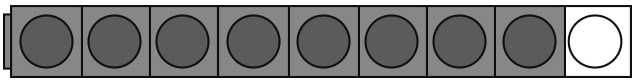

____ + ____ = ____

____ - ____ = ____

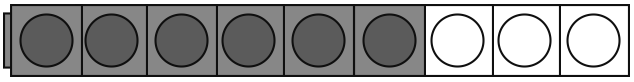

____ + ____ = ____

____ - ____ = ____

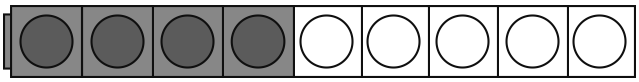

____ + ____ = ____

____ - ____ = ____

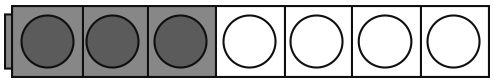

____ + ____ = ____

____ - ____ = ____

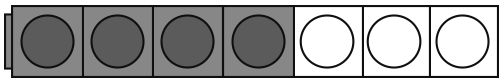

____ + ____ = ____

____ - ____ = ____

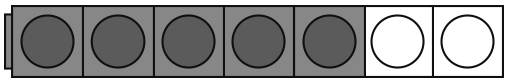

____ + ____ = ____

____ - ____ = ____

____ + ____ = ____

____ - ____ = ____

اعداد المعلمة : نوره الرشود

الجمع بالعدد ٩

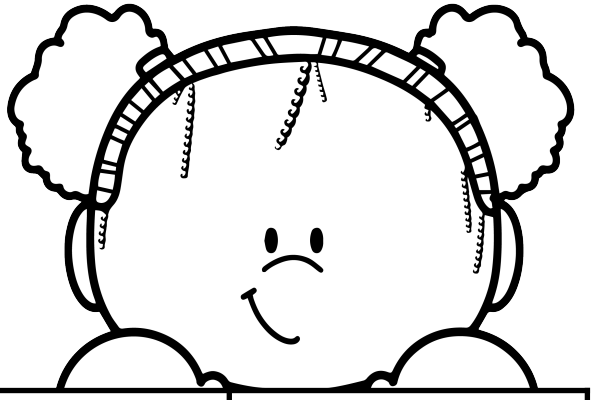

أوجد الناتج

٢ + ٩ _____	٥ + ٧ _____	٦ + ٣ _____	٨ + ١ _____
٤ + ٤ _____	٣ + ٨ _____	٦ + ٤ _____	٥ + ٢ _____
٣ + ٣ _____	٧ + ٤ _____	١ + ٩ _____	٨ + ٢ _____
٢ + ٧ _____	٦ + ٢ _____	٩ + ٣ _____	٥ + ٤ _____
١ + ١ _____	٨ + ٤ _____	٢ + ٩ _____	٢ + ٢ _____

اعداد المعلمة : نوره الرشود

طرح العدد ٩

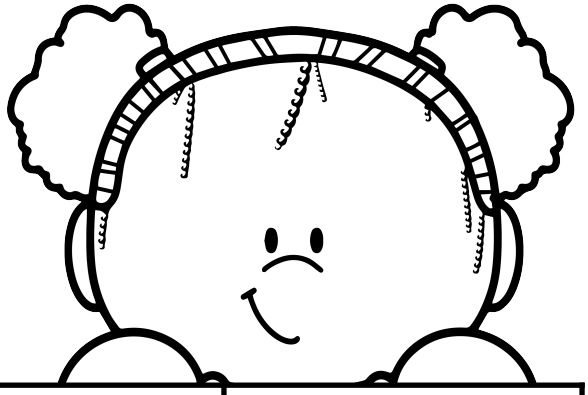

أوجد الناتج

٩ - ١	٥ - ٣	١١ - ٩	٨ - ٦
٧ - ٤	١٢ - ٨	٦ - ٣	١٠ - ٧
٩ - ٣	٨ - ٤	١٢ - ٩	٨ - ٢
٩ - ٧	٧ - ٢	٩ - ٤	٥ - ٤
٤ - ٢	٨ - ٥	٣ - ٢	١٠ - ٥

اعداد المعلمة : نوره الرشود

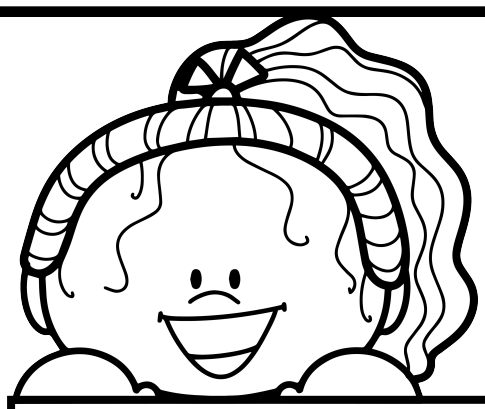

الجمع و الطرح بالعدد صفر

أوجد الناتج

٨ + ٠ = ☐	٤ - ٠ = ☐
٤ + ٠ = ☐	٥ - ٠ = ☐
٩ + ٠ = ☐	١٠ - ٠ = ☐
١٢ + ٠ = ☐	٧ - ٠ = ☐
٦ + ٠ = ☐	٢ - ٠ = ☐
١١ + ٠ = ☐	٩ - ٠ = ☐
١ + ٠ = ☐	٦ - ٠ = ☐

اعداد المعلمة : نوره الرشود