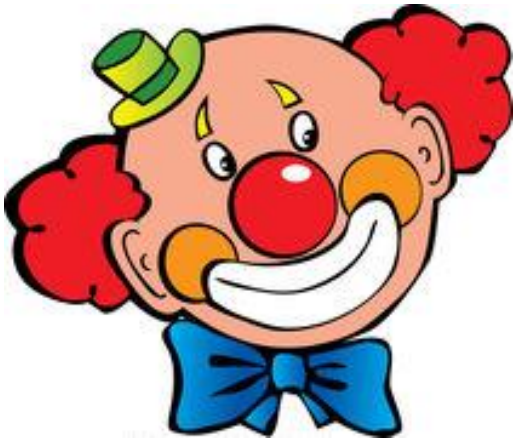

ارسم و ابدع

ارسم وجهاً مستخدماً جميع الأشكال التي تعلمتها

مراجعة

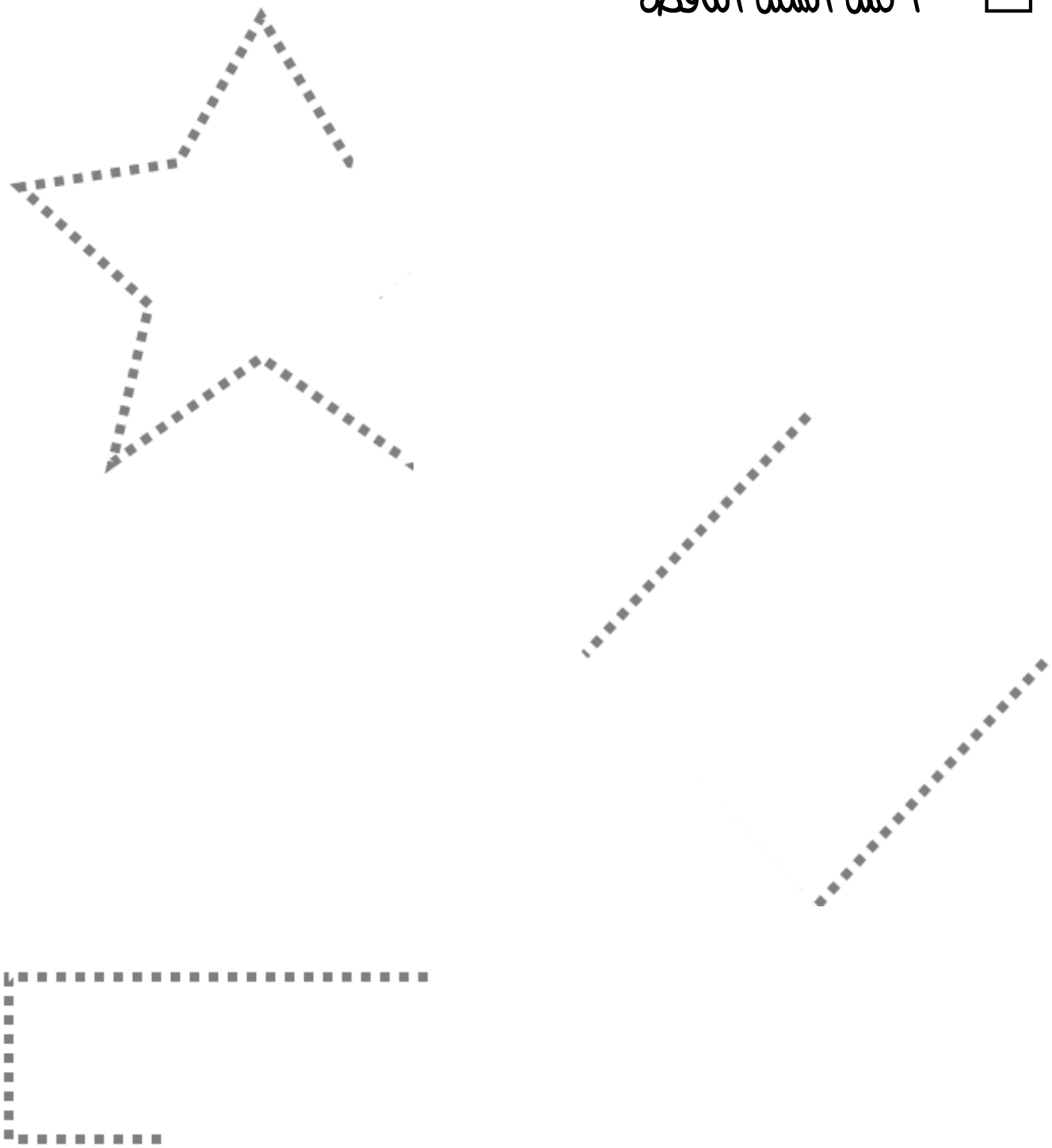

أكمل الشكل الناقص

مراجعة

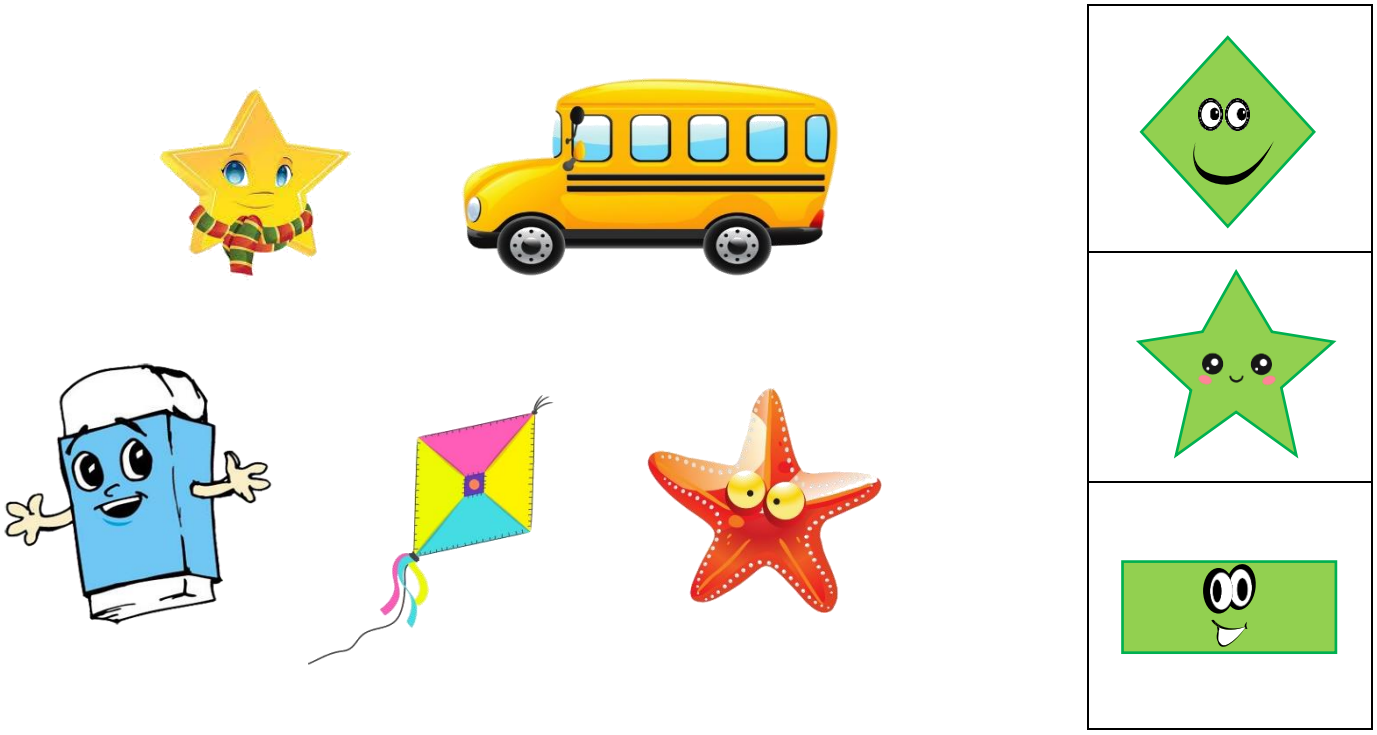

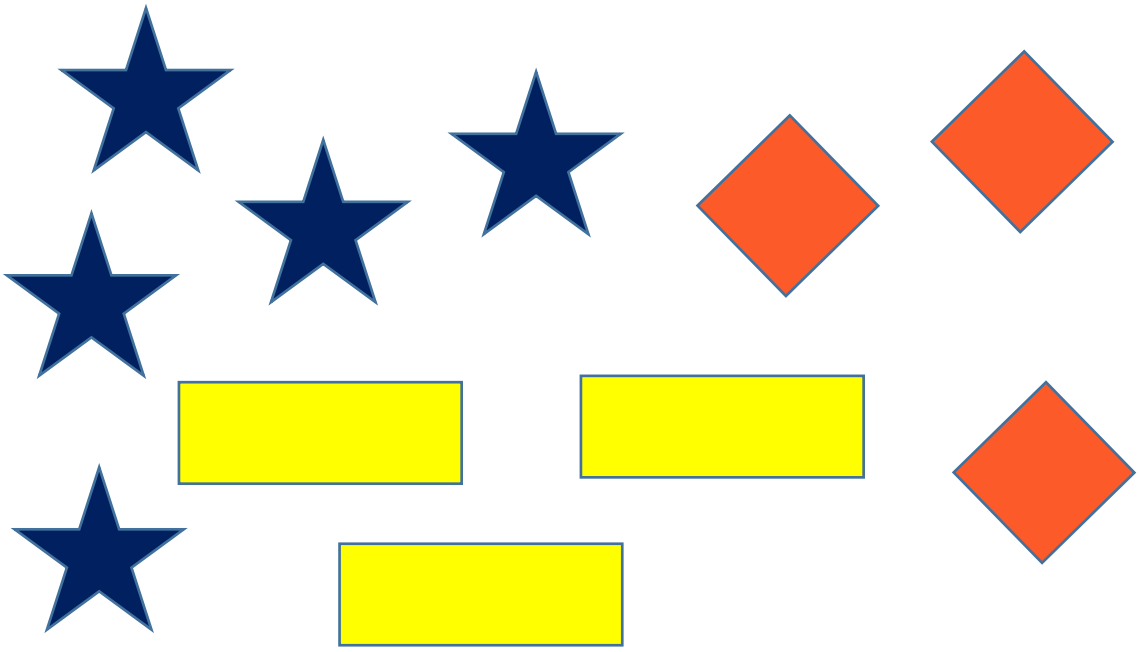

ما الذي يمثل الشكل في العامود من

كون مجموعات متحدة الشكل ؟

لون الشكل الذي أمامك ؟

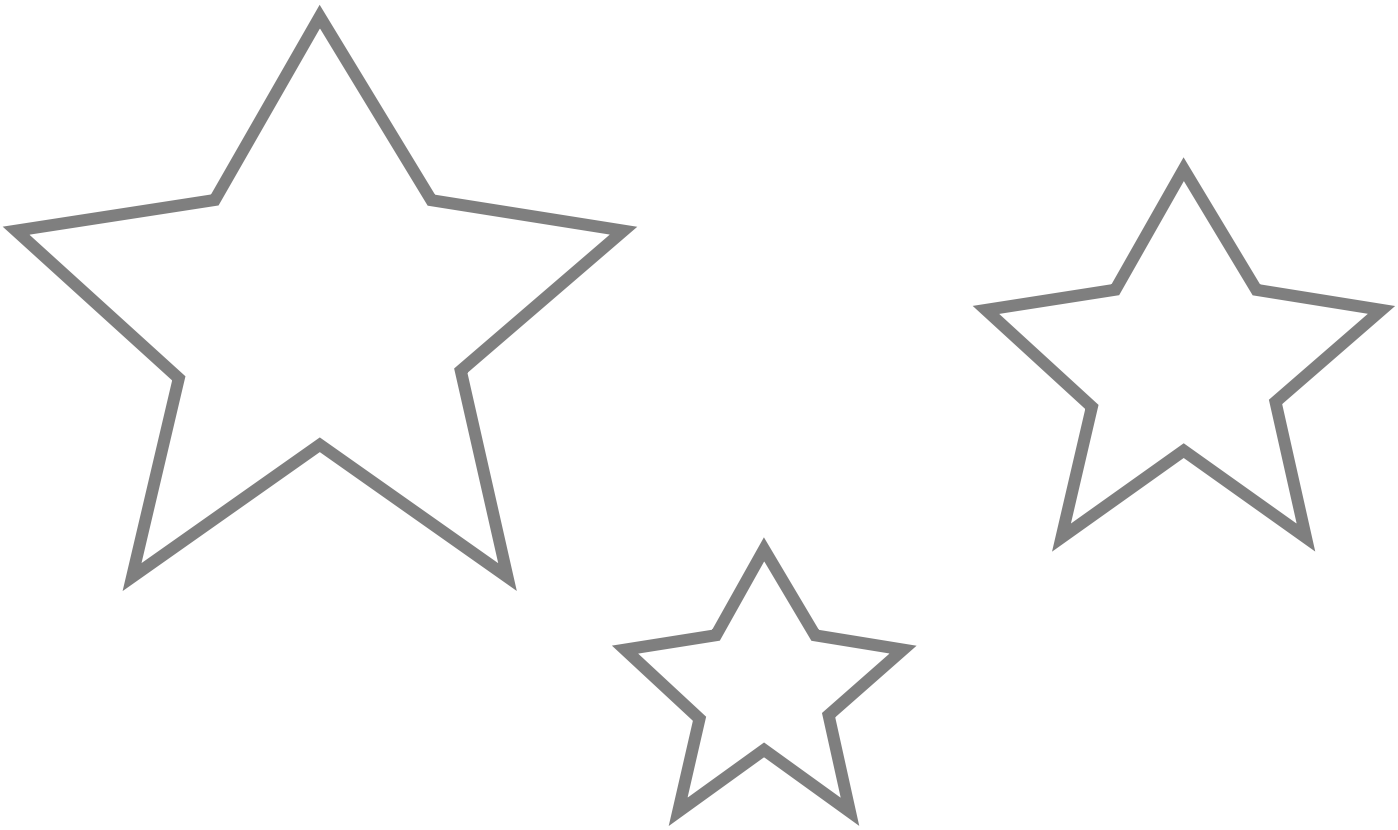

ضع علامة (✓) على شكل

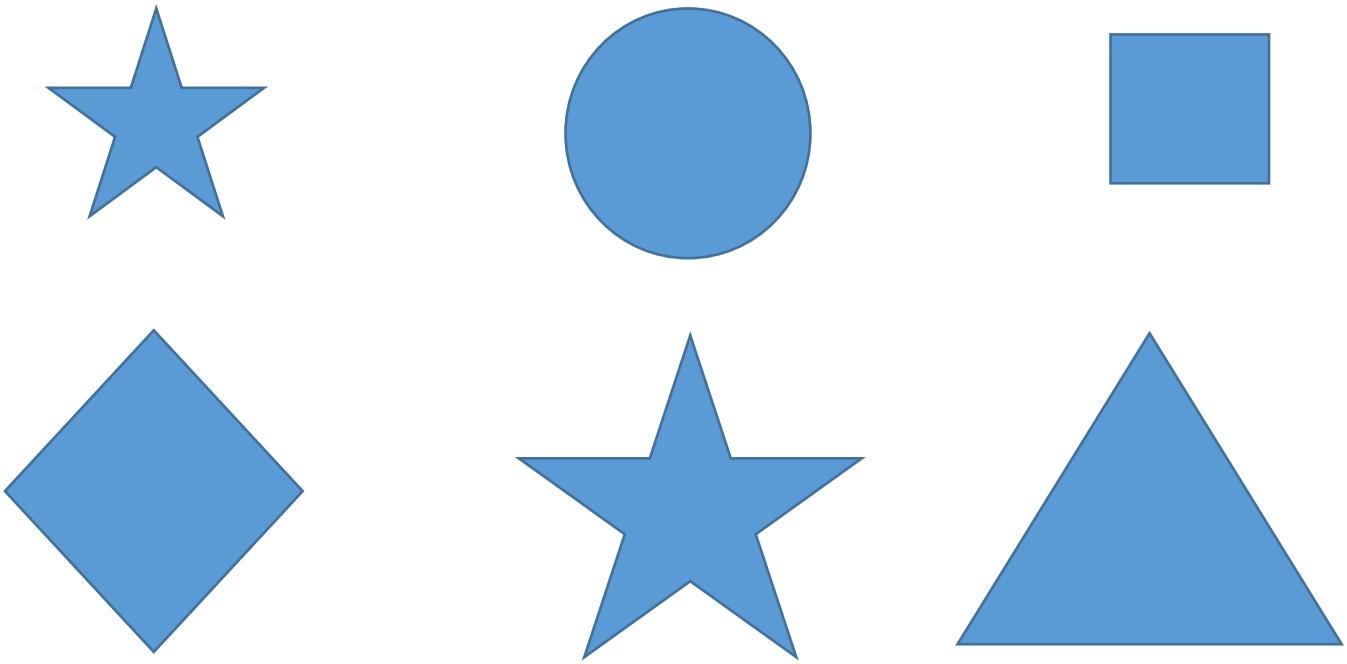

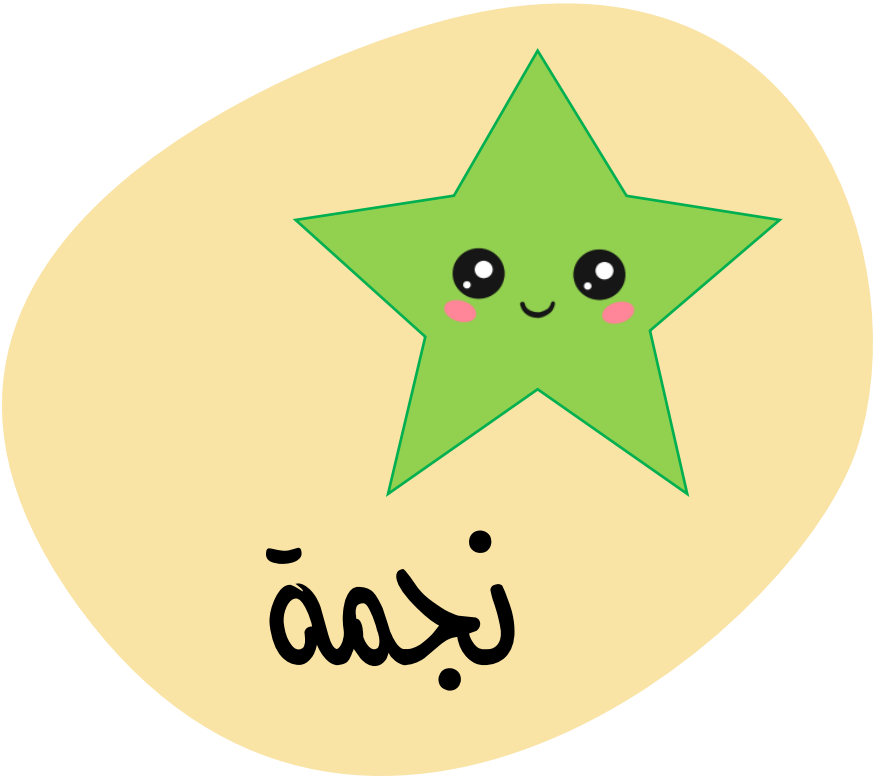

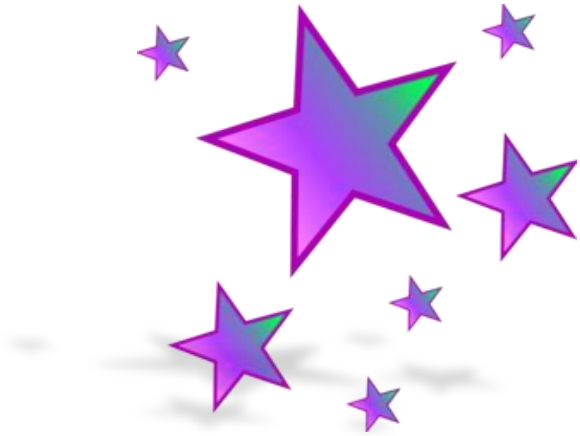

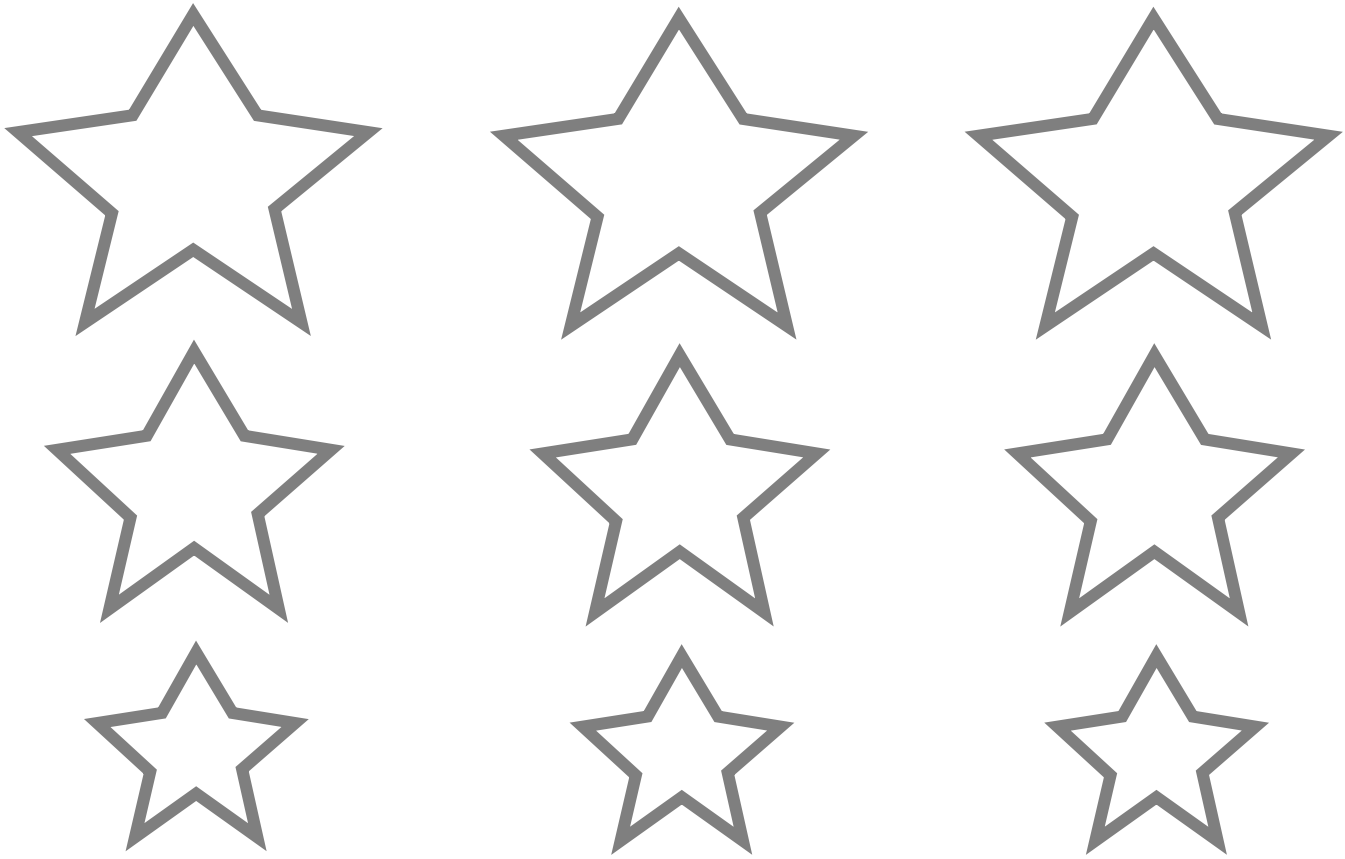

مرر قلمك على حدود الشكل ؟

=

لون الشكل الذي أمامك ؟

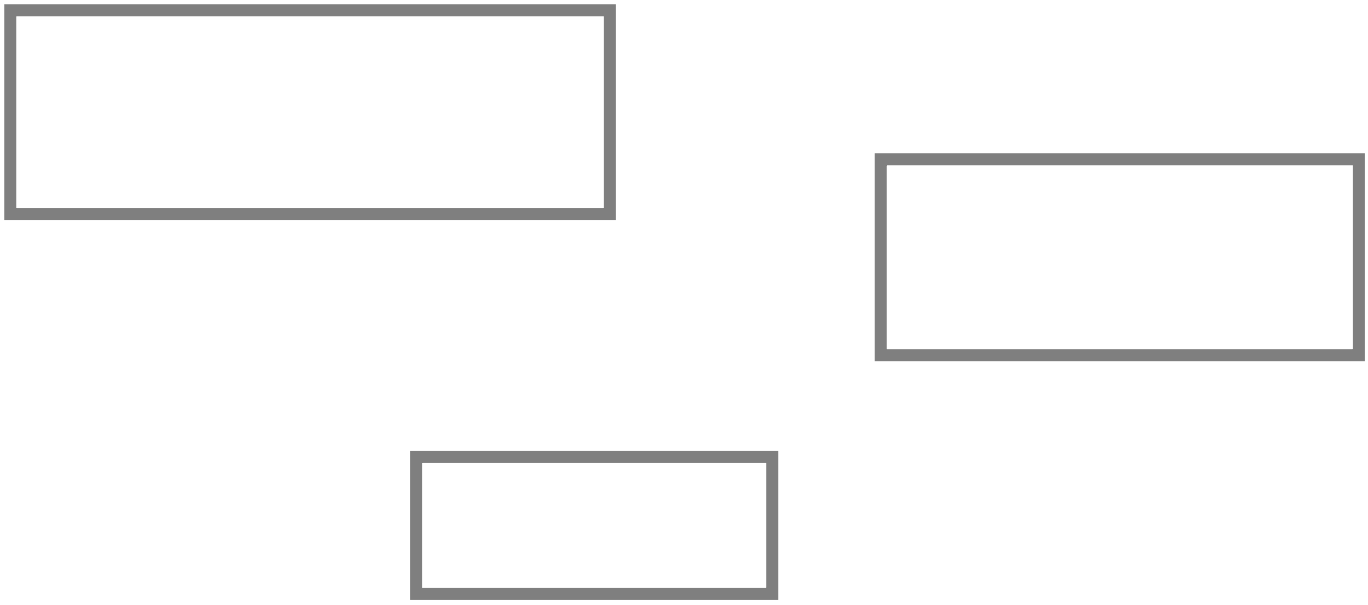

ضع علامة (✓) على شكل

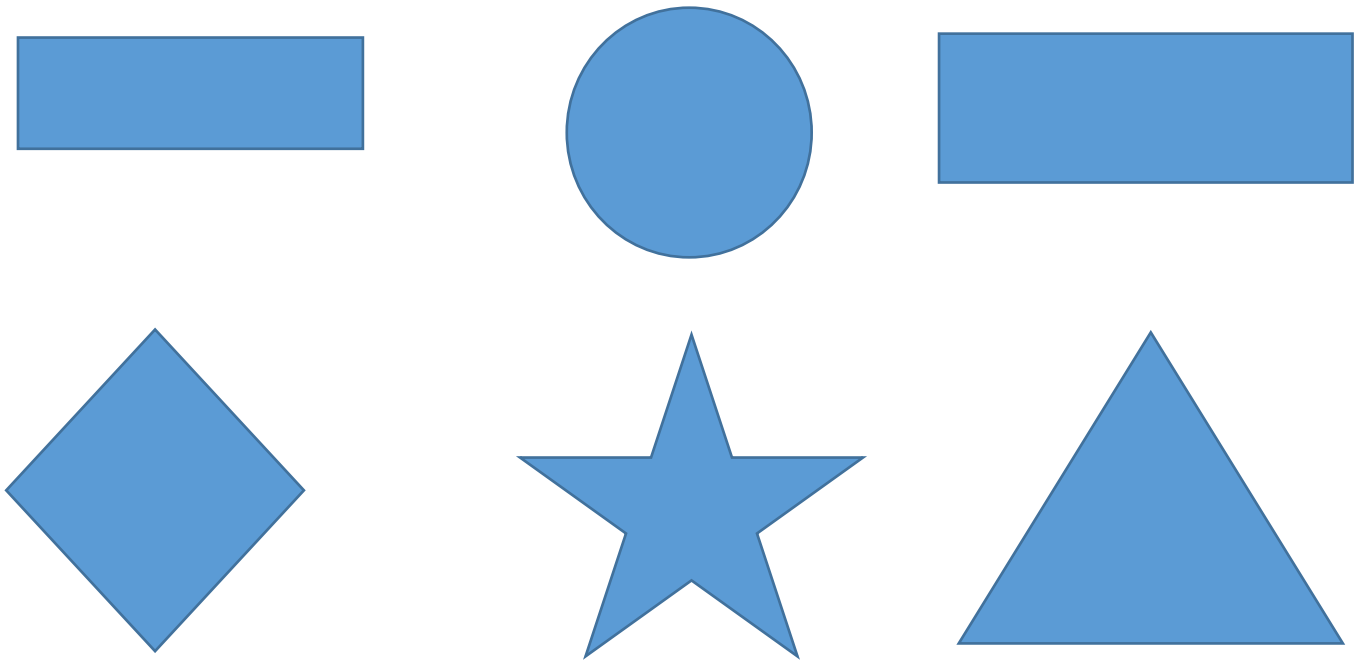

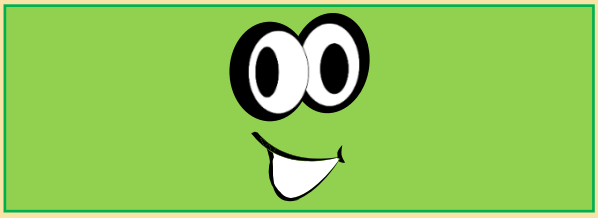

مستطيل

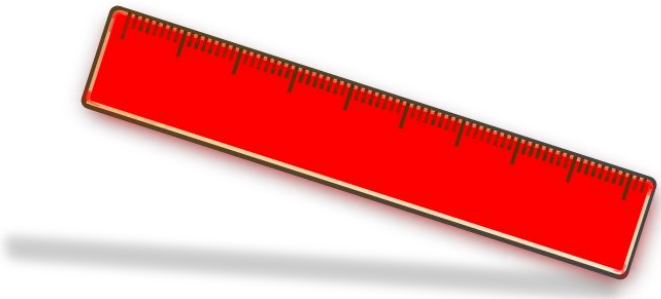

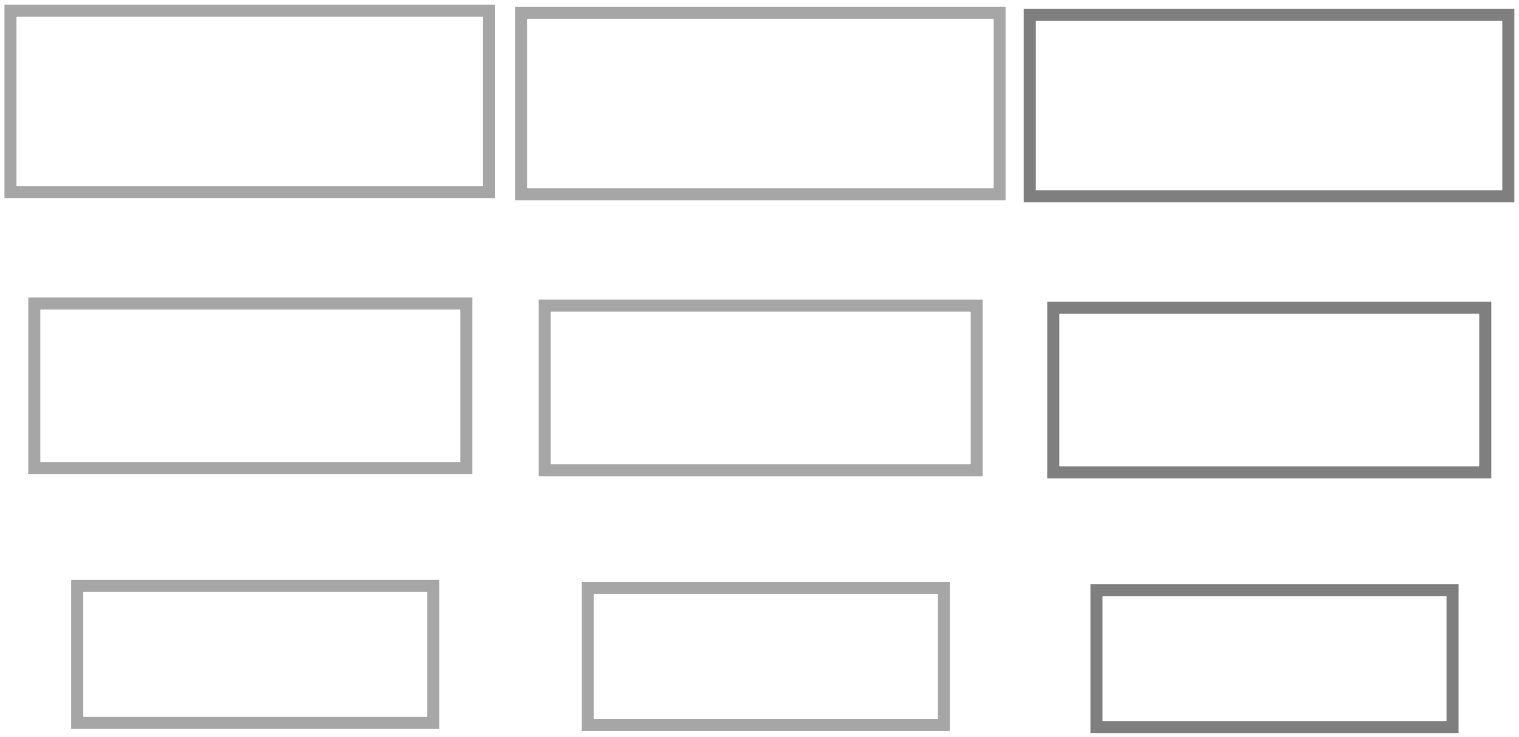

مرر قلمك على حدود الشكل ؟

لون الشكل الذي أمامك ؟

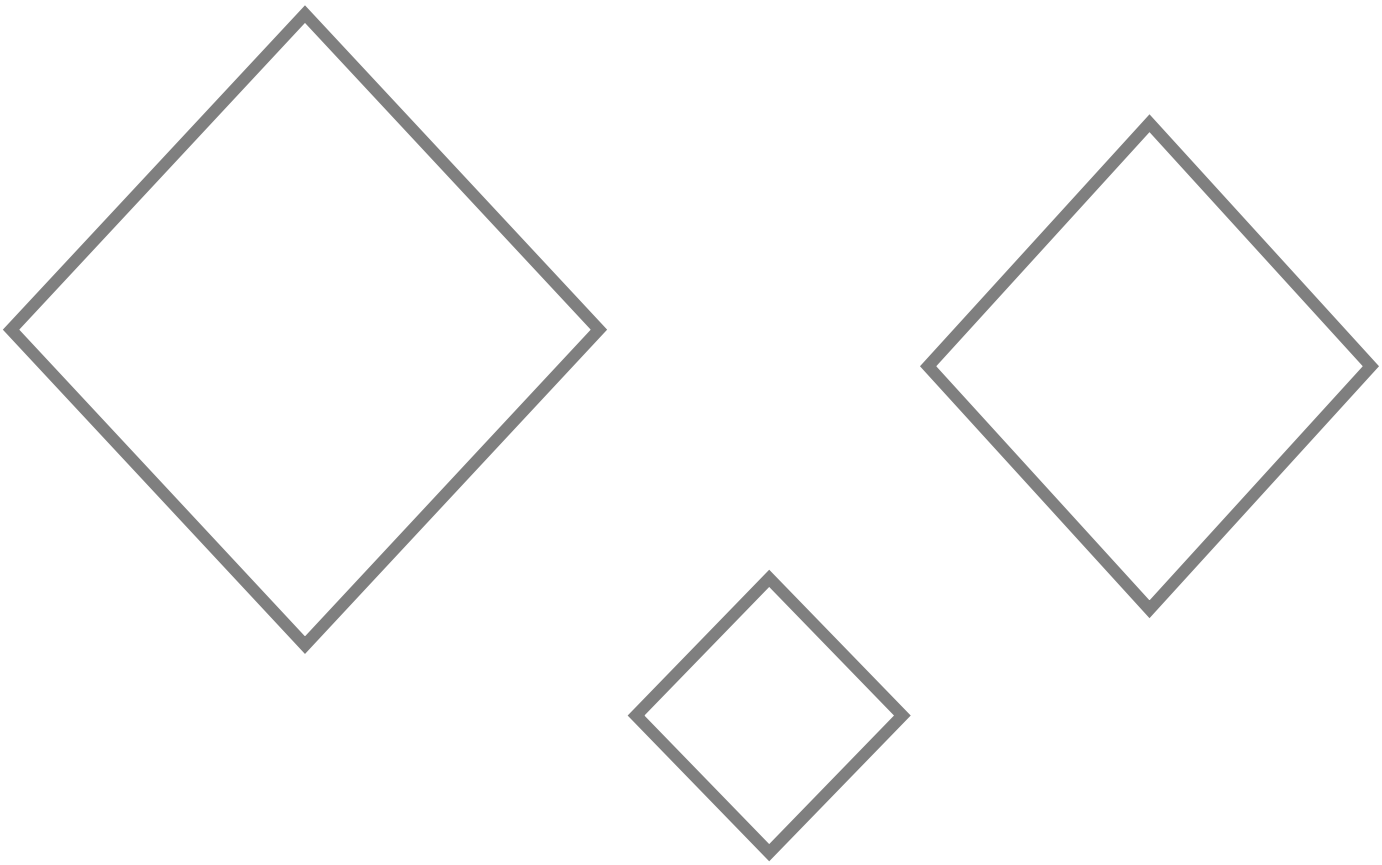

ضع علامة (✓) على شكل المعين

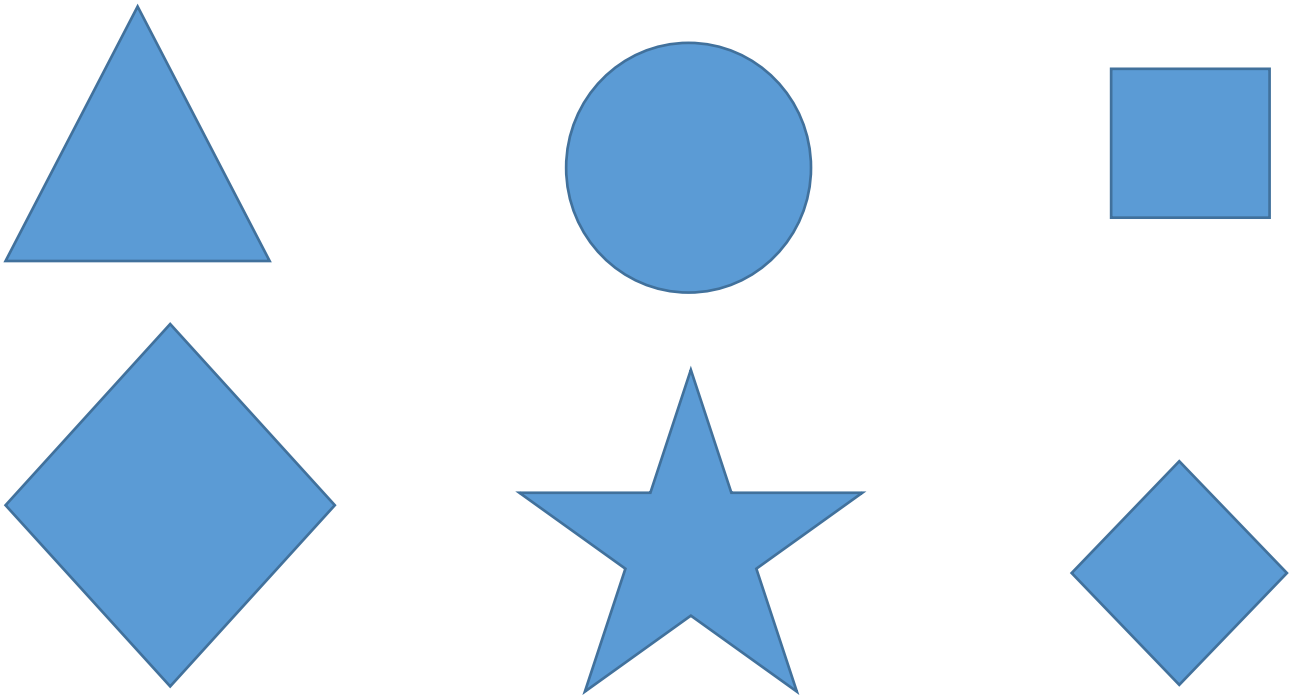

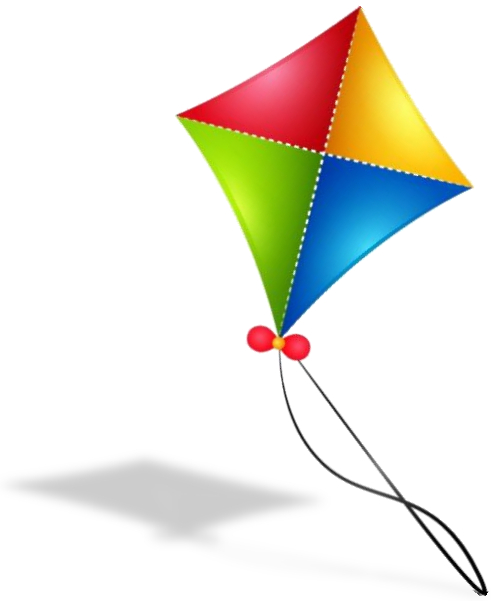

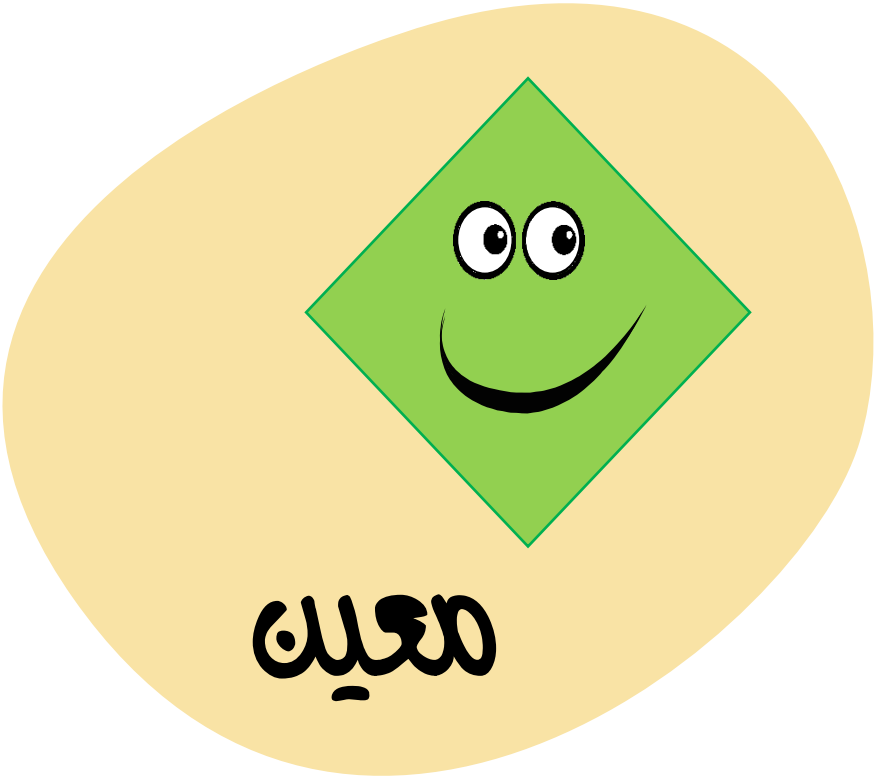

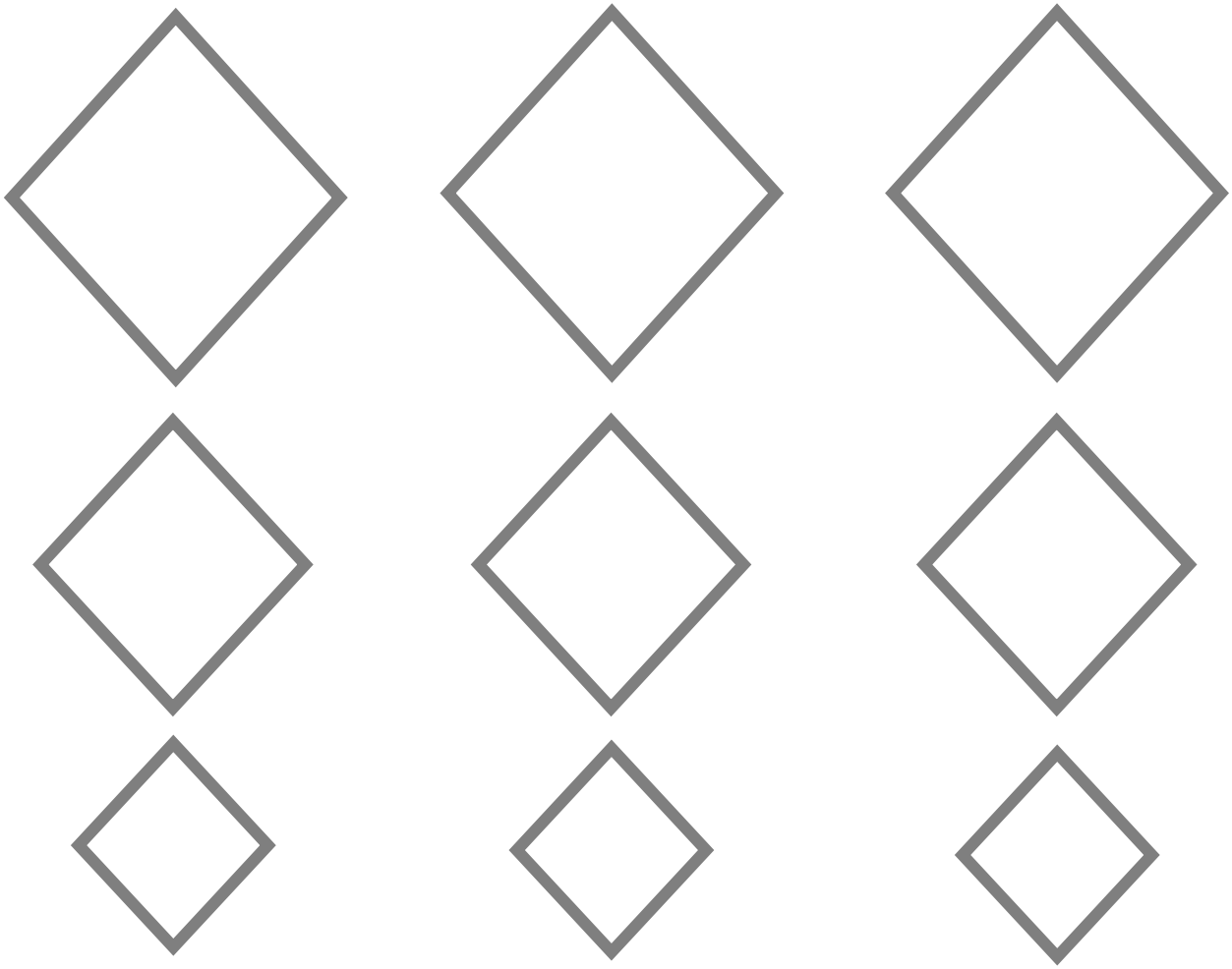

مرر قلمك على حدود الشكل ؟

مراجعة

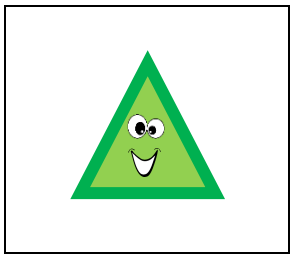

اكمل الشكل الناقص

جمعة

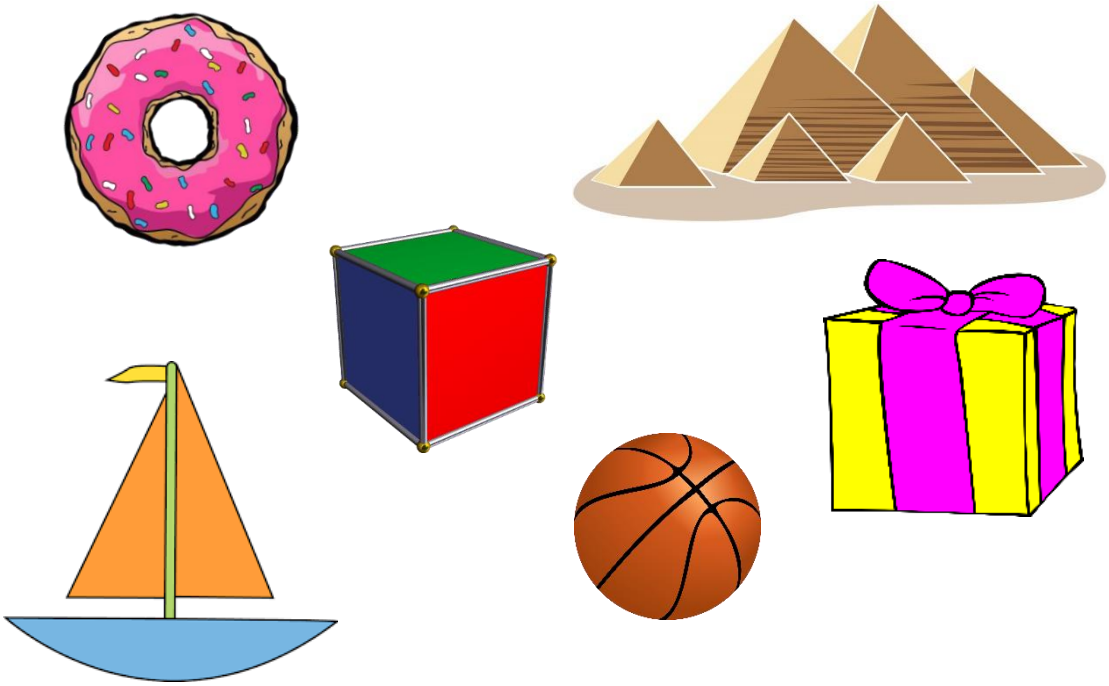

ما الذي يمثل الشكل في المربع من

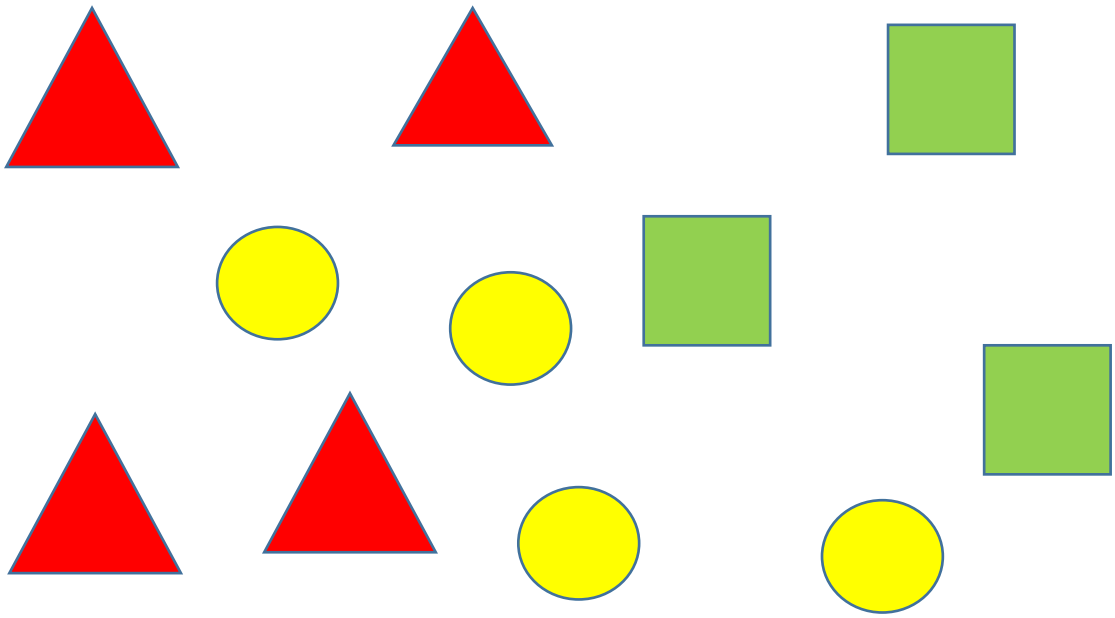

كون مجموعات متحدة الشكل ؟

لون الشكل الذي أمامك ؟

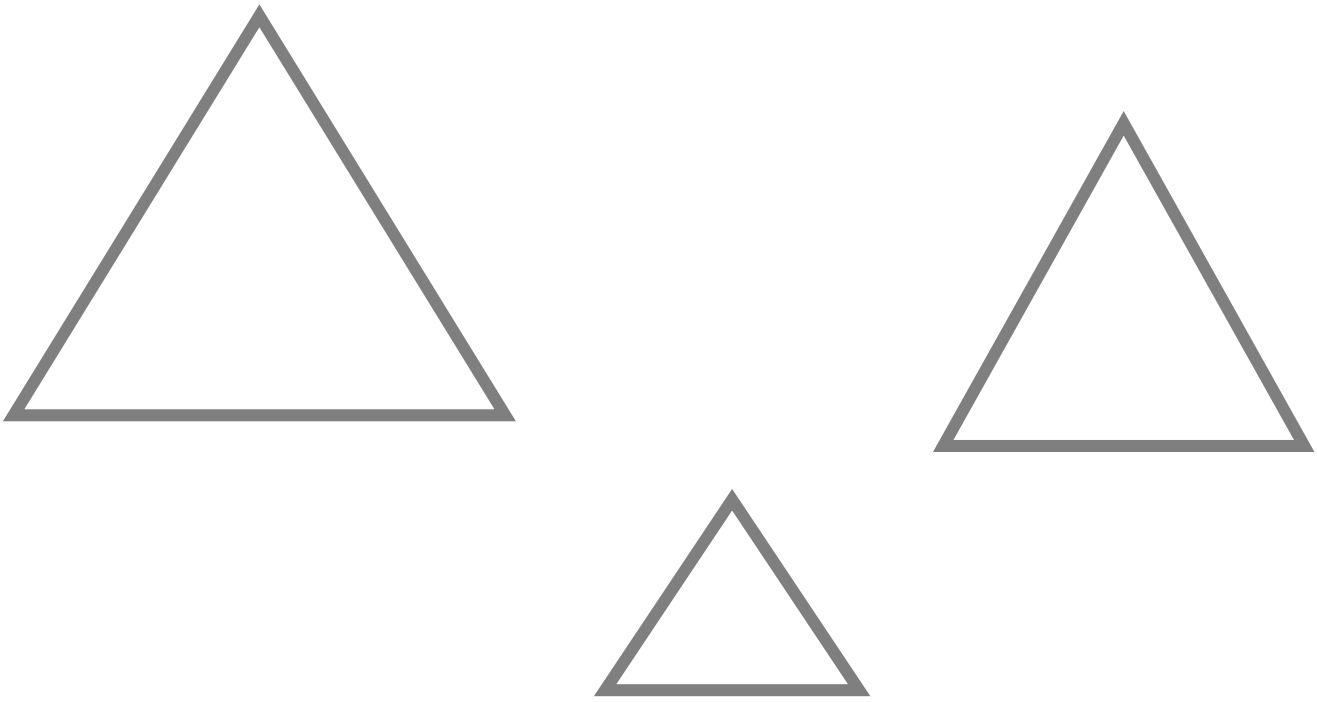

ضع علامة (✓) على شكل المثلث

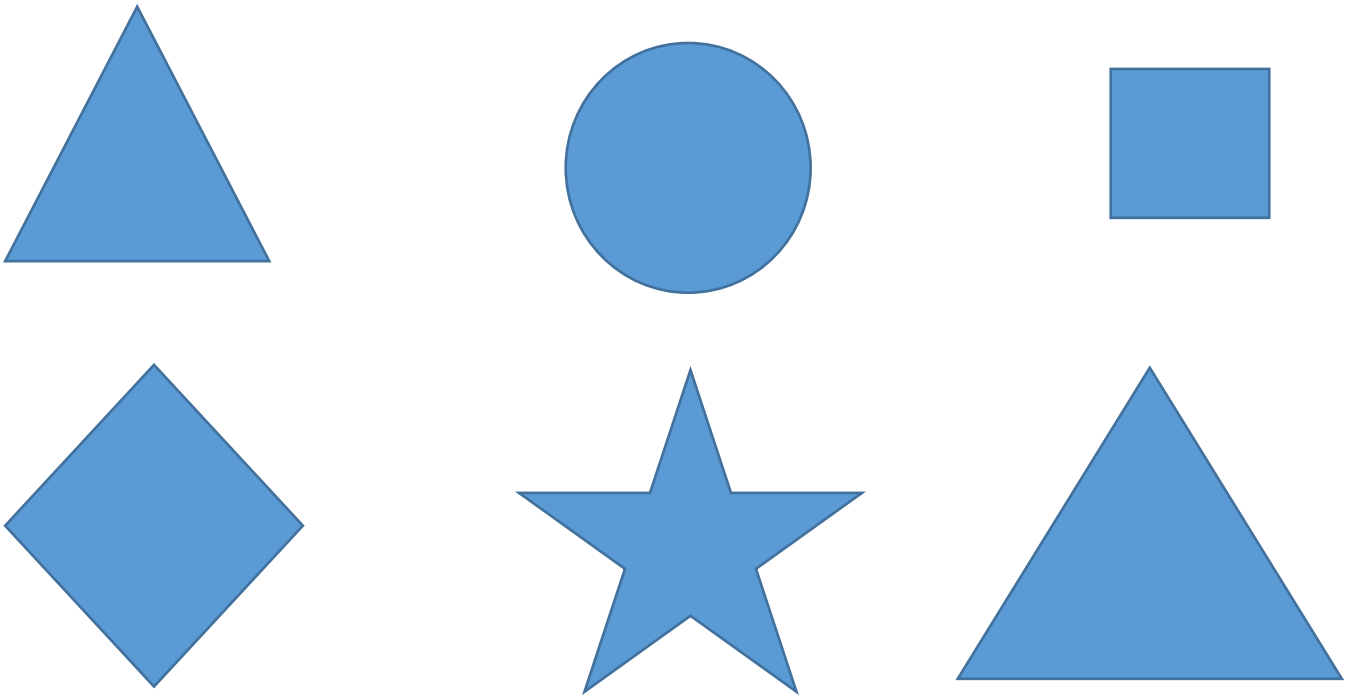

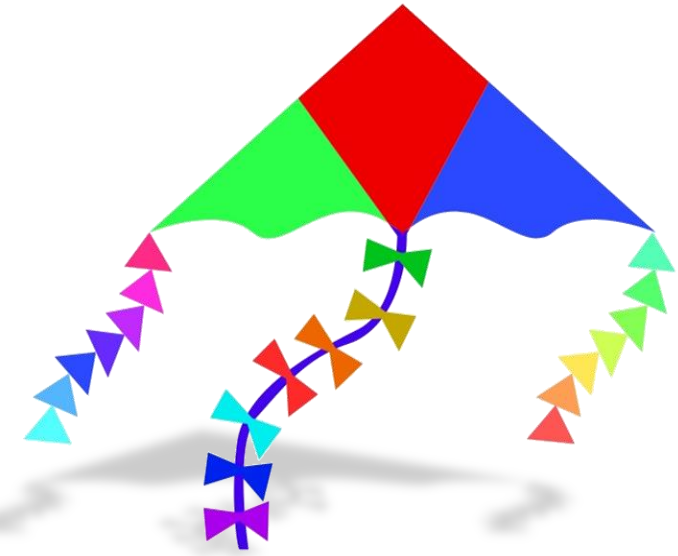

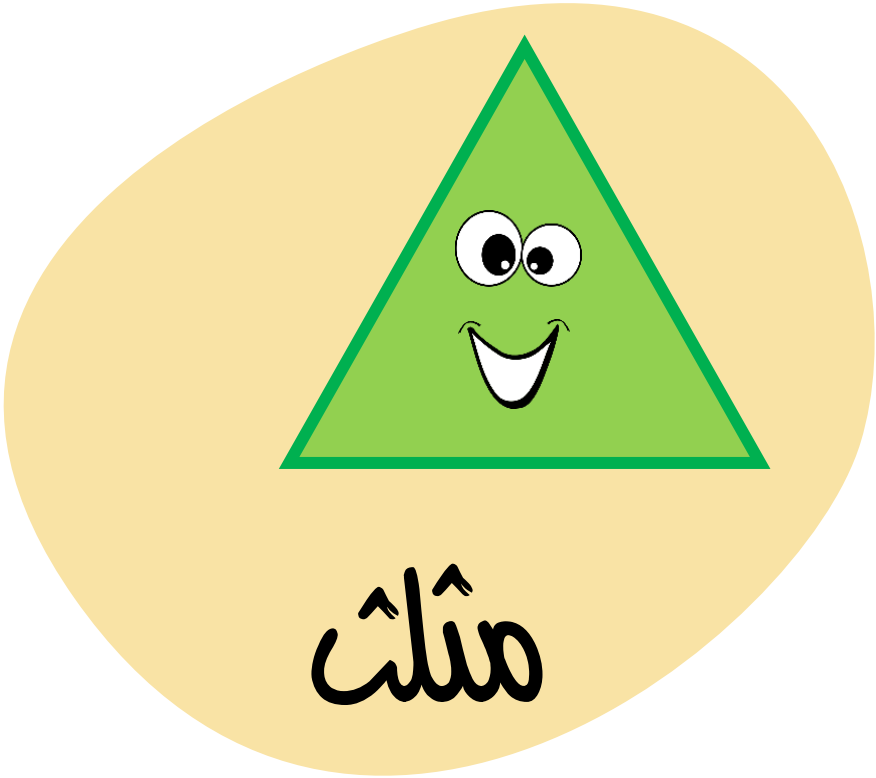

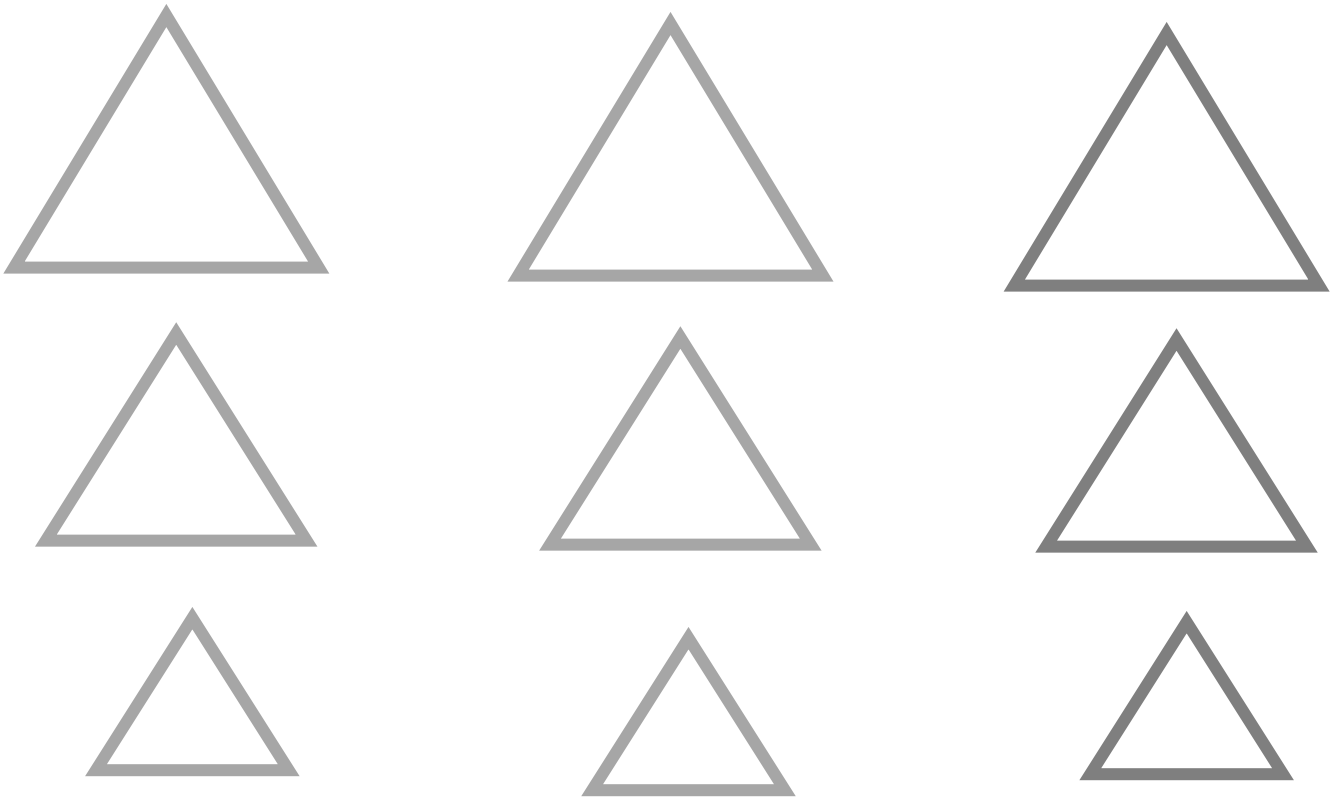

مرر قلمك على حدود الشكل ؟

لون الشكل الذي أمامك ؟

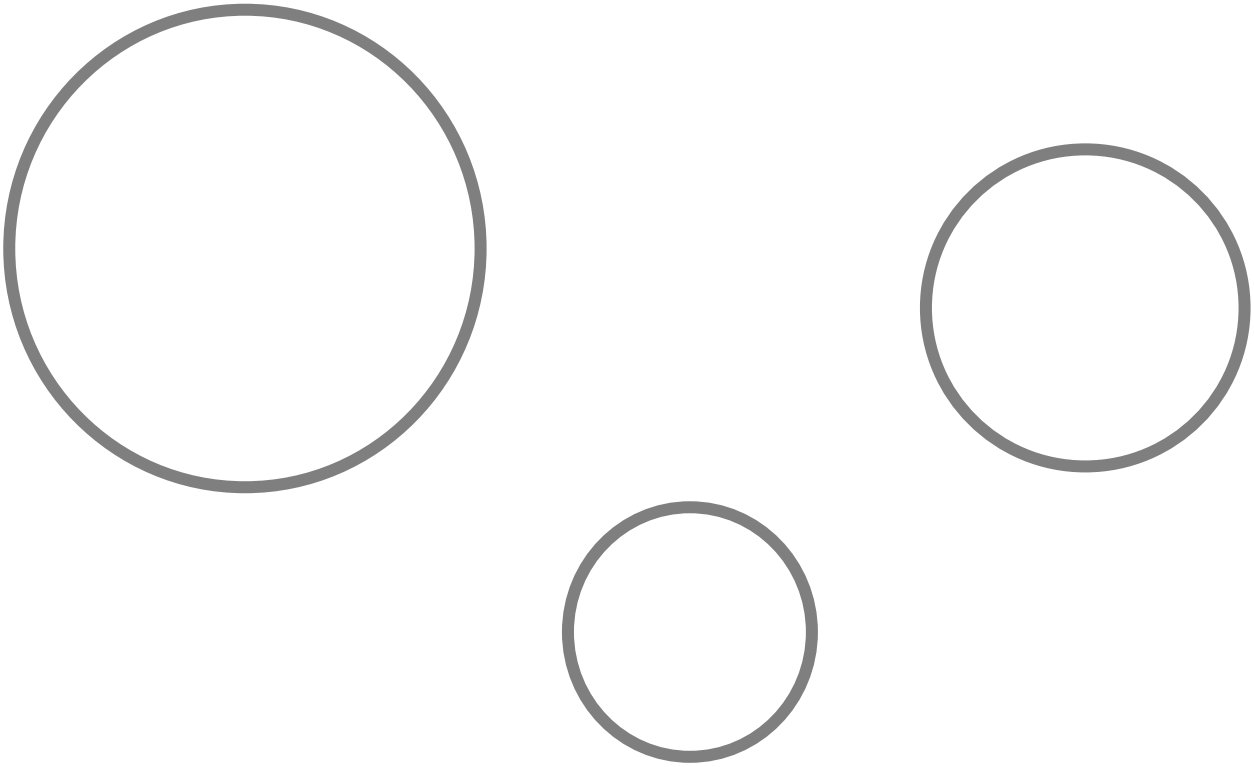

ضع علامة (✓) على شكل الدائرة

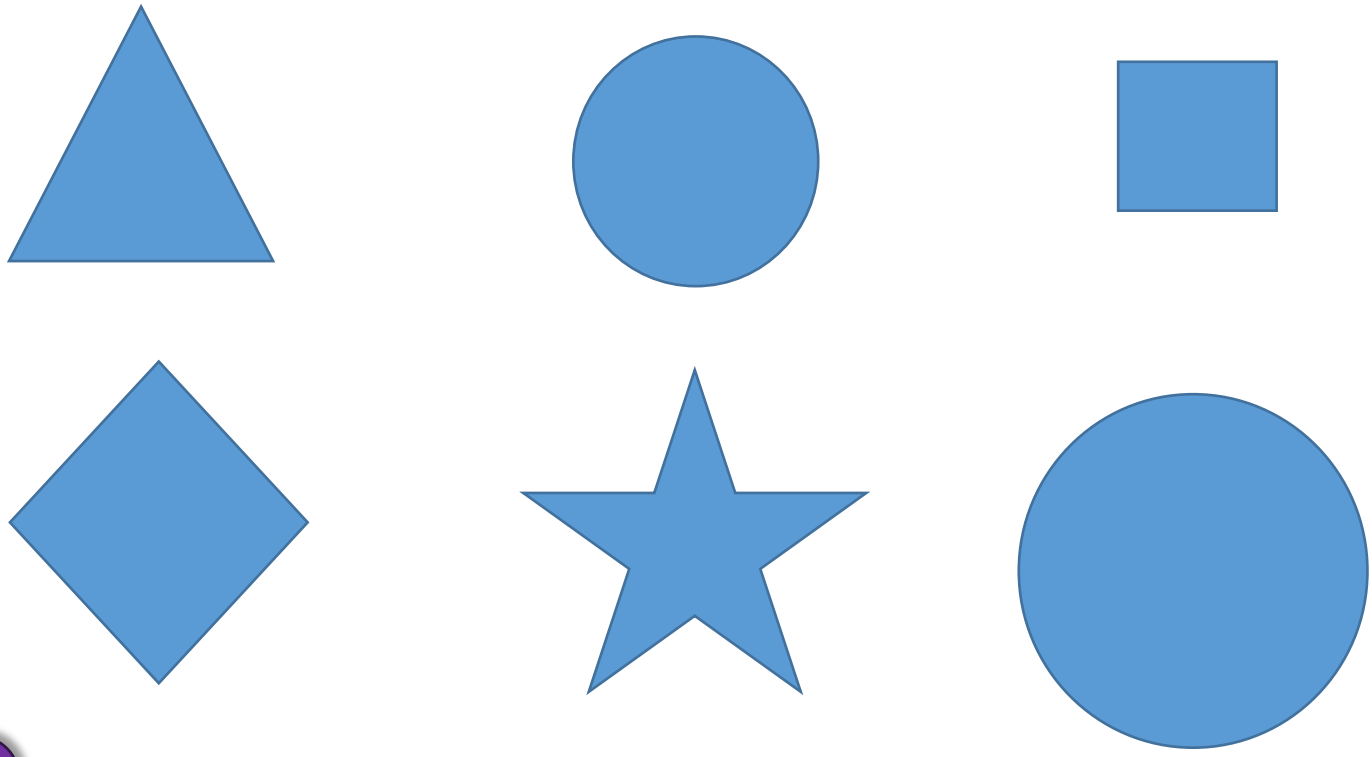

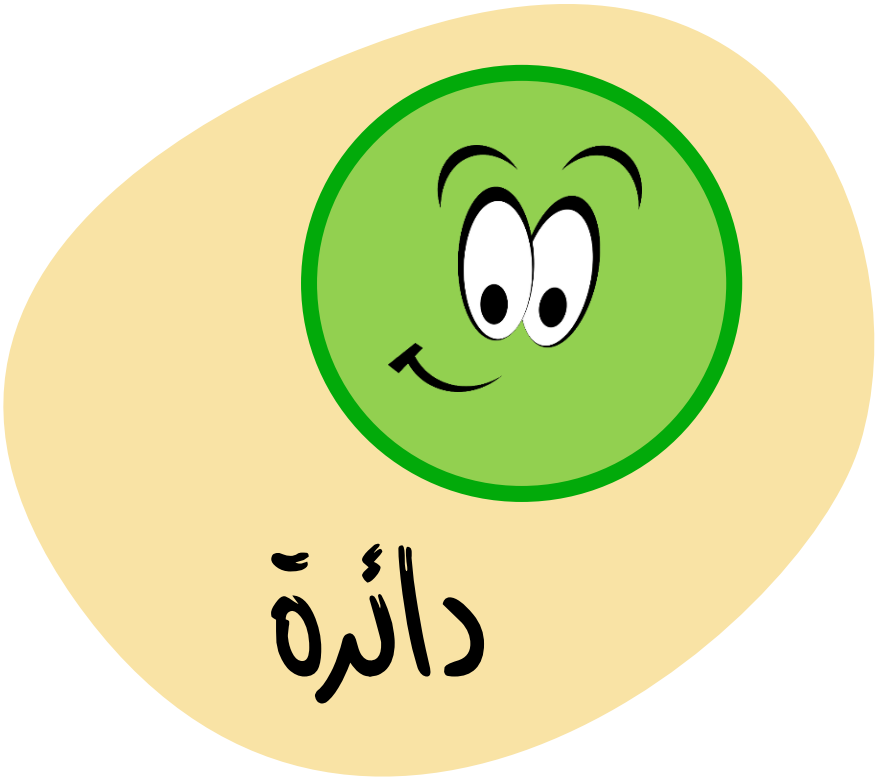

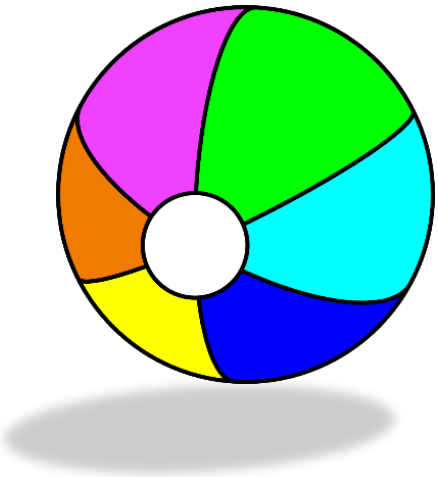

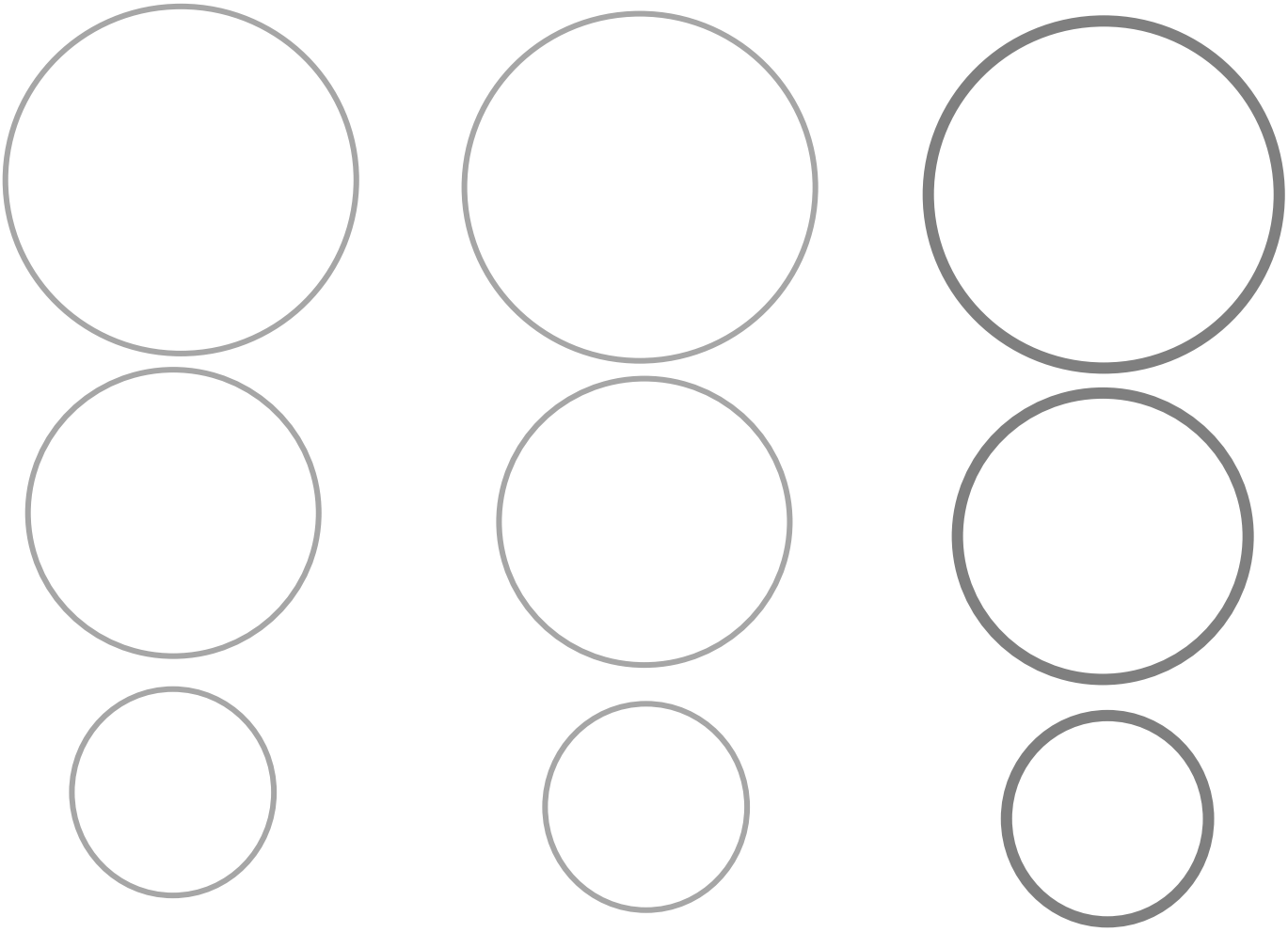

مرر قلمك على حدود الشكل ؟

لون الشكل الذي أمامك ؟

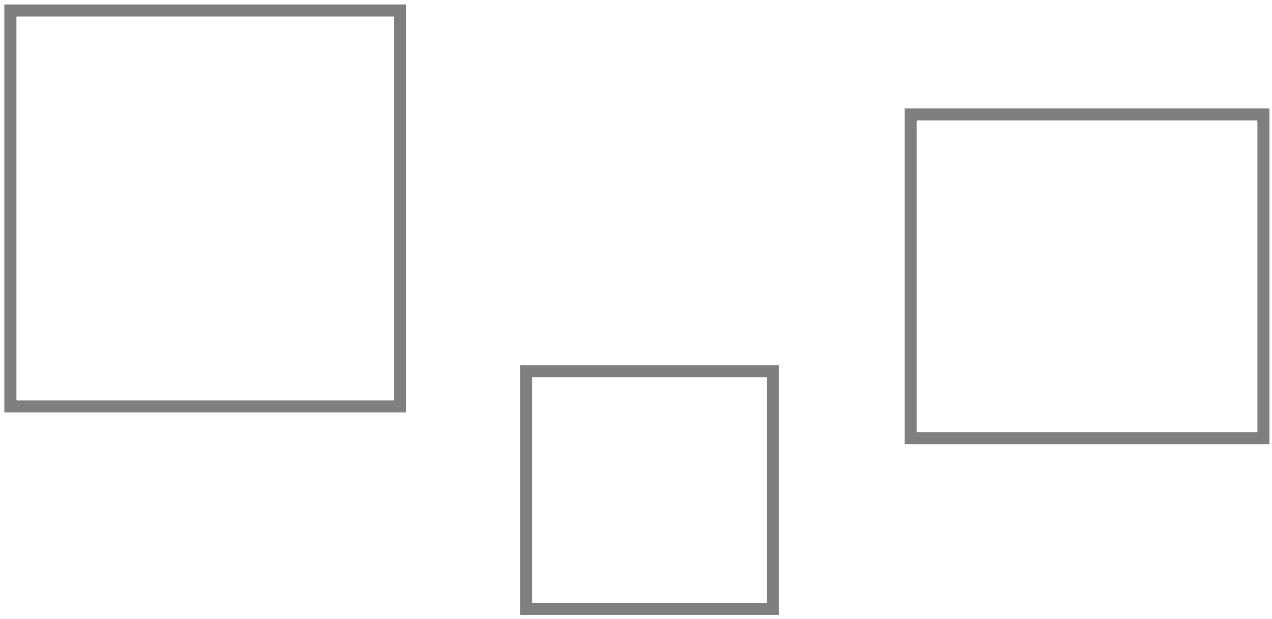

ضع علامة (✓) على شكل المربع

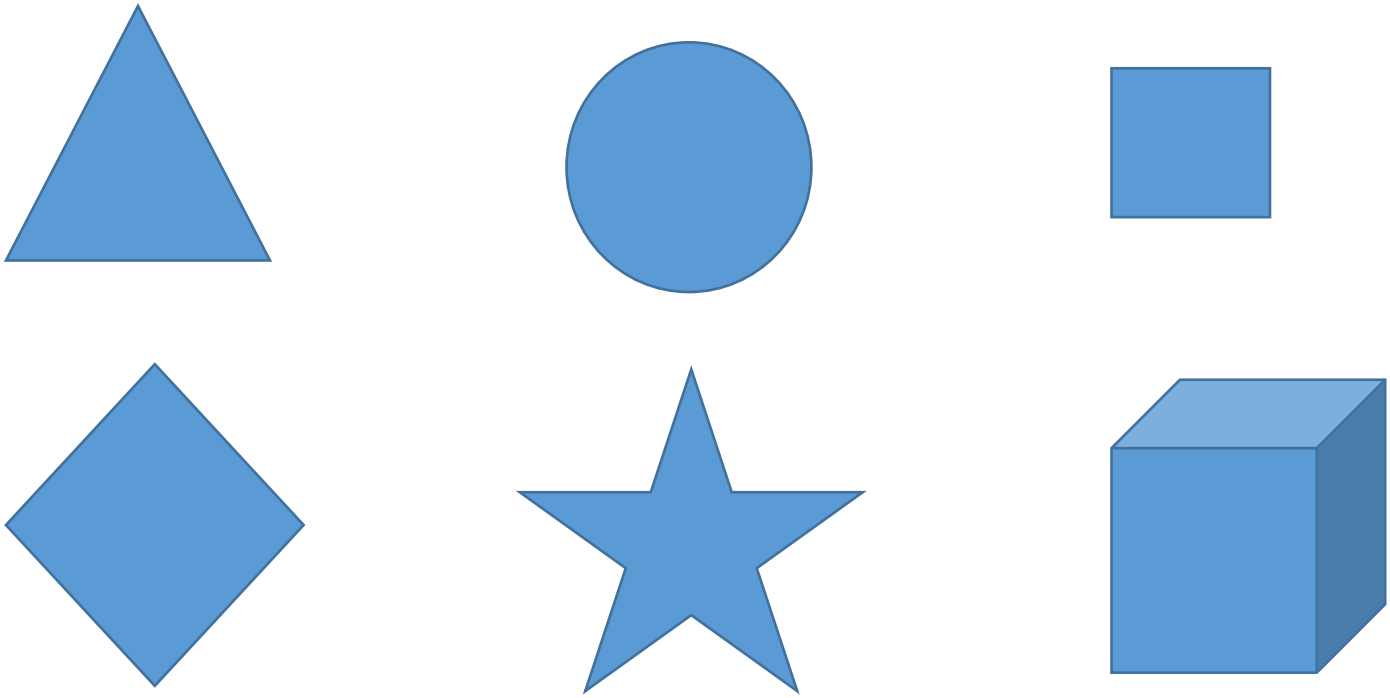

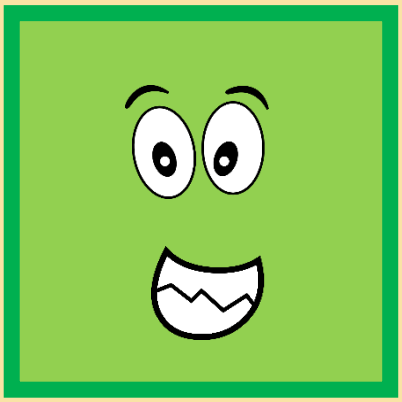

مربع

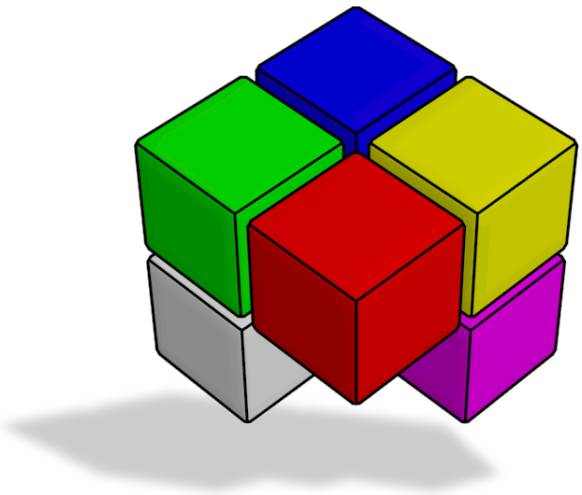

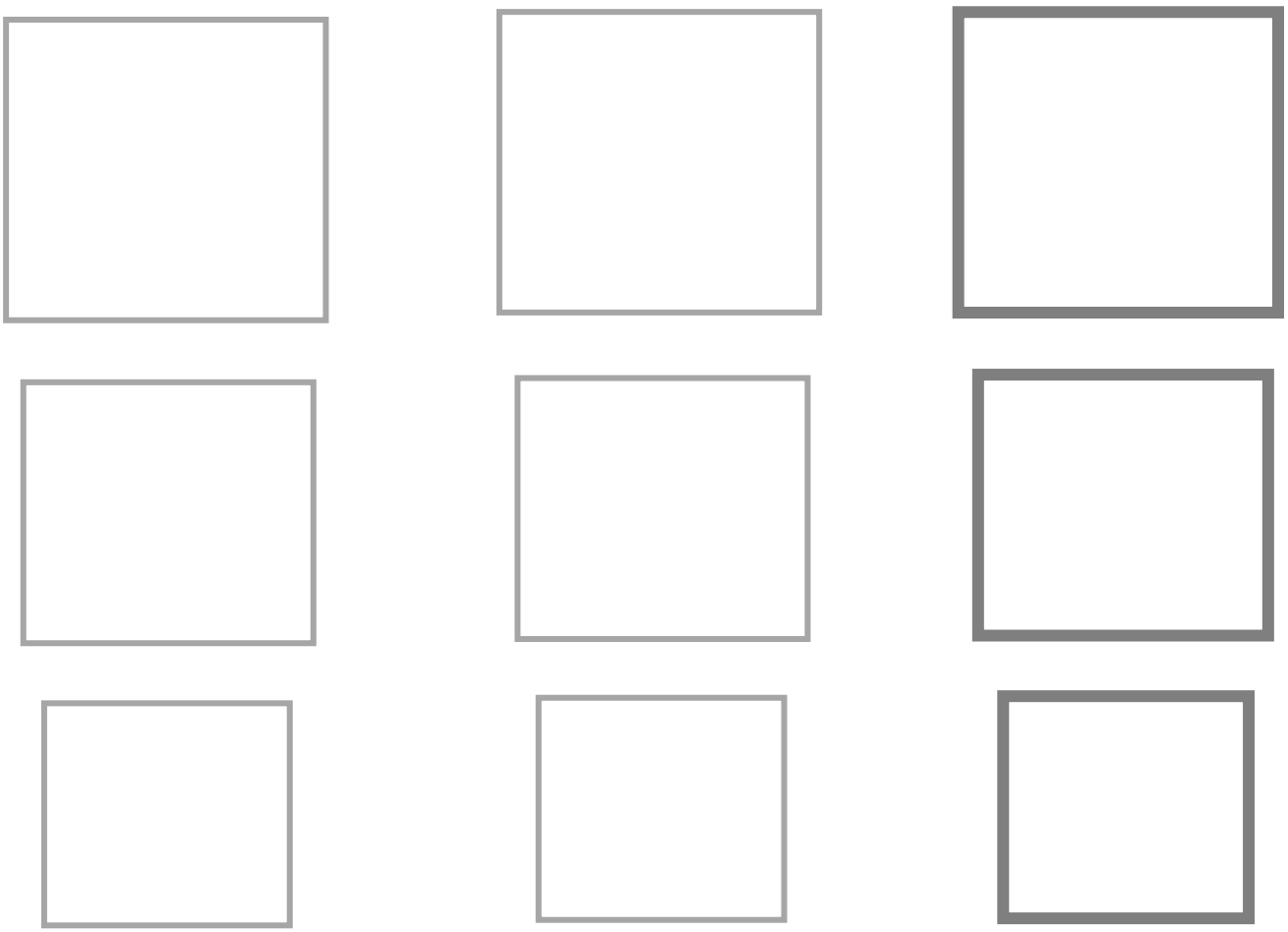

مرر قلمك على حدود الشكل ؟

اسمي

.....

.....

❖ يتوقع في نهاية الأنشطة :

- يتعلم الطفل أسماء الأشكال .
- يكتسب مهارة التصنيف .
- يتقن اكمال الشكل الناقص لكل شكل .

الأشكال الهندسية

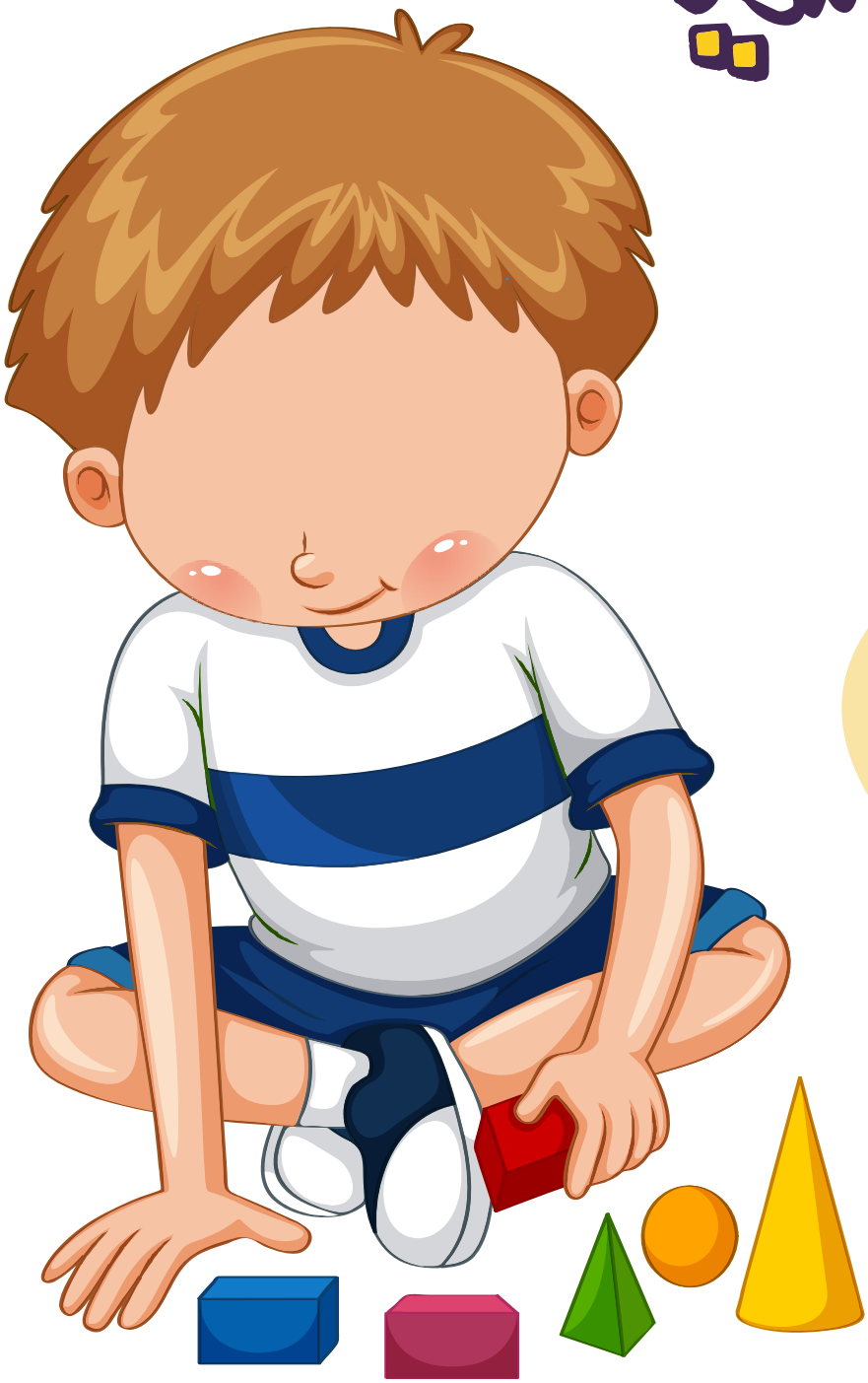

إعداد و تصميم :

anshitha