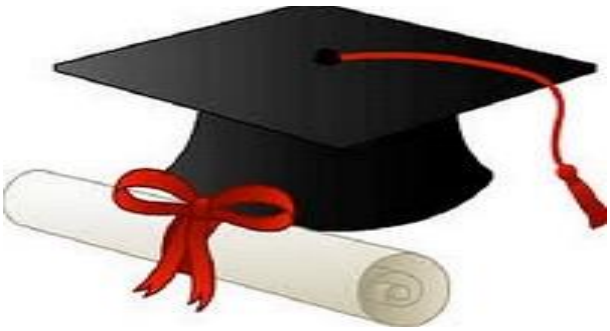

مدونة المناهج السعودية

https://eduschool40.blog

الموقع التعليمي لجميع المراحل الدراسية

في المملكة العربية السعودية

مجموعة رائعة من
وراق العمل الهادفة
للرياضيات

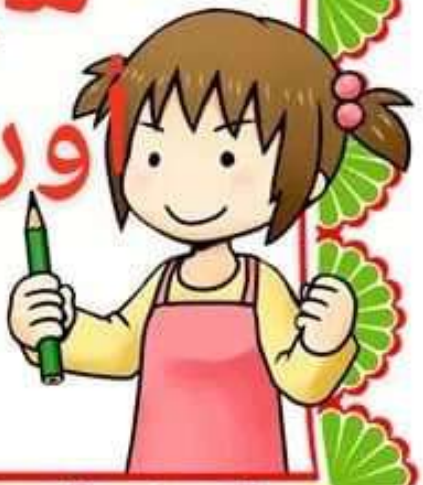

جميلة بن جابر

أكمل الرسم حسب العدد

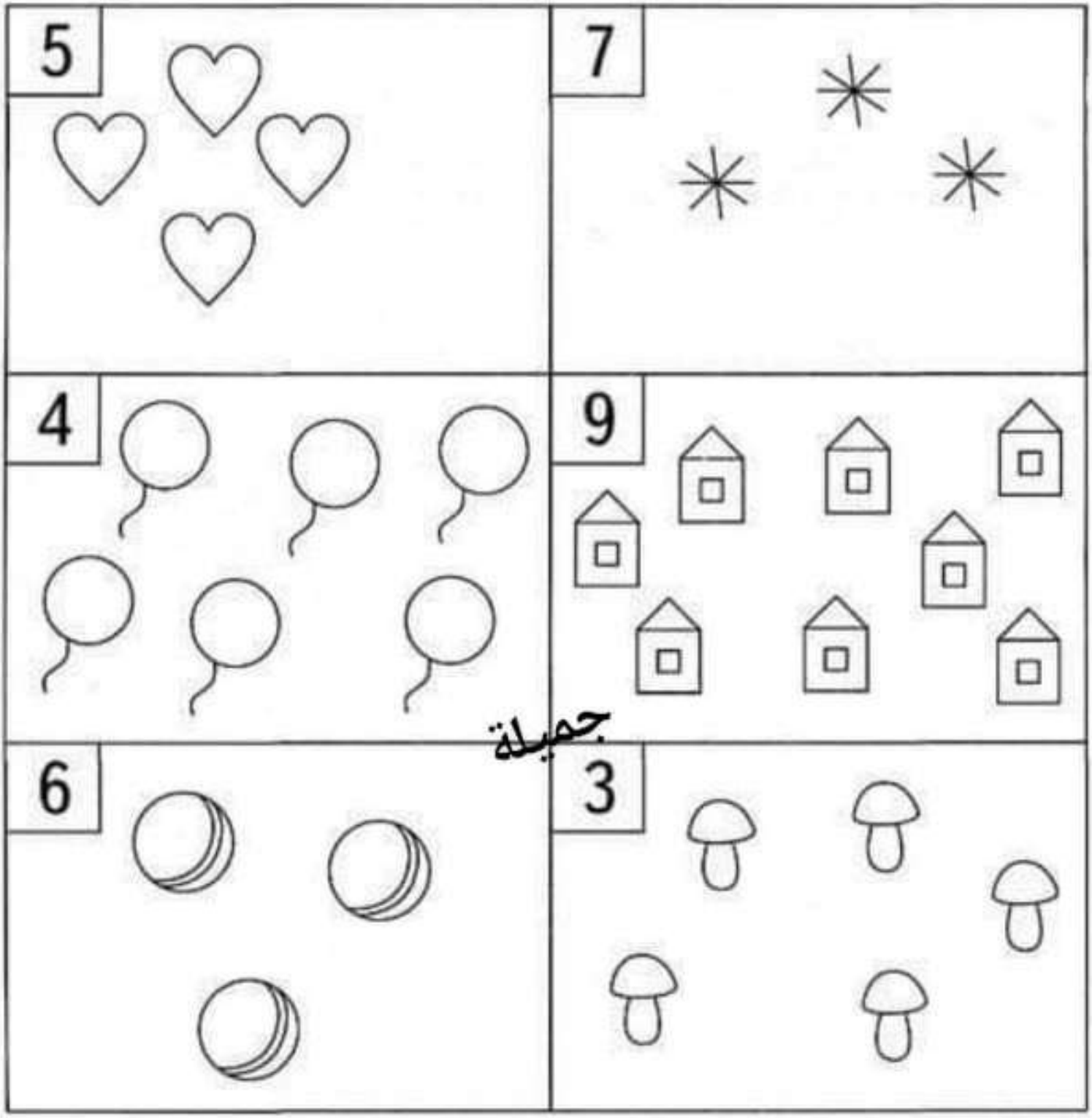

جميلة

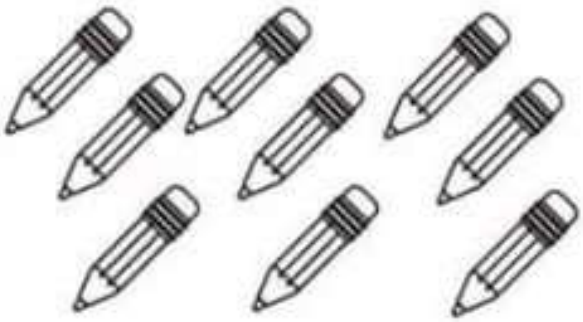

3 8 5 9

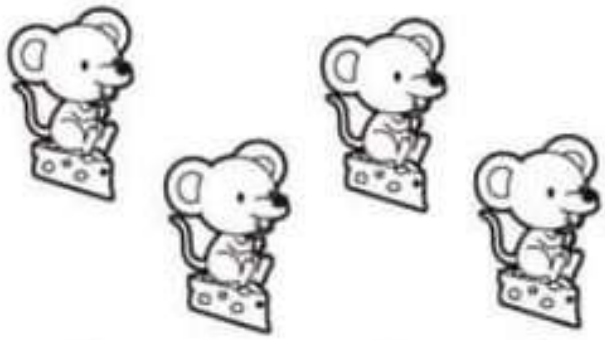

4 6 5 2

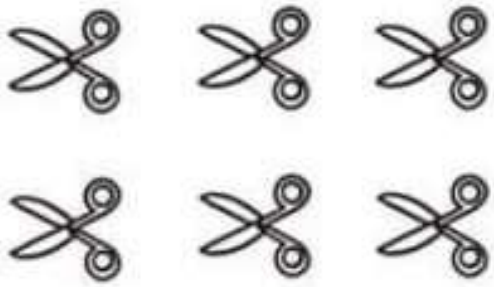

3 7 5 6

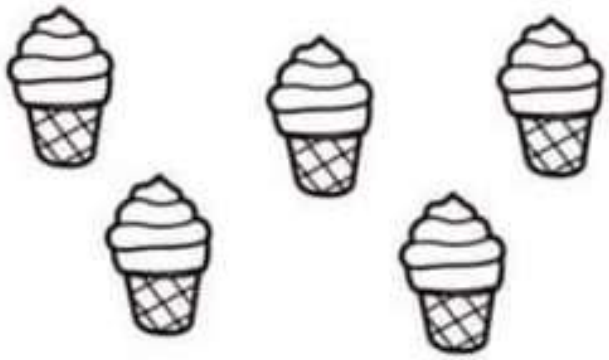

3 4 5 6

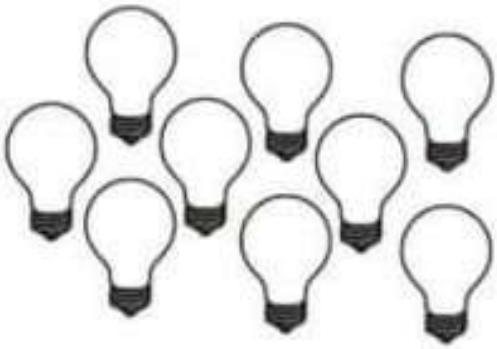

9 7 6 5

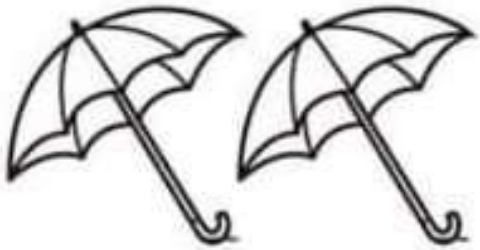

3 2 8 1

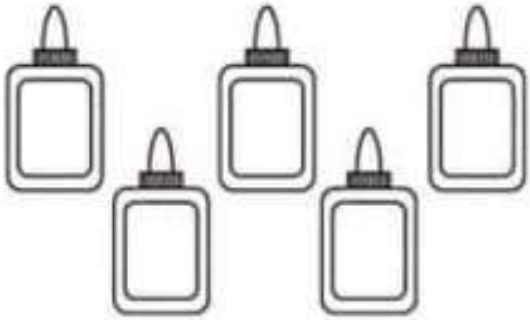

3 4 5 6

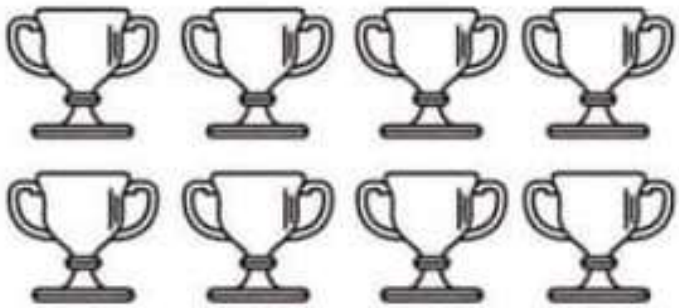

9 4 8 6

أرسم حلقات بقدر العدد

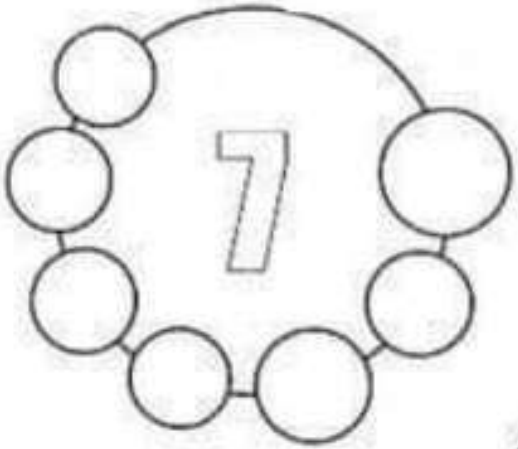

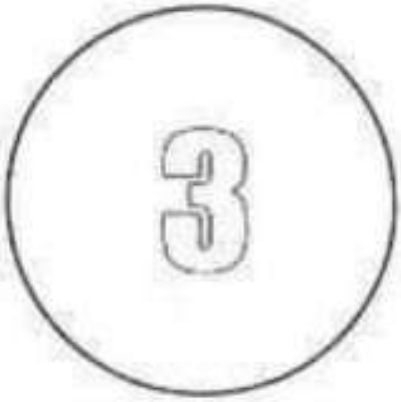

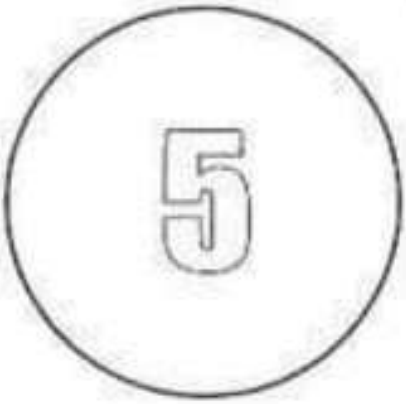

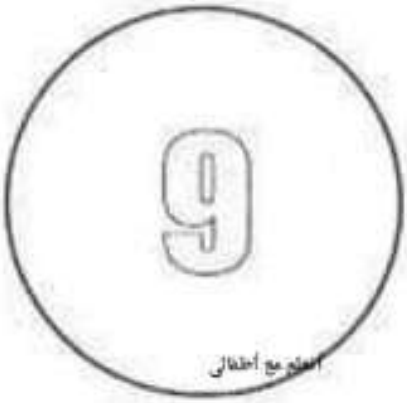

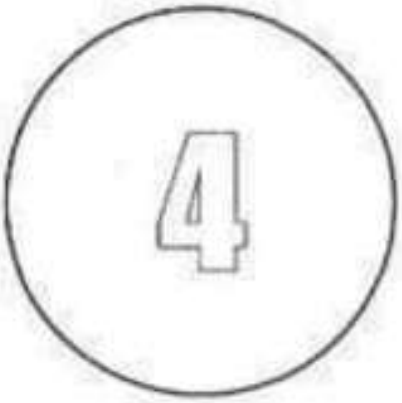

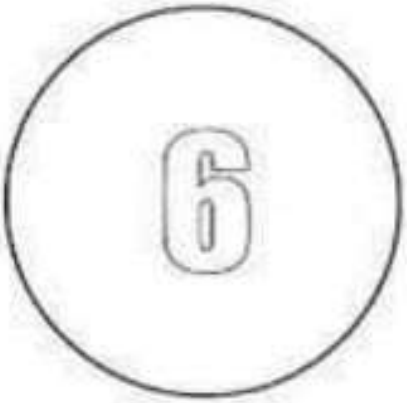

1

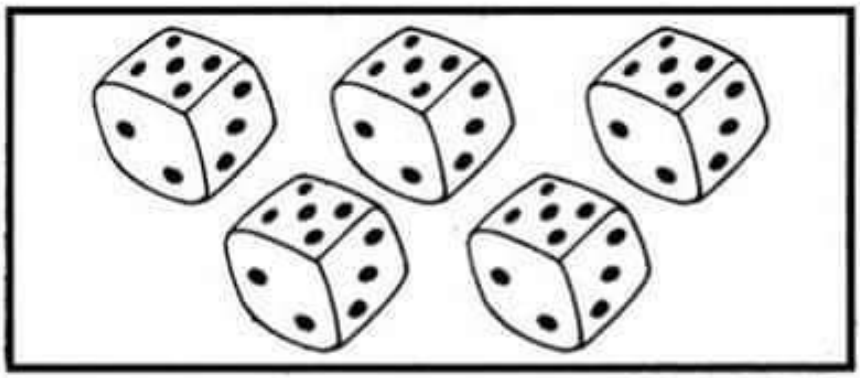

2

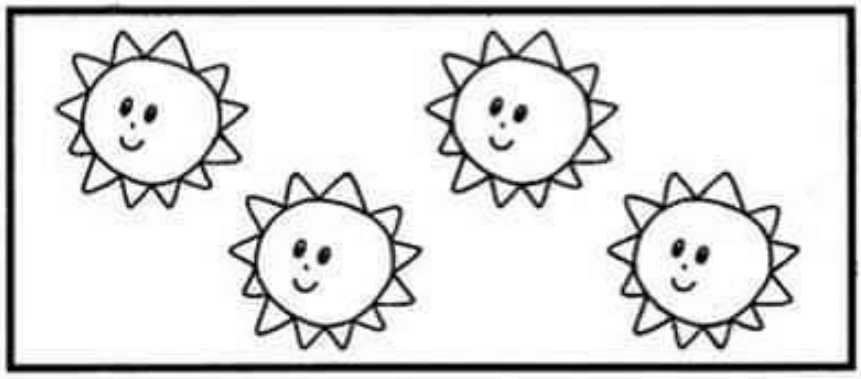

3

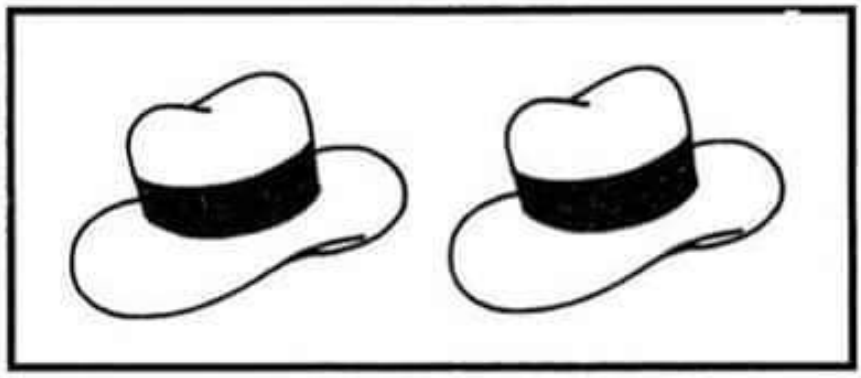

4

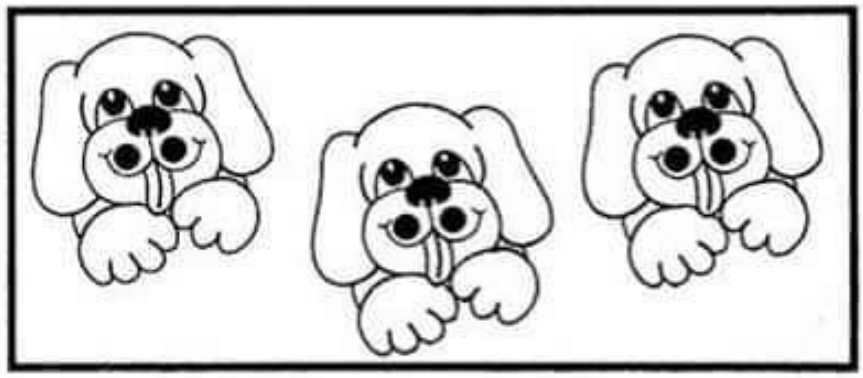

5

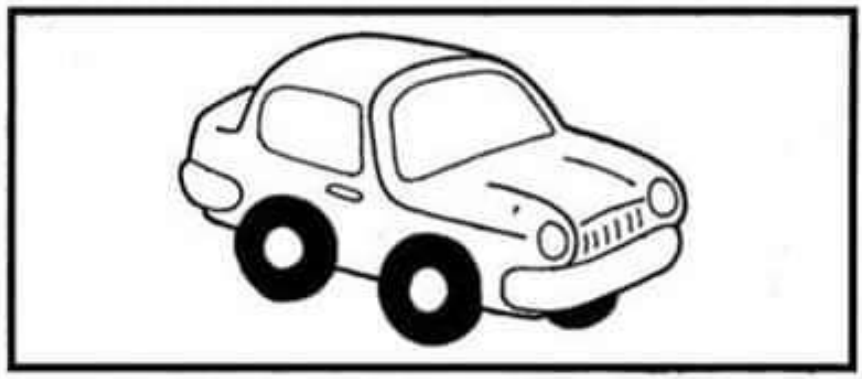

رتب بالأرقام

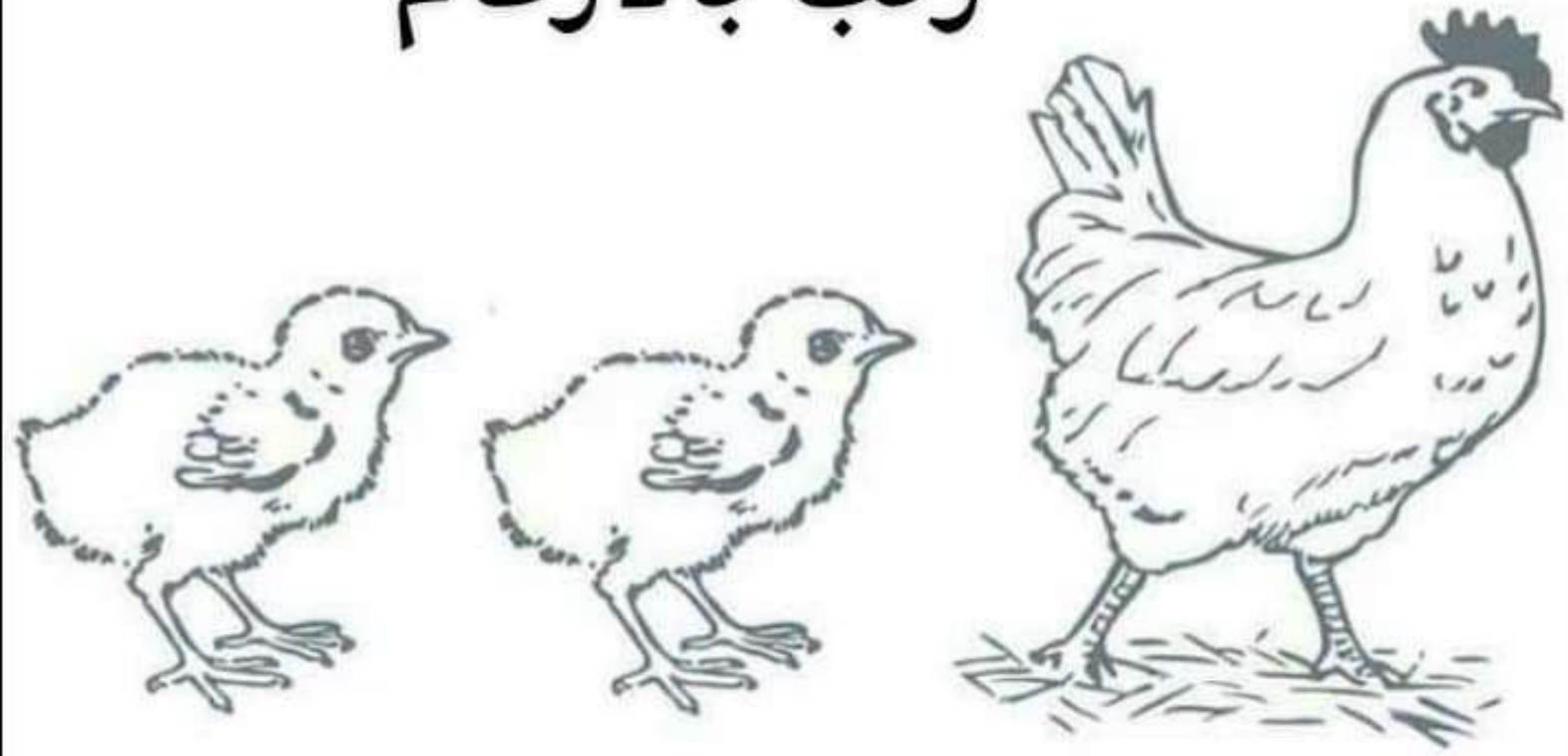

ارسم نجوم بقدر
العدد

8

6

3

1

2

5

جميلة

أحسب واكتب العدد

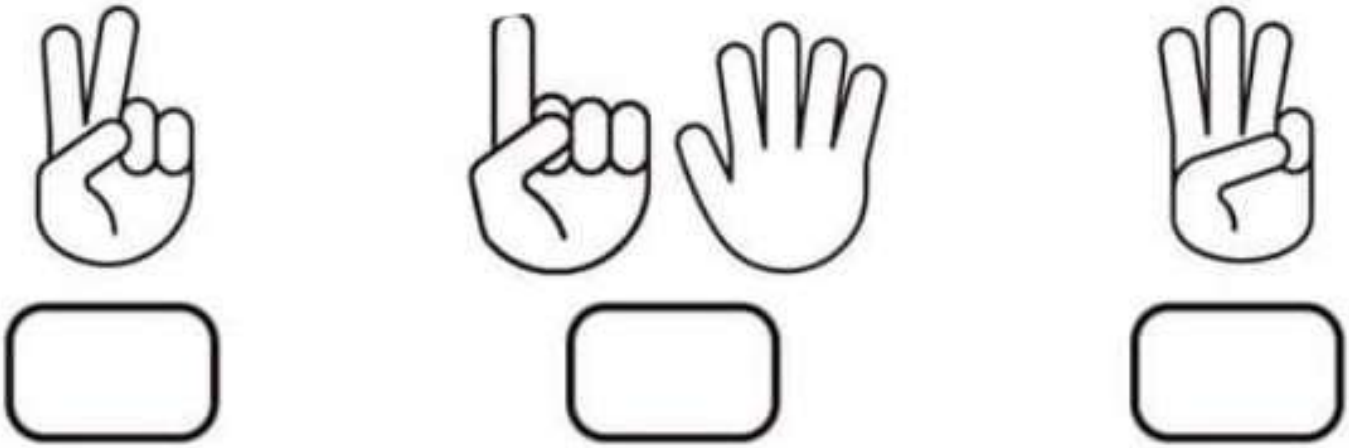

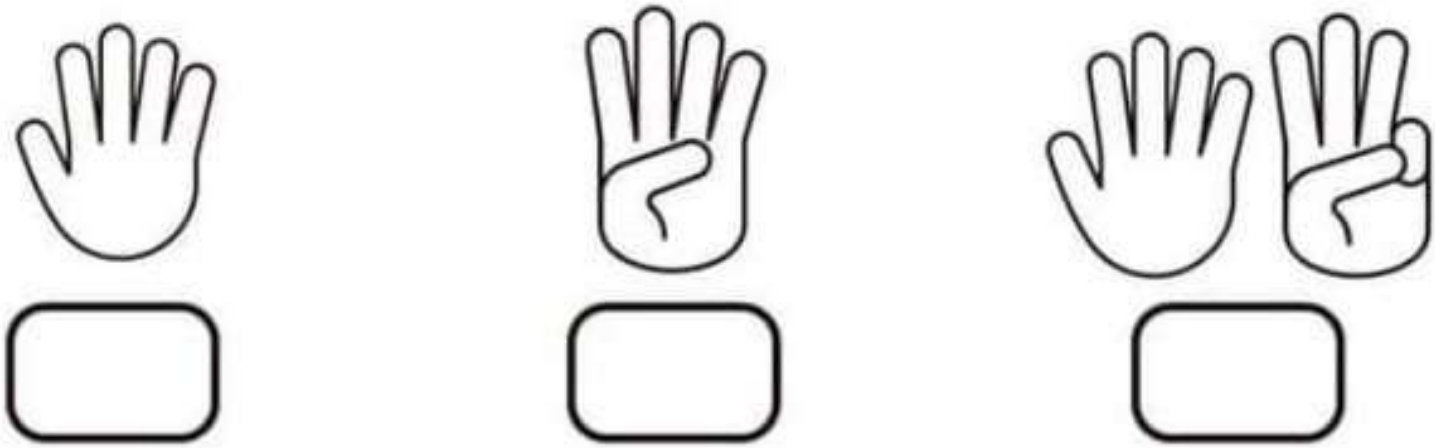

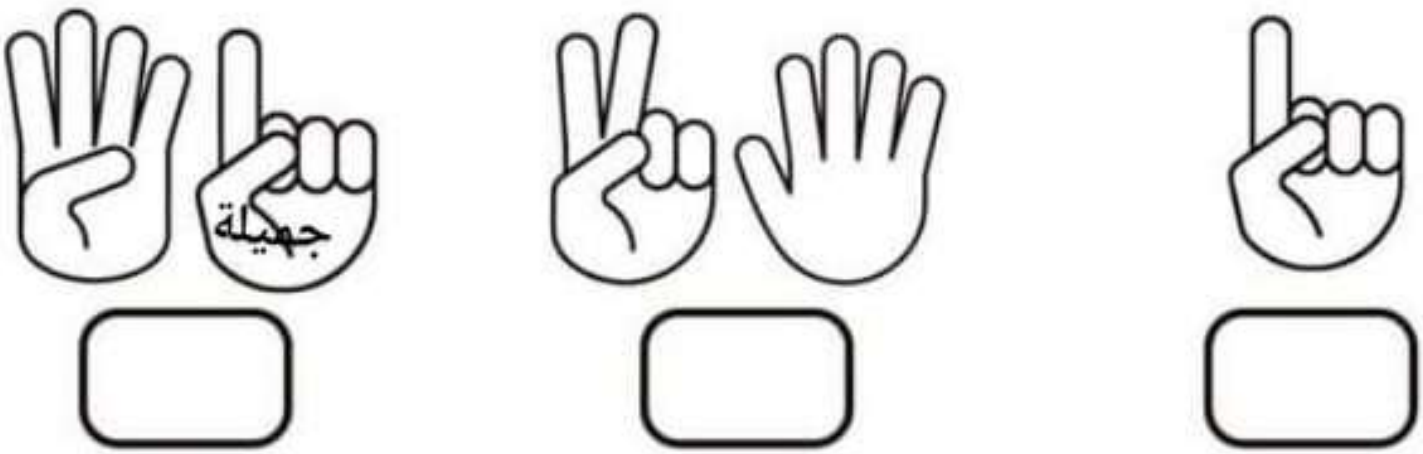

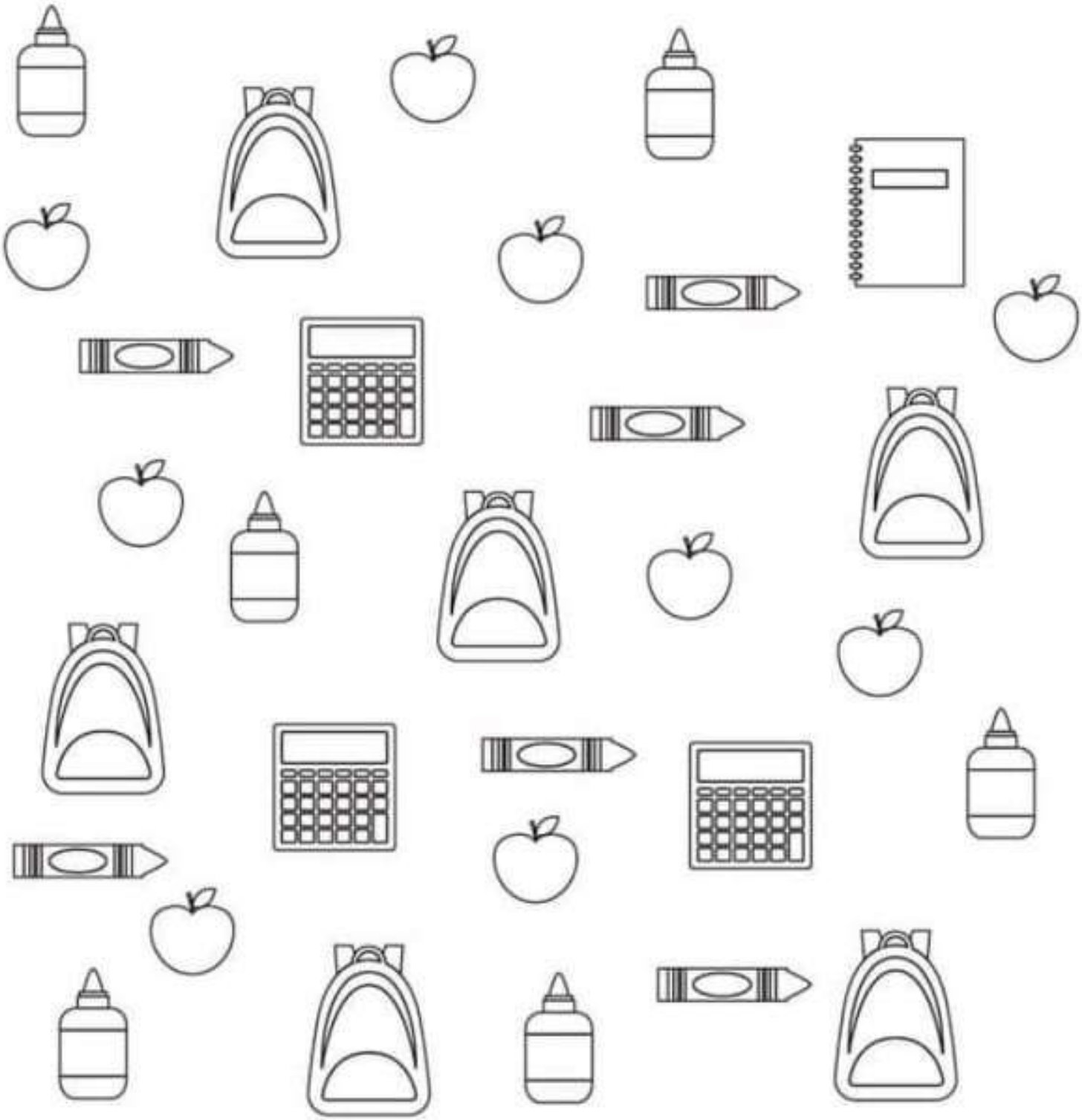

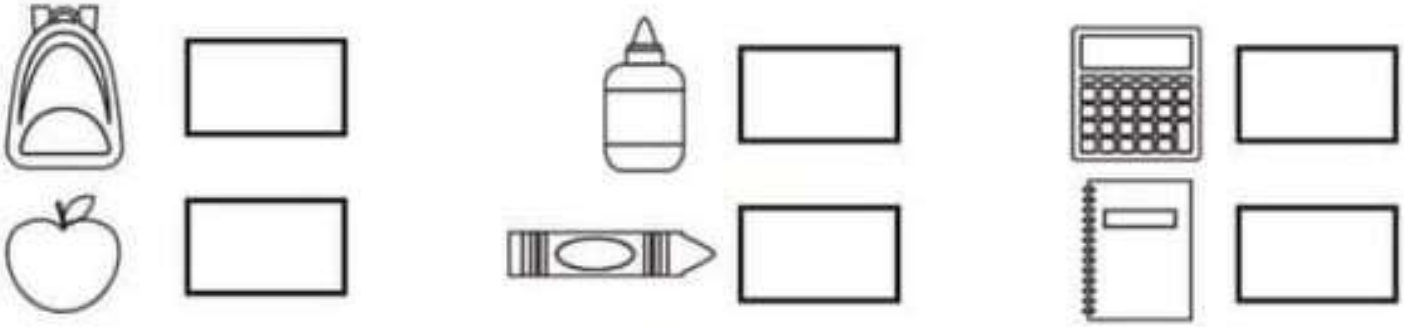

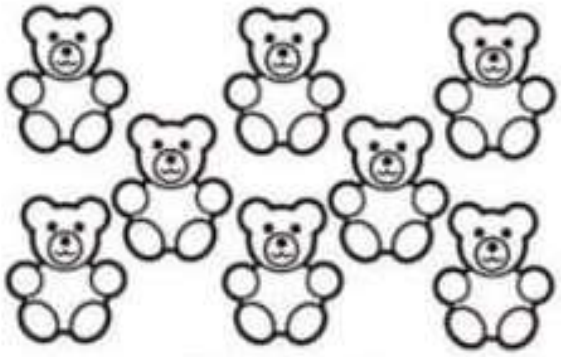

3 8 5 9

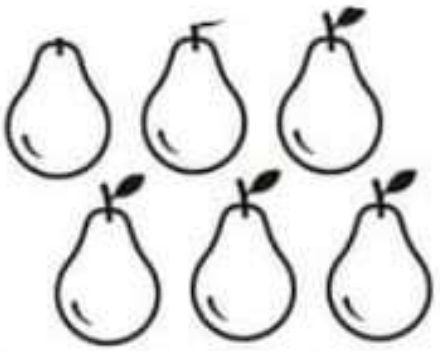

4 6 5 2

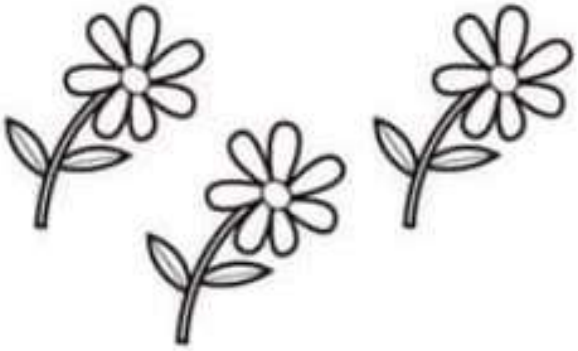

3 7 5 6

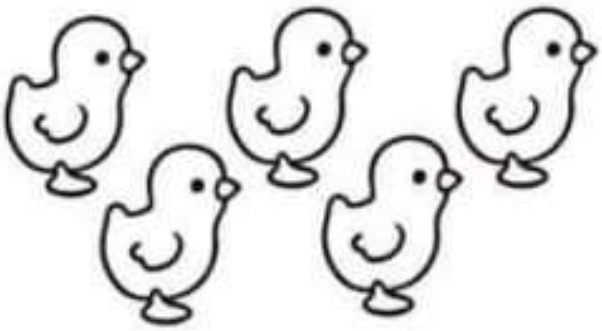

3 4 5 6

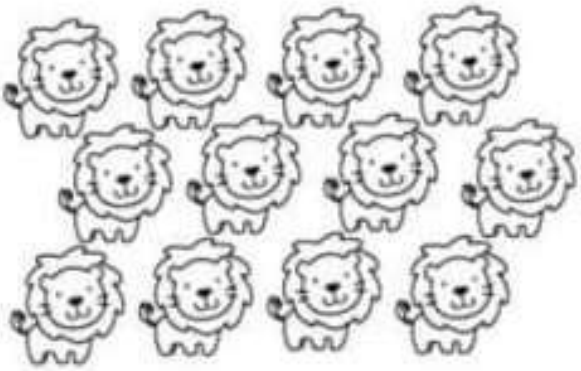

9 7 6 5

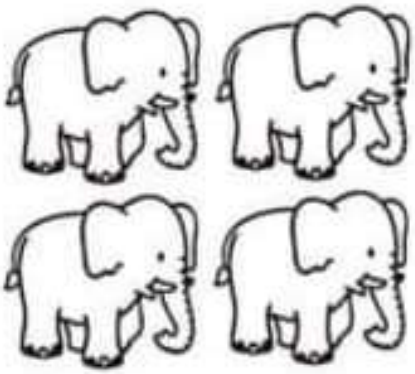

3 2 8 1

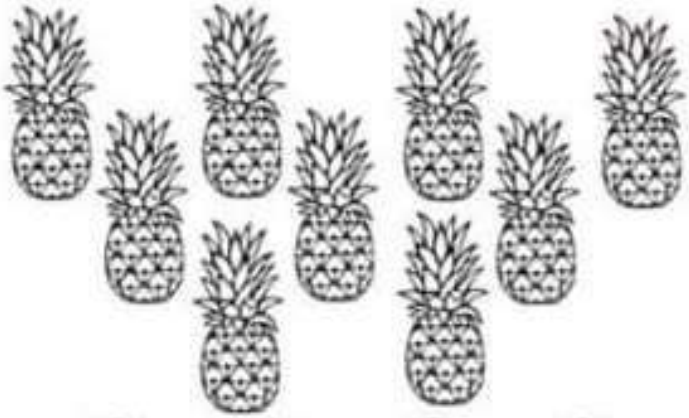

3 4 5 6

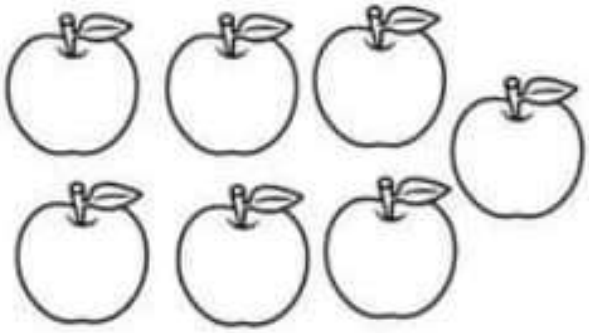

9 4 8 6

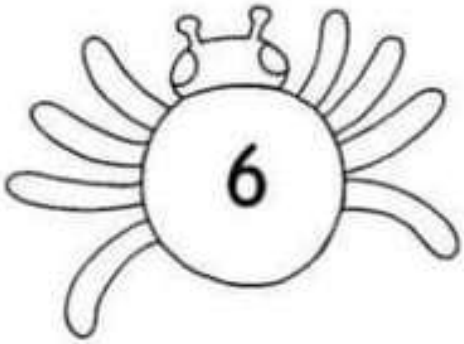

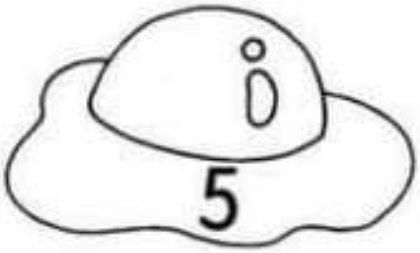

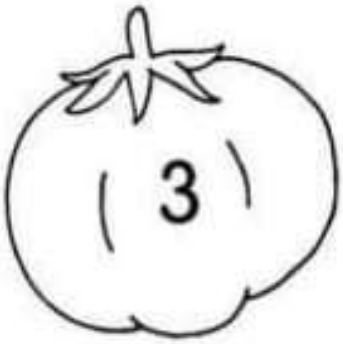

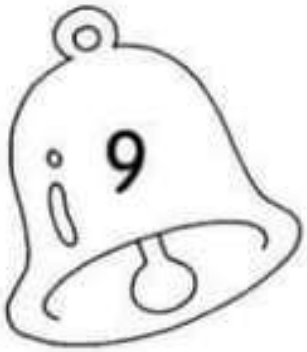

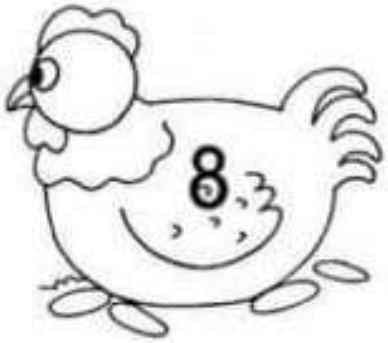

1

2

3

4

5

6

7

8

9

10

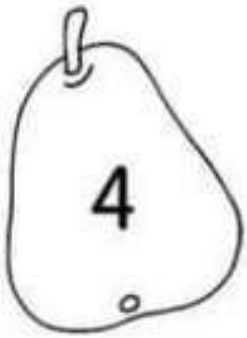

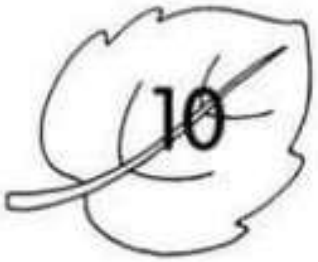

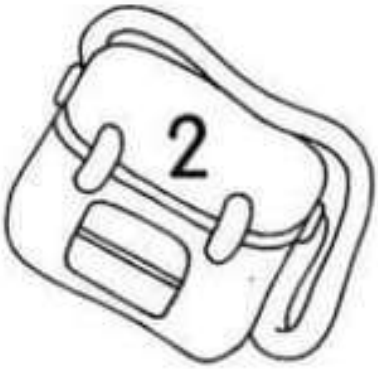

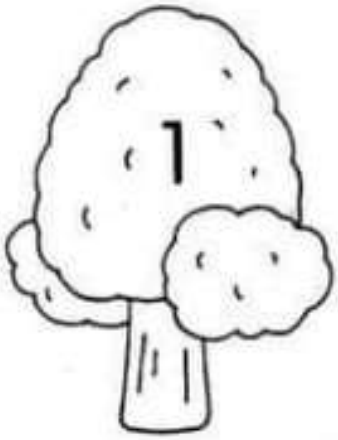

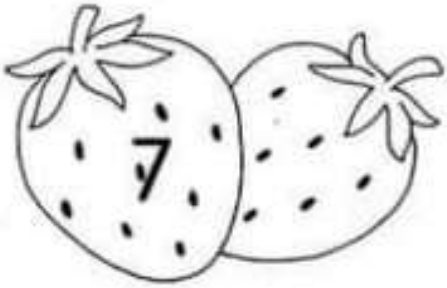

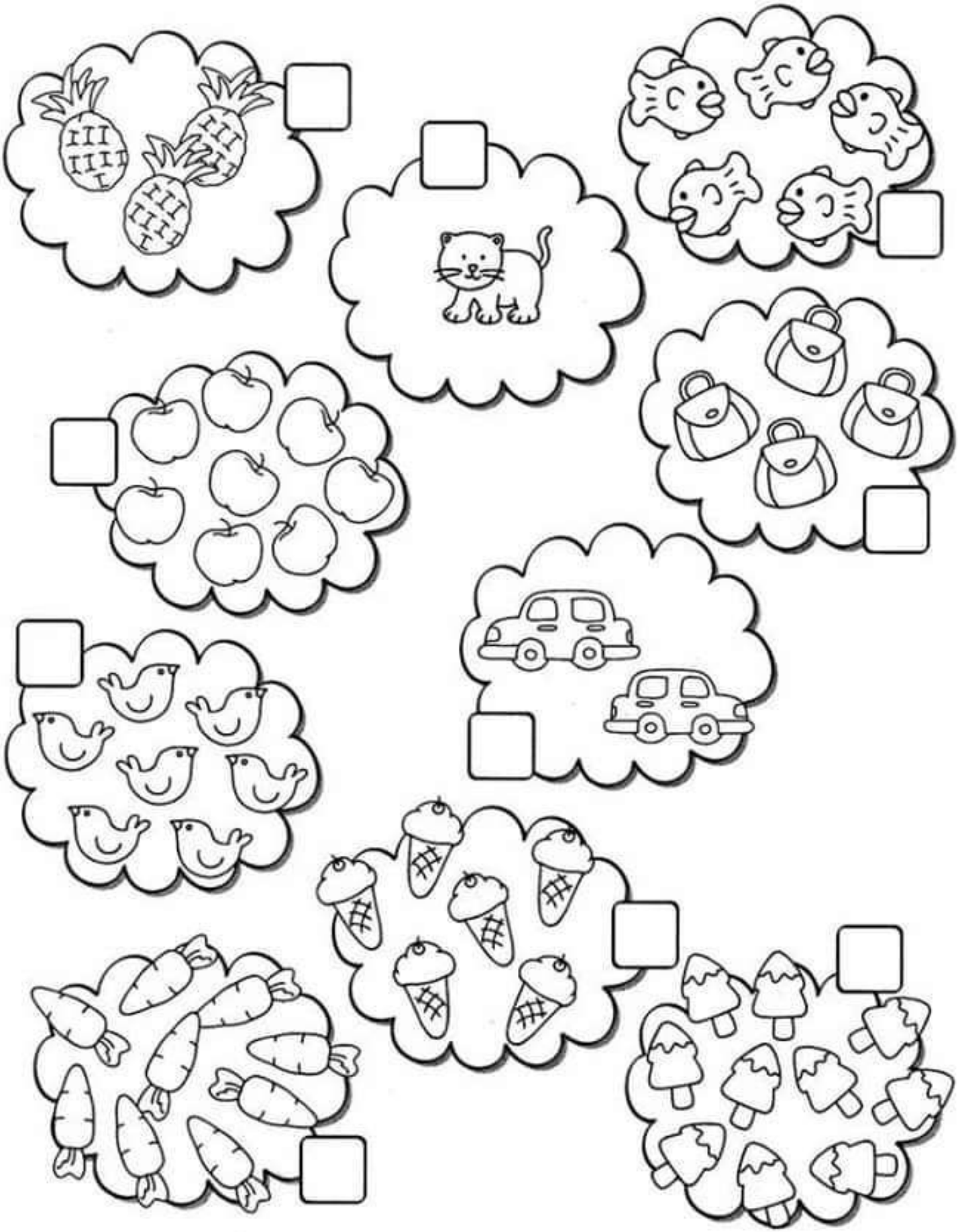

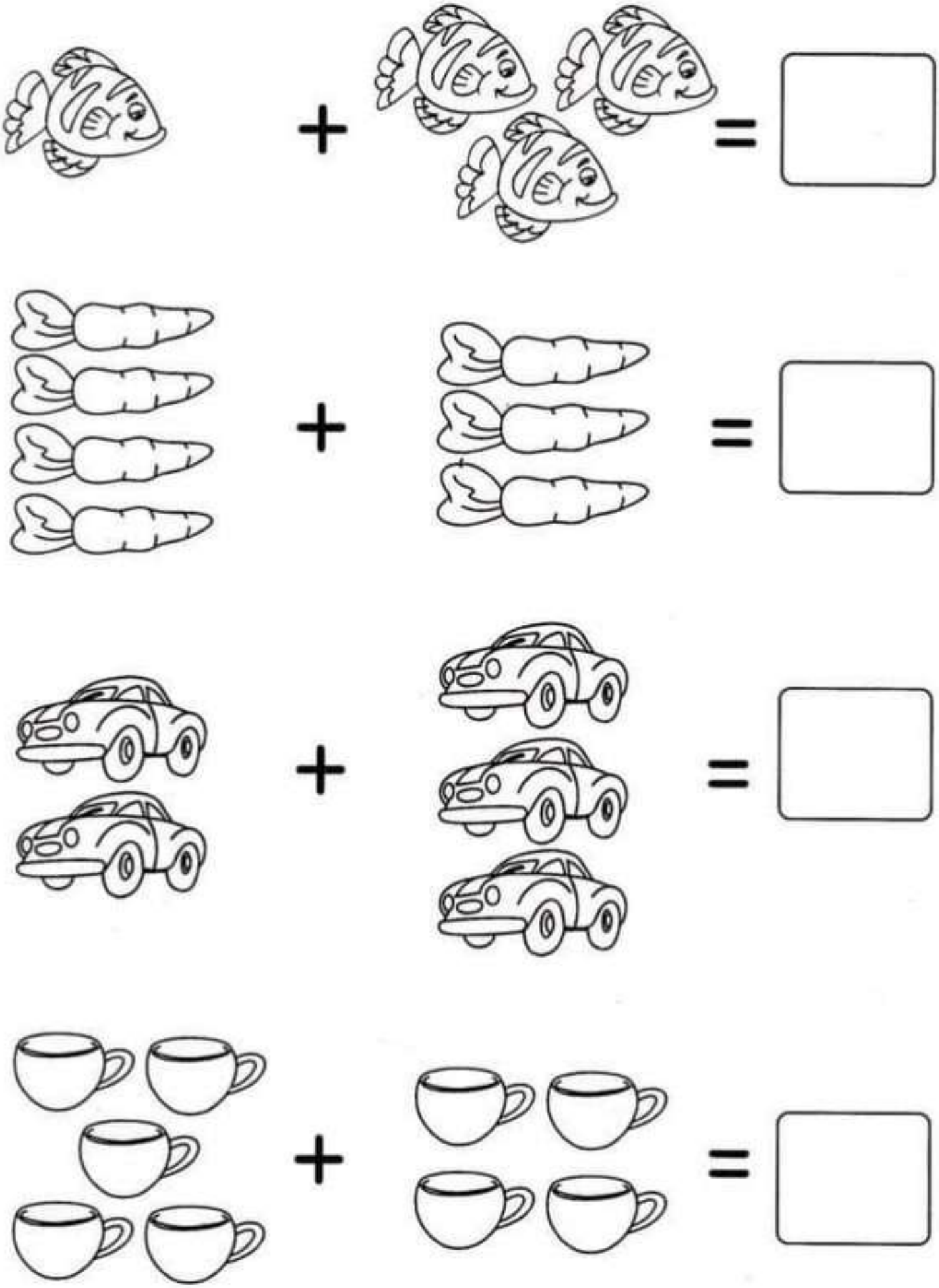

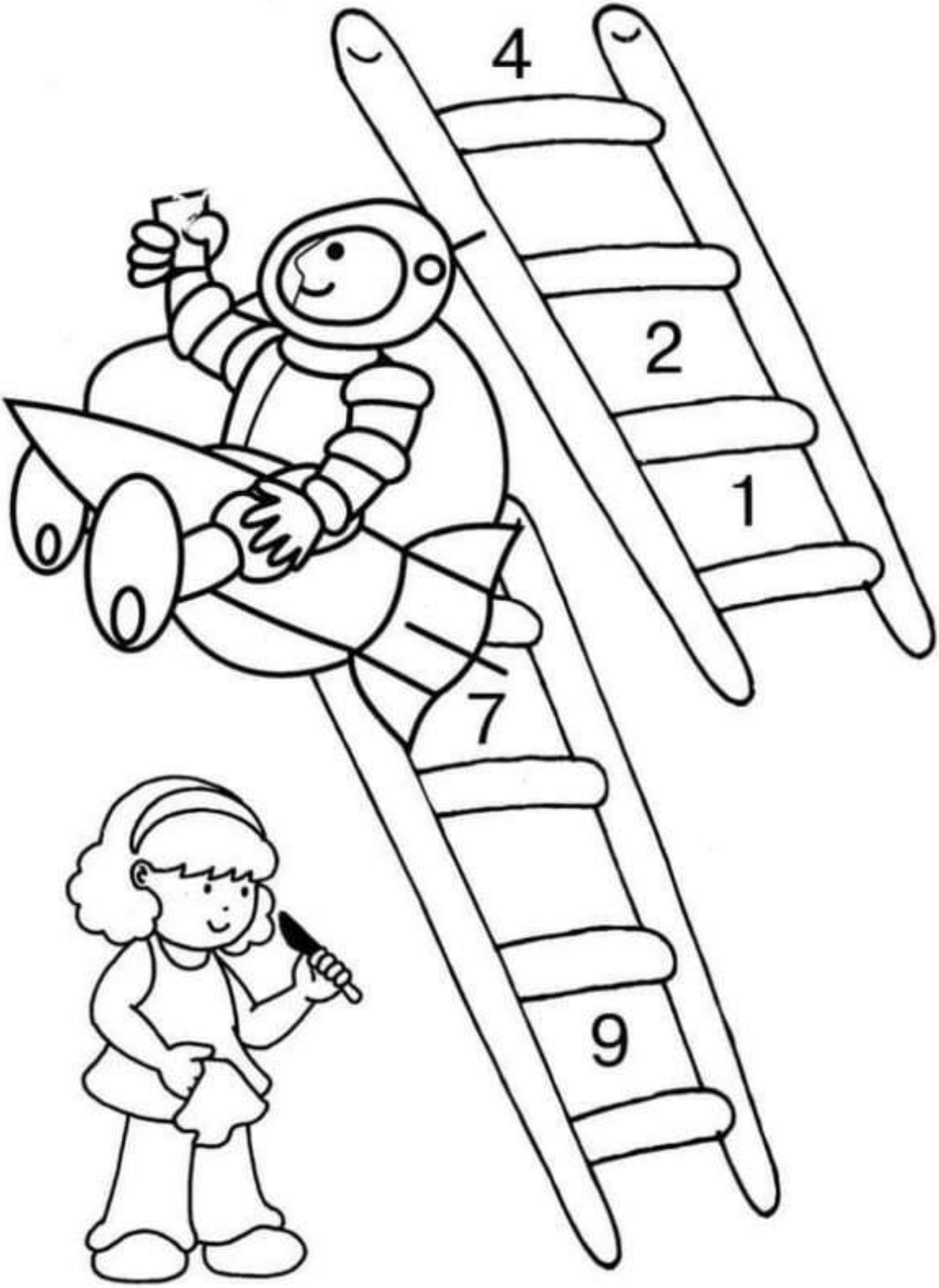
4
2
1
7
9

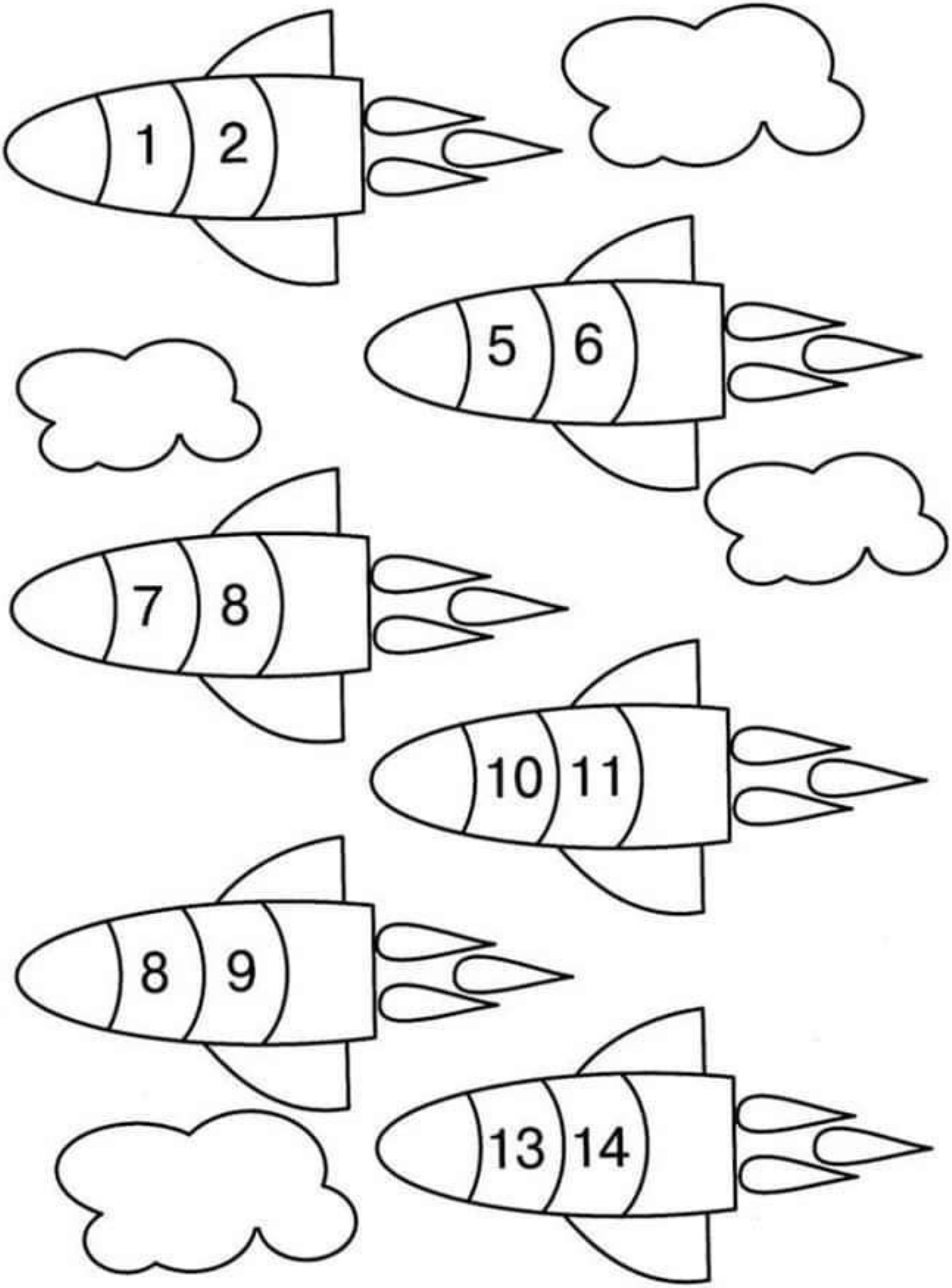
1 2
5 6
7 8
10 11
8 9
13 14